Telling Time Game: Time Hunt

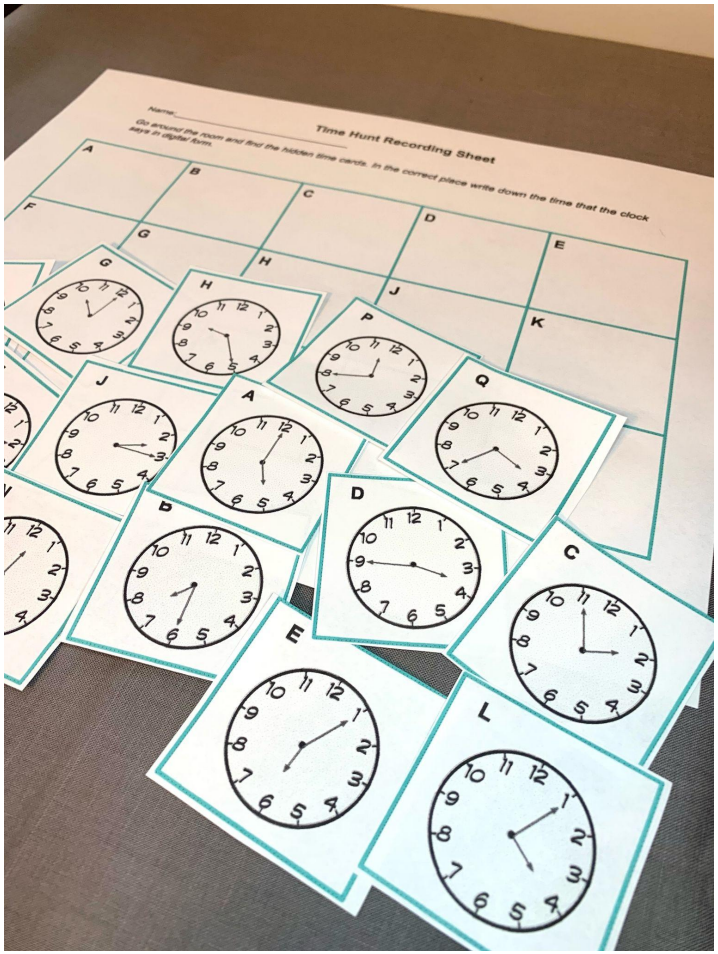

A

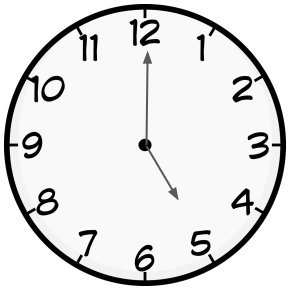

B

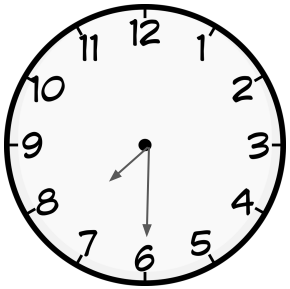

C

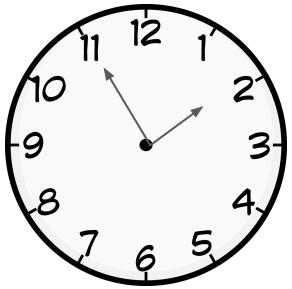

D

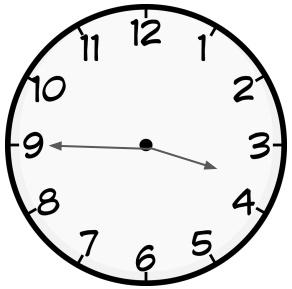

E

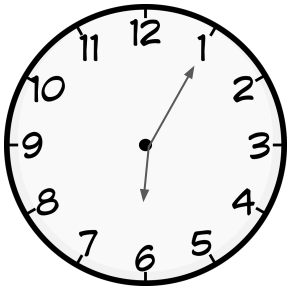

F

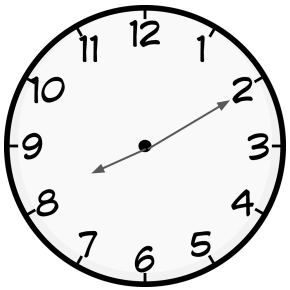

G

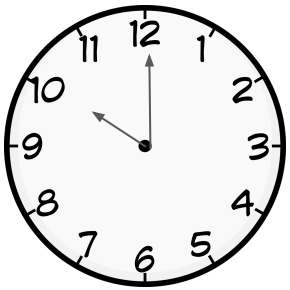

H

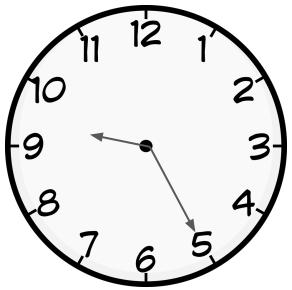

J

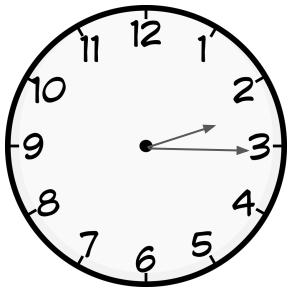

K

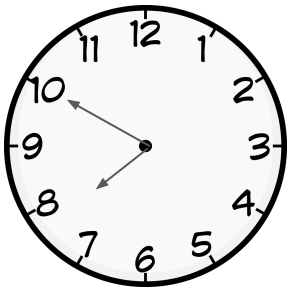

L

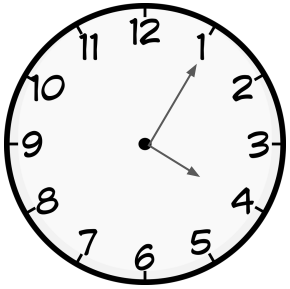

M

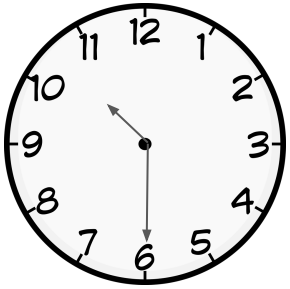

N

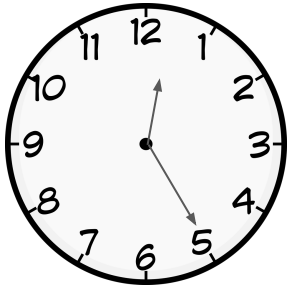

P

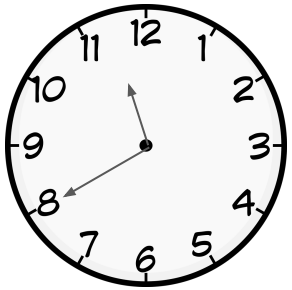

Q

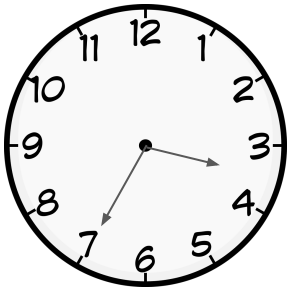

Time Hunt Recording Sheet

Name:_____

Go around the room and find the hidden time cards. In the correct place write down the time that the clock says in digital form.

A	**B**	**C**	**D**	**E**
F	**G**	**H**	**J**	**K**
L	**M**	**N**	**P**	**Q**