Name Date

COUNTING TO 5 SHEET 1

Count the spots on Newton the Number Newt.

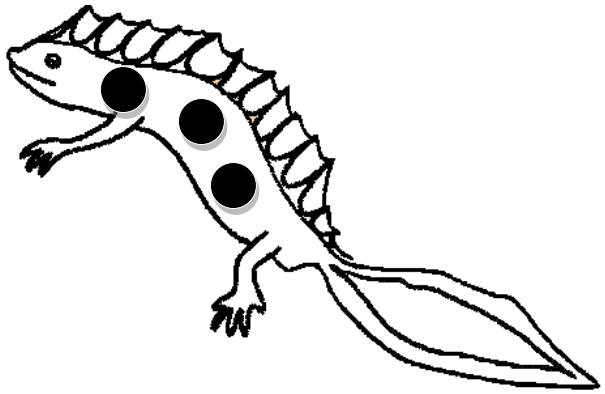

How many spots? ____

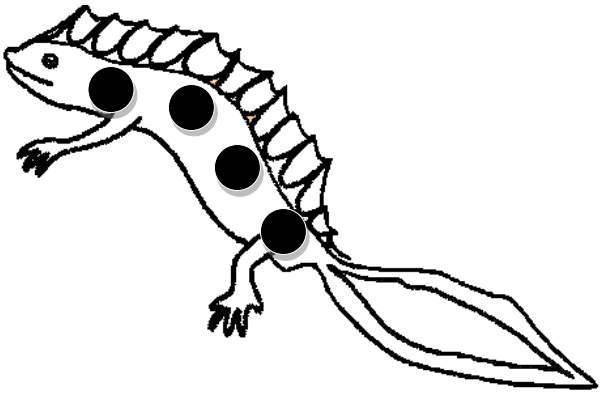

How many spots? ____

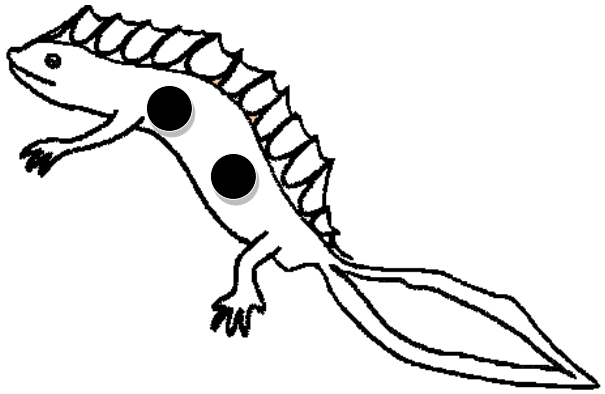

How many spots? ____

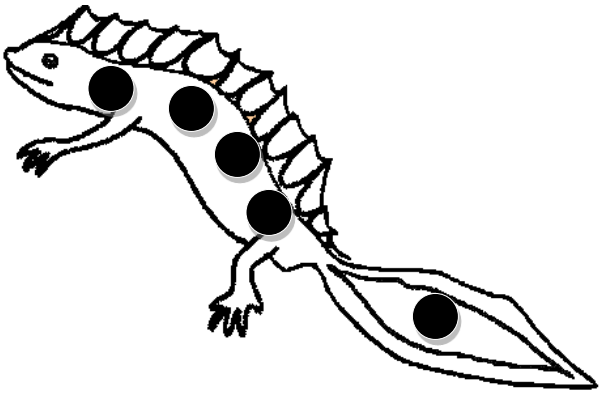

How many spots? ____