Homework and Remembering

HOUGHTON MIFFLIN HARCOURT

MATH Expressions

Common Core

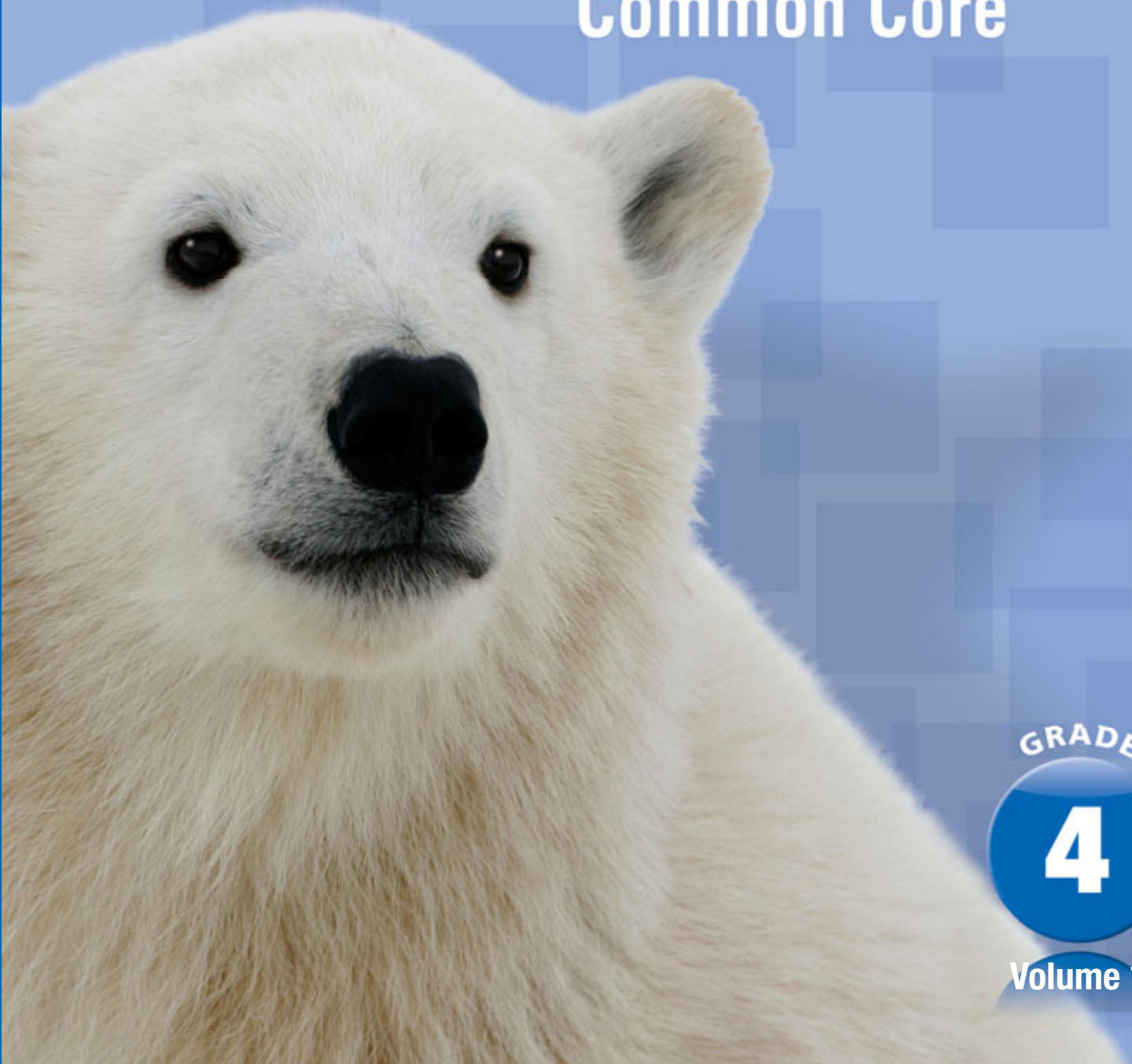

GRADE 4

Volume 1

Cover Credit: (Polar bear) ©imagebroker.net/SuperStock

Copyright © by Houghton Mifflin Harcourt Publishing Company

All rights reserved. No part of this work may be reproduced or transmitted in any form or by any means, electronic or mechanical, including photocopying or recording, or by any information storage and retrieval system, without the prior written permission of the copyright owner unless such copying is expressly permitted by federal copyright law. Requests for permission to make copies of any part of the work should be addressed to Houghton Mifflin Harcourt Publishing Company, Attn: Contracts, Copyrights, and Licensing, 9400 South Park Center Loop, Orlando, Florida 32819-8647.

Printed in the U.S.A.

ISBN: 978-0-547-82424-6

1 2 3 4 5 6 7 8 9 10 XXXX 21 20 19 18 17 16 15 14 13 12

4500000000 B C D E F G

If you have received these materials as examination copies free of charge, Houghton Mifflin Harcourt Publishing Company retains title to the materials and they may not be resold. Resale of examination copies is strictly prohibited.

Possession of this publication in print format does not entitle users to convert this publication, or any portion of it, into electronic format.

1-1 Homework

Name _____ Date _____

Write the number of tens and the number of ones in each number.

1. 56

_____ tens

_____ ones

2. 708

_____ tens

_____ ones

3. 6,170

_____ tens

_____ ones

Write the number of thousands and the number of hundreds in each number.

4. 4,982

_____ thousands

_____ hundreds

5. 316

_____ thousands

_____ hundreds

6. 2,057

_____ thousands

_____ hundreds

Make a place-value drawing for each number, using ones, quick tens, hundred boxes, and thousand bars.

7. 36

8. 510

9. 403

10. 1,072

© Houghton Mifflin Harcourt Publishing Company

Name _____ Date _____

Remembering

Multiply or divide.

1. $8 \times 3 =$ _____

2. $40 \div 4 =$ _____

3. $27 \div 9 =$ _____

4. $7 \times 6 =$ _____

5. $2 \times 8 =$ _____

6. $6 \times 5 =$ _____

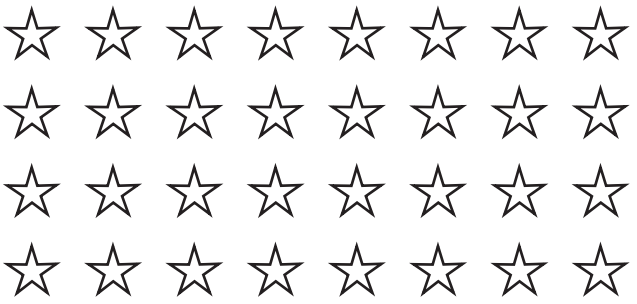

Use the diagram to complete Exercises 7–10.

Write two related multiplication problems for the diagram.

7. _____

8. _____

Write two related division problems for the diagram.

9. _____

10. _____

11.

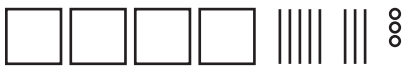

Stretch Your Thinking Marcus says this place value drawing represents the number 4,083. Owen says it represents 483. Which student is correct? Explain the error.

_____

_____

_____

© Houghton Mifflin Harcourt Publishing Company

1-2 Homework

Name _____ Date _____

Read and write each number in standard form.

1. 90 + 2 _____

2. 600 + 80 + 9 _____

3. 2,000 + 800 + 50 + 7 _____

4. 3,000 + 80 + 5 _____

Read and write each number in expanded form.

5. 48 _____

6. 954 _____

7. 6,321 _____

8. 4,306 _____

9. 1,563 _____

10. 2,840 _____

Read and write each number in word form.

11. 300 + 20 + 5 _____

12. 5,000 + 700 + 40 + 8 _____

13. 9,000 + 400 + 6 _____

Read and write each number in standard form.

14. seventy-six _____

15. three hundred one _____

16. four thousand, two hundred sixteen _____

17. five thousand, one hundred forty-two _____

Write the value of the underlined digit.

18. 2<u>8</u>7 _____

19. <u>8</u>,792 _____

20. 7,<u>8</u>12 _____

© Houghton Mifflin Harcourt Publishing Company

1-2 Name _____ Date _____

Remembering

Multiply or divide.

1. $6 \times 4 =$ _____

2. $56 \div 8 =$ _____

3. $45 \div 9 =$ _____

4. $6 \times 6 =$ _____

5. $3 \times 7 =$ _____

6. $48 \div 6 =$ _____

7. Grace read six books over the summer. Her sister read three times that number. How many books did Grace's sister read over the summer?

_____

Write the number of thousands and the number of hundreds in each number.

8. 5,812

_____ thousands

_____ hundreds

9. 7,026

_____ thousands

_____ hundreds

Make a place value drawing for each number, using ones, quick tens, hundred boxes, and thousand bars.

10. 603

11. 3,187

12. **Stretch Your Thinking** Mr. Thomas writes 4,<u>9</u>64 on the board. Amy says the value of the underlined digit is 9. Chris said the value is 900. Which student is correct? Explain.

_____

_____

© Houghton Mifflin Harcourt Publishing Company

1-3 Homework

Name _____ Date _____

Round each number to the nearest ten.

1. 46 _____ **2.** 381 _____ **3.** 4,175 _____ **4.** 5,024 _____

Round each number to the nearest hundred.

5. 789 _____ **6.** 971 _____ **7.** 2,759 _____ **8.** 3,148 _____

Round each number to the nearest thousand.

9. 6,578 _____ **10.** 4,489 _____ **11.** 8,099 _____ **12.** 2,761 _____

Compare using >, <, or =.

13. 4,538 ◯ 4,835 **14.** 3,554 ◯ 3,449 **15.** 1,289 ◯ 1,298

16. 7,235 ◯ 6,987 **17.** 4,004 ◯ 4,034 **18.** 5,609 ◯ 5,059

Solve.

19. When you round a number, which digit in the number helps you decide to round up or round down? Explain your answer.

_____

_____

_____

_____

_____

20. When you round a number, what should you do with the digits to the right of the place to which you are rounding?

_____

_____

_____

© Houghton Mifflin Harcourt Publishing Company

Name _____ Date _____

Remembering

Find the unknown number.

1. $4 \times 8 =$ _____

2. $42 \div 7 =$ _____

3. $63 \div$ _____ $= 9$

4. _____ $\times 5 = 40$

5. $9 \times$ _____ $= 81$

6. _____ $\div 6 = 10$

7. $21 \div 7 =$ _____

8. $10 \times$ _____ $= 100$

Write the number of tens and the number of ones in each number.

9. 607

_____ tens

_____ ones

10. 9,324

_____ tens

_____ ones

Read and write each number in standard form.

11. $40 + 3$ _____

12. $500 + 70 + 9$ _____

13. $1{,}000 + 200 + 50 + 8$ _____

14. $8{,}000 + 70 + 7$ _____

15. Stretch Your Thinking Sara is thinking of a number. When she rounds her number to the nearest hundred, she gets 700. What is the greatest number Sara can be thinking of? Explain.

_____

_____

_____

© Houghton Mifflin Harcourt Publishing Company

1-4 Homework

Name _____ Date _____

Read and write each number in expanded form.

1. 39,012 _____

2. 640,739 _____

3. 102,453 _____

4. 460,053 _____

Read and write each number in word form.

5. 1,000,000

_____

6. 730,812

_____

7. 45,039

_____

8. 600,439

_____

Read and write each number in expanded form.

9. nine hundred twenty-three thousand, nine hundred twenty-three

_____

10. one hundred forty thousand, one hundred four

_____

11. seventy-six thousand, five

_____

12. fifty-nine thousand, two hundred sixty-one

_____

13. seven hundred thousand, four hundred thirty

_____

14. thirty-one thousand, two hundred seventy-nine

_____

© Houghton Mifflin Harcourt Publishing Company

Name _____ Date _____

Remembering

Use the numbers 7, 9, and 63 to complete the related equations.

1. 7 × _____ = _____

2. 9 × _____ = _____

3. _____ ÷ _____ = 7

4. _____ ÷ _____ = 9

Solve.

5. Aileen made 36 mini muffins for the school bake sale. Each bag holds four mini muffins. How many bags of mini muffins will she have for the bake sale?

_____

Read and write each number in expanded form.

6. 86 _____

7. 421 _____

8. 7,915 _____

9. 3,402 _____

Write the value of the underlined digit.

10. 4<u>8</u>9 _____

11. <u>7</u>,493 _____

12. 1,50<u>6</u> _____

Round each number to the nearest ten.

13. 47 _____

14. 6,022 _____

Round each number to the nearest hundred.

15. 672 _____

16. 3,940 _____

17. Stretch Your Thinking How many zeros are in the standard form of six hundred thousand, twenty? Explain.

_____

_____

© Houghton Mifflin Harcourt Publishing Company

1-5 Homework

Name _____ Date _____

Compare using >, <, or =.

1. 57,068 ◯ 57,860
2. 24,516 ◯ 24,165
3. 154,424 ◯ 145,424
4. 836,245 ◯ 683,642
5. 89,175 ◯ 89,175
6. 100,000 ◯ 1,000,000

Round to the nearest ten thousand.

7. 11,295 _____
8. 82,964 _____
9. 97,079 _____

Round to the nearest hundred thousand.

10. 153,394 _____
11. 410,188 _____
12. 960,013 _____
13. 837,682 _____

Solve.

14. What would 672,831 be rounded to the nearest:

    a. ten? _____

    b. hundred? _____

    c. thousand? _____

    d. ten thousand? _____

    e. hundred thousand? _____

15. Compare the number 547,237 rounded to the nearest hundred thousand and 547,237 rounded to the nearest ten thousand. Which is the greater number? Write a comparison statement and explain your answer.

_____

_____

_____

_____

© Houghton Mifflin Harcourt Publishing Company

Name _____ Date _____

Remembering

Find the unknown value in the number sentence.

1. $8 \times k = 16$ $k =$ _____

2. $n \times 9 = 90$ $n =$ _____

3. $35 \div t = 5$ $t =$ _____

4. $p \div 6 = 9$ $p =$ _____

Solve.

5. In an arcade game, Nick can earn up to 10 tickets, depending on which slot his coin goes through. If he plays the game six times, what is the greatest number of tickets Nick could earn?

_____

Round each number to the nearest thousand.

6. 2,950 _____

7. 4,307 _____

Read and write each number in word form.

8. 16,977 _____

9. 403,056 _____

10. **Stretch Your Thinking** Leon says that he can compare numbers in the same way that he alphabetizes words. For example, since the first two letters of *cat* and *cane* are the same, he goes to the next letter to compare. Since *n* comes before *t* in the alphabet, the word *cane* comes first in a dictionary. To compare 64,198 with 641,532, he knows that the first three digits 641 are the same. Then he compares the next digit in each number. Since 9 is greater than 5, the number 64,198 must be greater. Is Leon's way of thinking correct? Explain.

_____

_____

_____

_____

_____

© Houghton Mifflin Harcourt Publishing Company

1-6 Homework

Name _____ Date _____

Use the information in the table to answer the questions.

Driving Distances (in miles) between Various Cities in the United States

	New York, NY	Chicago, IL	Los Angeles, CA
Atlanta, GA	886	717	2,366
Dallas, TX	1,576	937	1,450
Nashville, TN	914	578	2,028
Omaha, NE	1,257	483	1,561
Seattle, WA	2,912	2,108	1,141
Wichita, KS	1,419	740	1,393

1. If you drive from New York to Dallas and then from Dallas to Chicago, how many miles would you drive?

_____

2. Which two cities are farther apart in driving distance: Seattle and Los Angeles or Wichita and New York? Use place value words to explain your answer.

_____

_____

Use any method to add. On another sheet of paper, make a drawing for exercise 5 to show your new groups.

3. 1,389 + 5,876

4. 3,195 + 2,674

5. 1,165 + 7,341

6. 2,653 + 4,908

7. 3,692 + 7,543

8. 8,598 + 5,562

9. 4,295 + 8,416

10. 6,096 + 9,432

© Houghton Mifflin Harcourt Publishing Company

Name _____ Date _____

Remembering

Multiply or divide.

1. $81 \div 9 =$ _____

2. $7 \times 4 =$ _____

3. $9 \times 3 =$ _____

4. $24 \div 4 =$ _____

5. $\begin{array}{r} 7 \\ \times\ 8 \\ \hline \end{array}$

6. $\begin{array}{r} 5 \\ \times\ 7 \\ \hline \end{array}$

7. $10\overline{)80}$

8. $7\overline{)42}$

Read and write each number in expanded form.

9. eighty-six thousand, nine hundred twenty-one

_____

10. nine hundred twenty thousand, four hundred thirteen

_____

Compare using >, <, or =.

11. 36,290 ◯ 36,290

12. 438,000 ◯ 43,800

13. 298,150 ◯ 298,105

14. 999,999 ◯ 1,000,000

15. Stretch Your Thinking Find the unknown digits in the following addition problem.

$$\begin{array}{r} 3,\ \square\ 6\ \square \\ +\ 4,\ 9\ \square\ 2 \\ \hline \square,\ 5\ 3\ 6 \end{array}$$

© Houghton Mifflin Harcourt Publishing Company

1-7 Homework

Name _____ Date _____

Copy each exercise, lining up the places correctly. Then add.

1. 51,472 + 7,078

2. 94,280 + 56,173

3. 1,824 + 36,739

4. 372,608 + 51,625

5. 314,759 + 509,028

6. 614,702 + 339,808

7. 493,169 + 270,541

8. 168,739 + 94,035

The table shows the surface area of each of the Great Lakes.

Use the data in the table to help answer the following questions.

Lake	Surface Area (square miles)
Erie	9,906
Huron	22,973
Michigan	22,278
Ontario	7,340
Superior	31,700

Show your work.

9. Which is greater, the surface area of Lake Superior, or the sum of the surface areas of Lake Michigan and Lake Erie?

_____

10. Which two lakes have a combined surface area of 30,313 square miles?

_____

© Houghton Mifflin Harcourt Publishing Company

Name _____ Date _____

Remembering

Multiply or divide.

1. $30 \div 5 =$ _____

2. $8 \times 7 =$ _____

3. $4 \times 6 =$ _____

4. $70 \div 7 =$ _____

5. $3 \times 9 =$ _____

6. $36 \div 6 =$ _____

Compare using >, <, or =.

7. 6,299 ◯ 62, 990

8. 389,151 ◯ 394,027

9. 134,657 ◯ 134,257

10. 93,862 ◯ 93,862

Use any method to add.

11.
$$\begin{array}{r} 1{,}362 \\ +\ 6{,}509 \\ \hline \end{array}$$

12.
$$\begin{array}{r} 3{,}893 \\ +\ 5{,}245 \\ \hline \end{array}$$

13.
$$\begin{array}{r} 6{,}399 \\ +\ 7{,}438 \\ \hline \end{array}$$

14. Stretch Your Thinking Peter adds 245,936 + 51,097 as follows. Explain his error. What is the correct sum?

$$\begin{array}{r} {}^{1}\ {}^{1} \\ 245{,}936 \\ +\ 51{,}097 \\ \hline 756{,}906 \end{array}$$

_____

_____

_____

© Houghton Mifflin Harcourt Publishing Company

1-8 Name _____ Date _____

Homework

Write a number sentence that shows an estimate of each answer. Then write the exact answer.

1. 69 + 25 _____

2. 259 + 43 _____

3. 2,009 + 995 _____

4.
```
  5
  3
  7
+ 4
```

5.
```
  38
  54
+ 52
```

6.
```
  28
  44
  32
+ 46
```

7.
```
  243
  625
+ 387
```

8.
```
  154
  131
  204
+ 179
```

Solve. *Show your work.*

9. Paul's stamp collection includes 192 domestic and 811 foreign stamps.

About how many domestic and foreign stamps does Paul have altogether?

_____

Exactly how many domestic and foreign stamps does Paul have altogether?

_____

10. Plane A travels 102,495 miles. Plane B travels 91,378 miles. How many miles in all do the two planes travel?

_____

Explain how you can use estimation to check that your answer is reasonable.

_____

_____

_____

© Houghton Mifflin Harcourt Publishing Company

Name _____ Date _____

Remembering

What is 362,584 rounded to the nearest:

1. hundred? _____

2. thousand? _____

3. ten thousand? _____

4. hundred thousand? _____

Use any method to add.

5.
$$\begin{array}{r} 2{,}938 \\ +\ 4{,}271 \\ \hline \end{array}$$

6.
$$\begin{array}{r} 8{,}305 \\ +\ 1{,}467 \\ \hline \end{array}$$

7.
$$\begin{array}{r} 8{,}074 \\ +\ 3{,}552 \\ \hline \end{array}$$

Copy each exercise, lining up the places correctly. Then add.

8. 45,296 + 38,302

9. 293,017 + 58,226

10. Stretch Your Thinking Luanne estimates the sum of 39 + 15 is about 40 + 15, or 55. Jacob estimates the sum of 39 + 15 is about 40 + 20, or 60. Which estimate is closer to the exact sum? Explain.

_____

_____

_____

_____

© Houghton Mifflin Harcourt Publishing Company

1-9 Homework

Name _____ Date _____

Subtract. Show your new groups.

1. 7,000 − 3,264

2. 9,632 − 3,785

3. 8,054 − 1,867

4. 4,000 − 2,945

5. 8,531 − 7,624

6. 8,006 − 4,692

7. 9,040 − 5,712

8. 6,000 − 5,036

9. 7,180 − 4,385

10. 6,478 − 3,579

11. 9,490 − 5,512

12. 5,000 − 3,609

Solve. *Show your work.*

13. A cross-country automobile rally is 1,025 kilometers long. At a stopping place, the leader had traveled 867 kilometers. How far away was the finish line?

_____

14. A census counted 5,407 people in Marina's home town. If 3,589 are males, how many are females?

_____

15. A construction company is building a stone wall. The finished wall will contain 5,000 stones. So far, 1,487 stones have been placed. How many stones have not been placed?

_____

© Houghton Mifflin Harcourt Publishing Company

Name _____ Date _____

Remembering

Use any method to add.

1. 6,022
+ 1,988

2. 4,586
+ 1,693

3. 8,374
+ 3,707

The table shows the amount of litter collected from parks across a city on Earth Day each year. Use the data in the table to help answer the following questions.

Litter Collected on Earth Day

Year	Pounds of Litter
2007	8,293
2008	12,104
2009	15,877
2010	11,352

4. How much litter was collected altogether in 2007 and 2008?

_____

5. Which two years had a combined litter collection of 23,456 pounds?

_____

Write an equation that shows an estimate of each answer. Then write the exact answer.

6. 495 + 812 _____

7. 7,203 + 299 _____

8. 2,859 + 6,017 _____

9. Stretch Your Thinking Bridget ungrouped 5,000 as shown. Use your understanding of place value to explain how the ungrouped number is equal to 5,000.

4 9 9 10
~~5~~,~~0~~~~0~~~~0~~
−2,896

_____

_____

_____

© Houghton Mifflin Harcourt Publishing Company

1-10 Homework

Name _____ Date _____

Subtract. Then use addition to check the subtraction. Show your work.

1. 1,400 − 238 = _____

Check: _____

2. 1,900 − 1,238 = _____

Check: _____

3. 4,620 − 1,710 = _____

Check: _____

4. 5,243 − 2,454 = _____

Check: _____

5. 3,142 − 1,261 = _____

Check: _____

6. 2,375 − 896 = _____

Check: _____

Solve. *Show your work.*

7. A school library has 1,058 books in its collection. The town library has 4,520 books in its collection. How many books are there altogether?

_____

8. A town official knows how many books the town library has and how many books both libraries have altogether. She wants to know how many books the school library has. How can she use subtraction to find the answer?

_____

© Houghton Mifflin Harcourt Publishing Company

 Name _____ Date _____

Remembering

Copy each exercise, lining up the places correctly. Then add.

1. 32,418 + 508,182

2. 734,150 + 60,382

Solve. *Show your work.*

3. The entire fourth grade is made up of 102 boys and 86 girls. *About* how many students are in the fourth grade altogether?

_____

Exactly how many students are in the fourth grade altogether?

_____

Subtract. Show your new groups.

4. 5,000 − 2,583

5. 8,259 − 3,716

6. 2,081 − 1,733

7.

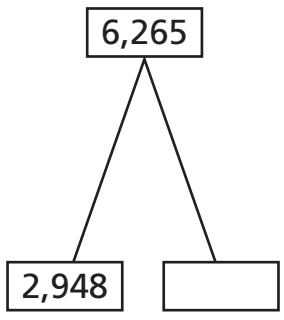

Stretch Your Thinking What is the unknown number in this break-apart drawing? List all the addition and subtraction problems for the drawing.

_____

_____

_____

© Houghton Mifflin Harcourt Publishing Company

1-11 Homework

Name _____ Date _____

Subtract.

1. 71,824 − 36,739

2. 960,739 − 894,045

3. 665,717 − 82,824

4. 372,608 − 57,425

5. 597,603 − 404,980

6. 614,702 − 539,508

7. 724,359 − 99,068

8. 394,280 − 56,473

In an experiment, a scientist counted how many bacteria grew in several labeled dishes. The table shows how many bacteria were in each dish.

Dish	Number of Bacteria
A	682,169
B	694,154
C	57,026
D	150,895
E	207,121

Solve. Estimate to check. *Show your work.*

9. What was the difference between the greatest number of bacteria and the least number of bacteria?

_____

10. How many more bacteria were in dish A than in dish D?

_____

11. How many fewer bacteria were in dish E than in the combined dish C and dish D?

_____

© Houghton Mifflin Harcourt Publishing Company

1-11 Name _____ Date _____

Remembering

Write an equation that shows an estimate of each answer. Then write the exact answer.

1. 503 + 69 _____

2. 2,825 + 212 _____

3. 6,190 + 3,858 _____

Subtract. Show your new groups.

4.
$$\begin{array}{r} 8{,}760 \\ -\ 1{,}353 \\ \hline \end{array}$$

5.
$$\begin{array}{r} 6{,}000 \\ -\ 5{,}258 \\ \hline \end{array}$$

6.
$$\begin{array}{r} 5{,}060 \\ -\ 2{,}175 \\ \hline \end{array}$$

Subtract. Then use addition to check the subtraction. Show your work.

7. 6,355 − 891 = _____

Check: _____

8. 8,326 − 1,425 = _____

Check: _____

9. Stretch Your Thinking Write an addition word problem in which the estimated sum is 14,000.

_____

_____

_____

© Houghton Mifflin Harcourt Publishing Company

1-12 Homework

Name _____ Date _____

Solve each problem.

Show your work.

1. Mr. Chase is ordering 249 pencils, 600 sheets of paper, and 190 erasers. How many more sheets of paper than pencils and erasers altogether is Mr. Chase ordering?

_____

2. There were 623 people at the concert on Friday. On Saturday, 287 more people attended the concert than attended on Friday. How many people in all attended the concert on Friday and Saturday?

_____

Add or subtract.

3. 695 + 487

4. 8,452 − 5,938

5. 5,895 + 9,727

6. 49,527 − 26,088

7. 86,959 − 38,486

8. 39,458 + 98,712

9. 286,329 + 394,065

10. 708,623 − 421,882

11. 952,774 − 613,386

© Houghton Mifflin Harcourt Publishing Company

Name _____ Date _____

Remembering

Add or subtract.

1. 7,982
− 3,517

2. 600,000
− 399,410

3. 138,925
+ 47,316

Subtract. Then use addition to check the subtraction. Show your work.

4. 4,652 −1,593 = _____

Check: _____

5. 30,000 − 26,931 = _____

Check: _____

6. 896,581 − 355,274 = _____

Check: _____

Subtract.

7. 731,285 − 369,114 = _____

8. 645,803 − 52,196 = _____

9. Stretch Your Thinking Write a two-step problem in which the answer is 130.

_____

_____

_____

_____

© Houghton Mifflin Harcourt Publishing Company

1-13 Homework

Name _____ Date _____

Add or subtract.

1. 12,673 − 9,717 = _____ **2.** 8,406 + 45,286 = _____ **3.** 2,601 − 1,437 = _____

Answer each question about the information in the table.

Area of the Countries of Central America

Country	Area (square miles)
Belize	8,867
Costa Rica	19,730
El Salvador	8,124
Guatemala	42,042
Honduras	43,278
Nicaragua	49,998
Panama	30,193

4. What is the total area of Guatemala and Honduras? *Show your work.*

_____

5. Which two countries have the least area? What is the sum of their areas?

_____

6. Which is greater: the area of Nicaragua or the total area of Costa Rica and Panama?

_____

7. How much greater is the area of Honduras than the area of Guatemala?

_____

© Houghton Mifflin Harcourt Publishing Company

 Name _____ Date _____

Remembering

Subtract. Then use addition to check the subtraction.

1. 1,500 − 705 = _____

Check: _____

2. 9,523 − 8,756 = _____

Check: _____

The table shows how many fans attended a team's baseball games at the start of the season. Solve. Estimate to check.

Game	Fans
1	68,391
2	42,908
3	9,926
4	35,317
5	46,198

3. How many fewer people attended Game 4 than Game 5?

_____

_____

4. What was the difference between the greatest number of fans and the least number at a game?

_____

_____

Add or subtract.

5.
$$\begin{array}{r} 7{,}452 \\ +\ 3{,}801 \\ \hline \end{array}$$

6.
$$\begin{array}{r} 2{,}155 \\ +\ 5{,}890 \\ \hline \end{array}$$

7.
$$\begin{array}{r} 293{,}635 \\ -\ 178{,}098 \\ \hline \end{array}$$

8. Stretch Your Thinking The equation $32{,}904 + m = 61{,}381$ shows that the number of females plus the number of males, m, living in a certain city equals the total population. Write a subtraction equation that represents the same situation. How many males live in this city?

_____

_____

© Houghton Mifflin Harcourt Publishing Company

1-14 Homework

Name Date

Companies often use bar graphs to present information to the media or stockholders. Data may show how attendance or profits vary at different times of the year, or compare the successes of different divisions or quarters of the year.

1. Research attendance numbers for your favorite amusement park, sporting team, or movie during five different periods of time. Complete the table with your information.

2. Use the grid below to graph the data in your table.

© Houghton Mifflin Harcourt Publishing Company

Name _____ Date _____

Remembering

Subtract.

1. 958,299 − 63,419 = _____

2. 9,523 − 8,756 = _____

Add or subtract.

3.
$$\begin{array}{r} 5{,}191 \\ +\ \ 273 \\ \hline \end{array}$$

4.
$$\begin{array}{r} 13{,}687 \\ +\ 25{,}137 \\ \hline \end{array}$$

5.
$$\begin{array}{r} 758{,}194 \\ -\ \ 6{,}029 \\ \hline \end{array}$$

Answer each question about the information in the table.

6. What is the total number of miles the trucker drove in the last 2 years?

_____

7. Which is greater, the increase in miles driven between 1998 and 1999 or between 1999 and 2000? What is that increase?

_____

Miles Driven by a Trucker

Year	Miles
1998	75,288
1999	117,391
2000	126,304
2001	87,192
2002	94,386

8. Stretch Your Thinking Look at the trucking data in the table for Exercises 6 and 7. How would you round the data to make a bar graph? What scale would you use?

_____

_____

© Houghton Mifflin Harcourt Publishing Company

2-1 Homework

Name _____ Date _____

1.

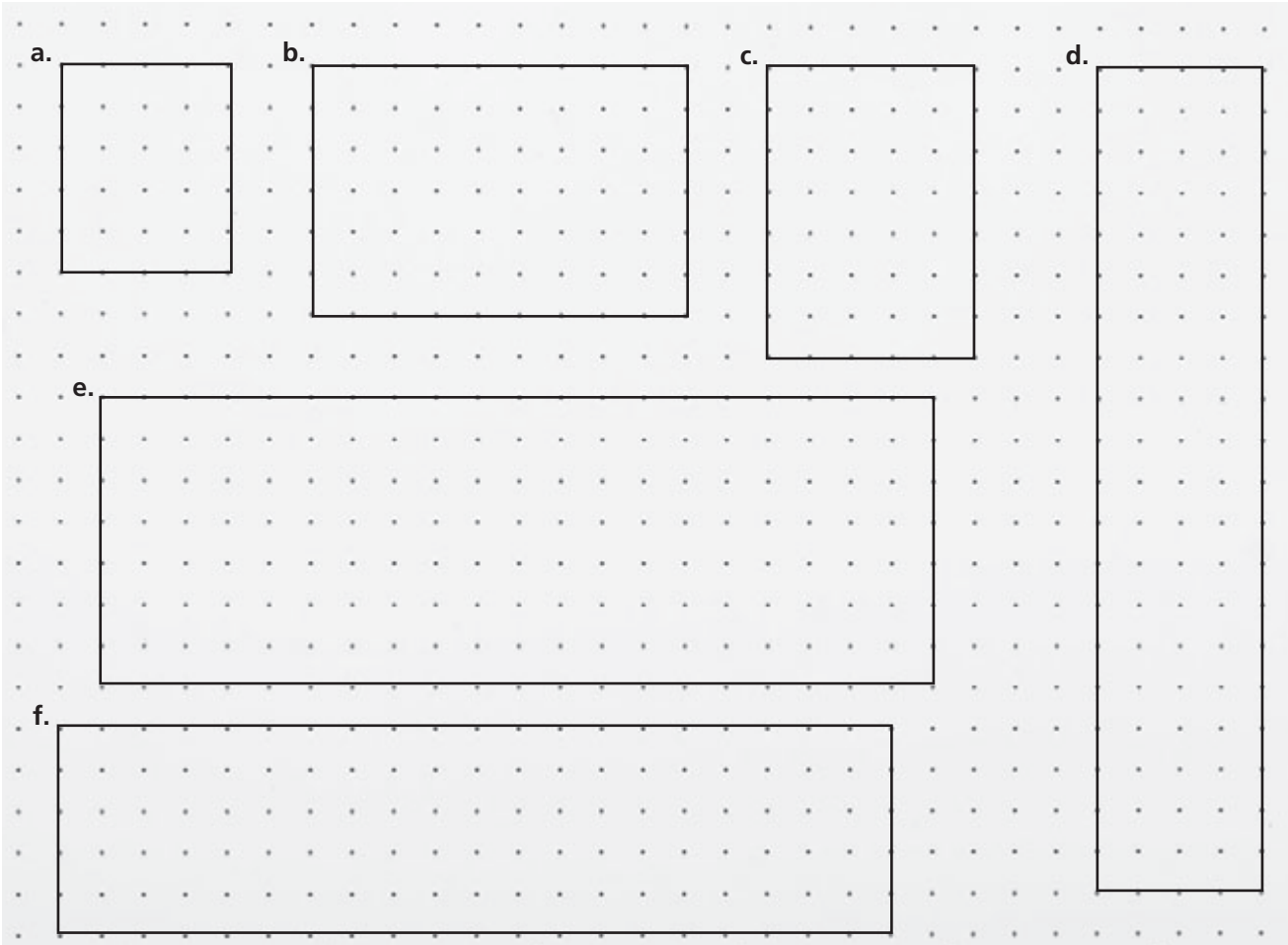

Label the sides of each rectangle.

2. Write the equation representing the area of each rectangle shown above.

a. _____ **b.** _____ **c.** _____

d. _____ **e.** _____ **f.** _____

Find the area (in square units) of a rectangle with the given dimensions.

3. 3×5 _____ **4.** 3×50 _____ **5.** 30×5 _____

© Houghton Mifflin Harcourt Publishing Company

Name _____ Date _____

Remembering

Read and write each number in expanded form.

1. 71 _____

2. 298 _____

3. 5,627 _____

4. 3,054 _____

Read and write each number in standard form.

5. 500 + 80 + 3

_____

6. 9,000 + 200 + 40 + 1

_____

7. eight hundred seventeen

_____

8. one thousand, six hundred forty-six

_____

Read and write each number in word form.

9. 90 + 7 _____

10. 300 + 10 + 2 _____

11. 4,000 + 100 + 80 + 5 _____

12. 8,000 + 700 + 6 _____

13.

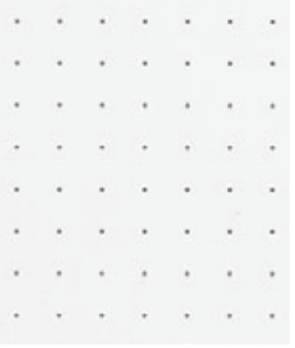

Stretch Your Thinking Emmy planted onion bulbs in her backyard garden, giving each bulb one square foot of space. She arranged the onion bulbs in a rectangular array of 4 rows with 5 in each row. Make a sketch of Emmy's onion patch. How many onion bulbs did she plant? What is the area of the onion patch? Identify three other rectangular arrangements Emmy could have used to plant these onion bulbs.

_____

_____

_____

_____

_____

© Houghton Mifflin Harcourt Publishing Company

Name _____ Date _____

Solve each problem.

1. 10 × _____ = 3 tens

2. 10 × 6 tens = _____

Follow the directions.

3.

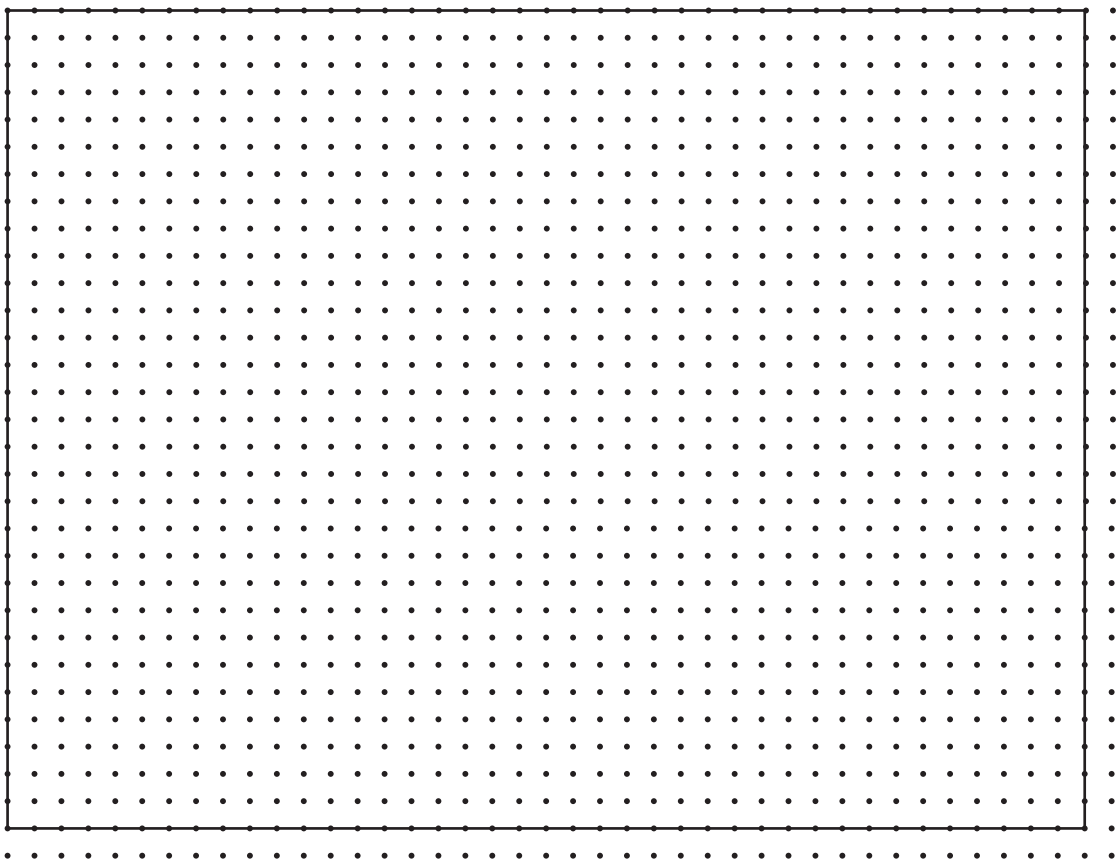

Divide the 30 × 40 rectangle into 10-by-10 squares of 100 to help find the area.

4. Complete the steps to factor the tens.

30 × 40 = (_____ × 10) × (_____ × 10)

= (_____ × _____) × (10 × 10)

= _____ × 100

= _____

5. What is the area of the 30 × 40 rectangle, in square units?

_____

© Houghton Mifflin Harcourt Publishing Company

Name _____ Date _____

Remembering

Write the number of thousands and the number of hundreds in each number.

1. 4,672

_____ thousands

_____ hundreds

2. 1,023

_____ thousands

_____ hundreds

3. 610

_____ thousands

_____ hundreds

Read and write each number in expanded form.

4. twenty-five thousand, three hundred fifty-one

_____

5. five hundred six thousand, five hundred ninety-eight

_____

6. nine hundred thirteen thousand, eight hundred twenty-seven

_____

Find the area (in square units) of a rectangle with the given dimensions.

7. 4×6 _____

8. 4×60 _____

9. 9×2 _____

10. 90×2 _____

11. 3×7 _____

12. 70×3 _____

13. Stretch Your Thinking Li is using place value to multiply 90×30.

$$\begin{aligned} 90 \times 30 &= (9 \times 10) \times (3 \times 10) \\ &= (9 \times 3) \times (10 \times 10) \\ &= 27 \times 10 \\ &= 270 \end{aligned}$$

Is Li's answer correct? Explain.

_____

_____

© Houghton Mifflin Harcourt Publishing Company

2-3 Homework

Name _____ Date _____

Find each product by factoring the tens. Draw rectangles if you need to.

1. 6×2, 6×20, and 6×200

_____

_____

2. 4×8, 4×80, and 4×800

_____

_____

3. 5×5, 5×50, and 5×500

_____

_____

4. 5×9, 50×9, and 500×9

_____

_____

5. 6×5, 60×5, and 60×50

_____

_____

6. 7×6, 70×6, and 70×60

_____

_____

On a sheet of grid paper, draw two different arrays of connected squares for each total. Label the sides and write the multiplication equation for each of your arrays.

7. 18 squares

_____

_____

8. 20 squares

_____

_____

9. 24 squares

_____

_____

© Houghton Mifflin Harcourt Publishing Company

Name _____ Date _____

Remembering

Add or subtract.

1. 2,728
+ 7,245

2. 83,054
+ 1,496

3. 27,300
− 9,638

Use any method to add.

4. 4,335
+ 2,694

5. 3,806
+ 8,129

6. 6,401
+ 7,763

7. 9,826
+ 8,531

Solve each problem.

8. 10 × _____ = 6 tens

9. 10 × 9 = _____

10. _____ × 10 = 2 tens

11. _____ × 10 = 5 tens

12. 10 × 4 tens = _____

13. 10 × _____ = 7 hundreds

14. 10 × _____ = 8 tens

15. _____ × 10 = 3 tens

16. Stretch Your Thinking Lucas says that since 40 × 70 and 60 × 50 both have factors with a total of two zeros, they will both have products with a total of two zeros. Is he correct? Explain.

_____

_____

_____

© Houghton Mifflin Harcourt Publishing Company

2-4 Homework

Name _____ Date _____

Draw a rectangle. Find the tens product, the ones product, and the total product. The first one is done for you.

1. 5 × 39

39 = 30 + 9

5	5 x 30 = 150	5 x 9 = 45

150
+ 45
195

2. 7 × 32

3. 9 × 54

4. 3 × 47

Solve each problem. *Show your work.*

5. Maria's flower garden is 14 feet long and 3 feet wide. How many square feet is her garden?

_____

6. Maria planted 15 trays of flowers. Each tray had 6 flowers in it. How many flowers did she plant?

_____

7. Write and solve a multiplication word problem about your family.

_____

_____

_____

_____

_____

© Houghton Mifflin Harcourt Publishing Company

2-4 Name _____ Date _____

Remembering

Round each number to the nearest hundred.

1. 283 _____ **2.** 729 _____ **3.** 954 _____

Round each number to the nearest thousand.

4. 4,092 _____ **5.** 6,550 _____ **6.** 5,381 _____

Compare using >, <, or =.

7. 92,800 _____ 92,830 **8.** 165,000 _____ 156,000

9. 478,390 _____ 478,390 **10.** 736,218 _____ 89,479

Find each product by factoring the tens. Draw rectangles if you need to.

11. 3 × 2, 3 × 20, and 3 × 200

_____

_____

12. 7 × 3, 7 × 30, and 7 × 300

_____

_____

13.

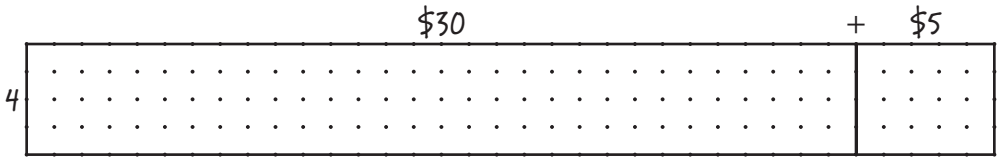

Stretch Your Thinking Write a word problem that could be solved using the rectangle model shown. Then solve the problem by finding the tens product, the ones product, and the total product.

_____

_____

_____

© Houghton Mifflin Harcourt Publishing Company

2-5 Homework

Name _____ Date _____

Estimate each product. Solve to check your estimate.

1. 4×26

_____

_____

2. 5×63

_____

_____

3. 7×95

_____

_____

4. 4×84

_____

_____

5. 2×92

_____

_____

6. 3×76

_____

_____

Estimate the answers. Then solve each problem. *Show your work.*

7. The Bicycling Club is participating in a cycling event. There are 65 teams registered for the event. Each team has a total of 8 cyclists. How many cyclists will participate in the event?

_____

8. The theater group is making costumes for their play. There are 9 costume changes for each of the 23 performers. How many costumes does the theater group need?

_____

9. The town library shows 6 different books each day in the display case. The library is open 27 days in one month. How many books does the library need for the display?

_____

Write and solve a multiplication word problem.

10. _____

_____

_____

_____

© Houghton Mifflin Harcourt Publishing Company

Name _____ Date _____

Remembering

Estimate each sum. Then solve to check your estimate.

1. 288 + 609 _____

Solve. *Show your work.*

2. During one weekend, a museum had 7,850 visitors on Saturday and 5,759 visitors on Sunday.

About how many visitors were there that weekend?

_____

Exactly how many visitors were there that weekend?

_____

Draw a rectangle model. Find the tens product, the ones product, and the total product.

3. 7 × 42

4. 5 × 67

5. Stretch Your Thinking Marcia says she can use *rounding* to find the *exact* product of 6 × 75. She says that since 75 is halfway between 7 tens and 8 tens, the exact product of 6 × 75 must be halfway between 6 × 70 and 6 × 80. Is she correct? Explain.

_____

_____

_____

_____

_____

_____

© Houghton Mifflin Harcourt Publishing Company

2-6 Homework

Name _____ Date _____

Use the Place Value Sections Method to solve the problem. Complete the steps.

1. 9 × 86 _____

86 = 80 + 6

9 | ____ × ____ = _____ | ____ × ____ = ____ | 9

+ _____

Use the Expanded Notation Method to solve the problem. Complete the steps.

2. 4 × 67 _____

67 = 60 + 7

4 | | | 4

67 = _____ + _____

× 4 = _____

_____ × _____ = _____

_____ × _____ = _____

_____

Use any method to solve. Draw a rectangular model to represent the problem.

Show your work.

3. Natalia read her new book for 45 minutes each day for one week. How many minutes did she read after 7 days?

_____

© Houghton Mifflin Harcourt Publishing Company

2-6 Name _____ Date _____

Remembering

The table shows the approximate height of the world's five tallest mountain peaks. Use the data in the table to help answer the following questions.

Mountain	Height (in feet)
Everest	29,035
K2	28,250
Kangchenjunga	28,169
Lhotse	27,940
Makalu	27,766

1. How tall are the two tallest mountain peaks combined?

_____

2. Which two mountain peaks combined are 56,190 feet tall?

_____

Subtract.

3. 586,720 − 293,415 = _____

4. 917,336 − 904,582 = _____

Estimate each product. Solve to check your estimate.

5. 5 × 39

_____

_____

6. 6 × 64

_____

_____

7. 9 × 23

_____

_____

8. 7 × 48

_____

_____

9. Stretch Your Thinking Explain how the Expanded Notation Method is used to multiply 82 × 3.

_____

_____

_____

_____

_____

© Houghton Mifflin Harcourt Publishing Company

2-7 Homework

Name _____ Date _____

Use the Algebraic Notation Method to solve each problem. Complete the steps.

1. 7 · 53 _____

53 = _____ + _____

_____

$7 \cdot 53 =$ _____ · (_____ + _____)

$= 350 + 21$

$= 371$

2. 4 · 38 _____

_____ _____ + _____

_____

$4 \cdot 38 =$ _____ · (_____ + _____)

= _____ + _____

= _____

Draw an area model and use the Algebraic Notation Method to solve the problem.

Show your work.

3. Mr. Henderson needs to get plywood to build his flatbed trailer. The flatbed is 8 feet by 45 feet. What is the area of the flatbed Mr. Henderson needs to cover with plywood?

_____

© Houghton Mifflin Harcourt Publishing Company

Name _____ Date _____

Remembering

Subtract. Show your new groups.

1. 4,000
− 1,946

2. 8,441
− 7,395

3. 9,340
− 8,614

4. 1,587
− 1,200

5. 6,193
− 3,295

6. 4,006
− 2,631

Use the Expanded Notation Method to solve the problem. Complete the steps.

7. 5 × 68 _____

8. Stretch Your Thinking Jenna made 6 bracelets using 32 beads each. Kayla made 7 bracelets using 29 beads each. Who used more beads? Use the Distributive Property to solve the problem.

_____

_____

_____

_____

_____

_____

© Houghton Mifflin Harcourt Publishing Company

2-8 Name _____ Date _____

Homework

Use any method to solve. Sketch a rectangle model, if you need to.

1. 7×62 _____

2. 6×63 _____

3. 6×82 _____

4. 57×7 _____

5. 5×76 _____

6. 4×65 _____

7. 7×83 _____

8. 36×9 _____

9. 27×8 _____

Solve each problem. *Show your work.*

10. 94 people are sitting down to a fancy six-course meal. The first course is soup, which only needs a spoon. The rest of the courses each need fresh forks. How many forks will be used?

_____

11. Leo uses plastic letters to make signs. A chain store asks Leo to put signs in front of their 63 stores that say "SALE: HALF PRICE ON ALL DRESSES." How many plastic "S" letters will Leo need?

_____

© Houghton Mifflin Harcourt Publishing Company

Name _____ Date _____

Remembering

Subtract. Then use addition to check the subtraction.
Show your work.

1. 6,459 − 921 = _____

Check: _____

2. 5,603 − 3,284 = _____

Check: _____

3. 7,863 − 2,734 = _____

Check: _____

4. 9,582 − 1,447 = _____

Check: _____

Use the Algebraic Notation Method to solve each problem.
Complete the steps.

5. 4 · 93 _____

6. 3 · 78 _____

7. Stretch Your Thinking Xander says that the Place Value Sections Method, the Expanded Notation Method, and the Algebraic Notation Method of multiplying a one-digit number by a two-digit number are pretty much the same. Do you agree or disagree? Explain.

_____

_____

_____

_____

_____

_____

© Houghton Mifflin Harcourt Publishing Company

2-9 Homework

Name _____ Date _____

Solve, using any numerical method. Use rounding and estimating to see if your answer makes sense.

1. 35×9

2. 79×5

3. 56×3

4. 94×2

5. 68×4

6. 27×8

7. 82×6

8. 43×7

Solve each problem. *Show your work.*

9. Describe how you solved one of the exercises above. Write at least two sentences.

_____

_____

_____

_____

_____

10. Mariko wrote the full alphabet (26 letters) 9 times. How many letters did she write?

_____

11. Alan has 17 packs of bulletin-board cutouts. Each one contains 9 shapes. How many shapes does he have altogether?

_____

© Houghton Mifflin Harcourt Publishing Company

2-9 Name _____ Date _____

Remembering

Add or subtract.

1. 6,095 + 2,382

2. 53,894 − 12,914

3. 629,137 − 508,978

Solve each problem. *Show your work.*

4. During the first half of a college basketball game, 24,196 people entered the athletic center. During the second half, 2,914 people left and 4,819 people entered. How many people were in the athletic center at the end of the game?

_____

5. Miles had three sets of building blocks. His first set had 491 pieces. His second set had 624 pieces. Miles combined his three sets for a total of 1,374 pieces. How many pieces had been in his third set?

_____

Use any method to solve. Sketch a rectangle model if you need to.

6. 6 × 23 _____

7. 8 × 44 _____

8. 3 × 95 _____

9. Stretch Your Thinking A bookcase has 3 shelves with 38 books each and 4 shelves with 29 books each. How many books are in the bookcase? Use any method to solve. Show your work.

_____

© Houghton Mifflin Harcourt Publishing Company

2-10 Homework

Name _____ Date _____

Sketch rectangles and solve by any method that relates to your sketch.

1. 3 × 687 _____

2. 8 × 572 _____

3. 5 × 919 _____

4. 6 × 458 _____

5. A parking garage charges $5 per vehicle to park. The garage has 327 spaces for vehicles. If the garage is full, how much money does garage make?

Show your work.

_____

6. Susie's car can go about 342 miles on one tank of gasoline. She has filled her tank 4 times this month. About how many miles did Susie travel this month?

_____

7. Zach filled his albums with 134 pages of trading cards. Each page holds 9 trading cards. How many trading cards does Zach have in his albums?

_____

8. Write and solve a multiplication word problem involving a three-digit number.

_____

_____

_____

© Houghton Mifflin Harcourt Publishing Company

Name _____ Date _____

Remembering

Answer each question about the information in the table.

1. What is the combined population of Midborough and Bigville?

_____

2. How many more people live in Superburg than in Smalltown?

_____

Population of Five Cities	
Smalltown	38,346
Midborough	49,725
Centervale	79,086
Bigville	123,267
Superburg	184,903

Use any method to solve. Sketch a rectangle model, if you need to.

3. $3 \times 91 =$ _____ **4.** $7 \times 65 =$ _____ **5.** $6 \times 84 =$ _____

Solve using any numerical method. Use rounding and estimating to see if your answer makes sense.

6. $\begin{array}{r} 45 \\ \times\ 7 \\ \hline \end{array}$ **7.** $\begin{array}{r} 28 \\ \times\ 9 \\ \hline \end{array}$ **8.** $\begin{array}{r} 81 \\ \times\ 7 \\ \hline \end{array}$ **9.** $\begin{array}{r} 56 \\ \times\ 3 \\ \hline \end{array}$

10. Stretch Your Thinking Whether using the Place Value Sections Method, the Expanded Notation Method, or the Algebraic Notation Method, the same basic steps can be used to multiply a one-digit number by a three-digit number. Put these steps in order by numbering 1 through 3.

_____ Add the partial products.

_____ Write the three-digit number in expanded form.

_____ Multiply the one-digit number by each of the values in expanded form.

© Houghton Mifflin Harcourt Publishing Company

2-11 Homework

Name _____ Date _____

Cross out the extra numerical information and solve.

Show your work.

1. A gymnastic meet is 2 hours long. It has 8 competitors and each competes in 4 events. How many events will be scored?

_____

2. George makes $20 doing lawn work for 4 hours each week. He wants to buy a $2,500 used car from his grandmother. He has been saving this money for 30 weeks. How much has he saved?

_____

Tell what additional information is needed to solve the problem.

3. Michelle is saving $20 each week for the bike of her dreams. How long until she can purchase her bike?

_____

4. A teacher sees a sale on packages of pencils. She wants to give each of her students a pencil. How many packages should she buy?

_____

Solve each problem and label your answer. Write hidden questions if you need to.

5. There are 18 windows on each side of a rectangular building. It takes the window washer 3 minutes to wash each window. How many minutes will it take to finish the job?

_____

6. The school office prints a newsletter every month that uses 2 pieces of paper. They make 35 copies for each room. How many pieces of paper do they need to print copies for 10 rooms?

_____

© Houghton Mifflin Harcourt Publishing Company

2-11 Name _____ Date _____

Remembering

Add or subtract.

1. 5,900
− 1,386

2. 54,371
+ 12,703

3. 800,000
− 753,192

Solve using any numerical method. Use rounding and estimating to check your work.

4. 83
× 5

5. 36
× 2

6. 94
× 6

7. 44
× 8

Draw a rectangle model. Solve using any method that relates to the model.

8. 6 × 358 = _____

9. 4 × 692 = _____

10. Stretch Your Thinking Write a word problem that involves multiplication and addition. Include extra numerical information. Solve the problem, showing your work.

_____

_____

_____

_____

_____

_____

_____

© Houghton Mifflin Harcourt Publishing Company

2-12 Homework

Name _____ Date _____

Sketch an area model for each exercise. Then find the product.

1. 74 × 92 _____

2. 65 × 37 _____

3. 55 × 84 _____

4. 49 × 63 _____

5. 34 × 52 _____

6. 24 × 91 _____

7. Write a word problem for one exercise above.

_____

_____

_____

_____

_____

_____

_____

_____

_____

_____

_____

© Houghton Mifflin Harcourt Publishing Company

2-12 Name _____ Date _____

Remembering

What is 851,632 rounded to the nearest:

1. hundred? _____

2. thousand? _____

3. ten thousand? _____

4. hundred thousand? _____

Compare using >, <, or =.

5. 58,320 ◯ 58,320

6. 642,810 ◯ 64,281

7. 427,900 ◯ 428,000

8. 71,253 ◯ 409,135

Draw a rectangle model. Solve using any method that relates to the model.

9. $6 \times 358 =$ _____

10. $4 \times 692 =$ _____

Tell what additional information is needed to solve the problem.

11. Rosalina knitted 8 scarves for gifts. She used 38 feet of yarn for each scarf. How much did Rosalina spend on the yarn?

_____

12. **Stretch Your Thinking** How many smaller rectangles are there in an area model that represents 27×83? Why? What are their dimensions?

_____

_____

_____

_____

_____

© Houghton Mifflin Harcourt Publishing Company

2-13 Homework

Name _____ Date _____

Multiply using any method. If you use an area model to multiply, show your sketch.

1. 45 × 79 _____

2. 88 × 29 _____

3. 74 × 57 _____

4. 84 × 68 _____

Mr. Gomez's class is learning about multiplication. The class wants to see what multiplications they can find in their school. Solve each problem.

5. The class counts 37 tiles across the front of their room and 64 tiles down one side. How many floor tiles are in their classroom?

_____

6. The back of their classroom is a brick wall. Down one side, they count 26 rows of bricks. Across the bottom, they count 29 bricks. How many bricks make up the wall?

_____

7. In the school, there are 3 classrooms for each grade: kindergarten, 1, 2, 3, 4, 5, and 6. Each classroom has 32 lockers. How many lockers are there in the school building?

_____

8. The school auditorium has 69 rows of seats. Each row has 48 seats across. If 6,000 people want to see the school talent show, how many times do the students have to do the show?

_____

Write two multiplication word problems of your own. Then solve each problem.

9. _____

_____

_____

_____

_____

10. _____

_____

_____

_____

_____

© Houghton Mifflin Harcourt Publishing Company

2-13 Name _____ Date _____

Remembering

Estimate each sum. Then solve to check your estimate.

1. 289 + 503 _____

2. 4,199 + 684 _____

3. 8,128 + 895 _____

Cross out the extra numerical information and solve. *Show your work.*

4. Marlene is making 4 batches of muffins for her drama party. Each batch requires 2 cups of flour and makes 24 muffins. How many muffins will Marlene have for the party?

_____

5. One pack of batteries costs $6 and contains 9 batteries. Trevor bought 3 packs of batteries. How much did Trevor spend on batteries?

_____

Sketch an area model for each exercise. Then find the product.

6. 54 × 38 _____

7. 49 × 75 _____

8. Stretch Your Thinking Jackson used the Shortcut Method to multiply 84 × 37. Did he do it correctly? Explain.

_____

_____

_____

_____

_____

$$\begin{array}{r} {\scriptstyle 1} \\ {\scriptstyle 2} \\ 84 \\ \times\ 37 \\ \hline 588 \\ +\ 252 \\ \hline 840 \end{array}$$

© Houghton Mifflin Harcourt Publishing Company

2-14

Homework

Name _____ Date _____

Solve each multiplication problem using any method. Use rounding and estimation to check your work.

1. 45 × 61 _____

2. 24 × 56 _____

3. 83 × 27 _____

4. 39 × 48 _____

5. 36 × 96 _____

6. 63 × 87 _____

7. 58 × 79 _____

8. 15 × 92 _____

9. 33 × 43 _____

10. 76 × 29 _____

11. 69 × 63 _____

12. 84 × 23 _____

© Houghton Mifflin Harcourt Publishing Company

Name _____ Date _____

Remembering

Subtract. Then use addition to check the subtraction. Show your work.

1. 8,960 − 1,238 = _____

Check: _____

2. 5,418 − 5,269 = _____

Check: _____

Sketch an area model for each exercise. Then find the product.

3. 28 × 94 _____

4. 63 × 88 _____

Use any method to solve. Sketch an area model if you need to.

5. 66 × 24 _____

6. 27 × 83 _____

7. 79 × 35 _____

8. Stretch Your Thinking Kia is printing packets of information. There are 23 pages in a packet, and she needs enough copies for 52 people. Each package of paper contains 200 sheets. She estimates she needs 5 packages of paper to print the packets. Will she have enough paper? Explain.

_____

_____

_____

_____

_____

© Houghton Mifflin Harcourt Publishing Company

2-15 Homework

Name _____ Date _____

Solve using any method and show your work.
Check your work with estimation.

1. 55 × 64 _____

2. 42 × 67 _____

3. 59 × 32 _____

4. 78 × 44 _____

5. 62 × 23 _____

6. 53 × 28 _____

7. 71 × 35 _____

8. 22 × 66 _____

Solve. *Show your work.*

9. Keesha walks 12 blocks to school every day. One day, she counts 88 sidewalk squares in one block. If each block has the same number of sidewalk squares, how many squares does Keesha walk on as she walks *to* and *from* school each day?

_____

10. The Card Collector's Club is having a meeting. Each member brings 25 sports cards to show and trade. If 35 members attend, how many cards do they bring altogether?

_____

11. On a separate sheet of paper, write and solve your own multiplication word problem.

_____

© Houghton Mifflin Harcourt Publishing Company

Name _____ Date _____

Remembering

Add or subtract.

1. 4,659
+ 2,047

2. 9,380
+ 1,599

3. 248,266
− 147,852

Use any method to solve. Sketch an area model if you need to.

4. 26 × 18 _____

5. 35 × 64 _____

6. 82 × 73 _____

7. 91 × 23 _____

Solve using any method. Use rounding and estimation to check your work.

8. 17 × 44 _____

9. 62 × 74 _____

10. 53 × 89 _____

11. 32 × 96 _____

12. Stretch Your Thinking Greyson is planning to lay a brick driveway which will be made up of 84 rows of 14 bricks per row. He will also lay a backyard patio with 25 rows of 31 bricks per row. How many pallets of bricks should Greyson order if each pallet has 1,000 bricks? Show your work.

_____

_____

_____

_____

_____

© Houghton Mifflin Harcourt Publishing Company

2-16 Homework

Name _____ Date _____

Sketch a rectangle for each problem and solve using any method that relates to your sketch.

1. 8 × 6,000

_____

2. 6 × 3,542

_____

3. 7 × 3,124

_____

4. 5 × 7,864

_____

Show your work

5. A school is participating in a pull tab program to raise money for a local organization. The school puts 1,295 pull tabs in each bag. The school has 7 bags of pull tabs. How many pull tabs has the school collected?

_____

6. A dance company has scheduled 4 performances at a theater. The theater has 2,763 seats. Every ticket has been sold for each of the performances. How many tickets were sold in all?

_____

7. An amusement park has about 3,600 visitors each day. About how many visitors does the amusement park have in one week?

_____

© Houghton Mifflin Harcourt Publishing Company

Name _____ Date _____

Remembering

Add or subtract.

1. 23,152
− 10,894

2. 308,000
− 175,296

3. 827,381
+ 154,338

Solve each multiplication problem using any method. Use rounding and estimation to check your work.

4. 21 × 36 _____

5. 48 × 16 _____

6. 53 × 99 _____

7. 64 × 72 _____

Solve using any method and show your work. Check your work with estimation.

8. 45 × 91 _____

9. 26 × 33 _____

10. 47 × 52 _____

11. 87 × 14 _____

12. Stretch Your Thinking Lily says that 4 × 7,000 has the same product as 7 × 4,000. Is she correct? Explain using the Associative Property of Multiplication.

_____

_____

_____

_____

© Houghton Mifflin Harcourt Publishing Company

2-17 Name _____ Date _____

Homework

On a separate sheet of paper, sketch a rectangle for each problem and solve using any method. Round and estimate to check your answer.

1. 5 × 4,751 _____

2. 7 × 6,000 _____

3. 6 × 5,214 _____

4. 8 × 3,867 _____

5. Describe the steps you used for one of your solutions to Exercises 1–4.

_____

_____

A fourth grade class is counting the supplies in the school's art closet. Help them to finish their count.

Show your work.

6. They have 6 rolls of white craft paper. The paper on the rolls is 1,275 feet long. How many feet of craft paper do they have altogether?

_____

7. They counted 592 boxes of color pencils and 468 boxes of markers. If each box holds 8 pencils or markers, how many color pencils and markers do they have altogether?

_____

8. They found 9 boxes of glass beads. There are 1,376 beads per box. How many glass beads do they have in all?

_____

9. They found 7 cases of sketching paper. If each case has 2,500 sheets of paper, how many sheets of sketching paper do they have in all?

_____

© Houghton Mifflin Harcourt Publishing Company

Name _____ Date _____

Remembering

Add or subtract.

1. 82,905
− 81,927

2. 53,742
+ 93,587

3. 400,000
− 162,947

Solve.

Show your work.

4. Marta bought 18 sheets of stickers for her sticker album. Each sheet contained 32 stickers. How many stickers did Marta buy for her sticker album?

_____

Draw a rectangle model. Solve using any method that relates to the model.

5. 3 × 2,816 _____

6. 7 × 1,578 _____

7. Stretch Your Thinking Zoe rounded 6 × 8,493 to 6 × 8,000. Andrew rounded 6 × 8,493 to 6 × 9,000. Who will have an estimate closer to the actual product? How do you know? Explain another way to estimate 6 × 8,493 that would give a better estimate.

_____

_____

_____

_____

_____

_____

_____

_____

© Houghton Mifflin Harcourt Publishing Company

2-18 Name _____ Date _____

Homework

Solve using any method and show your work. Check your work with estimation.

1. 6×88

_____

2. 62×32

_____

3. $3 \times 3{,}719$

_____

4. $\begin{array}{r} 63 \\ \times\ 4 \\ \hline \end{array}$

5. $\begin{array}{r} 523 \\ \times\ 8 \\ \hline \end{array}$

6. $\begin{array}{r} 39 \\ \times 19 \\ \hline \end{array}$

7. $\begin{array}{r} 84 \\ \times 47 \\ \hline \end{array}$

8. $\begin{array}{r} 2{,}858 \\ \times\ 9 \\ \hline \end{array}$

9. $\begin{array}{r} 541 \\ \times\ 6 \\ \hline \end{array}$

Solve.

10. Mr. Jackson goes on vacation for 22 days. He pays $17 each day he is gone for Holly's Home Service to get the mail, walk the dog, and water the plants. How much does Mr. Jackson pay Holly's Home Service for the time he is on vacation?

_____

11. A contractor needs to know the area of a sidewalk that is 2,381 feet long and 7 feet wide. What is the area of the sidewalk?

_____

© Houghton Mifflin Harcourt Publishing Company

Name _____ Date _____

Remembering

Add or subtract.

1. 38,560
+ 16,429

2. 272,311
− 164,838

3. 815,007
+ 174,399

Draw a rectangle model. Solve using any method that relates to the model.

4. 9 × 4,572 _____

5. 4 × 8,386 _____

A grocery store clerk is ordering produce for the month. Help him find how many snap peas and garlic bulbs are in his order.

Show your work.

6. He orders 4 crates of snap peas. Each crate contains 3,275 snap peas. How many snap peas is he ordering?

_____

7. He orders 9 boxes of garlic bulbs. Each box contains 1,930 bulbs of garlic. How many garlic bulbs is he ordering?

_____

8. Stretch Your Thinking A videographer earns $485 for every wedding he records and $18 for every extra copy of the video his customers order. How much money does the videographer earn in a summer during which he records 34 videos and has 87 orders for extra copies? Show your work.

_____

_____

_____

© Houghton Mifflin Harcourt Publishing Company

2-19 Homework

Name _____ Date _____

Solve using any method and show your work. Check your work with estimation.

1. 3×45

_____

2. 32×82

_____

3. $9 \times 2{,}477$

_____

4. $\begin{array}{r} 86 \\ \times\ 4 \\ \hline \end{array}$

5. $\begin{array}{r} 419 \\ \times\ 6 \\ \hline \end{array}$

6. $\begin{array}{r} 76 \\ \times\ 39 \\ \hline \end{array}$

7. $\begin{array}{r} 23 \\ \times\ 95 \\ \hline \end{array}$

8. $\begin{array}{r} 6{,}965 \\ \times\ 8 \\ \hline \end{array}$

9. $\begin{array}{r} 746 \\ \times\ 5 \\ \hline \end{array}$

Solve.

10. Simon makes an array that is 47 units wide and 33 units long. What is the area of Simon's array?

_____

11. A farmer plants vegetables in rows. He plants 36 rows of carrots with 13 carrot seeds in each row. How many carrot seeds did the farmer plant?

_____

© Houghton Mifflin Harcourt Publishing Company

2-19 Name _____ Date _____

Remembering

Add or subtract.

1. 563,902
− 153,884

2. 327,148
− 123,960

3. 650,295
+ 101,586

Sketch a rectangle model and solve using any method. Round and estimate to check your answer.

4. 6 × 3,916 _____

5. 7 × 2,843 _____

Solve using any method and show your work. Check your work with estimation.

6. 7 × 43 _____

7. 48 × 26 _____

8. 4,715 × 3 _____

9. 62
× 91

10. 849
× 6

11. 5,293
× 4

12. Stretch Your Thinking LaDonne has a budget of $240 for new school clothes. She needs at least two new shirts, two new pairs of pants, and one new pair of shoes. The shirts cost $18 each. The pants cost $32 each. The shoes cost $49 per pair. Plan two different combinations of numbers of shirts, pants, and shoes that LaDonne could buy within her budget. What is the total cost for each buying plan?

_____

_____

_____

© Houghton Mifflin Harcourt Publishing Company

3-1 Homework

Name _____ Date _____

Divide with remainders.

1. $5\overline{)29}$

2. $8\overline{)34}$

3. $9\overline{)75}$

4. $2\overline{)13}$

5. $4\overline{)39}$

6. $4\overline{)30}$

7. $7\overline{)45}$

8. $6\overline{)38}$

9. $5\overline{)39}$

10. $3\overline{)25}$

11. $4\overline{)31}$

12. $9\overline{)35}$

13. $4\overline{)27}$

14. $8\overline{)29}$

15. $7\overline{)22}$

16. $3\overline{)26}$

17. $6\overline{)37}$

18. $8\overline{)42}$

© Houghton Mifflin Harcourt Publishing Company

 Name _____ Date _____

Remembering

Write the number of thousands and the number of hundreds in each number.

1. 4,128
_____ thousands
_____ hundreds

2. 8,395
_____ thousands
_____ hundreds

3. 612
_____ thousands
_____ hundreds

Read and write each number in expanded form.

4. 94 _____

5. 752 _____

6. 3,576 _____

7. 8,109 _____

Read and write each number in standard form.

8. 200 + 30 + 7 _____

9. 5,000 + 800 + 60 _____

10. four hundred sixty-three
_____

11. eight thousand, one hundred ten
_____

Find the area (in square units) of a rectangle with the given dimensions.

12. 5 × 7 _____

13. 20 × 3 _____

14. 3 × 8 _____

15. 4 × 90 _____

16. 4 × 4 _____

17. 30 × 6 _____

18. Stretch Your Thinking Three vocabulary terms for division are shown in the division model. Use these terms to complete the multiplication sentence.

$$\text{divisor}\overline{)\text{dividend}}^{\text{quotient}}$$

_____ × _____ = _____

© Houghton Mifflin Harcourt Publishing Company

Name _____ Date _____

Solve. Use the Place Value Sections Method for division.

Charlie has 944 baseball cards in his collection. He places the cards in an album with exactly 4 cards on each page. How many pages does Charlie fill in his baseball card album? 236 pages

200 + 30 + 6 = 236 pages

4	944	144	24
	−800	−120	−24
	144	24	0

1. A hardware store has 834 planks of wood to deliver to 6 building sites. If each site gets the same number of planks, how many planks should each building site get? _____

__00 + __0 + __ = ____

Solve. Use the Expanded Notation Method for division.

2. A park planner is designing a rectangular butterfly garden. The plan is for the garden to have an area of 1,917 square feet. If the garden is 9 feet wide, how long is it? _____

3. A family drives 1,498 miles from Boston, Massachusetts to Miami, Florida. If they drive the same number of miles each day for 7 days, how many miles will they drive each day? _____

© Houghton Mifflin Harcourt Publishing Company

Name _____ Date _____

Remembering

Round each number to the nearest hundred.

1. 591 _____ **2.** 827 _____ **3.** 457 _____

Round each number to the nearest thousand.

4. 7,129 _____ **5.** 6,742 _____ **6.** 1,028 _____

Draw a rectangle. Find the tens product, the ones product, and the total product.

7. 4×29 **8.** 8×36

Divide with remainders.

9. $7\overline{)38}$ **10.** $4\overline{)29}$ **11.** $3\overline{)14}$

12. Stretch Your Thinking Divide 594 by 3 using the Place Value Sections Method and Expanded Notation Method. Explain how you can check your answer using multiplication.

___00 + ___0 + ___ = ___

3	594		

$3\overline{)594}$

_____

_____

_____

© Houghton Mifflin Harcourt Publishing Company

3-3

Homework

Name _____ Date _____

Solve. Use the Place Value Sections and the Expanded Notation Methods for division.

1. _0 + _ = ___

6	564	

6)564

2. _0 + _ = ___

7	245	

7)245

3. _,000 + _00 + _0 + _ = _____

5	9,675			

5)9,675

4. _,000 + _00 + _0 + _ = _____

4	9,536			

4)9,536

© Houghton Mifflin Harcourt Publishing Company

Name _____ Date _____

Remembering

Read and write each number in word form.

1. 73,894 _____

2. 220,508 _____

3. 1,000,000 _____

4. 915,007 _____

Estimate each product. Solve to check your estimate.

5. 6 × 42

_____

_____

6. 3 × 19

_____

_____

7. 5 × 78

_____

_____

Solve. Use the Place Value Sections Method and the Expanded Notation Method for division.

8. A ball pit at an entertainment center contains 2,120 balls. The balls are cleaned regularly by a machine which can hold a certain number of balls at once. If the machine must be run 8 times to clean all the balls, how many balls fit in the machine at one time?

_____

$8\overline{)2{,}120}$

___ 00 + ___ 0 + ___ = ____

8	2,120		

9. Stretch Your Thinking How many digits will be in the quotient of 588 divided by 6? Use place value to explain.

_____

_____

_____

© Houghton Mifflin Harcourt Publishing Company

3-4 Homework

Name _____ Date _____

Divide.

1. $6\overline{)2{,}142}$

2. $4\overline{)886}$

3. $8\overline{)576}$

4. $5\overline{)8{,}265}$

5. $3\overline{)795}$

6. $9\overline{)2{,}664}$

7. $6\overline{)259}$

8. $7\overline{)952}$

9. $3\overline{)7{,}459}$

Solve. *Show your work.*

10. For the school field day, students are divided into 5 same-size teams. Any extra students will serve as substitutes. If 243 students participate, how many students will be on each team? How many substitutes will there be?

_____

11. A fruit stand sells packages containing 1 peach, 1 pear, 1 apple, 1 banana, and 1 mango each. One week they sold a total of 395 pieces of fruit. How many packages did they sell?

_____

© Houghton Mifflin Harcourt Publishing Company

Name _____ Date _____

Remembering

Compare using >, <, or =.

1. 258,800 ◯ 258,700

2. 142,367 ◯ 342,367

Use the Algebraic Notation Method to solve the problem. Complete the steps.

3. 7 · 28 _____

Solve. Use the Place Value Sections and the Expanded Notation Methods for division.

4. ___ 00 + ___ 0 + ___ = _____

4)1,036

4	1,036		

5. Stretch Your Thinking Jenna divides 2,506 by 4. Explain the error in Jenna's solution. Then show the correct solution.

```
     604
4)2,506
 −2 4
     1
   − 0
     16
   − 16
      0
```

_____

_____

_____

_____

_____

_____

© Houghton Mifflin Harcourt Publishing Company

3-5 Homework

Name _____ Date _____

Use any method to solve.

1. $5\overline{)652}$

2. $4\overline{)940}$

3. $6\overline{)840}$

4. $7\overline{)942}$

5. $5\overline{)6{,}502}$

6. $6\overline{)8{,}370}$

7. $4\overline{)5{,}267}$

8. $8\overline{)9{,}161}$

Solve.

9. Joe had 145 peanuts in a bag. He fed all of the peanuts to the 5 squirrels that he saw. If each squirrel got the same number of peanuts, how many peanuts did each squirrel get?

_____

10. There were 1,148 students at Jefferson High School who wanted to go on a field trip. Since they could not all go at the same time, they went in 7 equal groups. How many students were in each group?

_____

11. A printing company has 1,080 ink cartridges to be packed in 9 shipping boxes. If each box holds the same number of cartridges, how many ink cartridges will be packed in each box?

_____

© Houghton Mifflin Harcourt Publishing Company

Name _____ Date _____

Remembering

The table shows the water surface area of each of the Great Lakes. Use the data in the table to answer the following questions.

1. What is the combined surface area of the two Great Lakes with the greatest surface area?

_____

2. Which is greater, the surface area of Lake Michigan or the sum of the surface areas of Lake Erie and Lake Ontario?

_____

Lake	Surface Area (square kilometers)
Erie	25,655
Huron	59,565
Michigan	57,753
Ontario	19,009
Superior	82,097

Use any method to solve. Sketch a rectangle model, if you need to.

3. 4×39 _____ **4.** 3×71 _____ **5.** 7×62 _____

Divide. Show your work.

6. $5\overline{)1{,}985}$ **7.** $6\overline{)253}$ **8.** $7\overline{)1{,}477}$

9. Stretch Your Thinking Which method do you prefer for division: the Place Value Sections Method, Expanded Notation Method, or Digit-by-Digit Method? Explain. Then solve $6{,}583 \div 4$ using your preferred method.

_____

_____

_____

© Houghton Mifflin Harcourt Publishing Company

3-6 Homework

Name _____ Date _____

Solve.

1. $3\overline{)21}$ $3\overline{)22}$ $3\overline{)23}$ $3\overline{)24}$ $3\overline{)25}$

2. $7\overline{)21}$ $7\overline{)22}$ $7\overline{)23}$ $7\overline{)24}$ $7\overline{)25}$

3. Describe how the repeating pattern in row 1 is different from the pattern in row 2. Explain why.

_____

_____

_____

Use any method to solve.

4. $9\overline{)2{,}359}$ **5.** $2\overline{)5{,}389}$ **6.** $4\overline{)1{,}648}$

7. $5\overline{)1{,}456}$ **8.** $8\overline{)2{,}506}$ **9.** $6\overline{)8{,}473}$

Solve. *Show your work.*

10. Mr. James arranged his collection of 861 baseball cards in 7 equal rows. How many cards were in each row?

_____

11. A shoe company has 9,728 pairs of shoes to be divided equally among 8 stores. How many pairs of shoes will each store get?

_____

© Houghton Mifflin Harcourt Publishing Company

Name _____ Date _____

Remembering

Write a number sentence that shows an estimate of each answer. Then write the exact answer.

1. 413 + 382 _____

2. 880 + 394 _____

3. 7,056 + 798 _____

Sketch rectangles and solve by any method that relates to your sketch.

4. 8 × 415 _____

5. 6 × 853 _____

Use any method to solve.

6. $7\overline{)325}$

7. $5\overline{)7{,}390}$

8. $6\overline{)9{,}329}$

9. Stretch Your Thinking Toby is choosing from two bead art projects. Project A uses equal numbers of red, black, and green beads totaling 825 beads. Project B uses equal numbers of black, blue, green, and yellow beads totaling 1,020 beads. Toby has 260 green beads and doesn't want to purchase more green beads. Explain which of the two bead projects Toby should choose.

_____

_____

_____

_____

_____

_____

© Houghton Mifflin Harcourt Publishing Company

3-7 Name Date

Homework

Solve.

1. $4\overline{)21}$ $4\overline{)22}$ $4\overline{)23}$ $4\overline{)24}$ $4\overline{)25}$

2. $6\overline{)21}$ $6\overline{)22}$ $6\overline{)23}$ $6\overline{)24}$ $6\overline{)25}$

3. Describe how the repeating pattern in row 1 is different from the pattern in row 2. Explain why.

_____

_____

Use any method to solve.

4. $8\overline{)6{,}726}$ **5.** $7\overline{)9{,}259}$ **6.** $3\overline{)1{,}504}$ **7.** $2\overline{)8{,}037}$

8. $9\overline{)3{,}385}$ **9.** $5\overline{)2{,}347}$ **10.** $6\overline{)9{,}003}$ **11.** $4\overline{)8{,}360}$

Solve.

12. Altogether, the members of an exercise club drink 840 bottles of water each month. Each member drinks 8 bottles. How many members are there?

_____

13. There are 7,623 pencils ready to be packaged in boxes at a factory. Each box holds 6 pencils. How many full boxes of pencils can be packaged?

_____

© Houghton Mifflin Harcourt Publishing Company

Name _____ Date _____

Remembering

Subtract. Show your new groups.

1. 5,267
− 1,390

2. 9,000
− 2,482

3. 6,129
− 5,773

Cross out the additional numerical information and solve. *Show your work.*

4. Rick is selling fresh-squeezed lemonade for $2 a serving. Rick makes each serving with 2 lemons and 4 tablespoons of sugar. If he sells 27 servings of lemonade, how much sugar does he use?

_____

5. An animal shelter receives 9 large bags of dog food every month for 14 years. Each bag weighs 55 pounds. How many pounds of dog food does the animal shelter receive each month?

_____

Solve using any method.

6. $3\overline{)452}$

7. $8\overline{)527}$

8. $4\overline{)3{,}693}$

9. Stretch Your Thinking What is the greatest remainder you could have with the divisor 3? With the divisor 8? With the divisor 5? Explain.

_____

_____

_____

_____

_____

© Houghton Mifflin Harcourt Publishing Company

3-8 Name Date

Homework

Solve by any method on a separate sheet of paper.
Then check your answer by rounding and estimating.

1. $3\overline{)246}$ **2.** $6\overline{)75}$ **3.** $7\overline{)60}$

4. $3\overline{)256}$ **5.** $4\overline{)805}$ **6.** $5\overline{)927}$

7. $4\overline{)325}$ **8.** $4\overline{)378}$ **9.** $6\overline{)432}$

10. $5\overline{)1,838}$ **11.** $4\overline{)2,715}$ **12.** $7\overline{)3,042}$

Solve. *Show your work.*

13. The area of Matt's rectangular bedroom is 96 square feet. If the room is 8 feet wide, how long is it?

_____

14. The fourth-grade students at Lincoln Elementary School are attending an assembly. There are 7 equal rows of seats in the assembly hall. If there are 392 fourth-grade students, how many students will sit in each row?

_____

15. Pablo is packing books into crates. He has 9 crates. Each crate will contain the same number of books. If he has 234 books, how many books can he put into each crate?

_____

© Houghton Mifflin Harcourt Publishing Company

Name _____ Date _____

Remembering

Add or subtract.

1. $\begin{array}{r} 1{,}429 \\ +\ 3{,}882 \\ \hline \end{array}$

2. $\begin{array}{r} 28{,}178 \\ -\ 13{,}428 \\ \hline \end{array}$

3. $\begin{array}{r} 500{,}000 \\ -\ 61{,}835 \\ \hline \end{array}$

Sketch an area model for each exercise. Then find the product.

4. 27×59 _____

5. 36×92 _____

Solve using any method.

6. $9\overline{)271}$

7. $6\overline{)2{,}436}$

8. $4\overline{)2{,}139}$

9. Stretch Your Thinking Katherine is considering two new cell phone plans. She doesn't want to spend more for minutes she won't use. One plan allows up to 250 minutes per month for $49, and the other plan allows up to 350 minutes per month for $65. In the last 6 months, she used 1,470 minutes. Use estimating and an exact answer to determine the best cell phone plan for Katherine.

_____

_____

_____

_____

© Houghton Mifflin Harcourt Publishing Company

3-9 Name Date

Homework

Solve. Write the remainder as a whole number.

1. $7\overline{)7{,}012}$ **2.** $9\overline{)8{,}410}$ **3.** $2\overline{)7{,}825}$

4. $5\overline{)3{,}512}$ **5.** $6\overline{)6{,}618}$ **6.** $8\overline{)7{,}225}$

Solve. Then explain the meaning of the remainder.

7. Principal Clements wants to buy a pencil for each of the 57 fourth-graders in her school. The pencils come in packages of 6. How many packages does Principal Clements need to buy?

8. Tyler has 71 CDs in his collection. He places the CDs in a book that holds 4 CDs on each page. If Tyler fills each page, how many CDs will be on the last page?

9. Amanda and her family are hiking a trail that is 46 miles long. They plan to hike exactly 7 miles each day. How many days will they hike exactly 7 miles?

10. Cesar makes 123 ounces of trail mix. He puts an equal number of ounces in each of 9 bags. How many ounces of trail mix does Cesar have left over?

© Houghton Mifflin Harcourt Publishing Company

Name _____ Date _____

Remembering

The table shows the word count for each of five books in a series. Use the table to answer each question. Estimate to check.

Book	Word Count
1	82,647
2	91,313
3	109,842
4	73,450
5	90,216

1. How many more words are there in Book 2 than in Book 1?

_____

_____

2. What is the difference between the book with the greatest number of words and the book with the least number of words?

_____

_____

Solve each multiplication problem using any method. Use rounding and estimation to check your work.

3. 39×52 _____

4. 81×76 _____

5. 18×63 _____

6. 45×91 _____

Solve using any method. Then check your answer by rounding and estimating.

7. $7\overline{)65}$

8. $3\overline{)289}$

9. $8\overline{)5{,}024}$

10. Stretch Your Thinking Write a word problem that is solved by $43 \div 5 = 8$ R3, in which the remainder is the only part needed to answer the question.

_____

_____

_____

© Houghton Mifflin Harcourt Publishing Company

3-10 Homework

Name _____ Date _____

When the Kent Elementary School fourth-grade classes were studying butterflies, they took a field trip to a butterfly garden.

Use the correct operation or combination of operations to solve each problem.

Show your work.

1. Nine buses of students, teachers, and parents went on the field trip. If 5 of the buses held 63 people each and the other buses held 54 people each, how many people went in all?

_____

_____

2. Some female butterflies lay their eggs in clusters. If one kind of butterfly lays 12 eggs at a time and another kind lays 18 eggs at a time, how many eggs would 8 of each kind of butterfly lay?

_____

_____

3. Teachers divided students into groups of 3. Each group of 3 wrote a report that had 9 pictures in it. The students used 585 pictures altogether. How many students were there in all?

_____

4. Driving to and from the butterfly garden took 45 minutes each way. The students spent 3 hours in the garden and 30 minutes eating lunch. If the groups left the school at 9:00 A.M., what time did they get back?

_____

_____

_____

© Houghton Mifflin Harcourt Publishing Company

Name _____ Date _____

Remembering

Add or subtract.

1. 5,833
− 2,159

2. 49,802
+ 15,658

3. 98,139
− 27,345

Sketch rectangles and solve by any method that relates to your sketch.

4. 5 × 6,294 _____

5. 8 × 1,375 _____

Solve. Then explain the meaning of the remainder.

6. Vince has 138 artist trading cards. He is arranging them in an album that can hold 4 to a page. If Vince fills each page as he goes, how many cards are on the last page?

_____

_____

_____

7. Amber is doing an online math drill program. She has exactly 300 seconds to complete as many problems as she can. If it takes Amber 7 seconds to do each problem, how many problems does she complete?

_____

_____

_____

_____

_____

8. Stretch Your Thinking In the fall, Wesley swam a race in 58 seconds, and Aiden swam it in 54 seconds. In the spring, they swam the same race. Wesley did it in 53 seconds, and Aiden did it in 52 seconds. How much more of an improvement was one boy's race time over the other boy's race time? Explain.

_____

_____

_____

© Houghton Mifflin Harcourt Publishing Company

3-11

Homework

Name _____ Date _____

Divide. *Show your work.*

1. $5\overline{)456}$

2. $4\overline{)1,247}$

3. $7\overline{)829}$

4. $6\overline{)2,254}$

5. $3\overline{)729}$

6. $8\overline{)658}$

7. $9\overline{)4,437}$

8. $5\overline{)3,649}$

9. $6\overline{)875}$

Solve. *Show your work.*

10. Sharon has 1,278 beads to make bracelets. She sorts them into 6 different containers so she can have an equal amount of beads in each container. How many beads will Sharon put in each container?

_____

11. Kyle collects baseball cards. He places his cards into an album that has 9 cards on each page. He has a total of 483 baseball cards. He fills each page before putting cards on the next page. How many cards will be on the last page?

_____

© Houghton Mifflin Harcourt Publishing Company

Name _____ Date _____

Remembering

Answer each question about the information in the table.

1. What was the total amount donated to the theatre in 2007 and 2009 combined?

_____

2. How much more was donated in 2010 than in 2006?

_____

Donations to a Children's Theatre

Year	Donations
2006	$26,304
2007	$28,315
2008	$63,418
2009	$53,237
2010	$86,061

Solve using any method and show your work.
Check your work with estimation.

3. 26 × 6 _____ **4.** 932 × 7 _____ **5.** 2,107 × 8 _____

Use the correct operation or combination of operations to solve the problem.

Show your work.

6. Selena sold 9 homemade bracelets for $12 each and 14 pairs of earrings for $8 each. How much did she make in sales?

_____

7. Stretch Your Thinking At a skating rink, Emma makes 21 laps at a steady pace during a 5-minute song. She divided 21 ÷ 5 = 4 R1 and says that means she did 4 + 1 = 5 laps each minute. Explain Emma's error.

_____

_____

_____

© Houghton Mifflin Harcourt Publishing Company

4-1 Homework

Name _____ Date _____

Simplify each expression.

1. $11m - 9m =$ ____ **2.** $y + 8y =$ ____ **3.** $13s - s =$ ____

4. $d + 2d + d =$ ____ **5.** $(9b - b) - 2b =$ ____ **6.** $104z + z =$ ____

7. $21 - (10 - 5) =$ ____ **8.** $(900 - 100) - 100 =$ ____ **9.** $90 - (50 - 1) =$ ____

10. $18 \div (27 \div 9) =$ ____ **11.** $(63 \div 7) \div 9 =$ ____ **12.** $40 \div (36 \div 9) =$ ____

13. $(48 \div 6) \cdot (11 - 9) =$ _____ **14.** $(3 + 17) \div (16 - 12) =$ _____

15. $(15 + 10) - (50 \div 10) =$ _____ **16.** $(19 + 11) \div (9 - 6) =$ _____

Evaluate.

17. $c = 3$

$4 \cdot (7 - c)$

_____

18. $r = 2$

$(42 \div 7) \cdot (r + 1)$

_____

19. $w = 7$

$(72 \div 9) \cdot w$

_____

20. $m = 0$

$(12 \div 3) \cdot (5 - m)$

_____

21. $h = 14$

$45 \div (h - 5)$

_____

22. $p = 19$

$(p + 1) \div (9 - 4)$

_____

23. $v = 6$

$(18 - 9) + (2 + v)$

_____

24. $t = 1$

$(7 \cdot 2) \div t$

_____

25. $g = 10$

$(g + 90) \div (17 - 13)$

_____

Solve for ☐ or *n*.

26. $7 \cdot (3 + 2) = 7 \cdot \square$

$\square =$ ____

27. $(9 - 1) \cdot 4 = \square \cdot 4$

$\square =$ ____

28. $8 \cdot (4 + 5) = \square \cdot 9$

$\square =$ ____

29. $6 \cdot (8 - 8) = n$

$n =$ ____

30. $(12 - 6) \div 3 = n$

$n =$ ____

31. $(21 \div 7) \cdot (5 + 5) = n$

$n =$ ____

© Houghton Mifflin Harcourt Publishing Company

Name _____ Date _____

Remembering

Read and write each number in expanded form.

1. ninety-six thousand, one hundred thirty-seven

_____

2. four hundred thirteen thousand, five hundred twenty-one

_____

3. seven hundred eight thousand, fifty-three

_____

4. six hundred thirty thousand, four hundred seventeen

_____

Find the area (in square units) of a rectangle with the given dimensions.

5. 4×6 _____

6. 4×60 _____

7. 5×9 _____

8. 50×9 _____

Divide with remainders.

9. $9\overline{)28}$

10. $3\overline{)17}$

11. $6\overline{)46}$

12. $7\overline{)54}$

13. **Stretch Your Thinking** Evaluate the expression $(d - 10) + (d \div 3)$ for $d = 21$. Explain each step.

_____

_____

_____

_____

_____

© Houghton Mifflin Harcourt Publishing Company

4-2

Homework

Name _____ Date _____

Write = or ≠ to make each statement true.

1. $5 + 2 + 6$ ◯ $6 + 7$

2. 90 ◯ $110 - 9$

3. 70 ◯ $30 + 30$

4. 70 ◯ $95 - 25$

5. $2 + 8 + 10$ ◯ 30

6. $27 - 10$ ◯ $14 + 3$

7. $51 + 99$ ◯ 150

8. 35 ◯ $100 - 55$

9. 50 ◯ $20 + 5 + 20$

10.

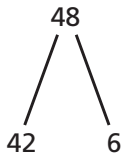

Write the eight related addition and subtraction equations for the break-apart drawing.

_____ _____

_____ _____

_____ _____

_____ _____

Write an equation to solve the problem. Draw a model if you need to.

Show your work.

11. There were some people at the arts and crafts fair. Then 347 people went home. Now 498 people are left at the fair. How many people were at the fair to start?

_____

_____

12. A group of scientists spends 3,980 hours observing the behavior of monarch butterflies. They spend some more hours recording their observations. Altogether, the scientists spend 5,726 hours observing the butterflies and recording their observations. How many hours do the scientists spend recording their observations?

_____

_____

© Houghton Mifflin Harcourt Publishing Company

Name _____ Date _____

Remembering

Solve.

1. What is 538,152 rounded to the nearest:

a. hundred? _____

b. thousand? _____

c. ten thousand? _____

d. hundred thousand? _____

Draw a rectangle model. Find the tens product, the ones product, and the total product.

2. 3×65

3. 8×29

Evaluate each expression.

4. $(12 - 4) \bullet (6 + 3) =$ _____

5. $(8 \div 2) + (12 - 2) =$ _____

6. Stretch Your Thinking There were 381 books sold at a children's used book fair. At the end of the day, there were still 493 books remaining. Samantha says there were 112 books at the start of the book fair. Explain her error. How many books were there at the start of the book fair?

_____

_____

_____

_____

© Houghton Mifflin Harcourt Publishing Company

4-3 Homework

Name _____ Date _____

1.

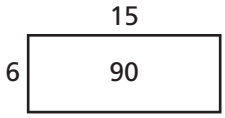

Write the eight related multiplication and division equations for the rectangle model below.

_____ _____

_____ _____

_____ _____

_____ _____

Solve each equation.

2. $r = 200 \div 5$

   $r =$ _____

3. $12 \times d = 84$

   $d =$ _____

4. $80 \div 10 = n$

   $n =$ _____

5. $120 = 10 \times m$

   $m =$ _____

6. $88 = 8 \times c$

   $c =$ _____

7. $100 \div q = 20$

   $q =$ _____

Write an equation to solve the problem. Draw a model if you need to.

Show your work.

8. Lucy bought some shrubs to plant in her garden. Each shrub cost $9. If Lucy spent $216 in all, how many shrubs did she buy?

   _____

   _____

9. Jeremiah has 592 flyers in stacks of 8 flyers each. How many stacks of flyers did Jeremiah make?

   _____

   _____

10. The apples from an average-sized tree will fill 20 baskets. If an orchard has 17 average-sized trees, how many baskets of apples can it produce?

   _____

   _____

© Houghton Mifflin Harcourt Publishing Company

 Name _____ Date _____

Remembering

Use the Algebraic Notation Method to solve the problem. Complete the steps.

1. $5 \cdot 68$ _____

68 = ___ + ___

___

$5 \cdot 68 = \_\_ \cdot (\_\_ + \_\_)$
$= 300 + 40$
$= 340$

Solve. Use the Place Value Sections and the Expanded Notation Methods for division.

2. ___0 + ___ =

3

234	

$3\overline{)234}$

3. ___0 + ___ =

9

468	

$9\overline{)468}$

Write = or ≠ to make each statement true.

4. $40 + 40$ ◯ 90

5. $12 - 4$ ◯ $12 + 4$

6. $4 + 7$ ◯ $4 + 2 + 5$

7. 26 ◯ $30 - 4$

8. $8 + 10 + 2$ ◯ 20

9. $85 - 25$ ◯ 65

10. Stretch Your Thinking Write a word problem about puzzle pieces using the equation $9 \times p = 450$. Then solve the equation.

_____

_____

_____

_____

© Houghton Mifflin Harcourt Publishing Company

4-4 Name Date

Homework

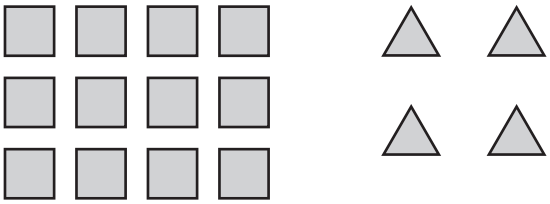

Use the shapes to answer Exercises 1–4.

1. How many squares? How many triangles? Use multiplication to find the answers.

_____

2. Because 4 × _____ = 12, there are _____ times as many squares as triangles.

3. Write a multiplication equation that compares the number of squares *s* to the number of triangles *t.*

_____

4. Write a division equation that compares the number of triangles *t* to the number of squares *s.*

_____

Solve each comparison problem.

5. Stephen and Rocco were playing a video game. Stephen scored 2,500 points which is 5 times as many points as Rocco scored. How many points did Rocco score?

_____

6. Nick's dog weighs 72 pounds. Elizabeth's cat weighs 9 pounds. How many times as many pounds does Nick's dog weigh as Elizabeth's cat weighs?

_____

© Houghton Mifflin Harcourt Publishing Company

 Name _____ Date _____

Remembering

Solve using any numerical method. Use rounding and estimating to see if your answer makes sense.

1. $\begin{array}{r} 71 \\ \times\ 4 \\ \hline \end{array}$

2. $\begin{array}{r} 36 \\ \times\ 5 \\ \hline \end{array}$

3. $\begin{array}{r} 94 \\ \times\ 8 \\ \hline \end{array}$

4. $\begin{array}{r} 77 \\ \times\ 6 \\ \hline \end{array}$

Divide.

5. $6\overline{)89}$

6. $5\overline{)485}$

7. $4\overline{)743}$

Solve each equation.

8. $9 \times n = 108$

$n =$ _____

9. $40 \div t = 10$

$t =$ _____

10. $r = 56 \div 7$

$r =$ _____

11.

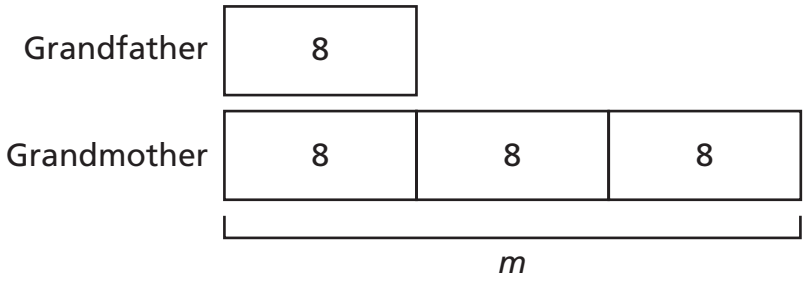

Stretch Your Thinking Write and solve a word problem to match the comparison bars shown below.

_____

_____

_____

_____

_____

© Houghton Mifflin Harcourt Publishing Company

4-5

Homework

Name _____ Date _____

Write and solve an equation to solve each problem. Draw comparison bars when needed.

Show your work.

1. This year, a business had profits of $8,040. This is 4 times as great as the profits that the business had last year. What were last year's profits?

_____

2. In July, 74,371 people visited an art museum. In August 95,595 people visited the art museum. How many fewer people visited the art museum in July than in August?

_____

3. Drake has 36 animal stickers. Brenda has 9 animal stickers. How many times as many animal stickers does Drake have as Brenda has?

_____

4. A game is being watched by 60 adults and some children. If there are 20 more adults than children, how many children are watching the game?

_____

5. During the first lunch period, 54 students ate hot lunch. This is 9 fewer students than ate hot lunch during the second lunch period. How many students ate hot lunch during the second lunch period?

_____

6. The Jenkins Family traveled 750 miles by car during the summer. The Palmer Family traveled 3 times as many miles by car this summer. How many miles did the Palmer Family travel?

_____

© Houghton Mifflin Harcourt Publishing Company

Name _____ Date _____

Remembering

Copy each exercise, aligning the places correctly. Then add.

1. 11,931 + 3,428

2. 25,422 + 89,360

Draw a rectangle model. Solve using any method that relates to the model.

3. 3 × 428 _____

4. 7 × 519 _____

Write and solve an equation to solve the problem. Draw comparison bars if you need to.

5. Virginia sold 84 rolls of wrapping paper this year. She sold 3 times as many rolls of wrapping paper this year as she sold last year. How many rolls of wrapping paper did Virginia sell last year?

_____

6. **Stretch Your Thinking** There are 1,438 boys and 1,196 girls at a school. How many fewer girls are there than boys?

Write the comparison question for this problem in a different way. Then write and solve an equation to solve the problem. Draw comparison bars if you need to.

_____

_____

_____

© Houghton Mifflin Harcourt Publishing Company

4-6 Homework

Name _____ Date _____

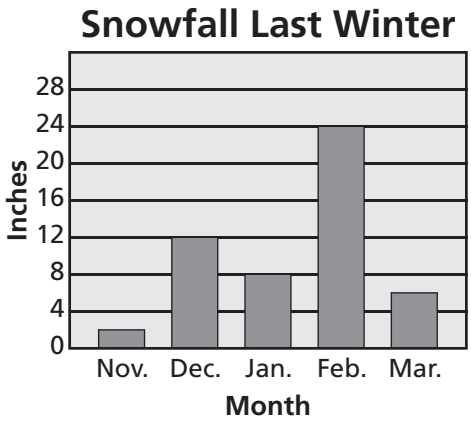

The graph below shows the amount of snow recorded each month last winter. Use the graph for Problems 1–6.

1. During which month was the amount of snow recorded 12 inches greater than the amount of snow recorded in December?

_____

2. How many fewer inches of snow were recorded in March than were recorded in February?

_____

3. The total amount of snow shown in the graph is 4 times as much snow as was recorded during the winter of 2004. How much snow was recorded during the winter of 2004?

_____

4. Write an addition equation and a subtraction equation that compare the number of inches of snow recorded during December *(d)* to the number of inches of snow recorded during March *(m)*.

_____

5. Write a multiplication equation and a division equation that compare the number of inches of snow recorded during November *(n)* to the number of inches of snow recorded during January *(j)*.

_____

6. On a separate sheet of paper, write a sentence about the graph that contains the words *times as much.*

© Houghton Mifflin Harcourt Publishing Company

4-6 Name _____ Date _____

Remembering

Sketch an area model for each exercise. Then find the product.

1. 28×45 _____

2. 53×96 _____

Solve using any method.

3. $9\overline{)506}$

4. $2\overline{)538}$

5. $7\overline{)8{,}165}$

Write and solve an equation to solve each problem. Draw comparison bars when needed.

Show your work.

6. Benjamin received 52 emails at work today. This is 4 times as many emails as he received yesterday. How many emails did Benjamin receive yesterday?

_____

7. There are 327 third-grade students on a field trip at the history museum. There are 423 fourth-grade students on the same field trip. How many fewer third-grade students are there than fourth-grade students on the field trip?

_____

8. Stretch Your Thinking Look at the graph. Tatiana says there are 4 more dog owners than fish owners in the classroom. Explain Tatiana's error. Then write an equation that compares the numbers of dog owners and fish owners in the classroom.

Pet Owners in the Classroom

Pet	
Cat	☺ ☺ ☺
Bird	☺
Dog	☺ ☺ ☺ ☺ ☺ ☺
Fish	☺ ☺

☺ = 2 students

_____

_____

_____

© Houghton Mifflin Harcourt Publishing Company

4-7 Homework

Name _____ Date _____

Use an equation to solve. *Show your work.*

1. The soccer club has 127 members. The baseball club has 97 members. Both clubs will meet to discuss a fundraiser. The members will be seated at tables of 8 members each. How many tables will they use?

_____

2. A hardware store pays $3,500 for 42 lawnmowers. Then the store sells the lawnmowers for $99 each. How much profit does the store make from the lawnmower sales?

_____

3. George buys a set of 224 stamps. He gives 44 stamps to a friend. Then he places the remaining stamps into an album with 5 stamps on each page. How many pages does he fill in his album?

_____

4. Shane and his family go to the movie theater and buy 6 tickets for $12 each. Then they spend a total of $31 for popcorn and drinks. How much did Shane and his family spend for tickets, popcorn and drinks at the movie theater?

_____

5. Last year, 226 people attended the school graduation ceremony. This year, the school expects 125 more people than last year. The school has arranged for a van to transport people from the parking area to the ceremony. Each van holds 9 people. How many trips will the van make?

_____

© Houghton Mifflin Harcourt Publishing Company

Name _____ Date _____

Remembering

Solve each multiplication problem, using any method. Use rounding and estimation to check your work.

1. 22×58 _____

2. 34×91 _____

3. 63×72 _____

4. 17×56 _____

Solve by using any method. Then check your answer by rounding and estimating.

5. $9\overline{)39}$

6. $4\overline{)168}$

7. $5\overline{)4{,}204}$

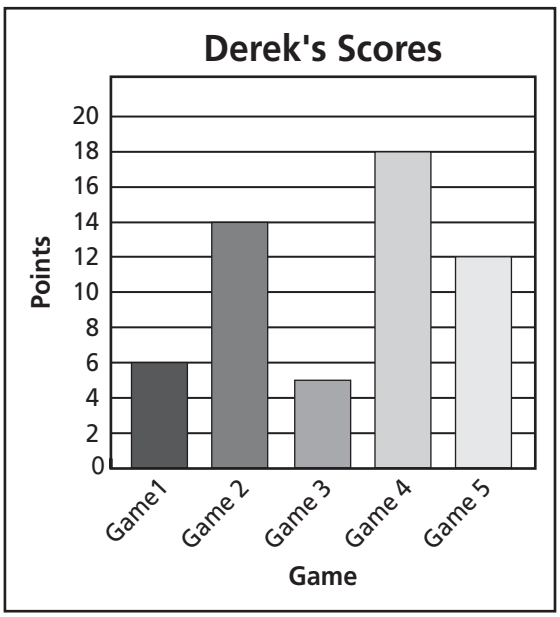

The graph shows the number of points Derek scored during his first five basketball games.

8. Write a multiplication equation and a division equation that compare the number of points Derek scored during Game 1 (x) to the number of points Derek scored during Game 4 (y).

_____

9. Stretch Your Thinking There will be 138 people at a fundraising auction. Each table seats six. An additional 3 tables are needed to display the auction items. What is the minimum number of tables that are needed for the fundraiser? Which equation *cannot* be used to answer this question? Explain.

$138 \div (6 + 3) = t$ $\qquad$ $(138 \div 6) + 3 = t$

_____

_____

_____

_____

© Houghton Mifflin Harcourt Publishing Company

4-8 Homework

Name _____ Date _____

Use an equation to solve. *Show your work.*

1. Rosa and Kate both went shopping. Kate bought a jacket for $45 and boots for $42. Rosa bought jeans for $27, a sweater for $22, and sneakers. They both spent the same exact amount of money. How much were Rosa's sneakers?

_____

2. Kyle works at a bakery on weekends. On Saturday, Kyle needs to make 120 muffins. Each recipe makes 8 muffins and uses 2 cups of flour. On Sunday, he needs to bake a large batch of cookies that uses 6 cups of flour. How many cups of flour will Kyle use to bake the muffins and the cookies?

_____

3. A toy factory made 715 small stuffed bears and packed them in boxes with 5 bears in each box. Then they made 693 large stuffed bears and packed them in boxes with 3 bears in each box. All the boxes of small and large stuffed bears are loaded into a truck for delivery. How many boxes are loaded into the truck?

_____

4. Last summer, Chris went to Europe and bought postcards from the cities he visited. In France, he visited 6 cities and bought 11 postcards in each city. In Italy, he visited 7 cities and bought 9 postcards in each city. In Spain, he visited 10 cities and bought 15 postcards in each city. How many postcards did Chris buy in Europe?

_____

5. Three fourth grade classes went on a field trip to see a play. Each class had 19 students and 2 adults attending. The rows in the playhouse each seat 9 people. How many rows did the fourth grade classes and adults take up at the playhouse?

_____

© Houghton Mifflin Harcourt Publishing Company

Name _____ Date _____

Remembering

Add or subtract.

1. 9,000
− 5,613

2. 317,492
+ 36,057

3. 659,741
− 652,438

Solve. Then explain the meaning of the remainder.

4. Jessica needs to bake 50 muffins. Her baking pan holds 12 muffins. How many rounds of baking will she need to do?

_____

_____

_____

_____

_____

Show your work.

Use an equation to solve.

5. At the fair, Hannah bought her family 5 hot dogs for \$3 each and a pitcher of lemonade for \$6. How much money did she spend in all?

_____

6. Reggie is keeping 7 of his 31 stuffed animals and splitting the remainder of his collection evenly among his 3 younger sisters. How many stuffed animals does each sister get?

_____

7. **Stretch Your Thinking** Write a word problem using the equation (\$60 + \$3 − \$15) ÷ \$4 = *w*. Then solve the equation to solve the problem.

_____

_____

_____

_____

_____

_____

© Houghton Mifflin Harcourt Publishing Company

4-9 Name Date

Homework

Solve each problem.

1. $5 \times 7 + 9 = t$

_____

2. $9 \times (1 + 3) = m$

_____

3. $7 - 2 \times 2 = k$

_____

4. $(7 \times 2) + (4 \times 9) = w$

_____

5. $(7 - 2) \times (3 + 2) = r$

_____

6. $8 \times (12 - 7) = v$

_____

7. Whitney and Georgia are at the snack bar buying food for their family. Sandwiches cost $4 each. Salads cost $2 each. How much money will it cost them to buy 5 sandwiches and 7 salads?

_____

8. Lisa put tulips and roses into vases. Each vase has 12 flowers. The red vase has 7 tulips. The blue vase has twice as many roses as the red vase. How many roses are in the blue vase?

_____

9. Pam has 9 bags of apples. Each bag contains 6 apples. There are 3 bags of red apples and 1 bag of green apples. The rest of the bags contain yellow apples. How many more yellow apples are there than red apples?

_____

10. Clay works on a farm. He packaged eggs into containers that hold 1 dozen eggs each. He filled 4 containers with white eggs and 5 containers with brown eggs. How many eggs did Clay collect? Hint: one dozen eggs = 12 eggs

_____

© Houghton Mifflin Harcourt Publishing Company

Name _____ Date _____

Remembering

Subtract. Show your new groups.

1. 3,146
− 1,960

2. 7,504
− 2,738

3. 6,000
− 5,241

Solve using any method and show your work.
Use estimation to check your work.

4. 23 × 88 _____

5. 71 × 49 _____

6. 62 × 67 _____

7. 15 × 38 _____

Use an equation to solve.

8. An audio book is made up of 8 CDs. Each of the first 7 CDs is 42 minutes long and the final CD is 26 minutes long. Mark plans to listen to the book the same number of minutes for 8 days. How many minutes each day will Mark listen to the audio book?

_____

9. Stretch Your Thinking A sign shows the price per pound for several bulk food items. Use the information to write a word problem that requires at least 3 steps to solve. Then solve your problem

Food Item	Cost per pound
mixed nuts	$5
dried fruit	$3
snack mix	$7
wild rice	$2
red lentils	$4

_____

_____

_____

_____

_____

_____

_____

© Houghton Mifflin Harcourt Publishing Company

4-10 Homework

Name _____ Date _____

List all the factor pairs for each number.

1. 49 _____

2. 71 _____

3. 18 _____

4. 57 _____

Write whether each number is *prime* or *composite.*

5. 50 _____

6. 29 _____

7. 81 _____

8. 95 _____

9. 19 _____

10. 54 _____

Tell whether 6 is a factor of each number. Write *yes* or *no.*

11. 6 _____

12. 80 _____

13. 36 _____

14. 72 _____

Tell whether each number is a multiple of 8. Write *yes* or *no.*

15. 64 _____

16. 32 _____

17. 88 _____

18. 18 _____

Use the rule to complete the pattern.

19. Rule: skip count by 11

11, 22, _____, _____, 55, _____, _____, 88, 99

20. Rule: skip count by 9

9, _____, 27, _____, 45, _____, 63, _____, 81, _____

21. Rule: skip count by 8

8, 16, 24, _____, _____, _____, _____, 64, 72, _____

© Houghton Mifflin Harcourt Publishing Company

Name _____ Date _____

Remembering

Draw a rectangle model. Solve using any method that relates to the model.

1. $8 \times 1{,}593$ _____

2. $3 \times 6{,}247$ _____

Use the correct operation or combination of operations to solve the problem.

3. Melina has 4 sheets of wacky face stickers with 24 stickers on each sheet. Melina cuts each sticker individually from the sheet. She then divides them evenly into 3 piles to give to friends. How many stickers are in each pile?

_____

Solve.

4. $5 \times 4 + 7 = g$ _____

5. $(3 \times 7) + (2 \times 10) = h$ _____

6. $16 - (5 \times 3) = m$ _____

7. $(9 - 3) \times (2 + 7) = l$ _____

8. $(12 - 8) + (3 \times 3) = p$ _____

9. $(24 \div 4) + 19 = t$ _____

10. Stretch Your Thinking Use *prime* or *composite* to complete the sentence. Then explain your choice.
All even numbers greater than 2 are _____.

_____

_____

_____

_____

_____

© Houghton Mifflin Harcourt Publishing Company

4-11 Homework

Name _____ Date _____

Use the rule to find the next three terms in the pattern.

1. 2, 6, 18, 54, ...

Rule: multiply by 3

_____

2. 115, 145, 175, 205, 235, ...

Rule: add 30

_____

Use the rule to find the first ten terms in the pattern.

3. First term: 12 Rule: add 25

_____

Make a table to solve.

4. Jay saves $2 in June, $4 in July, $6 in August, and $8 in September. If the pattern continues, how much money will Jay save in December?

_____

Describe the next term of each pattern.

5.

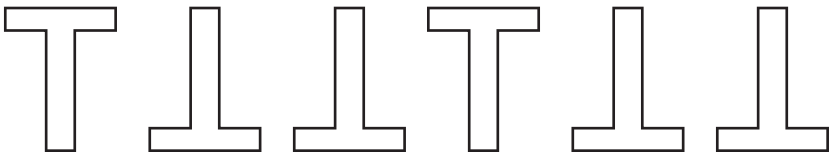

_____

6.

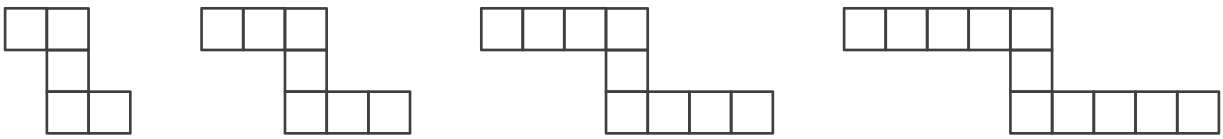

_____

_____

© Houghton Mifflin Harcourt Publishing Company

4-11 Name _____ Date _____

Remembering

Subtract.

1. 491,562
− 208,723

2. 392,119
− 48,319

Solve. *Show your work.*

3. Sid unpacks 8 cartons of paper clips. Each carton contains 3,500 paper clips. How many paper clips is this altogether?

_____

4. Camille unpacks 102 boxes of red pens and 155 boxes of blue pens. Each box contains 8 pens. How many pens does she unpack altogether?

_____

List all of the factor pairs for each number.

5. 55 _____

6. 14 _____

7. **Stretch Your Thinking** During the first week of the year, Angelina's dad gives her $10 and says that he will give her $10 more each week for the rest of the year. At the end of the year, how much money will Angelina receive from her dad? (Hint: 1 year = 52 weeks) Make a table to show the pattern, and explain your answer.

_____

_____

_____

_____

_____

© Houghton Mifflin Harcourt Publishing Company

4-12

Homework

Name _____ Date _____

1.

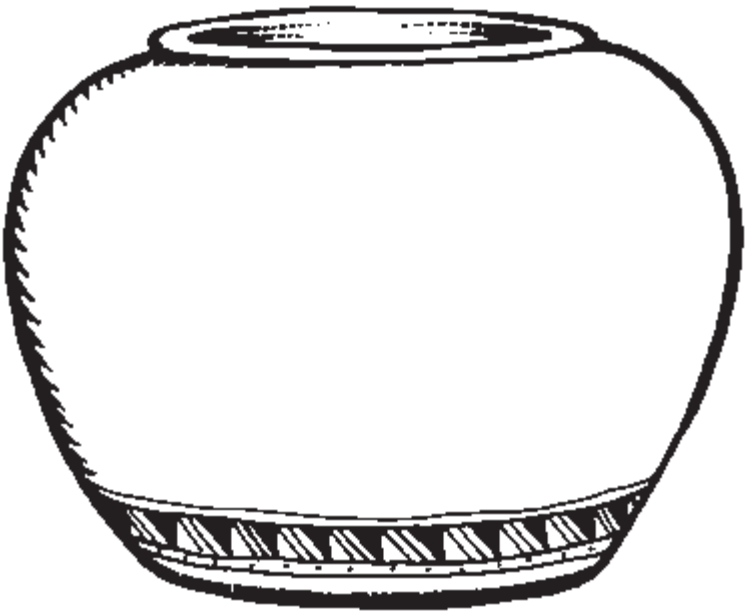

Design the blank pot below by drawing a pattern that meets the following conditions.
   - At least three different shapes are used.
   - The pattern begins with a square or a circle.
   - The pattern is repeated at least two times.
   - At least two different colors are used.

2. Describe your pattern.

_____

_____

3. Suppose 184 students from Wilson Middle School complete this page at home. If each student draws 9 shapes on his or her pot, how many shapes in all would be drawn?

_____

© Houghton Mifflin Harcourt Publishing Company

4-12 Name _____ Date _____

Remembering

Add or subtract.

1. 8,500
− 1,265

2. 24,187
− 14,856

3. 683,519
+ 292,744

Solve using any method and show your work. Check your work with estimation.

4. 19
× 82

5. 649
× 3

6. 2,934
× 8

Use the rule to find the next five terms in the pattern.

7. 3, 6, 12, 24, …
Rule: multiply by 2

_____

8. 25, 60, 95, 130, …
Rule: add 35

_____

Use the rule to find the first ten terms in the pattern.

9. First term: 18 Rule: add 12

_____

10. **Stretch Your Thinking** For a cookie exchange, Kaiya bakes 2 pans of 12 chocolate chip cookies each, 3 pans of 16 lemon drops each, and 4 pans of 10 peanut butter cookies each. She is dividing the cookies into 8 tins, with an equal number of each type of cookie in each tin. How many of each type of cookie will be in each tin? How many cookies in all will be in each tin? Explain.

_____

_____

_____

_____

© Houghton Mifflin Harcourt Publishing Company

5-1 Homework

Name _____ Date _____

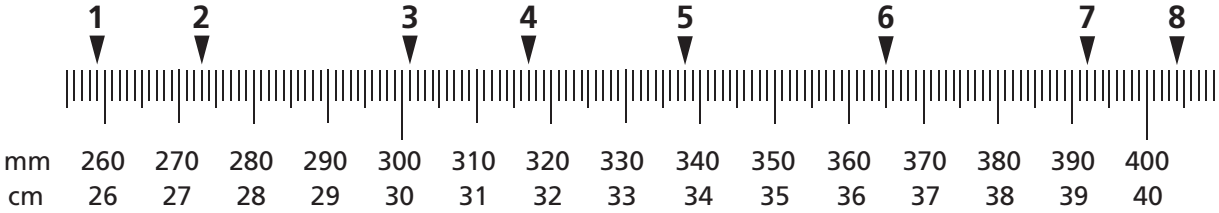

Write each measurement in millimeters (mm). Round the measurement to the nearest centimeter (cm).

1. _____ mm rounds to _____ cm

2. _____ mm rounds to _____ cm

3. _____ mm rounds to _____ cm

4. _____ mm rounds to _____ cm

5. _____ mm rounds to _____ cm

6. _____ mm rounds to _____ cm

7. _____ mm rounds to _____ cm

8. _____ mm rounds to _____ cm

Write a number sentence to answer each question.

9. How many meters are equal to 7 kilometers?

_____

10. How many centimeters are equal to 4 meters?

_____

11. How many millimeters are equal to 15 centimeters?

_____

12. How many millimeters are equal to 12 meters?

_____

13. How many centimeters are equal to 2 kilometers?

_____

Solve. *Show your work.*

14. Chester has a ribbon that is 2 meters long. He wants to cut it into 5 equal pieces. How many centimeters long will each piece be?

_____

_____

© Houghton Mifflin Harcourt Publishing Company

Name _____ Date _____

Remembering

Add or subtract.

1. $\begin{array}{r} 7{,}295 \\ +\ 2{,}941 \\ \hline \end{array}$

2. $\begin{array}{r} 84{,}366 \\ -\ 20{,}472 \\ \hline \end{array}$

3. $\begin{array}{r} 541{,}000 \\ -\ 181{,}276 \\ \hline \end{array}$

Divide with remainders.

4. $4\overline{)31}$

5. $6\overline{)44}$

6. $9\overline{)32}$

Evaluate.

7. $t = 5$

$(9 + t) \div 2$

_____

8. $k = 25$

$k \div (10 \div 2)$

_____

9. $p = 3$

$(6 + p) \cdot (15 - 11)$

_____

10. $g = 2$

$(g \div 2) \cdot 8$

_____

11. $r = 5$

$(15 - r) \cdot (9 - 3)$

_____

12. $x = 1$

$(2 \cdot 8) \div (4 \div x)$

_____

13. Stretch Your Thinking Kyle says the number is greater when an object is measured in centimeters than in millimeters. Is Kyle correct? Explain.

_____

_____

_____

© Houghton Mifflin Harcourt Publishing Company

5-2 Homework

Name _____ Date _____

Complete.

1. How many milliliters are equal to 3 L?

_____

2. How many milliliters are equal to 35 L?

_____

3. How many grams are in 40 kg?

_____

4. How many grams are in 5,000 kg?

_____

Solve. *Show your work.*

5. Every morning for breakfast, Mika drinks 20 cL of orange juice. How many milliliters of orange juice does she drink each day?

_____

6. Angie's puppy weighed 3 kg when she first got it. Two years later, it weighed 9 kg. How many grams did the puppy gain?

_____

7. Write and solve two word problems: one that involves converting units of liquid volume and one that involves converting units of mass.

_____

_____

_____

_____

_____

_____

© Houghton Mifflin Harcourt Publishing Company

Remembering

Solve. Use the Place Value Sections Method and the Expanded Notation Method for division.

1. A coin candy machine contains 5,696 pieces of candy. With each quarter, a customer receives 8 pieces of candy. How many customers can use the candy machine before it must be refilled?

$8\overline{)5{,}696}$

_____

____00 + ____0 + ____ = ____

8	5,696		

Write an equation to solve the problem. Draw a model if you need to.

2. At the library one day, 1,742 books were checked out in the morning. Some more books were checked out in the afternoon. Altogether that day, 2,563 books were checked out. How many books were checked out of the library in the afternoon?

_____

_____

Write a number sentence to answer the question.

3. How many centimeters are equal to 6 meters?

_____

4.

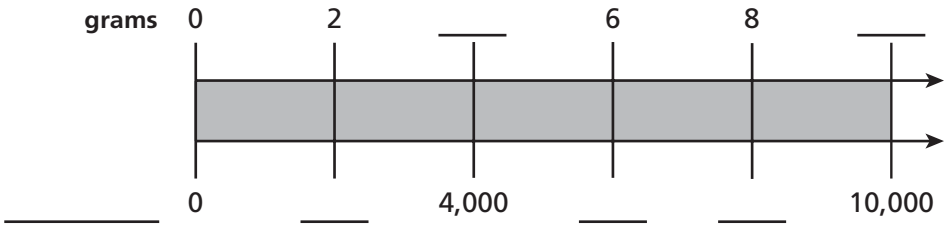

Stretch Your Thinking Complete the double number line.

© Houghton Mifflin Harcourt Publishing Company

Name _____ Date _____

Convert each measurement.

1. 45 min = _____ sec
2. 2 hr = _____ min
3. 3 years = _____ weeks
4. 1 day = _____ min
5. 6 weeks = _____ days
6. 18 days = _____ hours

Complete the line plot. Answer the questions using the line plot.

7.

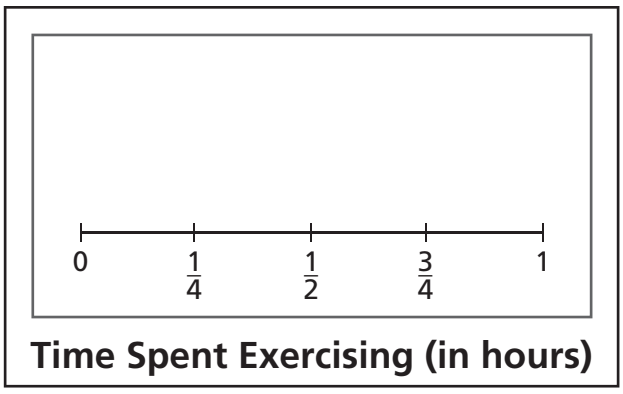

Melissa asked her classmates how much time they spend each day exercising. The table shows the data Melissa collected. Complete the line plot using the data from the table.

Time	Number
0 hour	0
$\frac{1}{4}$ hour	4
$\frac{1}{2}$ hour	3
$\frac{3}{4}$ hour	6
1 hour	2

a. How many more students exercised for $\frac{3}{4}$ hour than $\frac{1}{4}$ hour? _____

b. How many students did Melissa ask about how much time they exercise? _____

Solve.

8. Donald takes the bus to work. The bus ride is 37 minutes long. Donald gets on the bus at 7:22. At what time does Donald get off the bus?

_____

9. Kinesha started her homework at 6:15. She finished at 7:32. How long did it take Kinesha to do her homework?

_____

© Houghton Mifflin Harcourt Publishing Company

Remembering

Solve. Use the Place Value Sections and the Expanded Notation Methods for division.

$5\overline{)1{,}895}$

1. _____00 + _____0 + _____ = _____

5	1,895		

Solve each equation.

2. $180 \div m = 3$

$m =$ _____

3. $r \times 9 = 108$

$r =$ _____

4. $350 \div 7 = p$

$p =$ _____

Complete.

5. How many grams are equal to 8 kilograms?

_____

6. How many milliliters are equal to 14 centiliters?

_____

7. How many milligrams are equal to 200 grams?

_____

Solve. *Show your work.*

8. A full box of paperclips weighs 150 grams. People use some paperclips from the box, and it now weighs 138 grams. How many milligrams lighter is the box?

_____

9. **Stretch Your Thinking** Cassie and her family go to a restaurant for dinner. They leave their house at 5:25 and arrive at the restaurant at 5:53. They leave the restaurant at 7:09. How long does it take for the family to arrive at the restaurant? How many minutes pass from the time they leave their house to the time they leave the restaurant?

_____

© Houghton Mifflin Harcourt Publishing Company

5-4 Homework

Name _____ Date _____

Complete the tables.

1.

Yards	Inches
3	
6	
9	
12	

2.

Miles	Feet
2	
3	
4	
5	

Solve.

3. 4 ft = _____ in.

4. 3 miles = _____ yards

5. 11 yd = _____ ft

6. 26 ft = _____ in.

Write the measurement of the line segment to the nearest $\frac{1}{8}$ inch.

7.

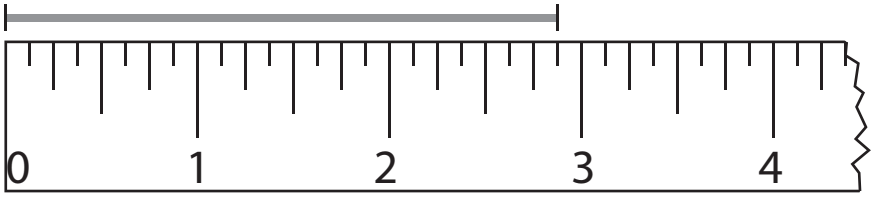

_____

Solve.

8.

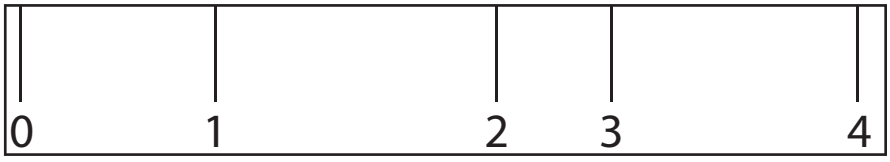

Explain what is wrong with the ruler shown below.

_____

_____

_____

© Houghton Mifflin Harcourt Publishing Company

Name _____ Date _____

Remembering

Divide.

1. $6\overline{)582}$

2. $5\overline{)4{,}961}$

3. $7\overline{)6{,}334}$

Solve the comparison problem.

4. Michael made $265 taking care of his neighbors' pets this summer. This was 5 times the amount he made last summer. How much money did Michael make taking care of pets last summer?

_____

Convert each measurement.

5. 9 days = _____ hrs

6. 14 min = _____ sec

7. 6 hrs = _____ min

8. 4 weeks = _____ days

9.

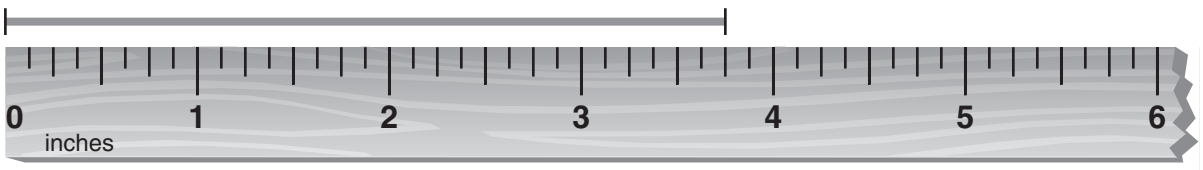

Stretch Your Thinking Zack says that the line segment is $3\frac{7}{10}$ inches long. Explain Zack's error. What is the correct measurement of the line segment?

_____

_____

_____

_____

_____

© Houghton Mifflin Harcourt Publishing Company

5-5 Homework

Name _____ Date _____

Solve. *Show your work.*

1. A female rabbit gave birth to 6 babies. Each baby weighed 4 ounces. How many ounces did the babies weigh in all?

_____

2. One watermelon weighs 128 ounces. Another weighs 112 ounces. Which watermelon is heavier? By how many ounces?

_____

3. A box of cereal weighs 21 ounces. Does it weigh more or less than 1 pound? How much more or less?

_____

4. Mark had 3 quarts of milk. How many pints of milk did Mark have?

_____

5. Trevon's mom bought 3 gallons of fruit juice at the store. How many fluid ounces of fruit juice did Trevon's mom buy?

_____

6. Marinda made a drink that contained 2 pints of apple juice, 3 pints of grape juice, and 2 pints of cranberry juice. How many pints of juice did Marinda make?

_____

© Houghton Mifflin Harcourt Publishing Company

Name _____ Date _____

Remembering

Solve using any method.

1. $7\overline{)643}$ **2.** $2\overline{)5{,}698}$ **3.** $4\overline{)8{,}913}$

Write and solve an equation to solve each problem. Draw comparison bars when needed.

Show your work.

4. Chris swam 94 laps at a pool for a fundraiser. This is twice the number of laps he expected he would be able to swim. How many laps was Chris expecting to swim?

_____

5. Jackie drank 60 ounces of water today, which was 12 more ounces than she drank yesterday. How much water did Jackie drink yesterday?

_____

Complete the tables.

6.

Feet	Inches
2	
4	
5	
8	

7.

Miles	Yards
3	
4	
8	
10	

8. Stretch Your Thinking Kai needs to pour 2 gallons of water into his fish tank. All he has is a measuring cup. How many cups of water should he put in the tank? Explain.

_____

_____

_____

© Houghton Mifflin Harcourt Publishing Company

5-6 Homework

Name _____ Date _____

Find the area and perimeter for rectangles with the lengths and widths shown.

1. $l = 5$ units
$w = 6$ units
$A =$ _____
$P =$ _____

2. $l = 8$ units
$w = 4$ units
$A =$ _____
$P =$ _____

3. $l = 7$ units
$w = 5$ units
$A =$ _____
$P =$ _____

4. $l = 4$ units
$w = 7$ units
$A =$ _____
$P =$ _____

5. Challenge Using only whole numbers, make as many different rectangles as you can that have either the same area or the same perimeter as the rectangles in Exercises 1–4.

Solve each word problem. Show the formula you used to find the answer.

Show your work.

6. Enzo is building a dog run that measures 10 feet by 9 feet. How many feet of fencing does he need to fence in the area?

_____

7. A sheet of construction paper is 9 inches long and 11 inches wide. How many 1-inch squares of paper can Dwayne cut out of one sheet of paper?

_____

8. Mieko has a rug that is 6 feet long and 8 feet wide. Her room measures 9 feet each way. Will the rug fit in her room? How do you know?

_____

_____

_____

© Houghton Mifflin Harcourt Publishing Company

5-6 Name _____ Date _____

Remembering

Add or subtract.

1. 7,382
− 2,990

2. 47,291
− 3,845

3. 573,019
+ 32,485

Use an equation to solve.

Show your work.

4. A store pays $715 for a shipment of 38 board games to stock their shelves. Each board games sells for $24. How much profit does the store make on the sales of the board games?

_____

Solve.

5. A preschool uses 4 gallons of milk a day. How many fluid ounces of milk does the preschool use in a day?

_____

6. **Stretch Your Thinking** A bathroom has a length of 10 feet and a width of 9 feet. Kade wants to put down tiles on the floor that are each 1 square foot. Then he will put a baseboard along the edges where the walls meet the floor. How many tiles does Kade need? How much baseboard does he need? Show your work.

_____

_____

_____

_____

_____

_____

© Houghton Mifflin Harcourt Publishing Company

5-7 Homework

Name _____ Date _____

Solve. *Show Your Work.*

1. Barbara has a rectangular shaped mouse pad. The longest side of the mouse pad is 8 inches and the shortest side is 3 inches. What is the perimeter and area of the mouse pad?

_____

2. Yeasmin has a cup with 27 milliliters of milk in it. She pours another 34 milliliters of milk into the cup. She then drinks 14 milliliters of the milk. How much milk is left in the cup?

_____

3. John's dog weighed 7 pounds when he got him. The dog's weight tripled each year for two years. How many ounces does John's dog now weigh?

_____

4. The area of a rectangular shaped living room was 240 sq ft. The longest side of the room was 20 ft. What is the length of the small side of the room?

_____

5. A grapefruit has a mass of 100 grams. A watermelon has a mass of 4 times the mass of the grapefruit. What is the mass of the watermelon, in centigrams?

_____

6. Hannah ran 200 yards during recess. Juanita ran 340 yards during recess. In feet, how much further did Juanita run than Hannah?

_____

7. The perimeter of the rectangular shaped building is 960 ft. The shortest side of the building is 150 ft. What is the length of one of the longest sides of the building?

_____

© Houghton Mifflin Harcourt Publishing Company

 Name _____ Date _____

Remembering

Solve by any method. Then check your answer by rounding and estimating.

1. $6\overline{)49}$ **2.** $4\overline{)502}$ **3.** $6\overline{)3{,}781}$

Use an equation to solve.

4. Sydney bakes mini muffins for a bake sale. She bakes 4 pans that hold 12 muffins each and 3 pans that hold 18 muffins each. How many muffins does Sydney bake?

_____

Find the area and perimeter for rectangles with the lengths and widths shown.

5. $l = 8$ units
$w = 7$ units
$A =$ _____
$P =$ _____

6. $l = 2$ units
$w = 14$ units
$A =$ _____
$P =$ _____

7. $l = 12$ units
$w = 3$ units
$A =$ _____
$P =$ _____

8. Stretch Your Thinking Ms. Carpse writes the following problem on the board. *A 20-foot length of ribbon is cut into 4 equal pieces. How many inches long is each piece of ribbon?* Ashe says you should first divide 20 feet by 4, then convert to inches. Wesley says you should first convert 20 feet to inches, then divide by 4. Explain how both students are correct.

_____

_____

_____

_____

_____

© Houghton Mifflin Harcourt Publishing Company

5-8 Homework

Name _____ Date _____

Solve. *Show Your Work.*

1. Yonni has a 5 gallon fish tank. He needs to change the water in the fish tank. How many cups of water will Yonni need to replace all the water in the fish tank?

_____

2. Barry is building a fence around his backyard. The backyard is in the shape of a rectangle and the longest side of the yard is 20 meters. The fence will have a perimeter of 60 meters. How many meters long is the short side of the backyard?

_____

3. Yesi's dog weighed 5 pounds when she got him. He now weighs 45 pounds. How much weight did Yesi's dog gain, in ounces?

_____

4. Fiona's family is replacing the carpet in their living room. The living room is in the shape of a square. The length of one wall is 16 feet. How many square feet of carpet does Fiona's family need to buy to replace their old carpet?

_____

5.

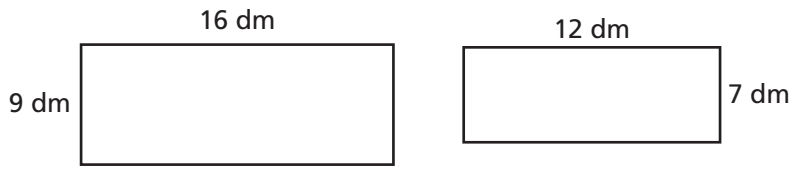

Trevon drew the two rectangles below. He wanted to know the difference between the areas of the two rectangles. What is the difference between the two areas?

_____

© Houghton Mifflin Harcourt Publishing Company

Name _____ Date _____

Remembering

Solve. Then explain the meaning of the remainder.

1. There are 43 students at a musical performance. Each row in the auditorium has 8 seats. If the students fill seats row by row from front to back, how many people are in the last row?

_____

_____

_____

_____

Write whether each number is *prime* or *composite.*

2. 49 _____

3. 31 _____

4. 17 _____

Solve. *Show your work.*

5. The perimeter of a postage stamp is 90 millimeters. The longer side of the stamp is 25 millimeters. What is the length of the shorter side?

_____

_____

6. **Stretch Your Thinking** The directions for lemonade say to put 2 cups of the liquid concentrate into 1 gallon of water. If Olivia only wants to make 1 pint of lemonade, how many fluid ounces of concentrate should she use? Explain.

_____

_____

_____

_____

_____

_____

_____

_____

© Houghton Mifflin Harcourt Publishing Company

6-1 Homework

Name _____ Date _____

Write each fraction as a sum of unit fractions.

1. $\frac{2}{4} =$ _____
2. $\frac{5}{8} =$ _____
3. $\frac{2}{6} =$ _____
4. $\frac{7}{8} =$ _____
5. $\frac{4}{12} =$ _____
6. $\frac{6}{12} =$ _____
7. $\frac{8}{12} =$ _____
8. $\frac{4}{6} =$ _____

Name the fraction for each sum of unit fractions.

9. $\frac{1}{4} + \frac{1}{4} + \frac{1}{4} =$ _____
10. $\frac{1}{8} + \frac{1}{8} + \frac{1}{8} =$ _____
11. $\frac{1}{8} + \frac{1}{8} + \frac{1}{8} + \frac{1}{8} =$ _____
12. $\frac{1}{12} + \frac{1}{12} + \frac{1}{12} + \frac{1}{12} + \frac{1}{12} + \frac{1}{12} + \frac{1}{12} =$ _____
13. $\frac{1}{12} + \frac{1}{12} =$ _____
14. $\frac{1}{6} + \frac{1}{6} + \frac{1}{6} =$ _____
15. $\frac{1}{6} + \frac{1}{6} + \frac{1}{6} + \frac{1}{6} + \frac{1}{6} =$ _____
16. $\frac{1}{8} + \frac{1}{8} + \frac{1}{8} + \frac{1}{8} + \frac{1}{8} + \frac{1}{8} =$ _____

Write three things you learned today about fractions.

_____

_____

_____

_____

© Houghton Mifflin Harcourt Publishing Company

Name _____ Date _____

Remembering

Solve using any method and show your work.
Check your work with estimation.

1. 2×87

_____

2. 35×64

_____

3. $\begin{array}{r} 336 \\ \times \quad 8 \\ \hline \end{array}$

Solve using any method.

4. $5\overline{)481}$

5. $4\overline{)2{,}575}$

6. $7\overline{)3{,}855}$

Simplify each expression.

7. $(7 - 3) \cdot 8 =$ _____

8. $(6 \cdot 3) \div (11 - 9) =$ _____

9. $9t - 3t =$ _____

10. $(12n - n) + 5n =$ _____

11. Stretch Your Thinking Kia has a long piece of ribbon. She cuts the ribbon in half then cuts each of those halves in half again. Draw the cut ribbon. Kia uses 3 of the cut pieces for wrapping bouquets of flowers. Write a sum of unit fractions and the total to show the amount of the ribbon she has used. What fraction represents the amount she has left over?

_____

_____

_____

© Houghton Mifflin Harcourt Publishing Company

6-2 Homework

Name _____ Date _____

Name the fraction of the shape that is shaded and the fraction of the shape that is not shaded. Then, write an equation that shows how the two fractions make one whole.

1.

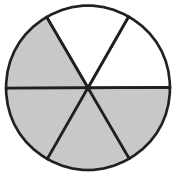

shaded: _____

unshaded: _____

equation: _____

2.

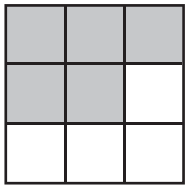

shaded: _____

unshaded: _____

equation: _____

3.

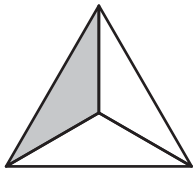

shaded: _____

unshaded: _____

equation: _____

Write the fraction that will complete each equation.

4. $1 = \frac{3}{3} = \frac{1}{3} + \_\_\_\_$

5. $1 = \frac{8}{8} = \frac{3}{8} + \_\_\_\_$

6. $1 = \frac{4}{4} = \frac{2}{4} + \_\_\_\_$

7. $1 = \frac{10}{10} = \frac{7}{10} + \_\_\_\_$

8. $1 = \frac{6}{6} = \frac{5}{6} + \_\_\_\_$

9. $1 = \frac{9}{9} = \frac{8}{9} + \_\_\_\_$

10. $1 = \frac{7}{7} = \frac{4}{7} + \_\_\_\_$

11. $1 = \frac{12}{12} = \frac{9}{12} + \_\_\_\_$

Solve. *Show your work.*

12. Kim drank $\frac{1}{3}$ of a carton of milk. Joan drank $\frac{1}{4}$ of a carton of milk. Who drank more milk?

_____

_____

13. Maria read $\frac{1}{8}$ of a story. Darren read $\frac{1}{7}$ of the same story. Who read less of the story?

_____

_____

© Houghton Mifflin Harcourt Publishing Company

Name _____ Date _____

Remembering

Write = or ≠ to make each statement true.

1. $25 + 25$ ◯ 50

2. $17 + 3$ ◯ $30 - 10$

3. $9 + 8$ ◯ $8 + 9$

4. 31 ◯ $23 + 9$

5. $3 + 1 + 12$ ◯ 15

6. $40 - 22$ ◯ 18

Solve each equation.

7. $8 \div b = 2$

$b =$ _____

8. $j \div 6 = 7$

$j =$ _____

9. $k = 5 \times 3$

$k =$ _____

10. $q \times 10 = 90$

$q =$ _____

11. $12 \times r = 36$

$r =$ _____

12. $a = 7 \times 8$

$a =$ _____

Write each fraction as a sum of unit fractions.

13. $\frac{4}{6} =$ _____

14. $\frac{6}{8} =$ _____

15. **Stretch Your Thinking** Margaret and June both made a pumpkin pie of the same size. Each cut her pie into equal pieces. Margaret's whole pie can be represented by the fraction $\frac{8}{8}$. June's whole pie can be represented by the fraction $\frac{6}{6}$. What is different about the two pies? If Margaret and June each eat 1 piece of their own pie, who will eat more? Explain how you know.

_____

_____

_____

_____

© Houghton Mifflin Harcourt Publishing Company

6-3 Homework

Name _____ Date _____

Solve.

1. $\frac{4}{8} + \frac{2}{8} =$ _____
2. $\frac{3}{11} + \frac{6}{11} =$ _____
3. $\frac{3}{4} - \frac{2}{4} =$ _____
4. $\frac{3}{5} + \frac{4}{5} =$ _____
5. $\frac{2}{6} + \frac{1}{6} =$ _____
6. $\frac{6}{7} - \frac{2}{7} =$ _____
7. $\frac{5}{12} + \frac{4}{12} =$ _____
8. $\frac{9}{10} - \frac{3}{10} =$ _____
9. $\frac{8}{9} - \frac{4}{9} =$ _____

Solve. *Show your work.*

10. Sue is driving to see her mom. The first day she traveled $\frac{2}{5}$ of the distance. The next day she traveled another $\frac{2}{5}$ of the distance. What fraction of the distance has she driven?

_____

11. When Keshawn sharpens her pencil, she loses about $\frac{1}{12}$ of the length. One day, she sharpened her pencil 3 times. The next day she sharpened the same pencil 5 times. What fraction of the pencil did Keshawn sharpen away?

_____

12. One day, a flower shop sold $\frac{7}{10}$ of its roses in the morning and $\frac{2}{10}$ of its roses in the afternoon. What fraction of its roses did the shop sell that day?

_____

13. Bonnie's orange was cut into eighths. She ate $\frac{3}{8}$ of the orange and her friend ate $\frac{3}{8}$ of it. Did they eat the whole orange? Explain.

_____

14. Write and solve a fraction word problem of your own.

_____

_____

_____

_____

© Houghton Mifflin Harcourt Publishing Company

Name _____ Date _____

Remembering

Solve the comparison problem.

1. There are 108 cars parked in front of a building. This is 4 times the number of cars that are parked in the back of the building. How many cars are parked in the back of the building?

_____

Write a number sentence to answer each question.

2. How many millimeters are equal to 8 meters?

_____

3. How many centimeters are equal to 35 kilometers?

_____

4. How many meters are equal to 72 kilometers?

_____

Name the fraction that will complete each equation.

5. $1 = \frac{6}{6} = \frac{4}{6} +$ _____

6. $1 = \frac{10}{10} = \frac{1}{10} +$ _____

7. $1 = \frac{3}{3} = \frac{2}{3} +$ _____

8. $1 = \frac{8}{8} = \frac{4}{8} +$ _____

9. Stretch Your Thinking Lilly started the morning with a glass of juice that was $\frac{4}{5}$ full. She drank $\frac{3}{5}$ of the glass, then partially refilled with another $\frac{2}{5}$ of a glass. At this point, how full is Lilly's glass with juice? Explain your answer.

_____

_____

© Houghton Mifflin Harcourt Publishing Company

6-4 Homework

Name _____ Date _____

Write the equivalent fraction.

1. $6\frac{2}{5} =$ _____
2. $2\frac{3}{8} =$ _____
3. $4\frac{6}{7} =$ _____
4. $8\frac{1}{3} =$ _____
5. $3\frac{7}{10} =$ _____
6. $5\frac{5}{6} =$ _____
7. $7\frac{3}{4} =$ _____
8. $1\frac{4}{9} =$ _____

Write the equivalent mixed number.

9. $\frac{50}{7} =$ _____
10. $\frac{16}{10} =$ _____
11. $\frac{23}{4} =$ _____
12. $\frac{50}{5} =$ _____
13. $\frac{21}{8} =$ _____
14. $\frac{11}{3} =$ _____
15. $\frac{60}{9} =$ _____
16. $\frac{23}{5} =$ _____

Solve. *Show your work.*

17. Castor brought $6\frac{3}{4}$ small carrot cakes to share with the 26 students in his class. Did Castor bring enough for each student to have $\frac{1}{4}$ of a cake? Explain your thinking.

_____

_____

18. Claire cut some apples into eighths. She and her friends ate all but 17 pieces. How many whole apples and parts of apples did she have left over? Tell how you know.

_____

_____

© Houghton Mifflin Harcourt Publishing Company

6-4 Name _____ Date _____

Remembering

Write and solve an equation to solve each problem. Draw comparison bars when needed. *Show your work.*

1. Brigitte fostered 14 dogs this year, which is 5 less than last year. How many dogs did Brigitte foster last year?

_____

2. Rema has two jobs. In one year, she worked 276 hours at her first job. In the same year, she worked 3 times the number of hours at her second job. How many hours did Rema work that year at her second job?

_____

Complete.

3. How many milliliters are equal to 21 L? _____

4. How many milligrams are equal to 9 g? _____

5. How many grams are equal to 400 kg? _____

Solve.

6. $\frac{3}{4} - \frac{1}{4} =$ _____ **7.** $\frac{2}{9} + \frac{3}{9} =$ _____ **8.** $\frac{7}{8} - \frac{1}{8} =$ _____

9. Stretch Your Thinking Harrison says that to convert a mixed number to a fraction greater than 1, he thinks of it this way: $4\frac{2}{5} = \frac{5}{5} + \frac{5}{5} + \frac{5}{5} + \frac{5}{5} + \frac{2}{5} = \frac{22}{5}$. Does his strategy work? Explain.

_____

_____

_____

_____

_____

_____

© Houghton Mifflin Harcourt Publishing Company

6-5 Homework

Name _____ Date _____

Add.

1. $3\frac{2}{6} + 6\frac{3}{6}$

2. $8\frac{5}{10} + 9\frac{6}{10}$

3. $7\frac{3}{4} + 4\frac{2}{4}$

4. $1\frac{5}{9} + 5\frac{7}{9}$

5. $3\frac{2}{5} + 3\frac{3}{5}$

6. $1\frac{2}{8} + 2\frac{5}{8}$

Subtract.

7. $7\frac{2}{3} - 3\frac{1}{3}$

8. $8\frac{2}{7} - 5\frac{5}{7}$

9. $6\frac{1}{4} - 2\frac{3}{4}$

10. $9\frac{1}{8} - 4\frac{5}{8}$

11. $9\frac{4}{6} - 4\frac{1}{6}$

12. $3\frac{1}{5} - 2\frac{3}{5}$

Add or subtract.

13. $\frac{1}{4} + \frac{7}{4} =$ _____

14. $\frac{3}{8} + \frac{6}{8} =$ _____

15. $\frac{9}{6} - \frac{8}{6} =$ _____

16. $\frac{5}{9} + \frac{6}{9} =$ _____

17. $\frac{9}{2} - \frac{6}{2} =$ _____

18. $\frac{5}{10} - \frac{2}{10} =$ _____

19. $\frac{2}{5} + \frac{4}{5} =$ _____

20. $\frac{8}{7} - \frac{3}{7} =$ _____

21. $\frac{7}{3} - \frac{2}{3} =$ _____

© Houghton Mifflin Harcourt Publishing Company

Name _____ Date _____

Remembering

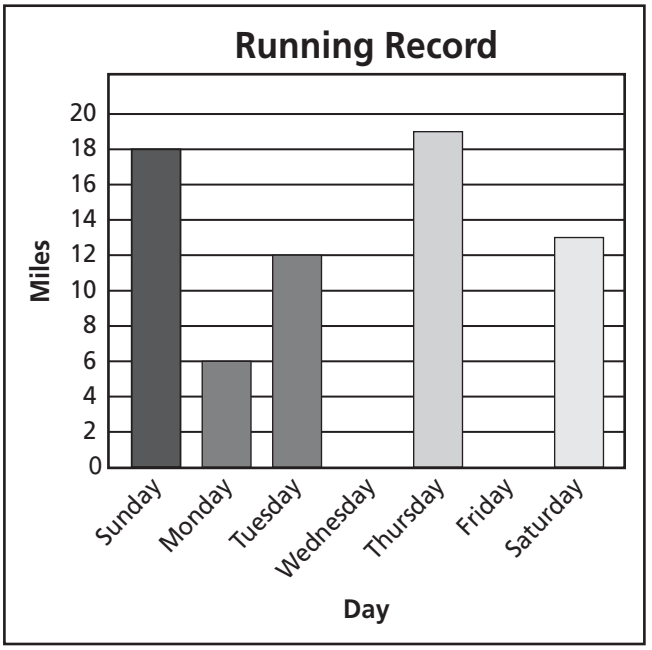

The graph shows the number of miles Matt ran during a week of training for a marathon. Use the graph for Exercises 1–2.

1. On which day did Jason run 3 times the number of miles as he ran on Monday?

_____

2. Write an addition equation and a subtraction equation that compares the number of miles Matt ran on Thursday (x) to the number of miles Jason ran on Tuesday (y).

_____

Convert each measurement.

3. 4 min = _____ sec

4. 12 hrs = _____ min

5. 5 days = _____ hrs

6. 2 days = _____ min

Write the equivalent mixed number.

7. $\frac{9}{4}$ = _____

8. $\frac{12}{3}$ = _____

9. $\frac{63}{10}$ = _____

10. $\frac{11}{2}$ = _____

11. $\frac{14}{4}$ = _____

12. $\frac{15}{6}$ = _____

13. Stretch Your Thinking Garrett picked $12\frac{7}{8}$ pounds of peaches. Elise picked $13\frac{3}{8}$ pounds of peaches. Who picked more peaches? How much more? Explain.

_____

_____

_____

_____

© Houghton Mifflin Harcourt Publishing Company

6-6 Homework

Name _____ Date _____

Write each mixed number as a fraction.

1. $6\frac{5}{8} =$ _____

2. $2\frac{1}{4} =$ _____

3. $8\frac{3}{10} =$ _____

4. $4\frac{2}{6} =$ _____

Write each fraction as a mixed number.

5. $\frac{26}{3} =$ _____

6. $\frac{47}{7} =$ _____

7. $\frac{59}{9} =$ _____

8. $\frac{44}{5} =$ _____

Add or subtract.

9. $\frac{2}{3} + \frac{2}{3} =$ _____

10. $\frac{5}{7} - \frac{3}{7} =$ _____

11. $1\frac{3}{9} + \frac{7}{9} =$ _____

12. $\frac{3}{4} + 3\frac{3}{4} =$ _____

13. $2\frac{4}{15} - \frac{10}{15} =$ _____

14. $\frac{15}{20} - \frac{6}{20} =$ _____

15. $3\frac{3}{5} - 3\frac{1}{5} =$ _____

16. $1\frac{1}{6} + 2\frac{2}{6} =$ _____

17. $2\frac{7}{8} - 1\frac{2}{8} =$ _____

Solve. *Show your work.*

18. Rashid made a loaf of bread that called for $3\frac{1}{3}$ cups of flour. He combined white flour and whole wheat flour. If he used $1\frac{2}{3}$ cups of white flour, how much whole wheat flour did he use?

_____

19. Manuela spent $1\frac{3}{4}$ hours writing her book report. Katy spent $\frac{3}{4}$ hour more time on her book report than Manuela spent. How much time did Katy spend writing her report?

_____

© Houghton Mifflin Harcourt Publishing Company

Name _____ Date _____

Remembering

Add or subtract.

1. $\begin{array}{r} 23{,}546 \\ +\ \ 3{,}198 \\ \hline \end{array}$

2. $\begin{array}{r} 50{,}427 \\ -\ 27{,}152 \\ \hline \end{array}$

3. $\begin{array}{r} 850{,}000 \\ -\ 541{,}086 \\ \hline \end{array}$

Use an equation to solve. *Show your work.*

4. Each of Caroline's 2 older cats gets 7 ounces of food each day. Her younger cat gets 9 ounces of food each day. How much food does Caroline feed her cats altogether each day?

_____

5. Chad shares his 84 toy cars equally among his 3 friends and himself. Then he donates 15 cars to a used toy collection. How many cars does Chad have left?

_____

Add.

6. $\begin{array}{r} 3\frac{4}{9} \\ +\ 5\frac{2}{9} \\ \hline \end{array}$

7. $\begin{array}{r} 7\frac{1}{5} \\ +\ 2\frac{2}{5} \\ \hline \end{array}$

8. $\begin{array}{r} 9\frac{7}{10} \\ +\ 8\frac{4}{10} \\ \hline \end{array}$

9. $\begin{array}{r} 5\frac{2}{7} \\ +\ 2\frac{6}{7} \\ \hline \end{array}$

10. **Stretch Your Thinking** Chris ordered pizza for his family from a company that cuts its pizzas into 8 slices each. The fraction of a pizza eaten by each family member is shown in the table at the right. If they had less than 1 whole pizza left over, how many pizzas did they order? What fraction of a pizza was left over? Show your work.

_____

_____

_____

Family member	Fraction of pizza eaten
Chris	$\frac{3}{8}$
Stacy	$\frac{2}{8}$
Rylan	$\frac{4}{8}$
Alec	$\frac{5}{8}$
Kelli	$\frac{3}{8}$

© Houghton Mifflin Harcourt Publishing Company

6-7 Homework

Name _____ Date _____

Multiply.

1. $3 \times \frac{1}{4} =$ _____
2. $5 \times \frac{1}{3} =$ _____
3. $4 \times \frac{1}{6} =$ _____
4. $7 \times \frac{1}{7} =$ _____
5. $2 \times \frac{1}{8} =$ _____
6. $3 \times \frac{1}{10} =$ _____
7. $2 \times \frac{3}{4} =$ _____
8. $12 \times \frac{2}{3} =$ _____
9. $12 \times \frac{5}{6} =$ _____
10. $3 \times \frac{2}{7} =$ _____
11. $24 \times \frac{5}{8} =$ _____
12. $8 \times \frac{3}{10} =$ _____
13. $20 \times \frac{3}{5} =$ _____
14. $9 \times \frac{5}{9} =$ _____
15. $10 \times \frac{7}{12} =$ _____

Solve. *Show your work.*

16. Manuel eats $\frac{1}{8}$ of a melon for a snack each day. How much melon does he eat in five days?

_____

17. Shannen collects paper for recycling. She collects $\frac{1}{3}$ pound of paper each week. How much paper will she collect in 4 weeks?

_____

18. Aisha is unpacking boxes. It takes $\frac{3}{4}$ hour to unpack each box. How long will it take her to unpack 6 boxes?

_____

19. Mrs. Suarez cut a pizza into 8 equal slices. Each person in her family ate 2 slices. If there are 3 people in her family, what fraction of the pizza did they eat altogether?

_____

20. Hailey is knitting a scarf. Each half hour, she adds $\frac{3}{7}$ inch to the scarf's length. How much length will she add to the scarf in 12 hours?

_____

© Houghton Mifflin Harcourt Publishing Company

Name _____ Date _____

Remembering

Use an equation to solve. *Show your work.*

1. Camille bought 2 pairs of pants for $29 each and a shirt for $18. She paid with $80. How much did she get in change?

_____

2. On a weekend road trip, the Jensen family drove 210 miles on highways, where their car gets 35 miles for each gallon of gasoline, and 54 miles on city streets, where their car gets 18 miles for each gallon. How many gallons of gas did they use?

_____

Complete the tables.

3.

Yards	Feet
2	
5	
8	
10	

4.

Feet	Inches
3	
4	
9	
12	

Add or subtract.

5. $\frac{9}{10} - \frac{3}{10} =$ _____

6. $\frac{2}{5} + \frac{4}{5} =$ _____

7. $2\frac{1}{8} + 5\frac{3}{8} =$ _____

8. $8\frac{6}{7} - 8\frac{2}{7} =$ _____

9. $4\frac{3}{6} + 1\frac{5}{6} =$ _____

10. $7\frac{1}{4} - 4\frac{3}{4} =$ _____

11. **Stretch Your Thinking** A worm moves forward $\frac{3}{8}$ inch every 5 minutes for 1 hour 25 minutes. How far does the worm move in this time? Explain.

_____

_____

© Houghton Mifflin Harcourt Publishing Company

Name _____ Date _____

Draw a model for each problem. Then solve.

1. $4 \cdot \frac{1}{5} =$ _____

2. $7 \cdot \frac{1}{3} =$ _____

3. $2 \cdot \frac{3}{8} =$ _____

4. $5 \cdot \frac{3}{4} =$ _____

Multiply.

5. $12 \cdot \frac{5}{6} =$ _____

6. $9 \cdot \frac{1}{2} =$ _____

7. $25 \cdot \frac{3}{7} =$ _____

8. $12 \cdot \frac{4}{5} =$ _____

9. $5 \cdot \frac{2}{12} =$ _____

10. $9 \cdot \frac{2}{3} =$ _____

Write an equation. Then solve. *Show your work.*

11. Cal's shoe is $\frac{3}{4}$ foot long. He used his shoe to measure his bedroom and found that it was 15 shoes long. What is the length of Cal's room in feet?

_____

12. The cafeteria at a summer camp gives each camper $\frac{2}{3}$ cup of juice for breakfast. This morning, 50 campers had juice for breakfast. How much juice did the cafeteria serve in all?

_____

© Houghton Mifflin Harcourt Publishing Company

Name _____ Date _____

Remembering

Solve each problem.

1. $24 \div 8 + 9 = h$

_____

2. $(14 \div 2) - (3 \times 2) = l$

_____

3. $20 - (5 \times 4) = p$

_____

4. $(2 \times 9) + 9 = g$

_____

5. $(3 + 7) \times (2 + 4) = m$

_____

6. $(9 \div 3) + (5 - 4) = t$

_____

Solve. *Show your work.*

7. A baby weighs 7 pounds 2 ounces at birth. How many ounces does the baby weigh?

_____

8. Jack bought 2 quarts of motor oil. His car took 1 quart and another half quart. How many cups of oil does he have left?

_____

Multiply.

9. $6 \times \frac{1}{7} =$ _____

10. $5 \times \frac{3}{8} =$ _____

11. $2 \times \frac{9}{10} =$ _____

12. $8 \times \frac{3}{4} =$ _____

13. $3 \times \frac{1}{3} =$ _____

14. $15 \times \frac{3}{11} =$ _____

15. **Stretch Your Thinking** Write a word problem using the whole number 4 and the fraction $\frac{3}{8}$. Then solve your problem.

_____

_____

_____

© Houghton Mifflin Harcourt Publishing Company

6-9 Homework

Name _____ Date _____

Add or subtract.

1. $2\frac{2}{3} + 4\frac{1}{3}$

2. $9\frac{7}{9} - 4\frac{5}{9}$

3. $5\frac{4}{5} + 7\frac{3}{5}$

4. $8 - 1\frac{1}{6}$

5. $18\frac{5}{8} + 12\frac{7}{8}$

6. $10\frac{1}{4} - 3\frac{3}{4}$

Multiply. Write your answer as a mixed number or a whole number, when possible.

7. $5 \cdot \frac{1}{5} =$ _____

8. $5 \cdot \frac{4}{7} =$ _____

9. $20 \cdot \frac{3}{10} =$ _____

10. $8 \cdot \frac{1}{6} =$ _____

11. $9 \cdot \frac{7}{12} =$ _____

12. $2 \cdot \frac{4}{9} =$ _____

Write an equation. Then solve. *Show your work.*

13. At the science-club picnic $\frac{2}{3}$ cup of potato salad will be served to each student. If 20 students attend the picnic, how much potato salad will be needed?

_____

14. Skye spent $4\frac{2}{6}$ hours reading over the weekend. If she read $1\frac{5}{6}$ hours on Saturday, how long did she read on Sunday?

_____

© Houghton Mifflin Harcourt Publishing Company

Name _____ Date _____

Remembering

Tell whether 3 is a factor of each number. Write *yes* or *no*.

1. 12 _____

2. 14 _____

3. 38 _____

4. 51 _____

Tell whether each number is a multiple of 6. Write *yes* or *no*.

5. 46 _____

6. 54 _____

7. 21 _____

8. 30 _____

Find the area and perimeter for rectangles with the lengths and widths shown.

9. $l = 7$ units
$w = 8$ units
$A =$ _____
$P =$ _____

10. $l = 2$ units
$w = 4$ units
$A =$ _____
$P =$ _____

11. $l = 7$ units
$w = 5$ units
$A =$ _____
$P =$ _____

Write an equation. Then solve. *Show your work.*

12. Mattie walks $\frac{3}{4}$ mile to school and then back each day. How many miles does she walk to and from school in 5 days?

_____

13. A certain postage stamp is 2 inches long and $\frac{5}{6}$ inches wide. What is the area of the stamp?

_____

14. **Stretch Your Thinking** For a woodworking project, Tyler has cut 14 boards that are each $\frac{3}{4}$ yard and one board that is $2\frac{1}{4}$ yards. What is the total length of the boards Tyler has cut? Show your work.

_____

© Houghton Mifflin Harcourt Publishing Company

6-10 Name Date

Homework

A pizza garden is a smaller version of a pizza farm. You can make a pizza garden at your home or in your community.

1.

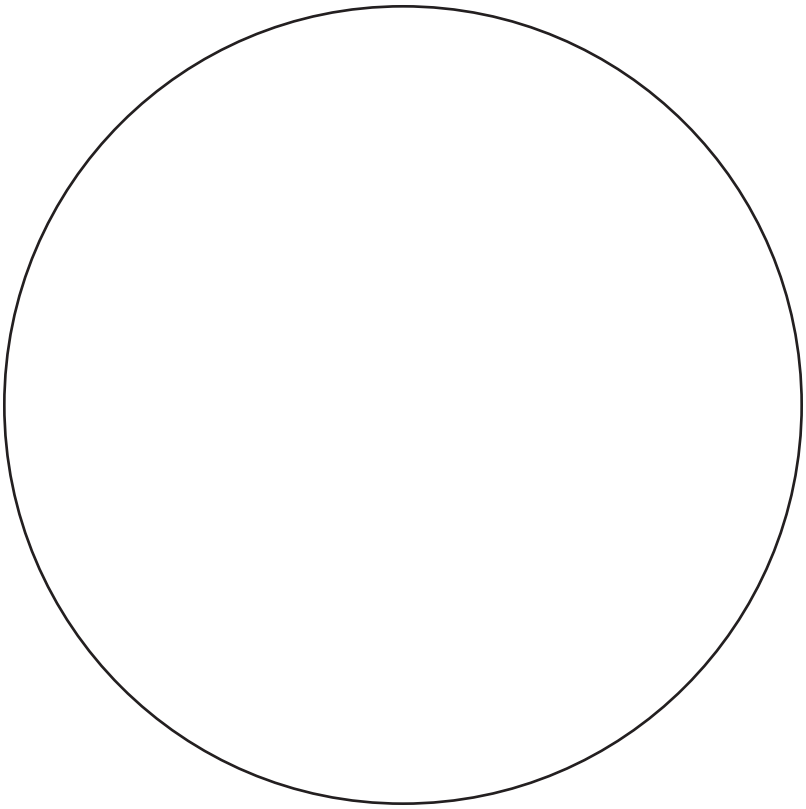

Use the circle below to draw a vegetarian pizza garden with 8 wedges. In each wedge, show one of the following vegetarian ingredients: wheat, fruit, vegetables, Italian herbs, and dairy cows. Use each type of ingredient at least once.

2. What fraction of your pizza garden is made up of wheat or fruit?

_____

3. What fraction of your pizza garden is *not* made up of vegetables?

_____

© Houghton Mifflin Harcourt Publishing Company

 Name _____ Date _____

Remembering

Use the rule to find the next five terms in the pattern.

1. 7, 14, 28, 56, …

Rule: multiply by 2

_____

2. 10, 18, 26, 34, …

Rule: add 8

_____

Use the rule to find the first ten terms in the pattern.

3. First term: 3 Rule: multiply by 2

_____

Solve.

4. A rectangular vegetable garden is 10 yards by 7 yards. What is the perimeter of the garden in feet?

_____

_____

Multiply. Change fractions greater than 1 to mixed numbers or whole numbers.

5. $7 \cdot \frac{3}{5} =$ _____ **6.** $12 \cdot \frac{1}{2} =$ _____ **7.** $9 \cdot \frac{3}{10} =$ _____

8. Stretch Your Thinking The table shows the amount of snowfall, in inches, during the winter months last year and this year. How much would it have to snow in February this year for the total snowfall this winter to be the same as last winter? Show your work.

Last Year			This Year		
Dec.	Jan.	Feb.	Dec.	Jan.	Feb.
$12\frac{7}{8}$	$17\frac{1}{8}$	$26\frac{3}{8}$	$35\frac{5}{8}$	$11\frac{1}{8}$	?

_____

_____

© Houghton Mifflin Harcourt Publishing Company

7-1 Homework

Name _____ Date _____

Write > or < to make each statement true.

1. $\frac{1}{5}$ ◯ $\frac{1}{4}$
2. $\frac{6}{10}$ ◯ $\frac{5}{10}$
3. $\frac{4}{10}$ ◯ $\frac{4}{12}$
4. $\frac{3}{5}$ ◯ $\frac{4}{5}$
5. $\frac{3}{6}$ ◯ $\frac{3}{8}$
6. $\frac{7}{100}$ ◯ $\frac{8}{100}$

Solve. Explain your answers. *Show your work.*

7. Juan took $\frac{2}{12}$ of the fruit salad and Harry took $\frac{3}{12}$ of the same salad. Who took more of the salad?

_____

_____

_____

8. Kim drank $\frac{1}{3}$ of a carton of milk. Joan drank $\frac{1}{4}$ of a carton. Who drank more?

_____

_____

9. Maria read $\frac{3}{8}$ of a story. Darren read $\frac{3}{6}$ of the same story. Who read more of the story?

_____

_____

_____

10. Write 2 things you learned today about comparing fractions.

_____

_____

_____

11. Write and solve a fraction word problem of your own.

_____

_____

_____

© Houghton Mifflin Harcourt Publishing Company

Name _____ Date _____

Remembering

Divide.

1. $6\overline{)273}$

2. $2\overline{)1{,}935}$

3. $7\overline{)812}$

Write = or ≠ to make each statement true.

4. $16 - 4 \bigcirc 2$

5. $20 + 8 \bigcirc 30 - 2$

6. $9 - 4 \bigcirc 12$

7. $48 \bigcirc 24 + 24$

8. $50 + 3 + 8 \bigcirc 71$

9. $13 + 15 \bigcirc 15 + 13$

Solve each equation.

10. $18 \div s = 9$

$s =$ _____

11. $m = 8 \times 4$

$m =$ _____

12. $p \div 10 = 7$

$p =$ _____

13. $t \times 12 = 60$

$t =$ _____

14. $3 \times y = 18$

$y =$ _____

15. $j = 42 \div 6$

$j =$ _____

16. Stretch Your Thinking Ellen, Fern, and Kyle are all drinking milk from the same size cartons in the cafeteria. Ellen's carton is $\frac{3}{7}$ full. Fern's carton is $\frac{3}{10}$ full. Kevin's carton is $\frac{3}{4}$ full. Who has the least milk left in their carton? Explain how you know.

_____

_____

_____

_____

_____

_____

© Houghton Mifflin Harcourt Publishing Company

7-2

Homework

Name _____ Date _____

1.

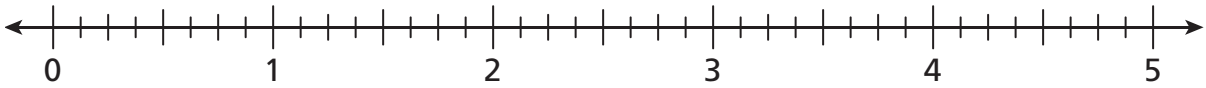

Use the number line to compare the fractions or mixed numbers. Write > or < to make the statement true.

a. $\frac{3}{4}$ ◯ $\frac{5}{8}$ **b.** $1\frac{1}{4}$ ◯ $\frac{3}{2}$ **c.** $\frac{9}{4}$ ◯ $2\frac{1}{2}$ **d.** $\frac{7}{2}$ ◯ $\frac{17}{8}$

e. $4\frac{2}{4}$ ◯ $4\frac{5}{8}$ **f.** $4\frac{1}{2}$ ◯ $\frac{33}{8}$ **g.** $1\frac{3}{4}$ ◯ $1\frac{7}{8}$ **h.** $1\frac{1}{2}$ ◯ $1\frac{1}{8}$

2.

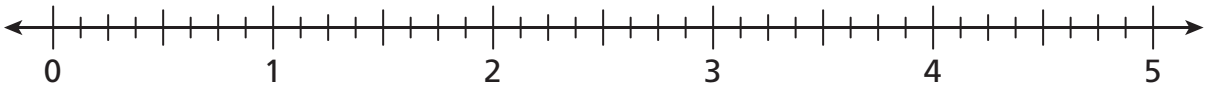

Mark and label the letter of each fraction or mixed number on the number line.

a. $\frac{3}{8}$ **b.** $\frac{3}{4}$ **c.** $1\frac{1}{2}$ **d.** $2\frac{1}{8}$ **e.** $2\frac{7}{8}$

f. $3\frac{1}{4}$ **g.** $3\frac{5}{8}$ **h.** $4\frac{2}{4}$ **i.** $4\frac{6}{8}$ **j.** $4\frac{7}{8}$

The list below shows the amount of fruit purchased from the market.

Fruit Purchases (lb = pounds)

apples $2\frac{1}{8}$ lb	bananas $2\frac{3}{8}$ lb
grapes $2\frac{2}{3}$ lb	oranges $3\frac{1}{10}$ lb

3. Decide if each weight is closer to 2 pounds, $2\frac{1}{2}$ pounds, or 3 pounds. Write *closer to 2 pounds, closer to* $2\frac{1}{2}$ *pounds,* or *closer to 3 pounds.*

a. apples _____ **b.** bananas _____

c. grapes _____ **d.** oranges _____

4. Which purchase had a greater weight?

a. apples or grapes _____ **b.** oranges or bananas _____

© Houghton Mifflin Harcourt Publishing Company

Name _____ Date _____

Remembering

Solve, using any method.

1. $8\overline{)1{,}219}$ **2.** $3\overline{)7{,}149}$ **3.** $4\overline{)4{,}038}$

Solve each comparison problem.

4. Mateo read 2,382 pages in a book series over the summer. This is 3 times the number of pages as his younger brother read over the summer. How many pages did Mateo's brother read over the summer?

_____

5. In Jen's town, there was 9 inches of snow in a year. In her cousin's town, there was 216 inches of snow in the same year. How many times the number of inches of snow was there in the cousin's town as in Jen's town?

_____

Write < or > to make each statement true.

6. $\frac{2}{5}$ ◯ $\frac{4}{5}$ **7.** $\frac{1}{8}$ ◯ $\frac{3}{8}$ **8.** $\frac{4}{5}$ ◯ $\frac{4}{6}$

9.

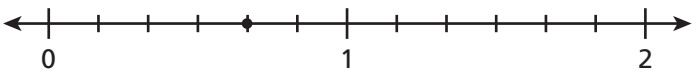

Stretch Your Thinking Dakota says the point on the number line shown here is $\frac{4}{5}$. His teacher says that he is reading the number line incorrectly. What is Dakota's error? What is the correct fraction?

_____

_____

_____

_____

© Houghton Mifflin Harcourt Publishing Company

7-3 Name Date

Homework

1. Draw a small square, a medium square, and a large square. Shade $\frac{1}{6}$ of each.

2. Draw a small circle, a medium circle, and a large circle. Shade $\frac{3}{4}$ of each.

3. Draw a short rectangle, a medium rectangle, and a long rectangle. Shade $\frac{3}{5}$ of each.

4. Look at the different size shapes you shaded in Problems 1–3. Describe what they show about fractions of different wholes.

_____

_____

_____

Solve. *Show your work.*

5. Kris ate $\frac{3}{8}$ of a pizza and Kim ate $\frac{4}{8}$ of the same pizza. Did they eat the whole pizza? Explain.

_____

6. Amena ate $\frac{1}{2}$ of a sandwich. Lavonne ate $\frac{1}{2}$ of a different sandwich. Amena said they ate the same amount. Lavonne said Amena ate more. Could Lavonne be correct? Explain your thinking.

_____

_____

_____

© Houghton Mifflin Harcourt Publishing Company

Name _____ Date _____

Remembering

Add or subtract.

1. 8,159
+2,713

2. 54,992
+ 8,317

3. 625,000
−139,256

Use an equation to solve.

4. Chad harvested 39 potatoes from his garden. He kept 11 for himself and shared the remaining potatoes evenly among his 4 neighbors. How many potatoes did each neighbor get?

_____

5.

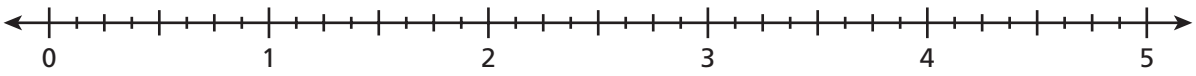

Mark and label the point for each fraction or mixed number with its letter.

a. $3\frac{1}{8}$ **b.** $1\frac{2}{4}$ **c.** $\frac{3}{4}$ **d.** $4\frac{7}{8}$ **e.** $2\frac{1}{8}$

f. $\frac{5}{8}$ **g.** $2\frac{1}{4}$ **h.** $1\frac{3}{8}$ **i.** $3\frac{6}{8}$ **j.** $4\frac{1}{2}$

6. Stretch Your Thinking Raylene made a bracelet with 28 beads. She also made a necklace with twice the number of beads as the bracelet. If $\frac{1}{2}$ of the beads on the bracelet are green and $\frac{1}{4}$ of the beads on the necklace are green, does the bracelet, the necklace, or neither have more green beads? Explain.

_____

_____

_____

_____

© Houghton Mifflin Harcourt Publishing Company

Name _____ Date _____

Use the fraction strips to show how each pair is equivalent.

1.

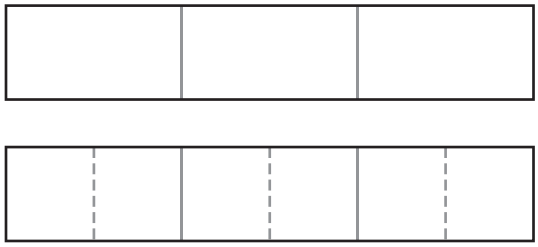

$\frac{1}{3}$ and $\frac{2}{6}$

$\frac{1}{3} = \frac{1 \times \square}{3 \times \square} = \frac{2}{6}$

2.

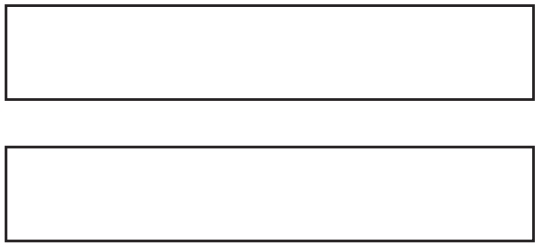

$\frac{3}{4}$ and $\frac{9}{12}$

$\frac{3}{4} = \frac{3 \times \square}{4 \times \square} = \frac{9}{12}$

3.

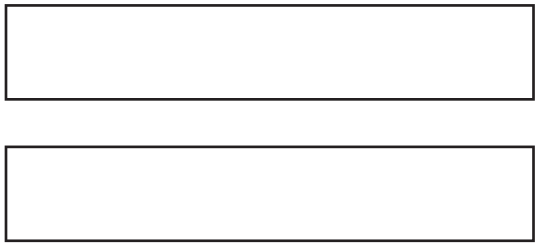

$\frac{2}{5}$ and $\frac{4}{10}$

$\frac{2}{5} = \frac{2 \times \square}{5 \times \square} = \frac{4}{10}$

4.

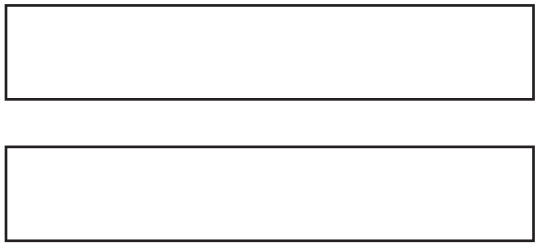

$\frac{2}{4}$ and $\frac{6}{12}$

$\frac{2}{4} = \frac{2 \times \square}{4 \times \square} = \frac{6}{12}$

Complete to show how the fractions are equivalent.

5. $\frac{5}{6}$ and $\frac{35}{42}$

$\frac{5}{6} = \frac{5 \times \square}{6 \times \square} = \frac{35}{42}$

6. $\frac{4}{10}$ and $\frac{40}{\square}$

$\frac{4}{10} = \frac{4 \times 10}{10 \times \square} = \frac{\square}{\square}$

Complete.

7. $\frac{4}{5} = \frac{4 \times \square}{5 \times \square} = \frac{\square}{45}$

8. $\frac{2}{5} = \frac{2 \times \square}{5 \times \square} = \frac{\square}{40}$

9. $\frac{3}{8} = \frac{3 \times \square}{8 \times \square} = \frac{18}{\square}$

© Houghton Mifflin Harcourt Publishing Company

Name _____ Date _____

Remembering

Solve. Then explain the meaning of the remainder.

1. Doris is putting together gift bags. She has 53 favors to divide evenly among gift bags for 7 guests. How many favors will each guest get?

_____

_____

_____

_____

Solve each problem.

2. $2 \times 9 + 5 = r$

_____

3. $36 \div (20 - 8) = t$

_____

Solve.

4. Mattie and Leah each bought an ice cream cone for the same price. Mattie said it cost her $\frac{2}{3}$ of her allowance. Leah said it cost her $\frac{1}{3}$ of her allowance. Who gets more allowance? Explain.

_____

_____

_____

5. Stretch Your Thinking Omar cuts a pizza into 4 slices and takes 3 of the slices. He says that he would have the same amount of pizza if he cut the pizza into 8 slices and takes 6 of the slices. Paul says he can cut the pizza into 16 slices and take 12 slices to have the same amount. Who is correct? Explain.

_____

_____

_____

_____

_____

_____

© Houghton Mifflin Harcourt Publishing Company

Name _____ Date _____

Shade the fraction bar to show the fraction of items sold. Group the unit fractions to form an equivalent fraction in simplest form. Show your work numerically.

1. The manager of Fantasy Flowers made 8 bouquets of wild flowers. By noon, she sold 2 of the bouquets. What fraction did she sell?

$\frac{1}{8}$	$\frac{1}{8}$	$\frac{1}{8}$	$\frac{1}{8}$	$\frac{1}{8}$	$\frac{1}{8}$	$\frac{1}{8}$	$\frac{1}{8}$

Group size: _____ Fraction of bouquets sold: $\frac{2 \div}{8 \div} =$ _____

2. A car dealer had 12 red cars on his lot at the beginning of the month. The first week he sold 8 of them. What fraction did he sell that week?

$\frac{1}{12}$	$\frac{1}{12}$	$\frac{1}{12}$	$\frac{1}{12}$	$\frac{1}{12}$	$\frac{1}{12}$	$\frac{1}{12}$	$\frac{1}{12}$	$\frac{1}{12}$	$\frac{1}{12}$	$\frac{1}{12}$	$\frac{1}{12}$

Group size: _____ Fraction of red cars sold: $\frac{8 \div}{12 \div} =$ _____

3. A music store received 10 copies of a new CD. They sold 6 of them in the first hour. What fraction did the store sell in the first hour?

$\frac{1}{10}$	$\frac{1}{10}$	$\frac{1}{10}$	$\frac{1}{10}$	$\frac{1}{10}$	$\frac{1}{10}$	$\frac{1}{10}$	$\frac{1}{10}$	$\frac{1}{10}$	$\frac{1}{10}$

Group size: _____ Fraction of CDs sold: $\frac{6 \div}{10 \div} =$ _____

Simplify each fraction.

4. $\frac{8 \div}{10 \div} =$ _____

5. $\frac{6 \div}{12 \div} =$ _____

6. $\frac{25 \div}{100 \div} =$ _____

7. $\frac{4 \div}{8 \div} =$ _____

© Houghton Mifflin Harcourt Publishing Company

Name _____ Date _____

Remembering

Tell whether 4 is a factor of each number. Write *yes* or *no*.

1. 12 _____

2. 20 _____

3. 10 _____

4. 26 _____

Tell whether each number is a multiple of 3. Write *yes* or *no*.

5. 15 _____

6. 32 _____

7. 27 _____

8. 25 _____

Name the fraction for each sum of unit fractions.

9. $\frac{1}{8} + \frac{1}{8} + \frac{1}{8} + \frac{1}{8} + \frac{1}{8} =$ _____

10. $\frac{1}{12} + \frac{1}{12} + \frac{1}{12} + \frac{1}{12} + \frac{1}{12} + \frac{1}{12} =$ _____

11. $\frac{1}{9} + \frac{1}{9} + \frac{1}{9} + \frac{1}{9} + \frac{1}{9} + \frac{1}{9} + \frac{1}{9} =$ _____

Complete.

12. $\frac{3}{5} = \frac{3 \times \square}{5 \times \square} = \frac{21}{\square}$

13. $\frac{2}{9} = \frac{2 \times \square}{9 \times \square} = \frac{\square}{36}$

14. $\frac{5}{6} = \frac{5 \times \square}{6 \times \square} = \frac{15}{\square}$

15. Stretch Your Thinking Explain two different ways to simplify $\frac{6}{12}$.

_____

_____

_____

_____

_____

© Houghton Mifflin Harcourt Publishing Company

Name _____ Date _____

1.

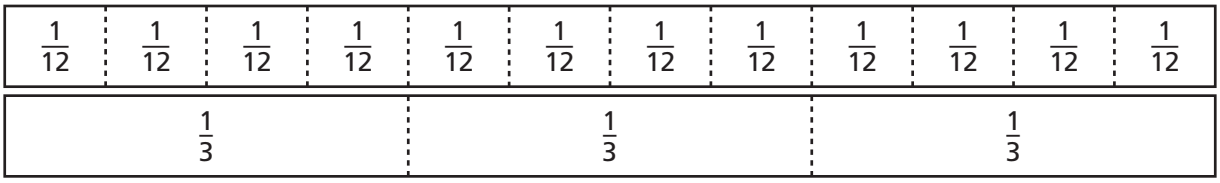

Use the fraction strips to compare the fractions $\frac{7}{12}$ and $\frac{2}{3}$.

$\frac{7}{12}$ ◯ $\frac{2}{3}$

2.

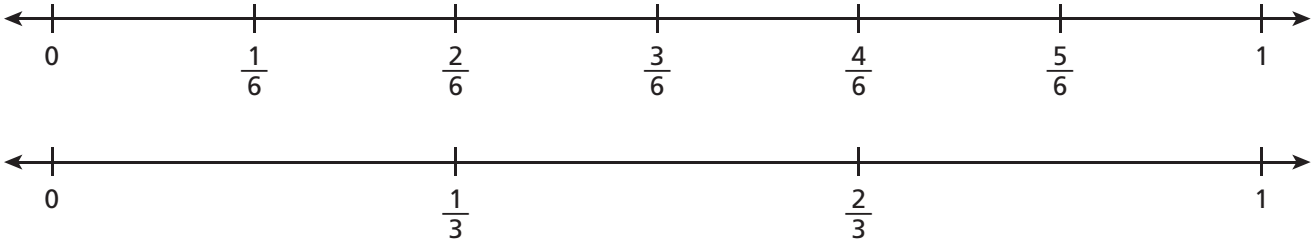

Use the number lines to compare the fractions $\frac{5}{6}$ and $\frac{2}{3}$.

$\frac{5}{6}$ ◯ $\frac{2}{3}$

Compare. Write >, <, or =.

3. $\frac{1}{6}$ ◯ $\frac{3}{5}$

4. $\frac{7}{8}$ ◯ $\frac{3}{4}$

5. $\frac{1}{4}$ ◯ $\frac{3}{10}$

6. $\frac{7}{10}$ ◯ $\frac{5}{8}$

7. $\frac{2}{3}$ ◯ $\frac{1}{2}$

8. $\frac{2}{5}$ ◯ $\frac{7}{10}$

© Houghton Mifflin Harcourt Publishing Company

Name _____ Date _____

Remembering

Write a number sentence to answer each question.

1. How many meters are equal to 58 kilometers?

_____

2. How many millimeters are equal to 17 centimeters?

_____

Name the fraction that will complete each equation.

3. $1 = \frac{4}{4} = \frac{1}{4} + \_\_\_\_$

4. $1 = \frac{8}{8} = \frac{2}{8} + \_\_\_\_$

5. $1 = \frac{6}{6} = \frac{1}{6} + \_\_\_\_$

Simplify each fraction.

6. $\frac{12 \div \square}{15 \div \square} = \_\_\_\_$

7. $\frac{48 \div \square}{56 \div \square} = \_\_\_\_$

8. $\frac{28 \div \square}{36 \div \square} = \_\_\_\_$

9. $\frac{15 \div \square}{40 \div \square} = \_\_\_\_$

10. **Stretch Your Thinking** Kathleen, Penny, and Megan all order 12-ounce smoothies. After 5 minutes, Kathleen still has $\frac{3}{4}$ left, Penny has $\frac{5}{6}$ left, and Megan has $\frac{5}{8}$ left. Who has the least amount of smoothie in their cup? Who has the greatest? Explain.

_____

_____

_____

_____

_____

_____

_____

© Houghton Mifflin Harcourt Publishing Company

7-7 Homework

Name _____ Date _____

Tyler asked his classmates the distance in miles from their home to the school. The distances they named are shown in the table.

Distance from Home to School (in miles)	Number of Students
$\frac{2}{8}$	5
$\frac{3}{8}$	3
$\frac{4}{8}$	4
$\frac{5}{8}$	5
$\frac{6}{8}$	3
$\frac{7}{8}$	7

1.

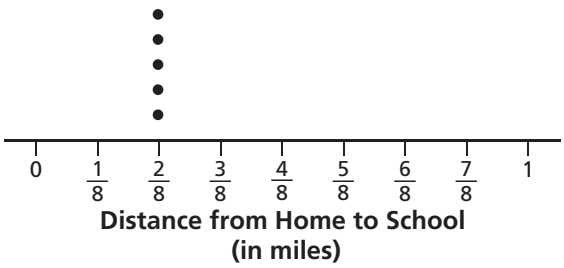

Make a line plot of the data.

2. How many students did Tyler ask in all? Explain how you know.

_____

3. Find the difference between the greatest distance and the least distance.

_____

4. Layla lives the least distance from the school. Her friend Geneva lives $\frac{3}{8}$ mile from her. Geneva walked to Layla's house. Then the two girls walked to school together. How far did Geneva walk altogether?

_____

© Houghton Mifflin Harcourt Publishing Company

Name _____ Date _____

Remembering

Complete.

1. How many liters are equal to 39 kL? _____
2. How many milligrams are equal to 4 cg? _____

Solve.

3. $\frac{5}{9} + \frac{2}{9} =$ _____
4. $\frac{4}{6} - \frac{1}{6} =$ _____
5. $\frac{10}{11} - \frac{3}{11} =$ _____

Use a common denominator to compare the fractions.
Write $<$, $=$, or $>$ to make a true statement.

6. $\frac{9}{10}$ ◯ $\frac{2}{3}$
7. $\frac{5}{8}$ ◯ $\frac{3}{5}$
8. $\frac{2}{3}$ ◯ $\frac{5}{6}$
9. $\frac{4}{14}$ ◯ $\frac{2}{7}$
10. $\frac{4}{5}$ ◯ $\frac{4}{10}$
11. $\frac{6}{8}$ ◯ $\frac{5}{6}$

12.

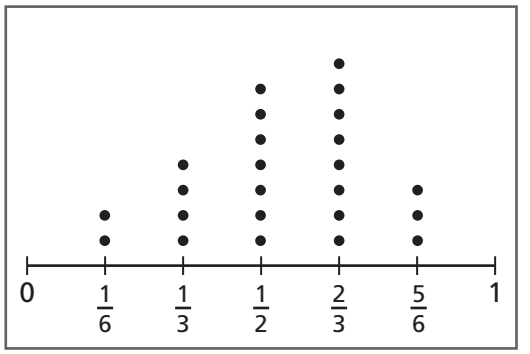

Stretch Your Thinking Mr. Brady asked his students how long it took each of them to complete their homework from the previous night. He presented the results in the line plot shown. How many minutes did the greatest number of students take to do their homework? How many combined hours did those particular students spend on homework? Explain.

Time on Homework (in hours)

_____

_____

_____

_____

_____

_____

© Houghton Mifflin Harcourt Publishing Company

Name _____ Date _____

Use the visual to fill in each blank.

1.

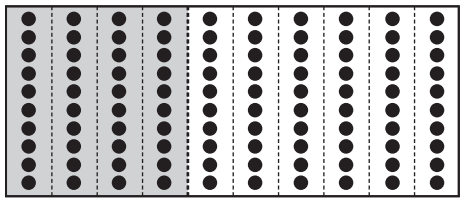

The shaded part of the whole represents:

$\frac{40}{100}$ = _____ of _____ equal parts and the decimal _____.

$\frac{4}{10}$ = _____ of _____ equal parts and the decimal _____.

2.

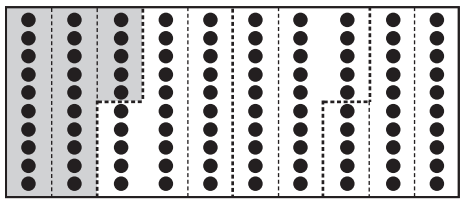

The shaded part of the whole represents:

$\frac{25}{100}$ = _____ of _____ equal parts, $\frac{1}{4}$ = _____ of _____ equal parts, and the decimal _____.

3. The shaded part of the whole represents:

$\frac{110}{100}$ = _____ of _____ equal parts, $\frac{11}{10}$ = _____ of _____ equal parts,

$1\frac{1}{10}$ = _____ whole and _____ of _____ equal parts, and the decimal _____.

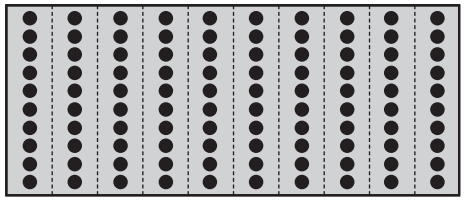

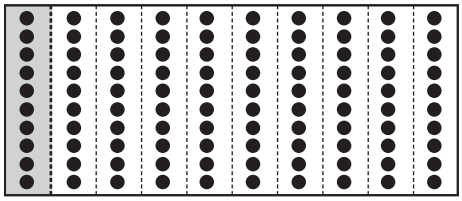

Solve.

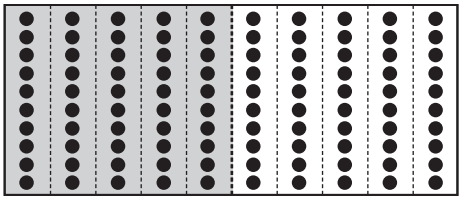

4. Juan shaded a part of the whole. Four fractions represent the shaded part of the whole. List each fraction. Explain how each fraction relates to the shaded part of the whole.

_____

_____

_____

© Houghton Mifflin Harcourt Publishing Company

Name _____ Date _____

Remembering

Convert each measurement.

1. 12 hrs = _____ min

2. 2 months = _____ wks

3. 43 min = _____ sec

4. 6 days = _____ hrs

Write the equivalent mixed number.

5. $\frac{12}{5}$ = _____

6. $\frac{19}{4}$ = _____

7. $\frac{15}{2}$ = _____

8. $\frac{29}{3}$ = _____

9. $\frac{49}{8}$ = _____

10. $\frac{37}{6}$ = _____

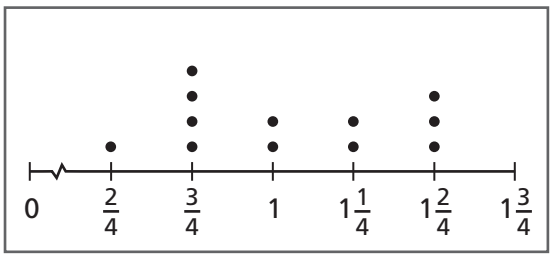

The line plot shows how much hair Emmy had cut each time she went to the hair dresser this year. Use the line plot to answer Exercises 11–12.

11. How many times did Emmy get her hair cut in the year?

_____

12. How much longer was the length of hair Emmy had cut most often than the length of hair she had cut least often?

_____

Length of Hair Cut (inches)

13. Stretch Your Thinking Milo has 3 quarters in his right pocket and 8 dimes in his left pocket. Show the amount of money Milo has in each pocket as a sum of fractions and as a sum of decimals. In which pocket is there more money?

_____

_____

_____

_____

_____

© Houghton Mifflin Harcourt Publishing Company

7-9 Name _____ Date _____

Homework

Write a fraction and a decimal number to show what part of each bar is shaded.

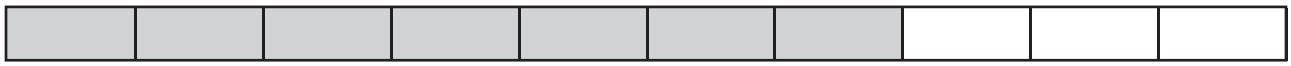

1. Fraction: _____ Decimal Number: _____

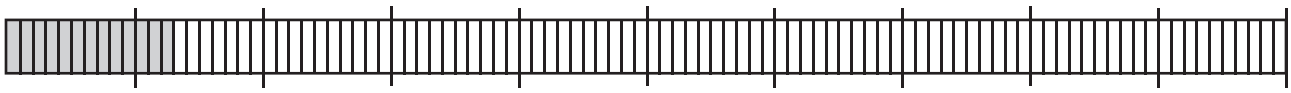

2. Fraction: _____ Decimal Number: _____

Write these amounts as decimal numbers.

3. 5 tenths _____ **4.** 9 hundredths _____ **5.** 56 hundredths _____

6. $\frac{80}{100}$ _____ **7.** $\frac{3}{10}$ _____ **8.** $\frac{1}{100}$ _____

9. 3 cents _____ **10.** 2 quarters _____ **11.** 3 nickels _____

Answer the questions below.

12. If you took a test with 10 questions and got 7 of them right, what decimal part would that be? _____ What decimal part did you get wrong? _____

13. If you had a dollar and spent 5 cents, what decimal amount did you spend? _____ What decimal amount do you have left? _____

14. If you had a bag of 100 beads and used 40, what decimal number did you use? Express this number in both tenths and hundredths._____ _____

15. If you had to travel 100 miles and went 25 miles, what decimal part of the trip did you travel? _____ What decimal part of the trip do you still have left? _____

© Houghton Mifflin Harcourt Publishing Company

Name _____ Date _____

Remembering

Convert.

1. 7 ft = _____ in.

2. 4 mi = _____ yd

3. 15 yd = _____ ft

4. 2 yd = _____ in.

Add or subtract.

5. $8\frac{4}{8} + 2\frac{2}{8}$

6. $1\frac{1}{3} + 7\frac{1}{3}$

7. $5\frac{11}{12} - 1\frac{5}{12}$

8. $8\frac{2}{5} - 7\frac{4}{5}$

Use the visual to fill in each blank.

9.

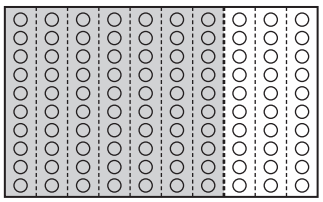

The shaded part of the whole represents:

$\frac{70}{100}$ represents _____ of _____ equal parts and the decimal _____.

$\frac{7}{10}$ represents _____ of _____ equal parts and the decimal _____.

10. Stretch Your Thinking Rosemary put 7 dimes and 3 pennies in a tip jar at the café. Show this amount as a decimal and as a fraction. How much more change would Rosemary have to put in the tip jar to make a whole dollar?

_____

_____

© Houghton Mifflin Harcourt Publishing Company

Name _____ Date _____

Write the decimal numbers that come next.

1. 0.05 0.06 0.07 _____ _____ _____ _____

2. 0.26 0.27 0.28 _____ _____ _____ _____

3. 0.3 0.4 0.5 _____ _____ _____ _____

Write each number in decimal form.

4. 9 tenths _____ **5.** 5 hundredths _____ **6.** 29 hundredths _____

7. $\frac{73}{100}$ _____ **8.** $\frac{2}{10}$ _____ **9.** $\frac{8}{100}$ _____

10. 4 pennies _____ **11.** 3 quarters _____ **12.** 6 dimes and 1 nickel _____

Solve.

A small jar contains 4 white gumballs and 6 red gumballs.

13. What decimal number shows which part of the gumballs are red? _____

14. What decimal number shows which part of the gumballs are white? _____

15. A large jar of 100 gumballs has the same fractions of red gumballs and white gumballs as the small jar. How many gumballs in the large jar are red? _____ How many are white? _____

A sidewalk has 100 squares. There are cracks in 9 of the squares.

16. What decimal number shows what part of the sidewalk is cracked? _____

17. What fraction shows what part of the sidewalk is cracked? _____

Write each decimal tenth as a decimal hundredth.

18. 0.6 = _____ **19.** 0.2 = _____ **20.** 0.5 = _____

© Houghton Mifflin Harcourt Publishing Company

Name _____ Date _____

Remembering

Solve. *Show your work.*

1. Mena bought a 1-gallon jug of water. How many 2-cup servings are in the jug?

_____

2. Kaden's filled backpack weighs 7 pounds. How many ounces does the backpack weigh?

_____

Add or subtract.

3. $\frac{7}{8} - \frac{3}{8} =$
4. $\frac{1}{4} + \frac{3}{4} =$
5. $10\frac{11}{12} - 5\frac{4}{12} =$
6. $\frac{2}{3} + \frac{2}{3} =$
7. $\frac{4}{9} + 3\frac{4}{9} =$
8. $8\frac{5}{6} - 4\frac{4}{6} =$

Write these amounts as decimal numbers.

9. 8 tenths _____
10. 5 hundredths _____
11. 27 hundredths _____
12. $\frac{2}{100}$ _____
13. $\frac{93}{100}$ _____
14. $\frac{7}{10}$ _____
15. 46 pennies _____
16. 3 nickels _____
17. 9 dimes _____

18. **Stretch Your Thinking** Ben says that 0.80 is greater than 0.8 because 80 is greater than 8. Explain his error.

_____

_____

_____

_____

_____

_____

_____

© Houghton Mifflin Harcourt Publishing Company

Name _____ Date _____

Write each number in decimal form.

1. 6 tenths _____
2. 85 hundredths _____
3. 9 hundredths _____
4. 7 tenths _____
5. $\frac{4}{100}$ _____
6. $2\frac{9}{10}$ _____
7. $\frac{23}{10}$ _____
8. $11\frac{3}{100}$ _____
9. 6 cents _____
10. twelve *and* 5 tenths _____
11. thirty *and* 25 hundredths _____

Write each decimal in expanded form.

12. 27.9 _____
13. 153.76 _____
14. 203.06 _____

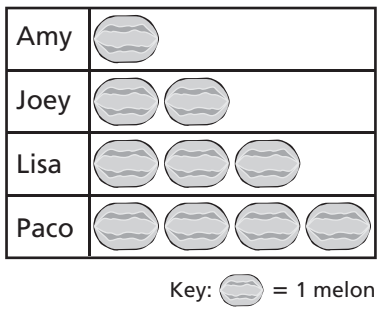

Use the graph to answer questions 15–17.

Melons Picked

15. What decimal part of all the melons did Amy pick? _____
16. What decimal part of all the melons did Paco pick? _____
17. What decimal part of all the melons did Joey and Lisa pick together? _____

Solve.

18. A centipede has 100 legs. What decimal part is one leg? _____
19. At a banquet, each cake was cut into 100 pieces. The guests ate 4 whole cakes and all but one piece of another. What decimal number represents the number of cakes that were eaten? _____
20. Miguel earned $10 and saved $3. What decimal part did he save? _____
21. Jing earned $100, and saved $30. What decimal part did she save? _____

© Houghton Mifflin Harcourt Publishing Company

Name _____ Date _____

Remembering

Add or subtract.

1. 5,000 − 3,296

2. 286,361 + 45,743

3. 863,542 − 794,815

Multiply.

4. $4 \times \frac{1}{5} =$

5. $9 \times \frac{2}{3} =$

6. $3 \times \frac{7}{8} =$

7. $2 \times \frac{5}{12} =$

8. $5 \times \frac{6}{7} =$

9. $7 \times \frac{9}{10} =$

Write the decimal numbers that come next.

10. 0.03 0.04 0.05 _____ _____ _____ _____

11. 0.2 0.3 0.4 _____ _____ _____ _____

12. 0.75 0.76 0.77 _____ _____ _____ _____

Write each decimal tenth as a decimal hundredth.

13. 0.4 = _____

14. 0.9 = _____

15. 0.1 = _____

16. 0.3 = _____

17. 0.5 = _____

18. 0.7 = _____

19. Stretch Your Thinking A handful of paperclips is 5.2 grams. A handful of push pins is 500 centigrams. Which handful weighs more? Explain.

_____

_____

_____

_____

© Houghton Mifflin Harcourt Publishing Company

Name _____ Date _____

Write these amounts as decimal numbers.

1. 4 tenths _____
2. 72 hundredths _____
3. 6 hundredths _____
4. 8 cents _____
5. $\frac{68}{100}$ _____
6. $9\frac{4}{10}$ _____
7. $\frac{16}{100}$ _____
8. $6\frac{7}{100}$ _____
9. 30 hundredths _____

Circle the number that does not have the same value as the others.

10. 0.95 0.950 0.905
11. 0.2 0.20 0.02
12. 0.730 0.703 0.73
13. 1.6 1.60 1.06
14. 0.59 5.90 $\frac{59}{100}$
15. 0.08 0.008 0.080

Write >, <, or = to compare these numbers.

16. 4.67 ◯ 12.7
17. 0.35 ◯ 0.4
18. 4.58 ◯ 1.25
19. 8.3 ◯ 0.83
20. 0.92 ◯ 0.91
21. 2.3 ◯ 0.84
22. 10.1 ◯ 10.01
23. 7.4 ◯ 0.74

The table shows how far four students jumped in the long jump contest. Use the table to answer the questions.

24. Whose jump was longest? _____
25. Whose jump was shortest? _____
26. Which two students jumped the same distance? _____

Long Jump Contest

Name	Length of Jump
Joshua	1.60 meters
Amanda	1.59 meters
Hester	1.7 meters
Miguel	1.6 meters

© Houghton Mifflin Harcourt Publishing Company

Name _____ Date _____

Remembering

Choose a measurement unit for each rectangle and find the area and perimeter. Show your work.

1. 11 by 8

_____

_____

2. 5 by 9

_____

_____

3. 2 by 6

_____

_____

Multiply.

4. $5 \cdot \frac{2}{3} =$ _____

5. $12 \cdot \frac{1}{5} =$ _____

6. $8 \cdot \frac{4}{7} =$ _____

7. $6 \cdot \frac{3}{8} =$ _____

Solve.

8. There are 10 servings in a bag of pretzels. At a school picnic, 3 whole bags are eaten and 7 servings of another bag. What decimal number represents the number of bags of pretzels that are eaten?

_____

9. **Stretch Your Thinking** Lance says that you can compare any decimal numbers the way that you alphabetize words. You can tell which number is less (or which word comes first in the dictionary) by comparing each digit (or letter) from left to right. Is Lance's thinking correct? Give a numerical example to explain your reasoning.

_____

_____

_____

_____

_____

© Houghton Mifflin Harcourt Publishing Company

7-13 Name _____ Date _____

Homework

Write >, <, or = to compare these numbers.

1. $\frac{3}{4}$ ◯ $\frac{2}{8}$

2. $\frac{4}{10}$ ◯ $\frac{4}{5}$

3. $1\frac{3}{6}$ ◯ $2\frac{3}{6}$

4. $1\frac{1}{6}$ ◯ $1\frac{1}{4}$

5. $2\frac{7}{8}$ ◯ $2\frac{3}{7}$

6. $1\frac{4}{9}$ ◯ $1\frac{5}{10}$

Complete.

7. $\frac{3}{9} = \frac{3 \times \square}{9 \times \square} = \frac{\square}{45}$

8. $\frac{6}{10} = \frac{6 \times \square}{10 \times \square} = \frac{12}{\square}$

9. $\frac{5}{8} = \frac{5 \times \square}{8 \times 8} = \frac{\square}{\square}$

10. $\frac{24}{30} = \frac{24 \div \square}{30 \div \square} = \frac{\square}{5}$

11. $\frac{28}{35} = \frac{28 \div \square}{35 \div 7} = \frac{\square}{\square}$

12. $\frac{6}{18} = \frac{6 \div \square}{18 \div \square} = \frac{1}{\square}$

Solve. *Show your work*

13. Cole lives 2.4 miles from the library. Gwen lives 2.04 miles from the library. Xander lives 2.40 miles from the library. Who lives closest to the library: Cole, Gwen, or Xander?

_____

14. After making his art project, Robbie has $\frac{2}{10}$ yard of rope left. What is $\frac{2}{10}$ written as a decimal?

_____

© Houghton Mifflin Harcourt Publishing Company

7-13 Name _____ Date _____

Remembering

Solve. *Show your work.*

1. A 2-quart bottle of juice has 1,040 calories. Each serving is 1 cup. How many calories are in each serving of the juice?

_____

_____

2. The perimeter of a photograph is 20 inches. The longer side of the photograph is 6 inches. What is the length of the shorter side?

_____

Write an equation. Then solve.

3. Peggy needs $\frac{3}{4}$ cup of flour for each batch of pancakes. If she makes 5 batches of pancakes, how many cups of flour does she use?

_____

Compare. Use < or >.

4. 26.3 ◯ 8.3 **5.** 5.09 ◯ 5.9 **6.** 1.7 ◯ 7.1 **7.** 84.2 ◯ 8.42

8. 9.40 ◯ 9.04 **9.** 57 ◯ 5.7 **10.** 11.28 ◯ 12.8 **11.** 6.31 ◯ 6.13

12. Stretch Your Thinking On the first day of a trip, the Brenner family hikes 2.8 miles. On the second day, they hike $1\frac{2}{5}$ miles along a trail. They take a break, and hike back to where they started. Did they hike more the first day or the second day? Explain.

_____

_____

_____

© Houghton Mifflin Harcourt Publishing Company

8-1 Name Date

Homework

Draw each geometric figure.

1. a point **2.** a ray **3.** an angle

4. Name the angle shown. _____

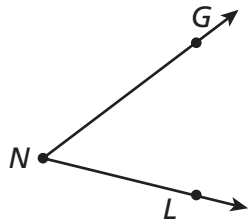

Look at the angles below.

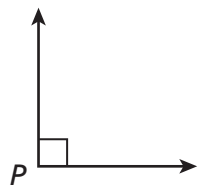

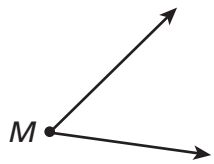

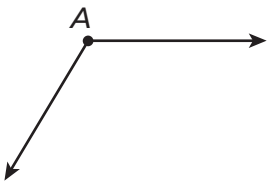

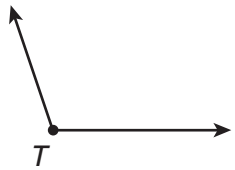

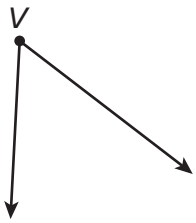

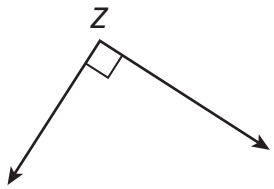

5. Which angles are right angles? _____

6. Which angles are acute angles? _____

7. Which angles are obtuse angles? _____

© Houghton Mifflin Harcourt Publishing Company

 Name _____ Date _____

Remembering

Add or subtract.

1. $5\frac{4}{5} + 3\frac{1}{5}$

2. $12\frac{5}{8} - 4\frac{3}{8}$

3. $3\frac{5}{7} + 9\frac{3}{7}$

4. $6\frac{2}{9} - 2\frac{5}{9}$

Write < or > to make each statement true.

5. $\frac{3}{4}$ ◯ $\frac{1}{4}$

6. $\frac{5}{6}$ ◯ $\frac{5}{4}$

7. $\frac{7}{10}$ ◯ $\frac{7}{12}$

8. $\frac{6}{8}$ ◯ $\frac{4}{8}$

9. $\frac{4}{8}$ ◯ $\frac{4}{12}$

10. $\frac{17}{25}$ ◯ $\frac{21}{25}$

11.

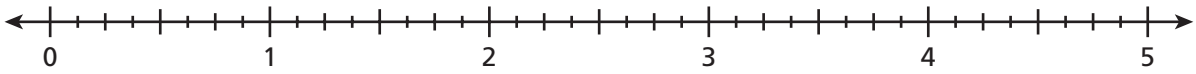

Mark and label the point for each fraction or mixed number with its letter.

a. $2\frac{1}{2}$ **b.** $3\frac{5}{8}$ **c.** $\frac{1}{4}$ **d.** $1\frac{4}{8}$ **e.** $3\frac{1}{8}$

f. $2\frac{3}{4}$ **g.** $3\frac{1}{2}$ **h.** $1\frac{7}{8}$ **i.** $\frac{6}{8}$ **j.** $4\frac{3}{8}$

12. Stretch Your Thinking Two spiders sit on the upper left corner of a window frame. One spider starts walking right along the top of the window frame. The other spider starts walking down along the left side of the window frame. Name each of the following using geometry terms.

a.) the place where the spiders began _____

b.) the walking path of each spider _____

c.) the type of angle formed by their paths _____

© Houghton Mifflin Harcourt Publishing Company

8-2 Homework

Name _____ Date _____

Use a protractor to find the measure of each angle.

1.

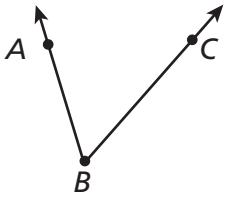

_____

2.

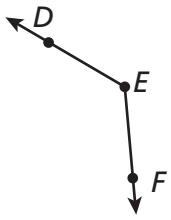

_____

3.

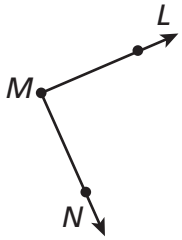

_____

4.

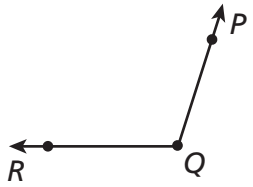

_____

Draw each angle.

5. an angle with measure 75°

6. an angle with measure 150°

7. On a protractor there are two scales. Read one scale to find 44°. What is the measure on the other scale?

_____

8. Which would be greater, the measure of a right angle or the measure of an obtuse angle?

_____

© Houghton Mifflin Harcourt Publishing Company

Name _____ Date _____

Remembering

Solve. *Show your work.*

1. Presley ordered a small popcorn and Ella ordered a medium popcorn. They both ate $\frac{3}{4}$ of their popcorn. Who ate more popcorn? Explain.

_____

_____

2. It takes both Jack and Scott 12 minutes to walk to school. Jack had his headphones on for $\frac{2}{3}$ of the walk and Scott had his on for $\frac{2}{5}$ of the walk. Who had their headphones on longer? Explain.

_____

_____

_____

Draw each geometric figure.

3. a line segment

4. a line

5. an angle

6.

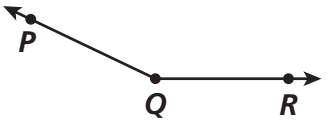

Name the angle shown.

_____

7. Stretch Your Thinking You can think of the two hands of a clock as rays of an angle. What type of angle do you see between the clock hands when the clock shows the following times? Draw a sketch, if you need to.

a.) 3:05 _____

b.) 6:00 _____

c.) 9:10 _____

© Houghton Mifflin Harcourt Publishing Company

Homework

Name _____ Date _____

Use a straightedge and a protractor to draw and shade an angle of each type. Measure and label each angle.

1.

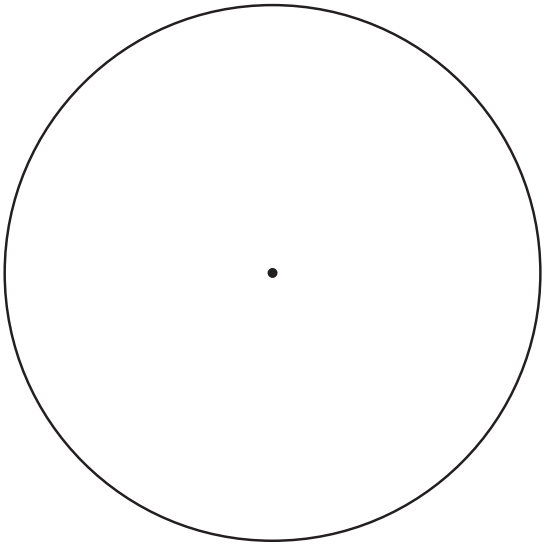

acute angle less than 40°

2.

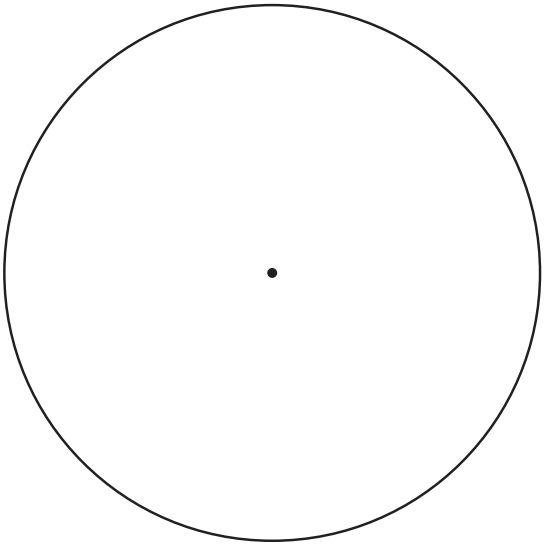

acute angle greater than 40°

3.

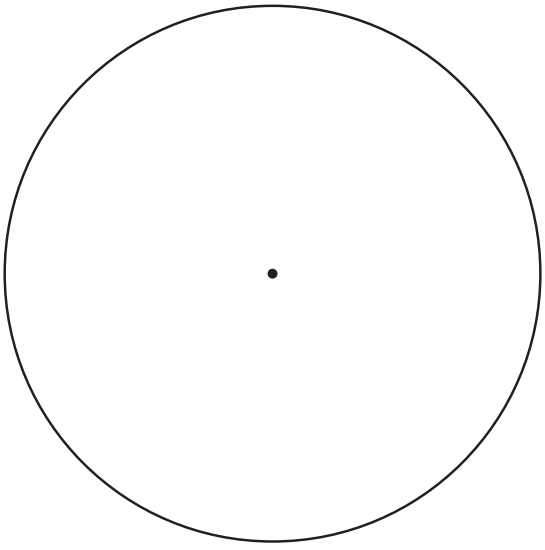

obtuse angle less than 160°

4.

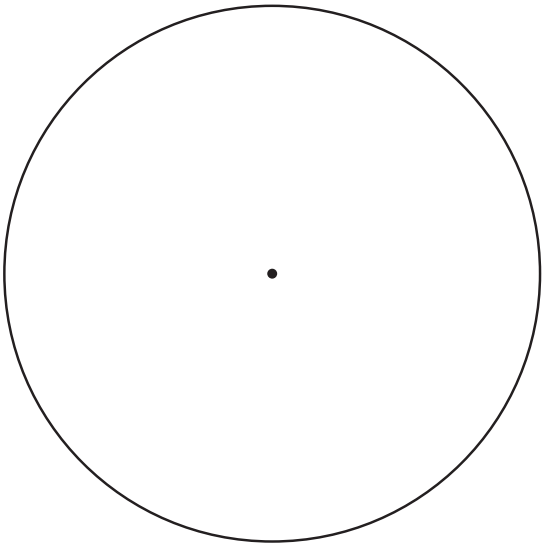

four angles with a sum of 360°

5. Write out the sum of your angle measures in Exercise 4 to show that the sum equals 360°.

_____

© Houghton Mifflin Harcourt Publishing Company

Name _____ Date _____

Remembering

Complete.

1. $\frac{4}{7} = \frac{4 \times \square}{7 \times \square} = \frac{12}{\square}$

2. $\frac{5}{8} = \frac{5 \times \square}{8 \times \square} = \frac{\square}{40}$

3. $\frac{8}{9} = \frac{8 \times \square}{9 \times \square} = \frac{32}{\square}$

4. $\frac{1}{4} = \frac{1 \times \square}{4 \times \square} = \frac{12}{\square}$

5. $\frac{3}{10} = \frac{3 \times \square}{10 \times \square} = \frac{\square}{70}$

6. $\frac{2}{11} = \frac{2 \times \square}{11 \times \square} = \frac{12}{\square}$

Use a protractor to find the measure of each angle.

7.

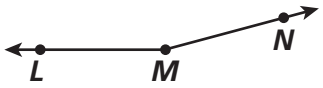

_____

8.

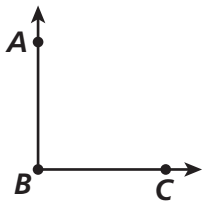

_____

9.

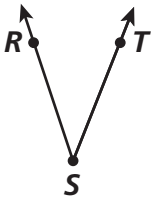

_____

10.

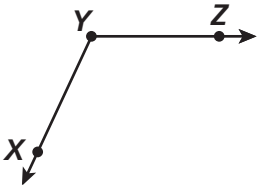

_____

11. **Stretch Your Thinking** Draw an angle with a measure of 0°. Describe your drawing.

_____

_____

_____

© Houghton Mifflin Harcourt Publishing Company

8-4 Homework

Name _____ Date _____

Name each triangle by its angles and then by its sides.

1. 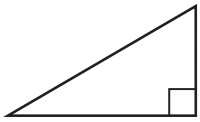

_____

_____

2. 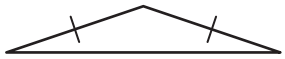

_____

_____

3. 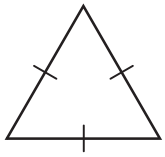

_____

_____

4. 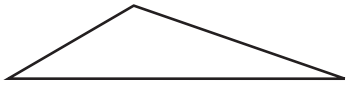

_____

_____

5. 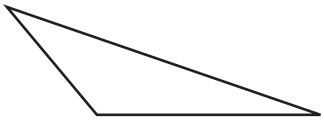

_____

_____

6. 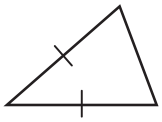

_____

_____

7. 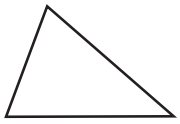

_____

_____

8. 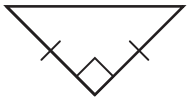

_____

_____

9. 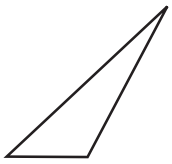

_____

_____

10. Describe how acute, obtuse, and right triangles are different.

_____

_____

_____

11. Describe how scalene, isosceles, and equilateral triangles are different.

_____

_____

_____

© Houghton Mifflin Harcourt Publishing Company

Name _____ Date _____

Remembering

Simplify each fraction.

1. $\frac{9 \div \square}{12 \div \square} = \square$

2. $\frac{18 \div \square}{30 \div \square} = \square$

3. $\frac{25 \div \square}{75 \div \square} = \square$

4. $\frac{32 \div \square}{72 \div \square} = \square$

The measure of each shaded angle is given.
Write the measure of each angle that is not shaded.

5.

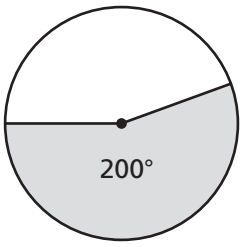

_____

6.

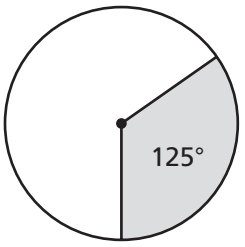

_____

7. Stretch Your Thinking Aileen is trying to correctly classify a triangle by its angles. Her only information is that the triangle has at least one acute angle. Aileen says this must be an acute triangle. Is she right? Explain.

_____

_____

_____

_____

_____

_____

_____

_____

© Houghton Mifflin Harcourt Publishing Company

Name Date

Use a protractor to draw the two described angles next to each other. What is the measure of the larger angle they form when they are put together?

1. The measures of the two angles are 20° and 55°.

_____

2. The measures of the two angles are 65° and 95°.

_____

Write and solve an equation to find the unknown angle measure.

3.

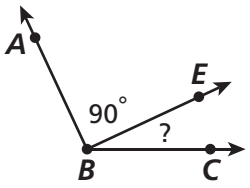

The measure of ∠*ABC* is 115°.

What is the measure of ∠*EBC*?

_____

_____

4.

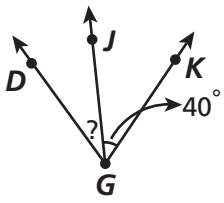

The measure of ∠*DGK* is 70°.

What is the measure of ∠*DGJ*?

_____

_____

5. When two 45° angles are put together, what kind of angle will they form?

_____

© Houghton Mifflin Harcourt Publishing Company

Name _____ Date _____

Remembering

Use a common denominator to compare the fractions.
Write >, <, or = to make a true statement.

1. $\frac{5}{8}$ ◯ $\frac{1}{2}$
2. $\frac{4}{6}$ ◯ $\frac{6}{9}$
3. $\frac{7}{12}$ ◯ $\frac{2}{3}$
4. $\frac{3}{10}$ ◯ $\frac{2}{7}$
5. $\frac{3}{4}$ ◯ $\frac{5}{6}$
6. $\frac{7}{12}$ ◯ $\frac{19}{24}$

Name each triangle by its angles and then by its sides.

7. 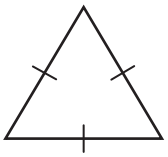

_____

_____

8. 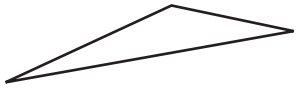

_____

_____

9. 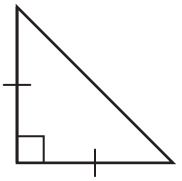

_____

_____

10. **Stretch Your Thinking** Four angles are put together, forming a straight angle. Two of the angles are the same size. The other two angles are also the same size but different from the other two. If one of the four angles measures 40°, what are the measures of the other three angles? Explain.

_____

_____

_____

_____

_____

_____

_____

_____

© Houghton Mifflin Harcourt Publishing Company

8-6 Name Date

Homework

Write an equation to solve each problem.

1.

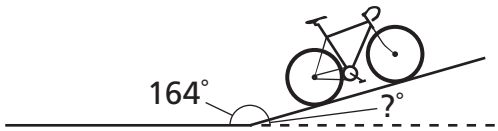

Suppose you are bicycling along a straight road that suddenly starts sloping up a hill. You want to know what the angle measure of the slope is, but you can't measure inside the hill.

If you are able to measure the angle on top of the road, however, you can use an equation to find the unknown measure. What is the angle of the slope of the hill shown?

_____

2.

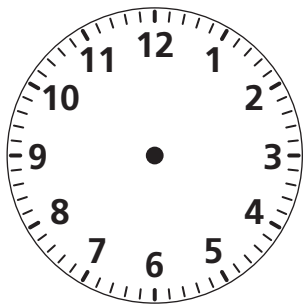

On the clock face shown at the right, draw clock hands to show the times 3:00 and 5:00. One clock hand for each time will overlap with a clock hand from the other time. What is the difference between the measures of the angles formed by the hands of the clocks for the two times? (Hint: There are 30° between each pair of numbers on a clock.)

_____

3.

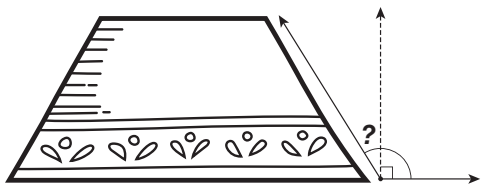

A lampshade is often sloped, with the top narrower than the bottom. For the lampshade shown, the whole angle shown is 122°. Find the measure of the unknown angle to find by how much the lampshade is sloped from upright.

_____

© Houghton Mifflin Harcourt Publishing Company

Remembering

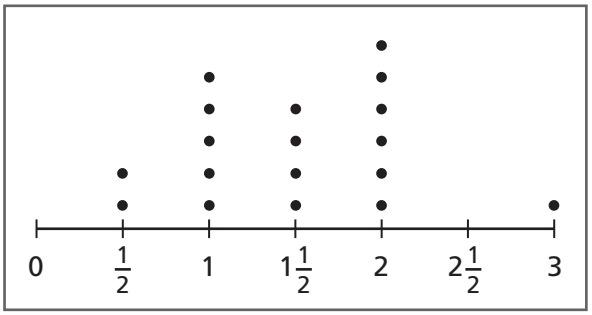

The line plot shows the amount of cream put in a cup by each of a restaurant's lunch customers who ordered hot tea. Use the line plot for Problems 1–3.

Cream in Tea (in Tablespoons)

1. How many customers ordered hot tea?

_____

2. How many customers used more than 1 tablespoon of cream?

_____

3. What is the difference between the greatest and least amount of cream the customers used?

_____

Use an equation to find the unknown angle measure.

4.

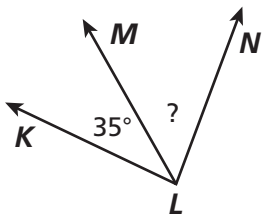

The measure of $\angle KLN$ is 85°.

_____

5.

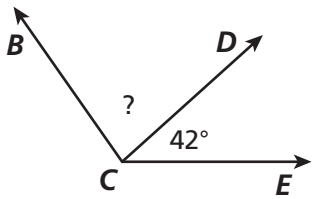

The measure of $\angle BCE$ is 125°.

_____

6. Stretch Your Thinking Hannah says that when the hands on a clock show 9:30, the angle is 90°. Jennie says the angle is obtuse. Who is correct? Explain. Make a drawing to show which girl is correct.

_____

_____

_____

_____

_____

© Houghton Mifflin Harcourt Publishing Company

Name _____ Date _____

Which of the line segments below look parallel? Which look perpendicular? Which look neither parallel nor perpendicular? Explain your thinking.

1. 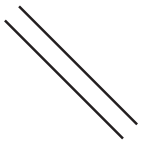

Parallel: _____ Perpendicular: _____

_____

2. 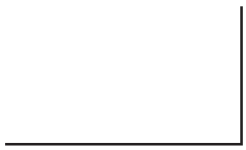

Parallel: _____ Perpendicular: _____

_____

3. 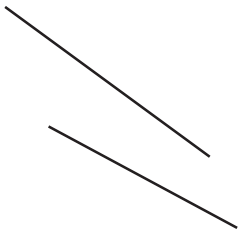

Parallel: _____ Perpendicular: _____

_____

_____

Tell whether each pair of lines is parallel, perpendicular, or neither.

4. 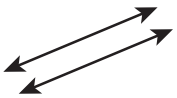

_____

5. 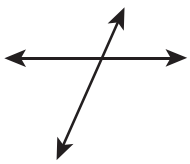

_____

6. 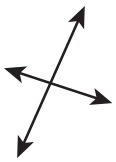

_____

7. 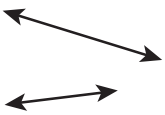

_____

8. First draw a line segment 5 cm long. Then draw a line segment 7 cm long parallel to your first line segment.

© Houghton Mifflin Harcourt Publishing Company

Remembering

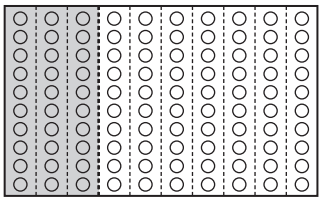

Use the visual to fill in each blank.

1. The shaded part of the whole represents:

$\frac{30}{100}$ represents _____ of _____ equal parts and the decimal _____.

$\frac{3}{10}$ represents _____ of _____ equal parts and the decimal _____.

Write an equation to solve each problem.

2.

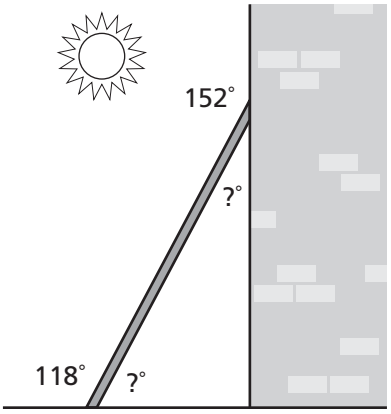

A ladder leans up against a wall, as shown in the diagram. What angle measure does the ladder form with the wall?

_____

3. What angle measure does the ladder form with the ground?

_____

4. Stretch Your Thinking Look around the room. Describe 3 pairs of parallel line segments you see. Describe 3 pairs of perpendicular line segments.

_____

_____

_____

_____

_____

_____

_____

_____

© Houghton Mifflin Harcourt Publishing Company

8-8 Name Date

Homework

VOCABULARY
quadrilateral
square
trapezoid
rhombus
rectangle
parallelogram

Using the Vocabulary box at the right, write the name of the quadrilateral that best describes each figure. Use each word once. Describe how it is different from other quadrilaterals.

1. 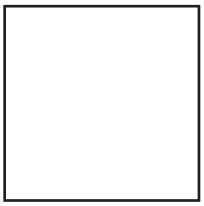

2. 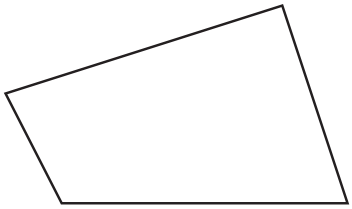

3. 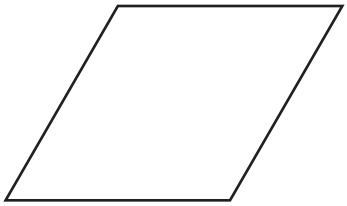

4. 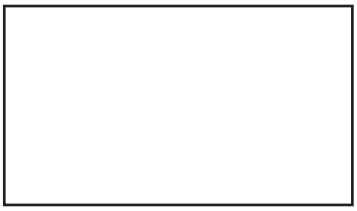

5. 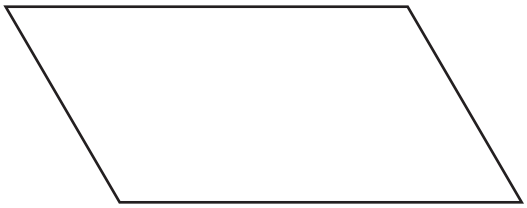

6. 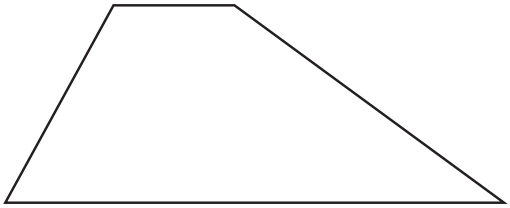

© Houghton Mifflin Harcourt Publishing Company

 Name _____ Date _____

Remembering

Write these amounts as decimal numbers.

1. 3 tenths _____ **2.** 7 hundredths _____ **3.** 56 hundredths _____

4. $\frac{6}{100}$ _____ **5.** $\frac{42}{100}$ _____ **6.** $\frac{9}{10}$ _____

Tell whether each pair of lines is parallel, perpendicular, or neither.

7.

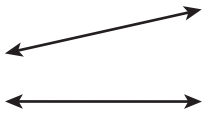

_____

8.

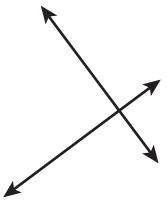

_____

9.

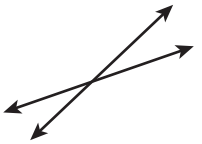

_____

10.

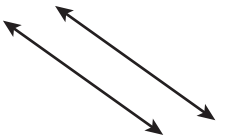

_____

11. First draw a line segment 4 cm long. Then draw a line segment 3 cm long that is not parallel nor perpendicular to the first line.

12. **Stretch Your Thinking** Bianca has a certain shape in mind. She says it has all the following names: quadrilateral, parallelogram, and rectangle. Make a drawing that could be Bianca's shape. Explain why it has each of these names.

_____

_____

_____

_____

_____

© Houghton Mifflin Harcourt Publishing Company

8-9

Homework

Name _____ Date _____

1.

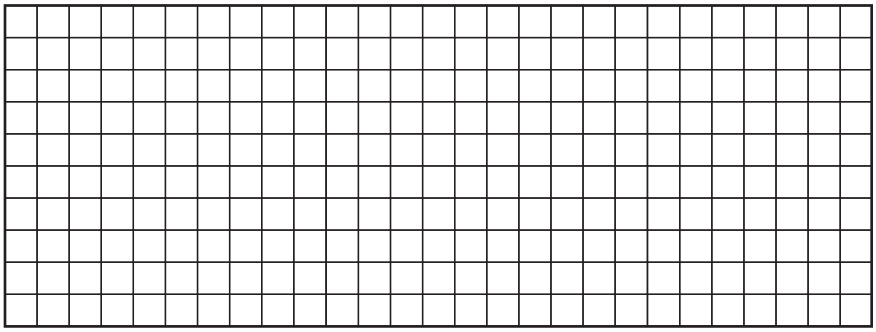

Draw a rectangle and a parallelogram. Draw one diagonal on each figure. Name the kinds of triangles you made.

_____

_____

2.

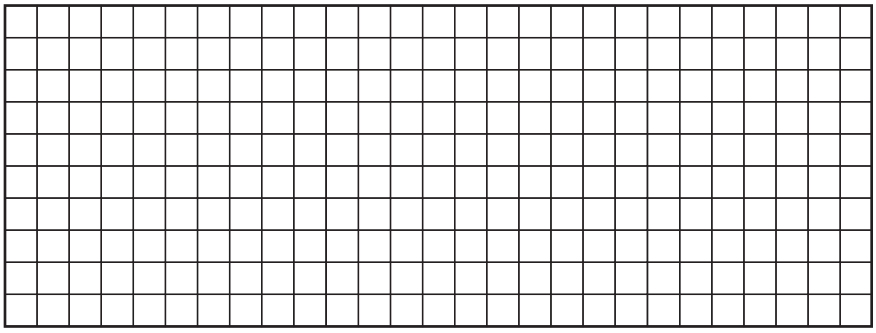

Draw your figures again. Draw the other diagonal and name the kinds of triangles you made this time.

_____

_____

3. Use geometry words to describe how diagonals of quadrilaterals make triangles.

_____

_____

_____

_____

4. Use geometry words to describe a way to separate triangles into other triangles.

_____

_____

_____

_____

© Houghton Mifflin Harcourt Publishing Company

8-9 Name _____ Date _____

Remembering

Write the decimal numbers that come next.

1. 0.01 0.02 0.03 _____ _____ _____ _____

2. 0.3 0.4 0.5 _____ _____ _____ _____

3. 0.46 0.47 0.48 _____ _____ _____ _____

Using the Vocabulary box at the right, write the name of the quadrilateral that best describes each figure. Use each word once. Describe how it is different from other quadrilaterals.

VOCABULARY
trapezoid
rectangle

4.

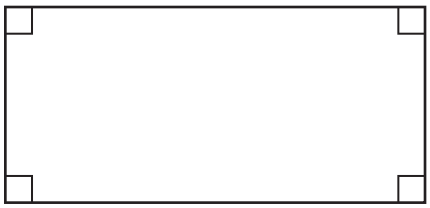

_____

_____

_____

5.

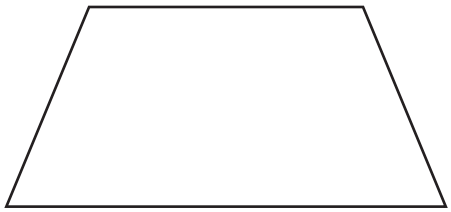

_____

_____

_____

6. Stretch Your Thinking Suppose you drew a diagonal in each of the following quadrilaterals: rectangle, trapezoid, parallelogram. In which figures do triangles with the same size and shape form? In which figures do triangles with a different size and shape form? Explain.

_____

_____

_____

_____

_____

_____

© Houghton Mifflin Harcourt Publishing Company

8-10 Homework

Name _____ Date _____

1.

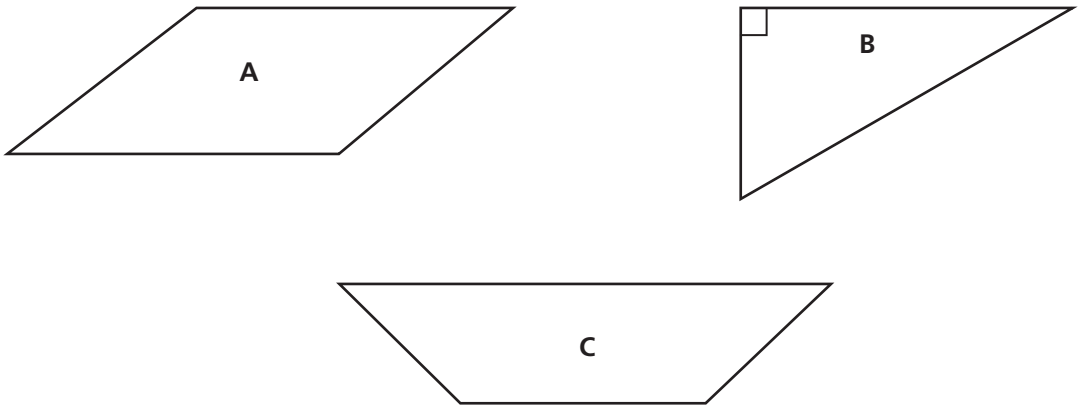

What are some different ways you could sort these three figures? Which figures would be in the group for each sorting rule?

_____

_____

_____

_____

2. Draw a fourth figure to add to the figures in Exercise 1. Does it match any of the sorting rules you listed for Exercise 1?

_____

© Houghton Mifflin Harcourt Publishing Company

Name _____ Date _____

Remembering

Write each amount in decimal form.

1. 8 tenths _____

2. 62 hundredths _____

3. 8 hundredths _____

4. $3\frac{4}{10}$ _____

5. $5\frac{37}{100}$ _____

6. $73\frac{1}{100}$ _____

7. 12 and 3 tenths _____

8. 9 and 82 hundredths _____

9. 45 and 6 hundredths _____

10.

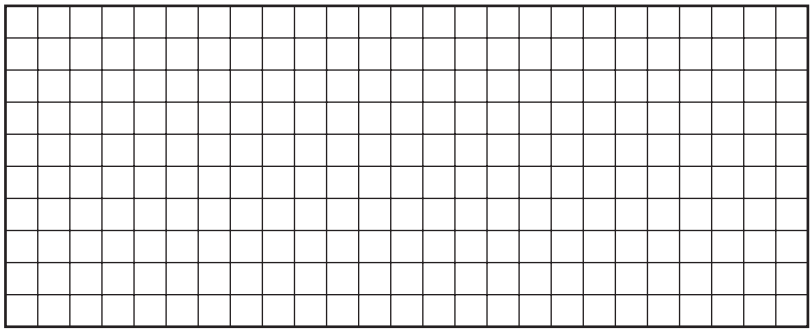

Draw a square and a rhombus. Draw one diagonal on each figure. Name the kinds of triangles you made.

_____

_____

11.

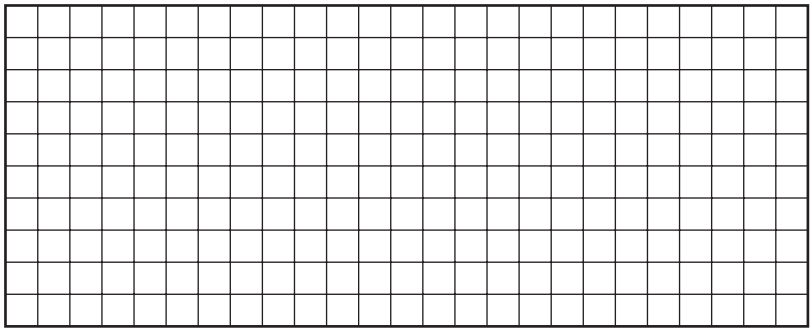

Draw your figures again. Draw the other diagonal and name the kinds of triangles you made this time.

_____

_____

12. **Stretch Your Thinking** Draw and name three polygons that each have at least one right angle. Label each right angle on the polygons.

_____

_____

_____

© Houghton Mifflin Harcourt Publishing Company

8-11 Homework

Name _____ Date _____

Tell whether the dotted line is a line of symmetry.

1.

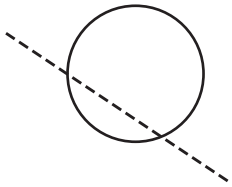

_____

2.

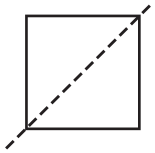

_____

3.

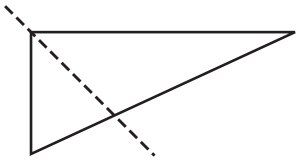

_____

How many lines of symmetry does each figure have?

4.

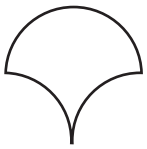

_____

5.

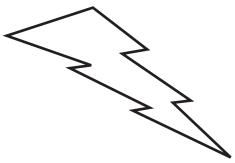

_____

6.

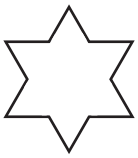

_____

7.

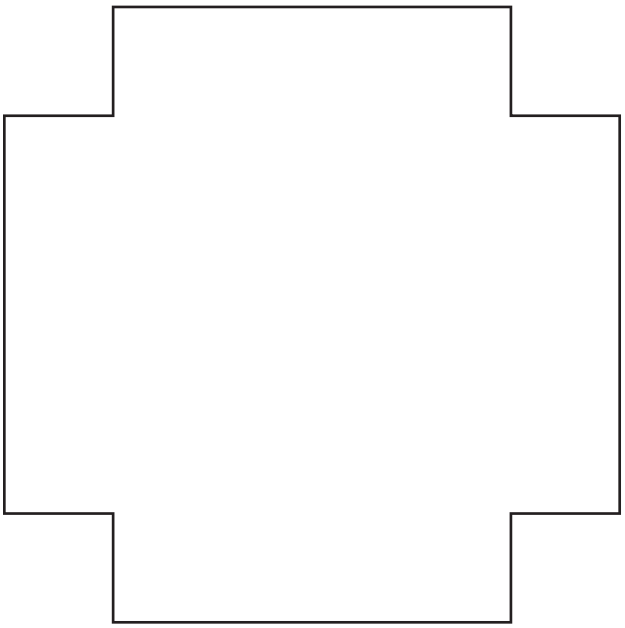

Draw any lines of symmetry for this figure.

© Houghton Mifflin Harcourt Publishing Company

Name _____ Date _____

Remembering

Add or subtract.

1. 12,493
+ 6,551

2. 536,784
− 69,205

3. 900,040
− 318,276

4.

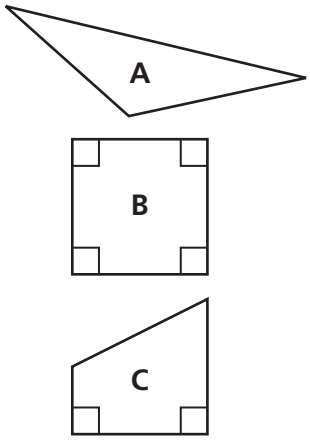

What are some different ways you could sort these three figures? Which figures would be in the group for each sorting rule?

_____

_____

_____

_____

5. Draw a fourth figure to add to the figures in Exercise 4. Does it match any of the sorting rules you listed for Exercise 4?

6. Stretch Your Thinking Consider only the shape and not the design of the following real life objects: square dinner plate, stop sign, American flag, letter P, letter M, tennis racket. Which of these objects have line symmetry? Which of these objects have more than one line of symmetry? Write the first letter of your first name. Does it have line symmetry?

_____

_____

_____

_____

© Houghton Mifflin Harcourt Publishing Company

8-12

Homework

Name _____ Date _____

Draw a flag design. The design must include a quadrilateral with 2 lines of symmetry. The flag must also have a triangle with a 45° angle.

© Houghton Mifflin Harcourt Publishing Company

1. What type of quadrilateral did you draw? How did you make sure that the quadrilateral has 2 lines of symmetry?

_____

_____

2. What type of triangle did you draw in the flag design? What tool did you use to make sure that the angle you drew measures 45°?

_____

_____

Name _____ Date _____

Remembering

Insert < or > to make a true statement.

1. 7.24 ◯ 72.4 **2.** 8.07 ◯ 8.7 **3.** 5.32 ◯ 3.52 **4.** 20.8 ◯ 2.08

5. 12.3 ◯ 3.12 **6.** 2.9 ◯ 29 **7.** 23.15 ◯ 24.1 **8.** 90.2 ◯ 9.02

Tell whether the dotted line is a line of symmetry.

9.

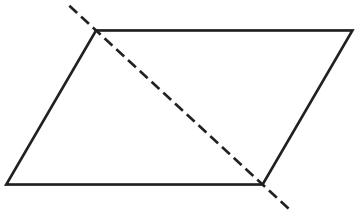

_____

10.

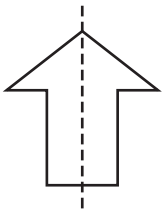

_____

11.

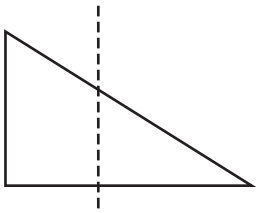

_____

How many lines of symmetry does each figure have?

12.

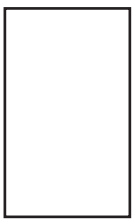

_____

13.

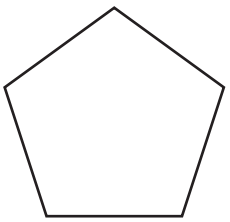

_____

14.

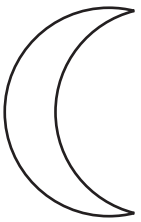

_____

15. Stretch Your Thinking Design a pennant for your school in the shape of an acute isosceles triangle. Within the design, include a quadrilateral with four right angles and at least one set of parallel lines.

_____

© Houghton Mifflin Harcourt Publishing Company