© Brandy Owens

Math Madness!

1st Grade

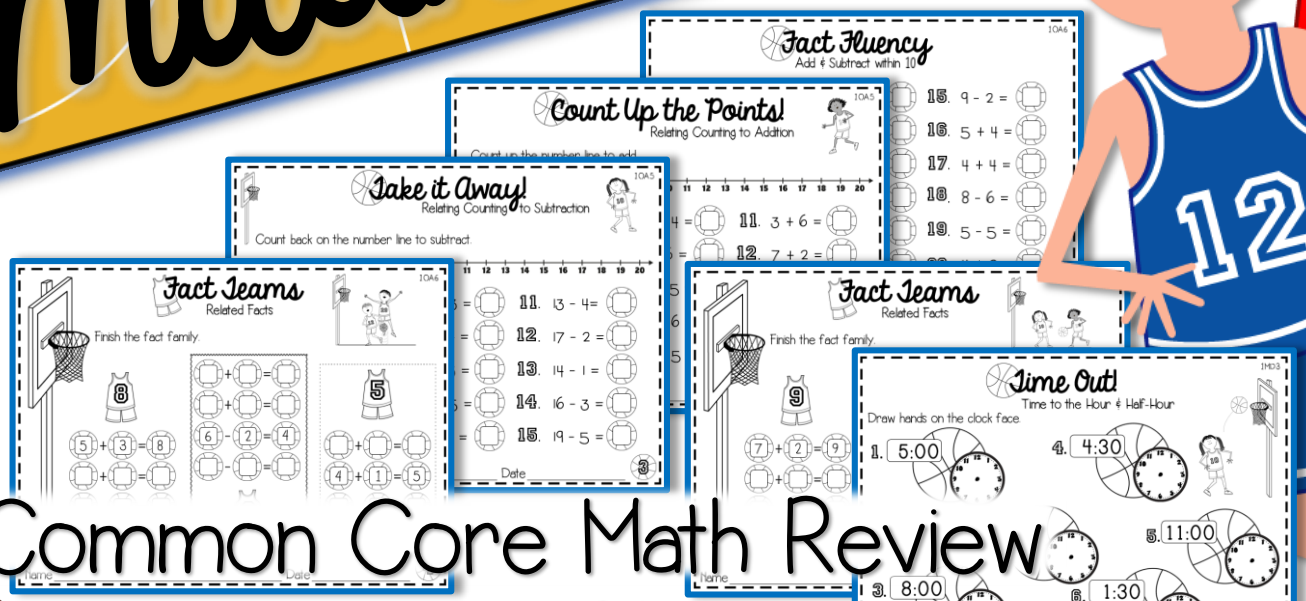

Common Core Math Review

Practice Sheets

6 Pages

the foxy teacher

1.OA.6

Fact Fluency

Add & Subtract within 10

1. 4 + 3 = ☐
2. 2 + 2 = ☐
3. 6 - 3 = ☐
4. 8 + 1 = ☐
5. 9 - 5 = ☐
6. 10 - 4 = ☐
7. 6 + 2 = ☐
8. 5 + 5 = ☐
9. 10 - 6 = ☐
10. 9 - 8 = ☐
11. 3 + 6 = ☐
12. 7 + 2 = ☐
13. 7 - 5 = ☐
14. 9 + 1 = ☐
15. 9 - 2 = ☐
16. 5 + 4 = ☐
17. 4 + 4 = ☐
18. 8 - 6 = ☐
19. 5 - 5 = ☐
20. 4 + 2 = ☐
21. 7 - 6 = ☐

Name _____ Date _____

1.OA.5

Count Up the Points!

Relating Counting to Addition

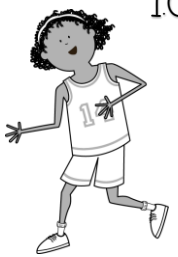

Count up the number line to add.

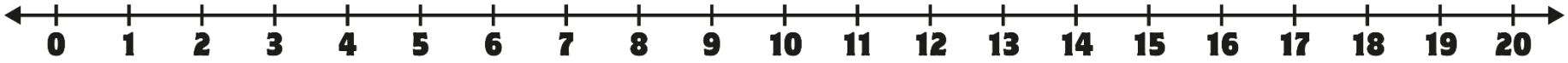

1. 15 + 3 = ☐
2. 12 + 4 = ☐
3. 16 + 2 = ☐
4. 18 + 1 = ☐
5. 9 + 5 = ☐
6. 10 + 4 = ☐
7. 6 + 6 = ☐
8. 12 + 5 = ☐
9. 11 + 6 = ☐
10. 13 + 5 = ☐
11. 13 + 6 = ☐
12. 7 + 7 = ☐
13. 11 + 5 = ☐
14. 9 + 8 = ☐
15. 12 + 2 = ☐

Name _____ Date _____

Take it Away!

Relating Counting to Subtraction

Count back on the number line to subtract.

0 1 2 3 4 5 6 7 8 9 10 11 12 13 14 15 16 17 18 19 20

1. 18 - 3 = ☐
2. 12 - 8 = ☐
3. 15 - 4 = ☐
4. 18 - 6 = ☐
5. 20 - 2 = ☐
6. 14 - 3 = ☐
7. 16 - 4 = ☐
8. 12 - 3 = ☐
9. 11 - 5 = ☐
10. 18 - 1 = ☐
11. 13 - 4 = ☐
12. 17 - 2 = ☐
13. 14 - 1 = ☐
14. 16 - 3 = ☐
15. 19 - 5 = ☐

Name _____ Date _____

1.OA.6

Fact Teams

Related Facts

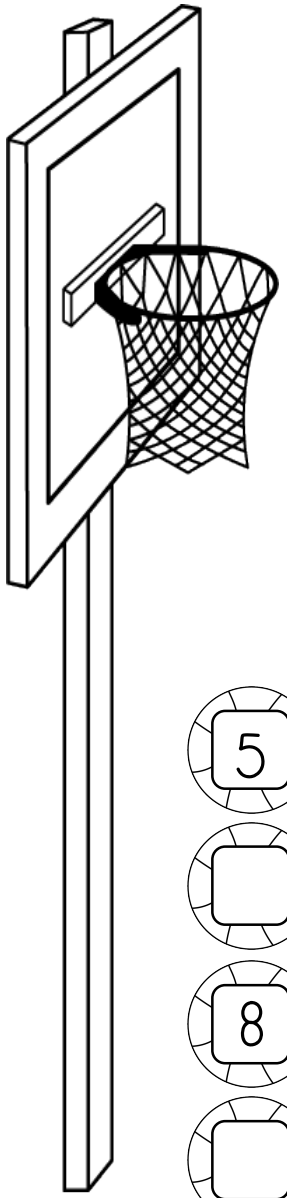

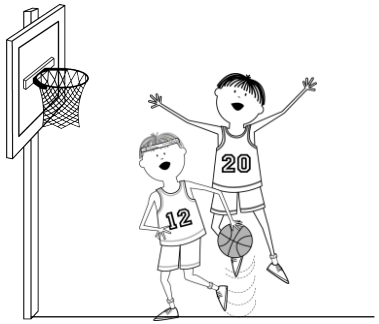

Finish the fact family.

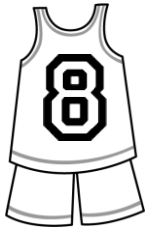

5 + 3 = 8

__ + __ = __

8 − __ = __

__ − 3 = __

__ + 2 = __

__ + __ = __

6 − 2 = 4

__ − 4 = __

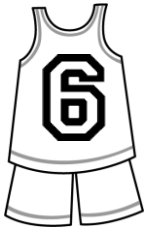

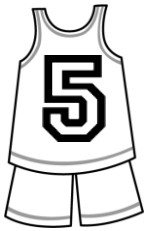

__ + __ = __

4 + 1 = 5

__ − __ = 1

5 − __ = __

Name _____ Date _____

Fact Teams

Related Facts

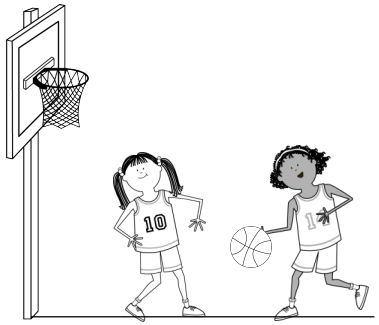

Finish the fact family.

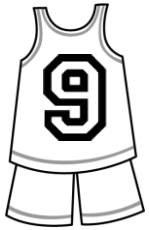

7 + 2 = 9

_ + _ = _

_ - _ = _

_ - _ = _

_ + _ = _

_ + _ = _

7 - 3 = 4

_ - _ = _

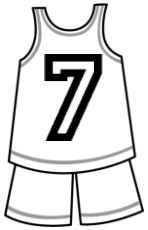

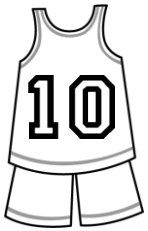

_ + _ = _

2 + 8 = 10

_ - _ = _

_ - _ = _

Name _____ Date _____

Time Out!

Time to the Hour & Half-Hour

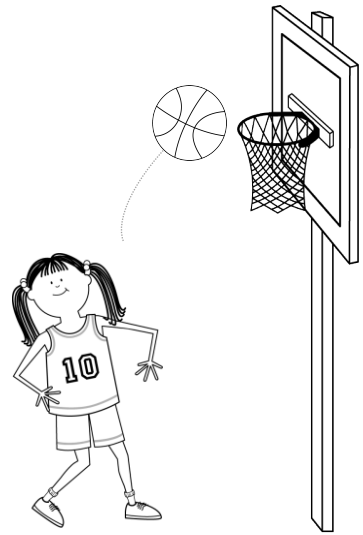

Draw hands on the clock face.

1. 5:00

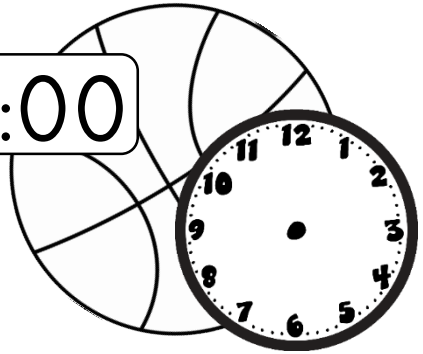

4. 4:30

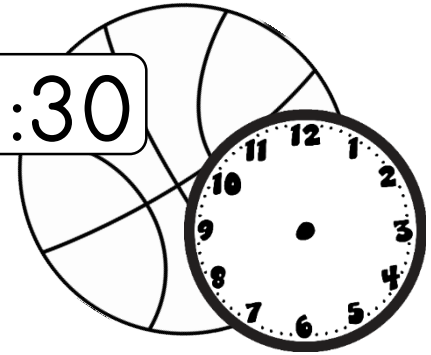

2. 2:30

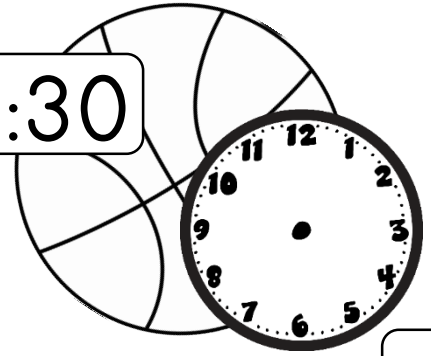

5.

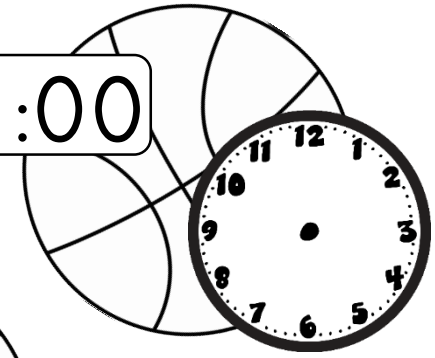

11:00

3. 8:00

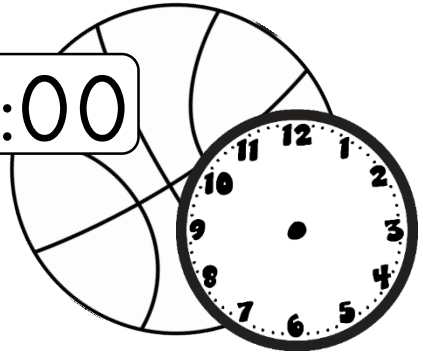

6. 1:30

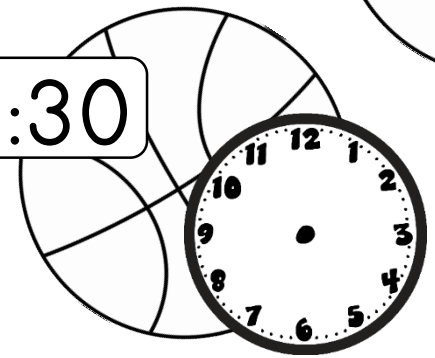

Name _____ Date _____

Thank You!

Thank you for downloading my product!

Check back often for more products & freebies.

http://www.teacherspayteachers.com/Store/Brandy-Owens

brandy.owens@outlook.com

E-mail with questions or product requests.

Fonts by Cara Carroll and Kimberly Geswein

Graphics, Frames, Backgrounds:

© Brandy Owens