HONORS GEOMETRY: Review for Final Exam

Unit 1 Parallel Lines/Angles

True or False

1) ____ Any 2 lines always intersect at one point.
2) ____ If $\overline{AB}$ bisects $\overline{CD}$ at point E, then AE = EB.

For #7-10, determine the value of the variables in the given diagrams.

3)

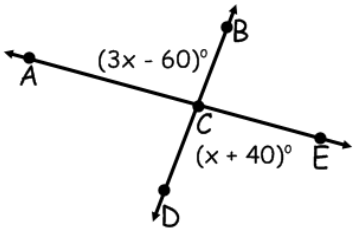

4)

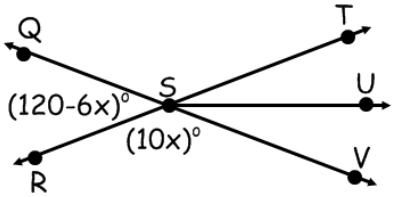

5)

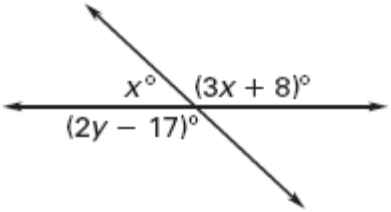

6)

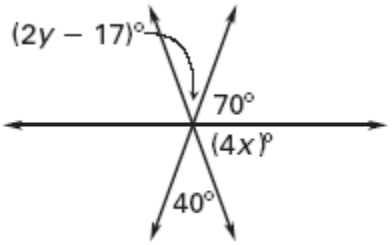

#7-

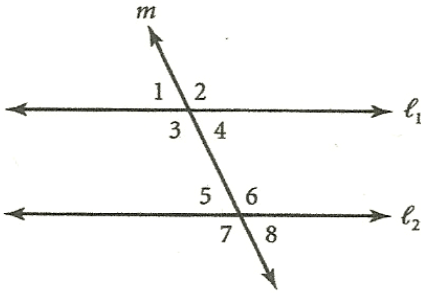

(diagram for #11 -13)

9 are multiple choice and use the diagram to the right.

7) What type of angles are ∡3 and ∡6?
   a. alternate interior b. alternate exterior
   c. same-side interior d. corresponding

8) If $l_1 \| l_2$ and m∡1 = 110°, then determine the equation below that will find the m∡6=
   a. $m\angle 6 = 110$ b. $m\angle 6 = 2(110)$ c. $m\angle 6 + 110 = 180$ d. $m\angle 6 + 110 = 360$

9) If $l_1 \| l_2$ and m∡5=75°, then m∡3 =
   a. 15° b. 75° c. 90° d. 105°

Find the value of *x* and *y*.

10)

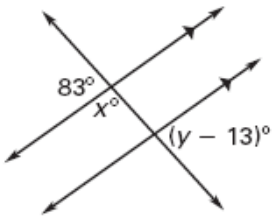

11)

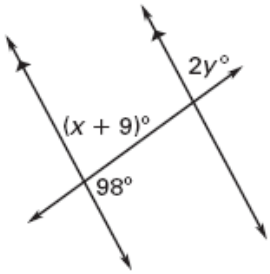

12)

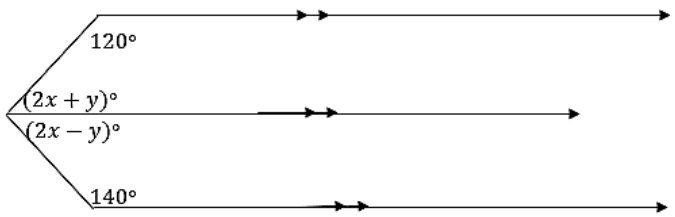

Find the values of x and y in the diagram.

13)

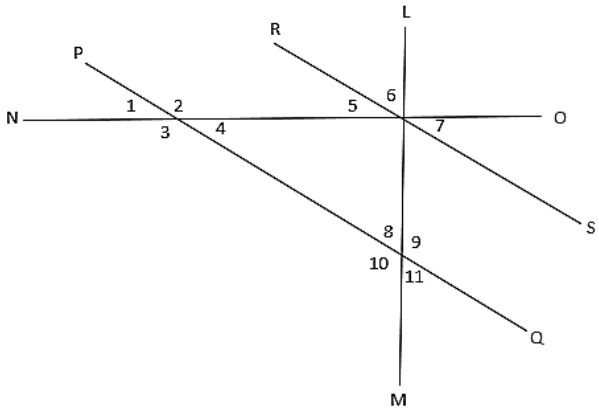

Given $\overline{PQ} \parallel \overline{RS}, \overline{LM} \perp \overline{NO}$, and the measure of $\angle 2$ is $12°$ more than three times the measure of $\angle 1$, find the measure of each numbered angle below.

14) Find the value of the variables below.

a.

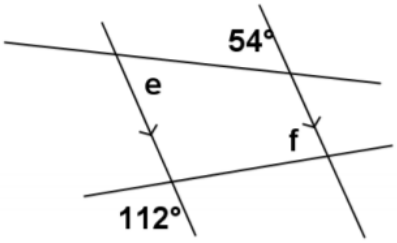

b.

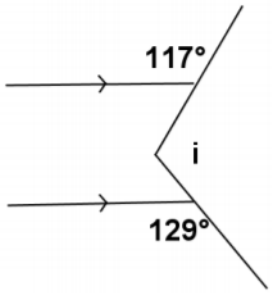

15) Assume that $\angle A$ is supplementary to $\angle B$ and complementary to $\angle C$. Determine $m\angle A$, $m\angle B$, and $m\angle C$ if $m\angle A = (x + 10)°, m\angle B = (12x + 1)°, m\angle C = (5x + 2)°$.

<u>Unit 2 Triangles</u>

1) $\overleftrightarrow{MO}$ bisects $\angle LMN$. If $m\angle LMO = (x^2 + 4x - 5)°$ and $m\angle LMN = (9x + 5)°$, solve for x and find $m\angle NMO$.

2) $\overline{YV}$ is an angle bisector of $\angle XYZ$. Determine m∡ZYV and m∡XYZ if $m\measuredangle XYV = 8x - 6$ and $m\measuredangle ZYV = 3x + 8$.

3) If C is the midpoint of $\overline{AB}$ find the value(s) of x given $AB = 11x + 10$ and $BC = x^2 + 4x - 5$.

4) Solve for the given variable(s) or numbered angles.

a.

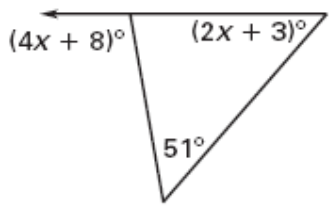

b.

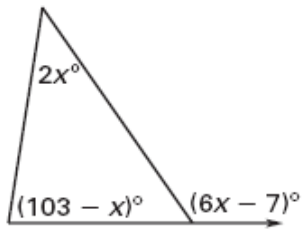

c.

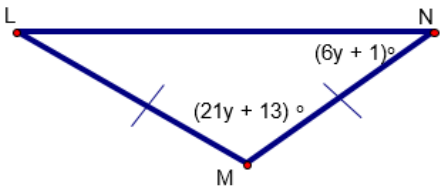

d.

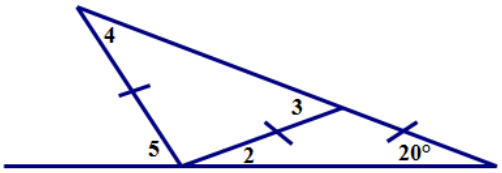

e.

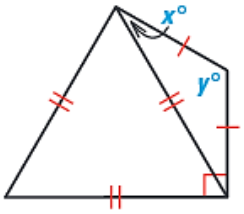

f.

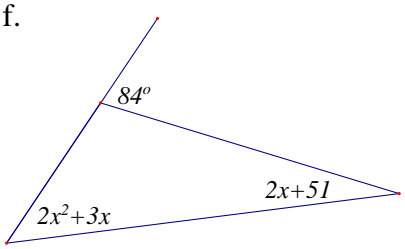

g.

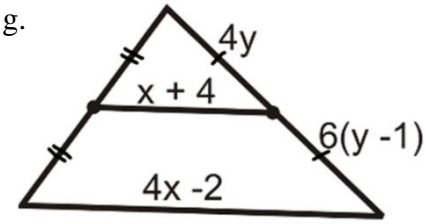

h.

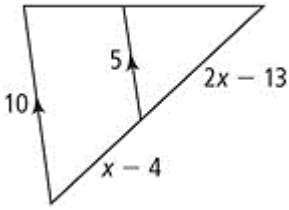

i.

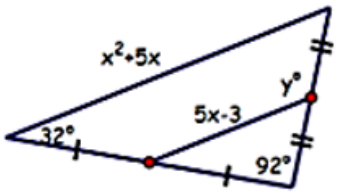

5)

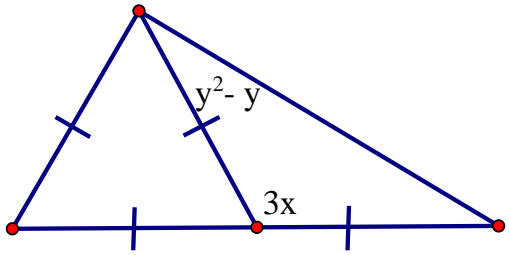

Find all possible values of x and y in the problem below.

6)

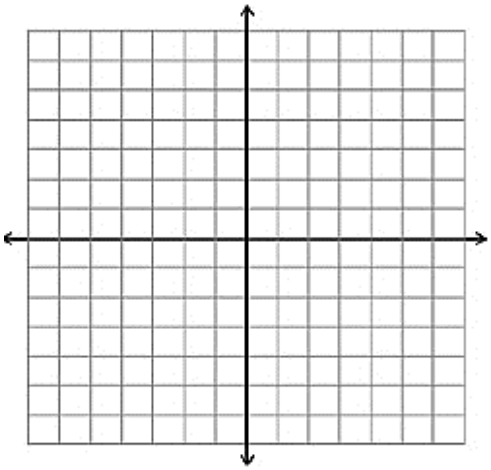

$\overline{RS}$ has endpoints $R(2,4)$ and $S(-1,7)$. What is the coordinate of its midpoint M?

7) The midpoint of $\overline{BC}$ is $(5,-2)$. One endpoint is $B(3,4)$. What are the coordinates of C, the other endpoint?

<u>Unit 3 Congruent and Similar Triangles</u>

1) Decide whether there is enough information to prove the triangles are congruent. State the postulate or theorem that you would use to prove the triangles congruent.

a.

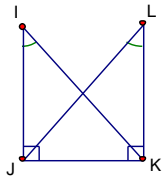

$\Delta IKJ \cong \Delta LJK$

b.

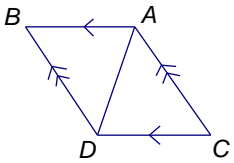

$\Delta ABD \cong \Delta DCA$

c. $\Delta ABD \cong \Delta ACD$

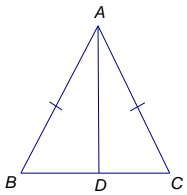

d.

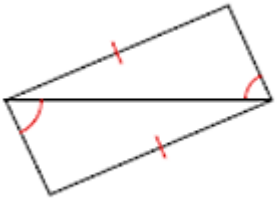

e.

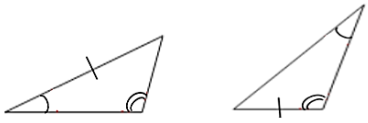

f.

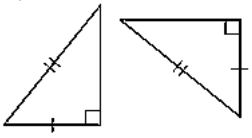

g.

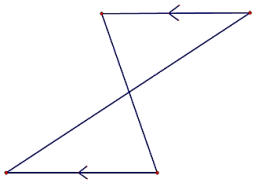

2) $\Delta MAT \cong \Delta WIL$. Find WI, if $AT = 4x^2 + 6x - 10$, $WI = 9x - 6$, and $IL = 2x^2 + 15x + 25$.

3) Find the values of the missing variables, given the following triangle congruence statements. State **why** you can write your equations.

a.

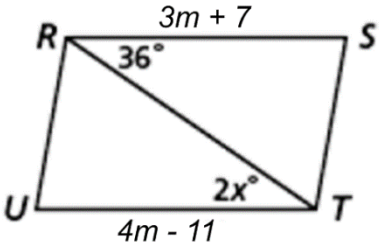

$\triangle RST \cong \triangle TUR$

b.

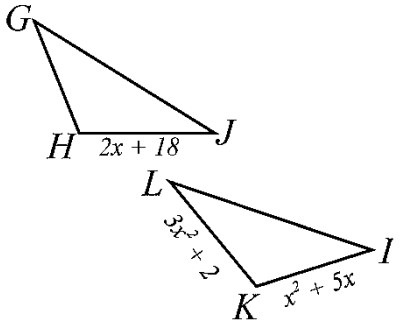

$\Delta GHJ \cong \Delta IKL$

4) Which of the following theorems/postulates is NOT a way to determine if triangles are similar?

a. SAS b. SSS c. *AA* d. SAA

5) Determine whether or not the triangles below are similar by AA~, SSS~, or SAS~, or none of them. Show all work necessary! If they are similar, complete the similarity statement.

a.

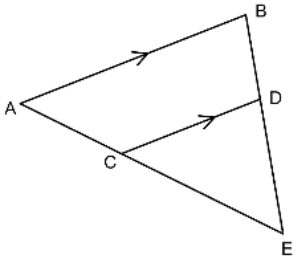

b.

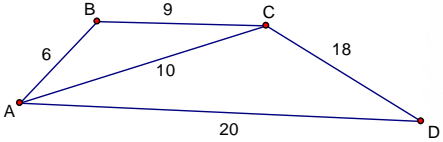

c.

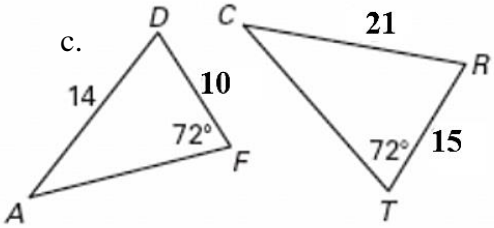

d.

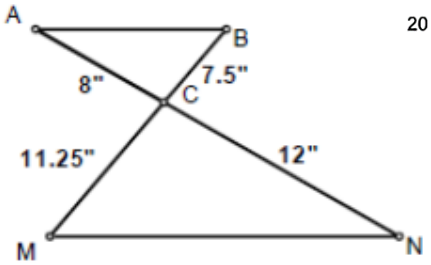

e.

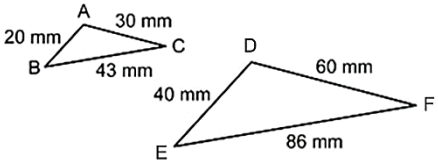

f.

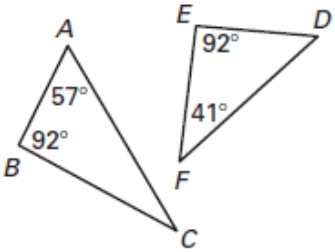

6) Tyler used similar triangles to find the height of a pole. When he stood 6.5 feet from a small puddle, he could see the reflection of the top of the pole in the puddle. The puddle was 26 feet from the pole and Tyler's eye level was 5 feet 6 inches above the ground. What is the height of the pole?

7) Given that the triangles <u>are</u> similar, solve for the missing variables/side lengths and find the scale factor from the smaller figure to the larger.

a.

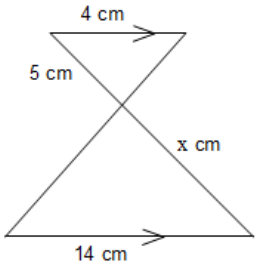

b.

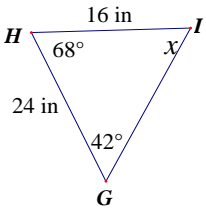

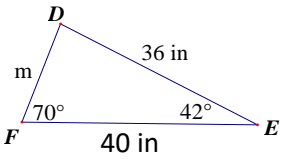

c.

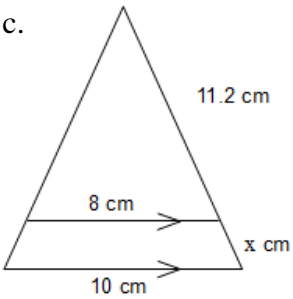

8)

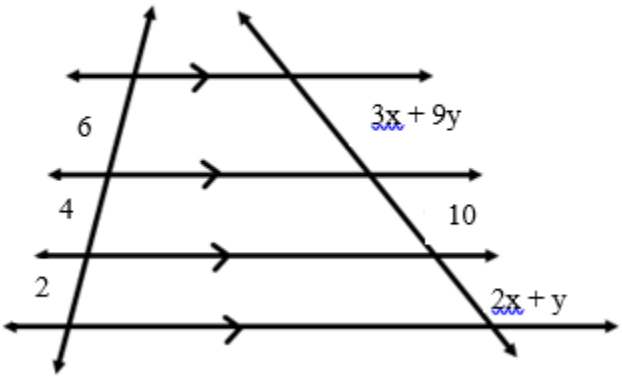

Solve for x and y.

9) Solve for the missing variable(s)/?.

a.

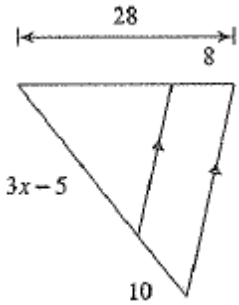

b.

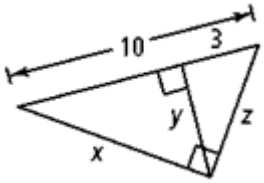

c.

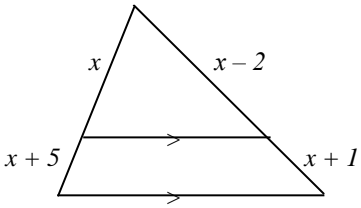

d.

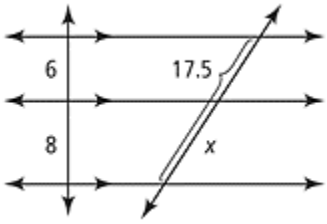

e.

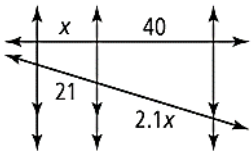

f.

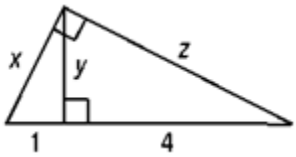

10)

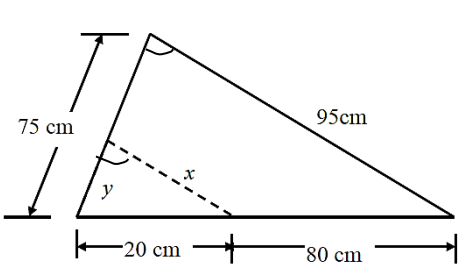

Determine the lengths of the missing sides.

11) Find the distance between points C and D. If necessary, round to the nearest tenth. $C(-3, -5)$, $D(-9, 4)$

12) Determine whether $\overline{AB}$ and $\overline{CD}$ are parallel, perpendicular or neither. Explain how you know.

a) *A(-1, -3), B(4, 5)* and *C(0, -2), D(-5, 6)* b) *A(-2, -6), B(3, 4)* and *C(-19, -5), D(-10, 10)*

13) The vertices of a triangle are given. Plot the points on a coordinate plane and determine whether the triangle is a right triangle. Then determine if it is scalene, isosceles or equilateral. Show your work to justify your answer. <u>Write a summary statement explaining your conclusion.</u>

a)

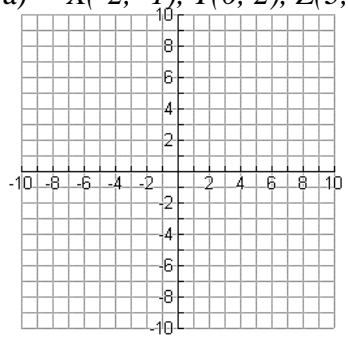

X(-2, -1), Y(0, 2), Z(3, -1)

b)

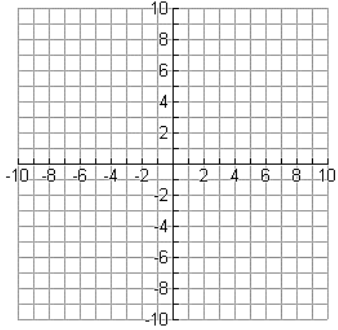

T(-3, 4), R(-1, 0), I(1, 6)

<u>Unit 4 Solving Right Triangles</u>

1) Find the value of the missing variables below. Round side lengths to the nearest hundredth and angle measures to the nearest degree. If it is a special right – leave your side lengths in simplest radical form.

a.

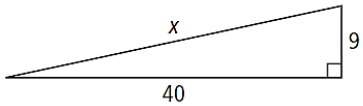

b.

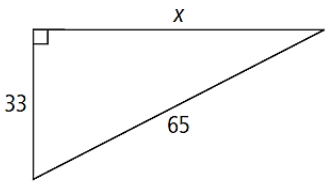

c.

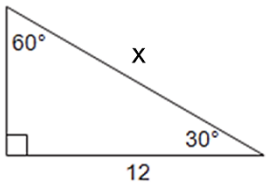

d.

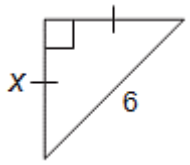

e.

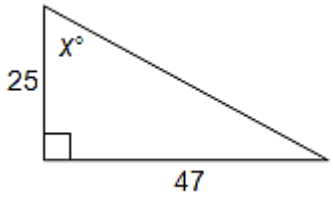

f.

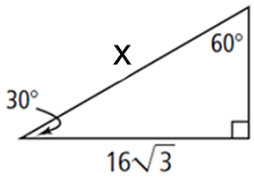

g.

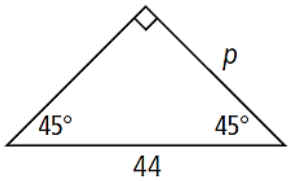

h.

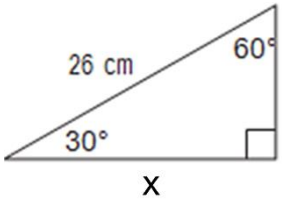

i.

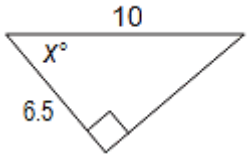

j.

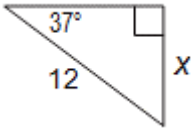

k.

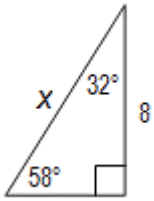

2) The lengths of the sides of a triangle are given. Classify each triangle as *acute*, *right*, or *obtuse*.

a. 50, 14, 48 b. 4, 9, 8 c. $2\sqrt{3}$, 4, 6

3) Find the value of the missing variables.

a.

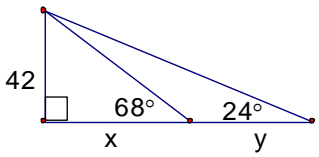

b.

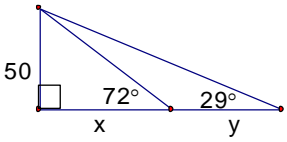

c.

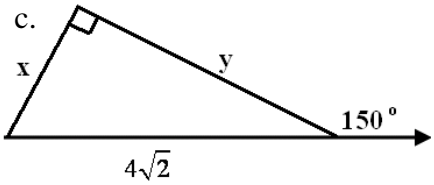

d.

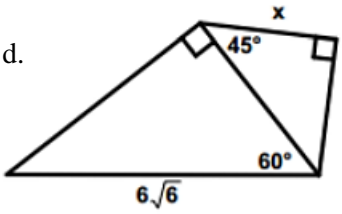

e.

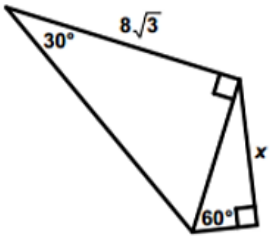

4) The hypotenuse of a *30-60-90* triangle is $12\sqrt{2}$ ft. Find the area of the triangle.

5) Find the perimeter and area of an equilateral triangle with height *30 yards.*

6) A lighthouse is 32 feet tall and someone at the top of the lighthouse sees a boat that needs help. The angle of depression from the top of the lighthouse is 19°. Assuming the lighthouse is directly on the water, how far will the person have to row to get to the boat to help them?

7) An engineer stands 50 feet away from a building and sights the top of the building with a surveying device mounted on a tripod that is 5 feet tall. If the angle of elevation is 50°, how tall is the building?

8) A ladder is leaning up against the side of a house. The angle between the ground and the ladder is four times as big as the angle between the house and the ladder.

   1) What are the angles?

   2) How long is the ladder if it is 5 feet from the house at ground level?

9) A wire attached to the top of a pole reaches a stake in the ground 20 feet from the foot of the pole and makes an angle of 58° with the ground. Find the length of the wire.

<u>Unit 5 Circles</u>

1)

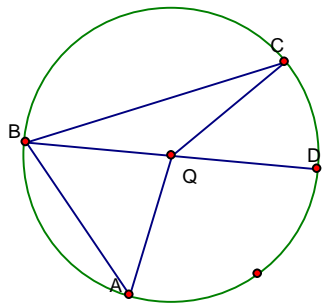

Given ⊙Q, m∡ABC=72° and m$\widehat{CD} = 46°$. $\overline{BD}$ is a diameter. Find the indicated measures.

a. $m\widehat{CA} =$ _____ b. $m\widehat{BC} =$ _____

c. $m\widehat{AD} =$ _____ d. $m\angle C =$ _____

e. $m\angle ABD =$ _____ f. $m\angle A =$ _____

2)

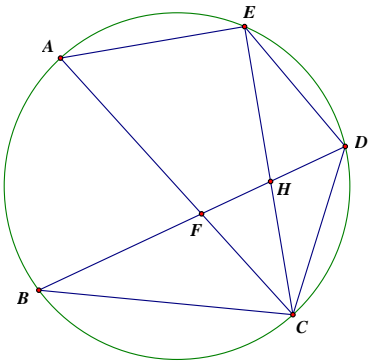

In the circle to the right, $m\angle CAE = 60°, m\widehat{BC} = (10x - 36)°, m\widehat{BA} = (8x)°, m\widehat{AE} = (4x + 12)°$, and $\overline{DE} \cong \overline{DC}$. Find each of the following.

a. $x =$ _____ b. $m\angle BDE =$ _____

c. $m\widehat{ECA} =$ _____ d. $m\widehat{CD} =$ _____

3) If the radius of a circle is 22 mm and the degree measure of one of the arcs on the circle is 160°, find the length of the arc. Write your answer in exact, simplified terms.

4) Find the length of each darkened arc. Leave answers in terms of pi.

a.

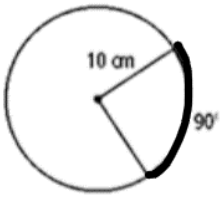

b.

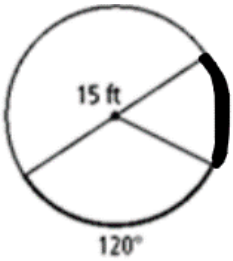

5)

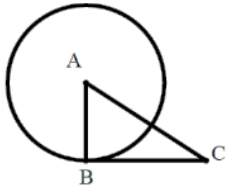

B is a point of tangency. If $m\angle C = 30°$ and $AC = 40$, then what is the length of the radius?

6)

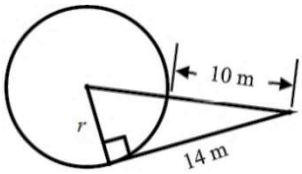

Find the length of the radius.

7)

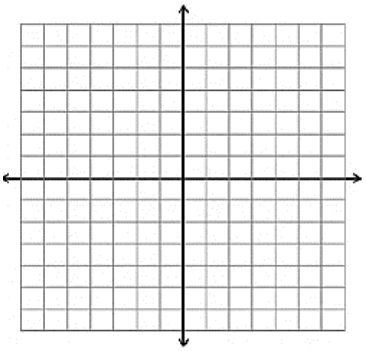

Write an equation in standard form for each circle. Then, give its center and radius. Then graph the circle.

$$x^2 - 8x + y^2 + 2y = 8$$

8)

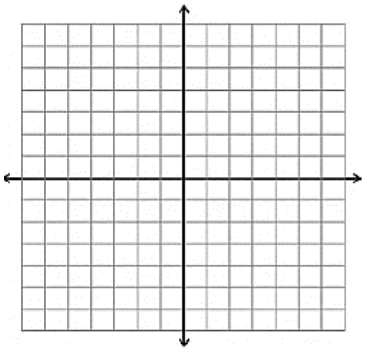

Write an equation in standard form for each circle. Then, give its center and radius. Then graph the circle.

$$x^2 - 24x + y^2 + 140 = -6y + 3$$

9) Find the area of the shaded region. Round your answers to the nearest hundredth. For B & C: You may keep your answers in simplified radical form.

a. Circumference = 16π

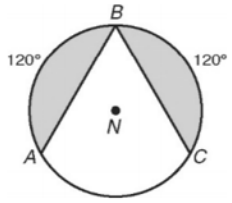

b.

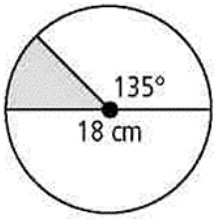

c.

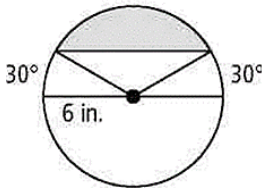

d.

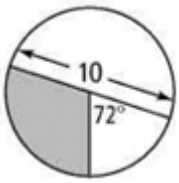

10)

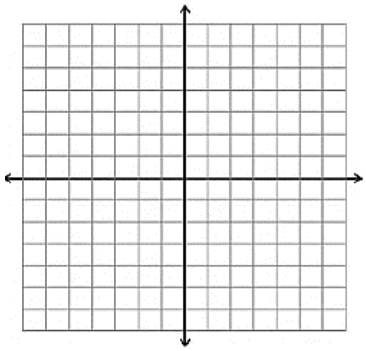

Write the standard equation of the circle whose diameter has endpoints at (-3, 8) and (7, 6). Use the graph if necessary.

11) What is the standard equation of the circle with center (8, -2) that passes through the point (1, 4)? Use the graph if necessary.

12) Find the measure of $m\widehat{MN}$. $\overline{MP}$ and $\overline{QP}$ are diameters.

a.

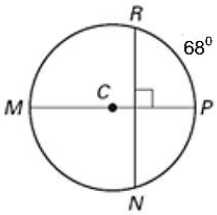

$m\widehat{MN} =$ _____

b.

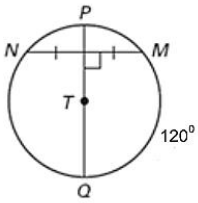

$m\widehat{MN} =$ _____

13) Find the indicated measures.

a.

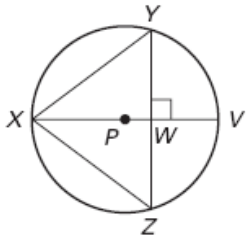

In $\odot P$, $ZY = 12$, $XW = 10$

b.

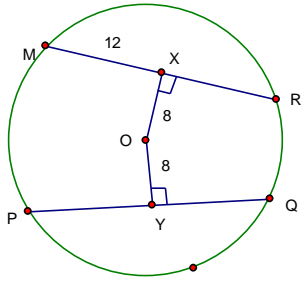

(O is the center of the circle)

c.

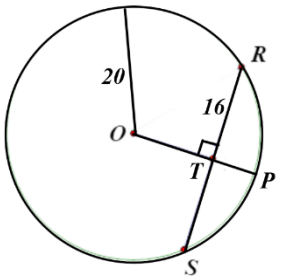

(O is the center of the circle)

a. XY = _____

b. OQ =_____

c. PT = _____

$m\widehat{RS}$ = _____

Unit 6 Polygons and Quadrilaterals

1) What is the sum of the measures of the interior angles of a hexagon?

2) If the measure of an exterior angle of a regular polygon is 18°, how many sides does the polygon have?

3) The measure of an interior angle of a regular polygon is 140°. How many sides does it have?

4) The measure of an interior angle of a regular polygon is four times the measure of its exterior angle. How many sides does the polygon have?

5) If each interior angle on a regular polygon has a measure of 168°, how many sides will the polygon have?

6) Find the value of the missing variables.

a.

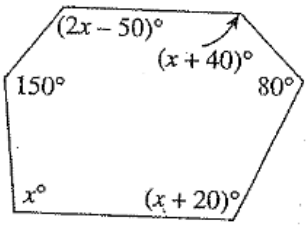

b.

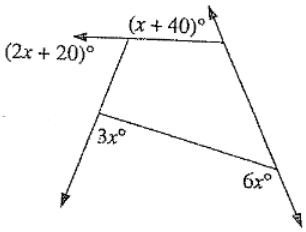

c.

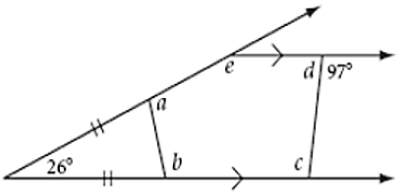

7)

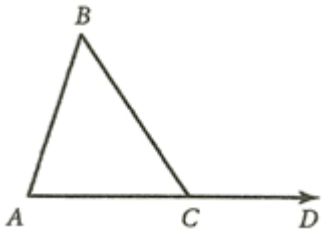

(diagram for #7 and 8)

If $m\measuredangle A = x + 5$, $m\measuredangle B = x$, and $m\measuredangle BCD = 125°$, then $m\measuredangle A =$

8) If $\overline{AC} \cong \overline{BC}$ and $m\measuredangle BCD = 108°$, then $m\measuredangle A =$

9)

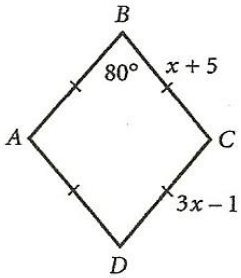

(diagram for #9-11)

What type of quadrilateral is *ABCD*? Why? Be specific

10) What is the length of side $\overline{AB}$? State a property that supports your answer.

11) What is the measure of ∡A? State a property that supports your answer.

12)

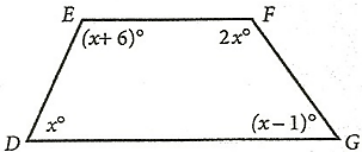

What is m∠G in quadrilateral DEFG?

13) Determine whether each statement is Sometimes, Always, or Never true. Justify each sometimes answer.

a. If a figure is a parallelogram, then it can be a trapezoid.
b. A square is a rhombus.
c. A rectangle is a square.
d. If a figure is a quadrilateral, then it has all right angles.
e. The diagonals of a square are perpendicular.

14)

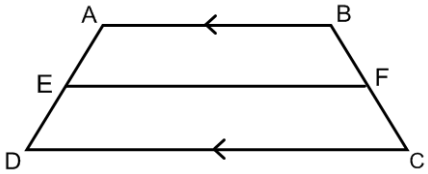

$\overline{EF}$ is the midsegment of trapezoid *ABCD*. If AB= $x^2 + 3x + 7$, DC = $x^2 + 6$, and EF = $7x - 1$, determine the length of EF.

15)

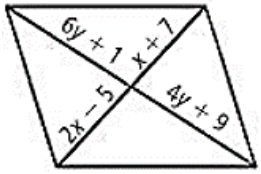

The quadrilateral below is a parallelogram. Find the values of *x* and *y*. State a property that supports your equations.

16) Quadrilateral *ABCD* is a parallelogram. If $AB = 2x^2 - 13x$, $CD = 24$, $m\angle D = (10y - 4)^\circ$, and $m\angle A = (4y + 2)^\circ$, find all possible values of *x* and *y*. State a property that supports your equations.

17) If rectangle JKLM has MK = 3x – 5, JL = 2y + 5, KL = x + 5, and JM = 4y – 5. Find JL and KL. State a property that supports your equation.

18)

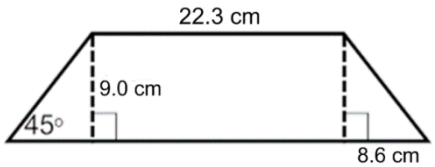

Find the area of the trapezoid below. Round your answer to the nearest tenth.

19)

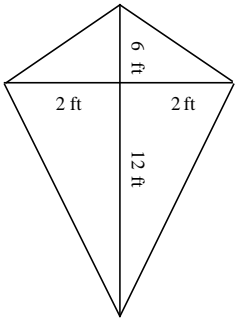

Find the area of the kite below.

20) *RHOM* is a rhombus. If $m\angle RHM = (2x^2 - 10x - 60)°$, $m\angle RMO = (x^2 + 9x - 110)°$, find $m\angle MRH$. State a property that supports your equation.

21)

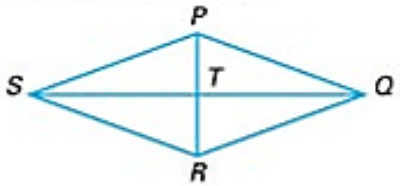

Given that *PQRS* is a rhombus, *PQ* = 5, *PR* = 6, *ST* = 4, $m\angle PQR = 74°$, find the following:

a. *QR* b. *TR*

c. *PT* d. *SQ*

e. $m\angle QPS$ f. $m\angle PTQ$

g. $m\angle QPT$ h. $m\angle PSR$

22) Find the measures of the numbered angles in each rhombus below.

a.

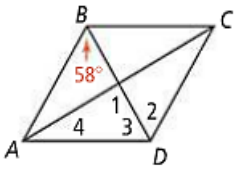

b.

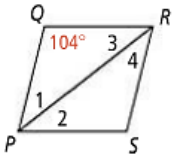

23) Find the area of the figures below.

a.

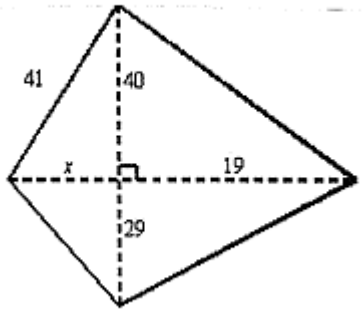

b.

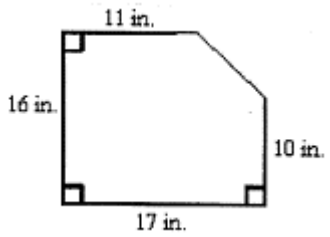

24)

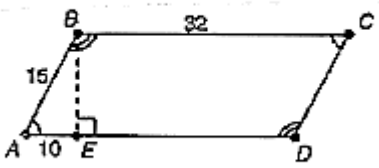

Find the area of the parallelogram ABCD. Leave answer in exact form (simplified square root).

25)

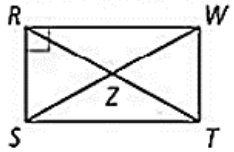

Find the value of x in the parallelogram to the right. State a reason for your equation.

$RZ = 2x + 5$,
$SW = 5x - 20$

26)

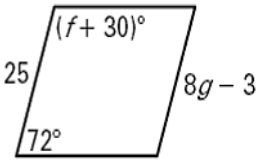

Find the values of f and g in the parallelogram to the right. State a reason for your equations.

27) In rhombus ABCD, $AB = 16$ and $AC = 28$. Find the area of the rhombus to the nearest tenth

28)

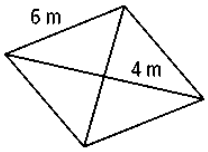

Find the area of the rhombus below.

29) Find the area of an octagon whose side length is 14 in.

30) Determine the area of an equilateral triangle whose side length is 14 in. Leave answer in simplified square roots if necessary.

31)

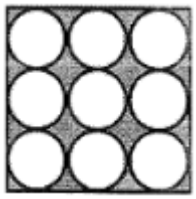

In the figure, each circle has a radius of 2 inches. What is the area of the shaded region rounded to the nearest hundredth?

32) Find the area of the regular polygons below. Round your answer to the nearest tenth.

a.

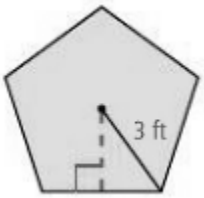

b.

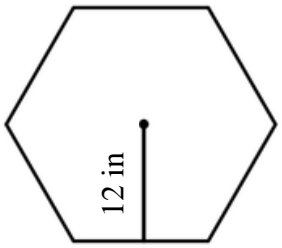

c.

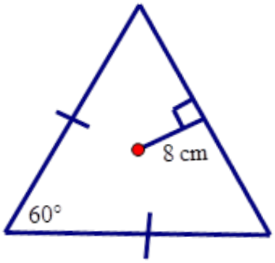

<u>Unit 7 Surface Area and Volume</u>

1) For the following find the surface area and volume of the solid. Give an exact, simplified answer.

a.

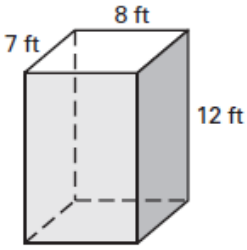

b.

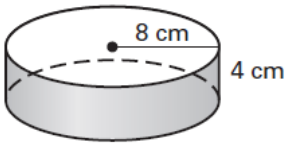

c.

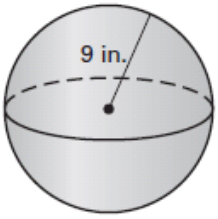

d.

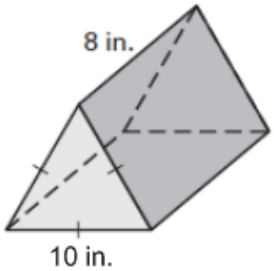

e.

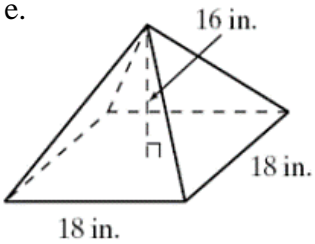

f.

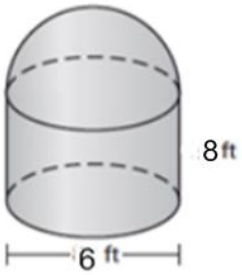

2) For the following, determine the surface area and volume of each right cone.

a.

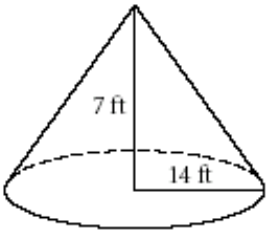

b.

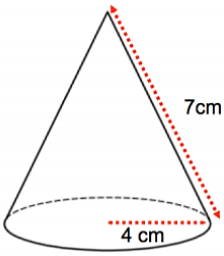

3) A right cone has a surface area of 152π square meters. The radius is 8 m. Determine the slant height.

4) The volume of a right cone is 27π cubic inches. The height is the same as the radius. Determine the surface area of the cone to the nearest hundredth.

5) Determine the surface area of a sphere with a diameter of 4". Leave answer in terms of π.

6) Determine the length of a radius if the surface area of a sphere is 36π cm^2.

7) Determine the volume of a sphere with a radius of 14 cm.

8) The volume of a sphere is 7776π ft^3. Find the surface area in terms of π.

9) Determine the volume of a sphere (in terms of π) if the surface area is 100π cm^2

10) For the following, determine the surface area and volume of each figure. Write answers in exact form and rounded to the nearest hundredth.

a.

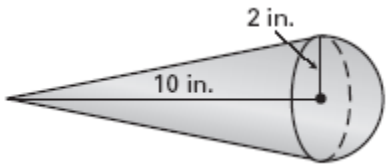

b.

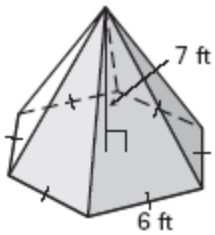

11)

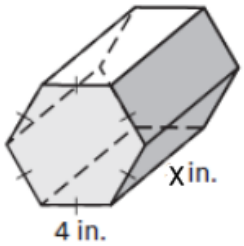

Find the volume of the prism below in terms of x.

Proofs

1)

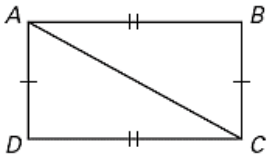

Given: $\overline{AD} \cong \overline{BC}$; $\overline{AB} \cong \overline{DC}$

Prove: $\overline{AD} \parallel \overline{BC}$

2)

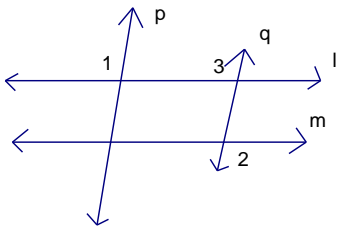

Given: p || q; $\angle 1 \cong \angle 2$

Prove: $l \| m$

3)

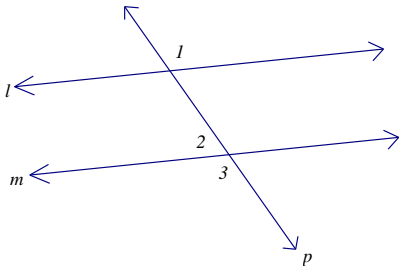

Given: $l \parallel m$

Prove: $\angle 1$ and $\angle 2$ are supplementary

4)

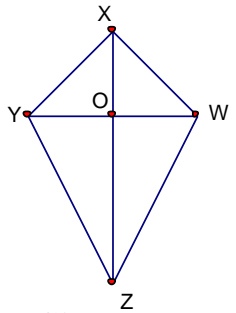

Given: $\overline{XY} \cong \overline{XW}$, $\overline{XZ}$ bisects $\angle YXW$

Prove: $\Delta ZYX \cong \Delta ZWX$

5)

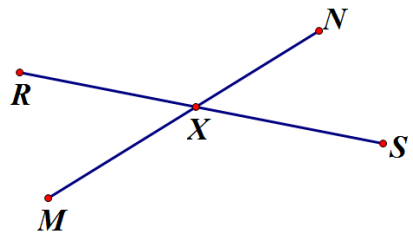

Given: X is the midpoint of $\overline{MN}$; $MX = RX$

Prove: $XN = RX$

6)

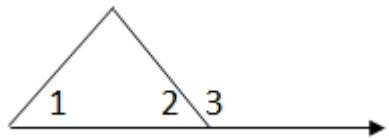

Given: $m\angle 1 + m\angle 3 = 180$

Prove: $\angle 1 \cong \angle 2$

7)

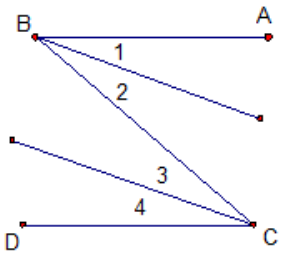

Given: $\angle 1 \cong \angle 3$, $\angle 2 \cong \angle 4$

Prove: $\angle ABC \cong \angle BCD$

8)

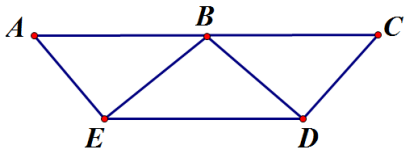

Given: $\overline{AE} \perp \overline{BE}$, $\overline{CD} \perp \overline{BD}$, $\overline{AC} \parallel \overline{ED}$, $\angle BED \cong \angle BDE$

Prove: B is the midpoint of $\overline{AC}$

9)

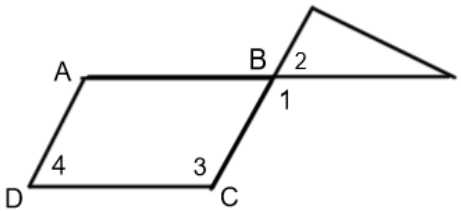

Given: $\angle 2$ *is supplementary to* $\angle 3$; $\overline{AD} \parallel \overline{BC}$

Prove: $m\angle 1 + m\angle 4 = 180$