Dividing Decimals with Models

Name_____ Date_____

Draw a model to solve each expression.

Example: 0.8

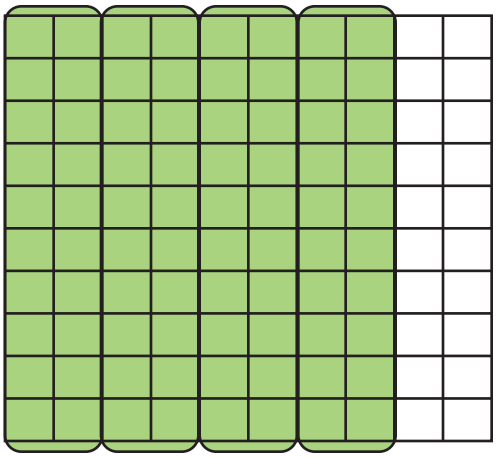

÷ 4 = 0.2

1.

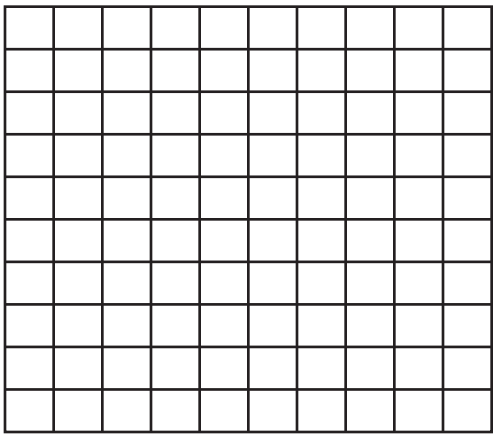

0.6 ÷ 2 =____

2.

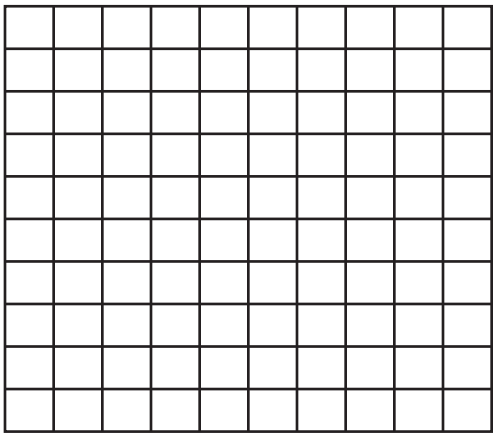

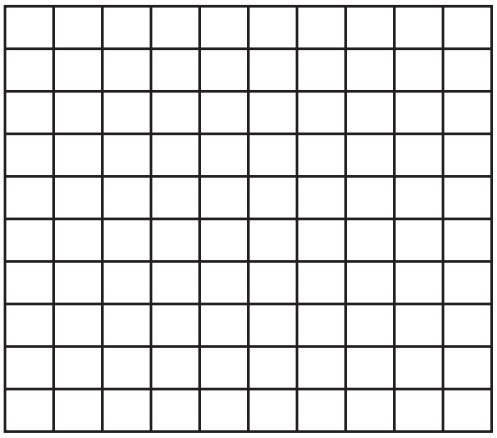

1.5 ÷ 3 = _____

3.

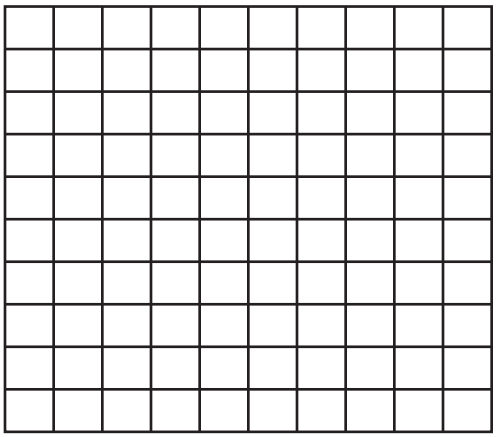

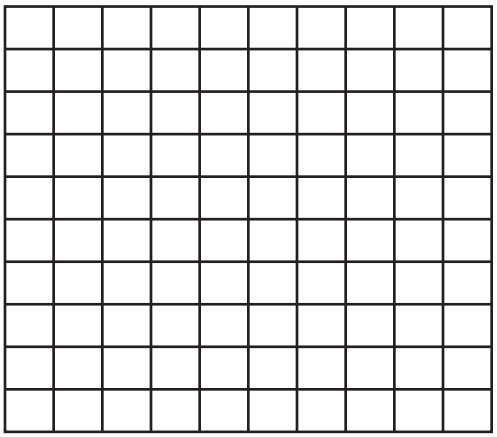

1.35 ÷ 9 = _____

© 2007 - 2020 Education.com

Dividing Decimals with Models

Name_____ Date_____

Draw a model to solve each expression.

4. 2.8 ÷ 4 =____

5. 2.4 ÷ 8 =____

6. 2.7 ÷ 6 = _____

© 2007 - 2020 Education.com