US HISTORY NAME _____HR_____

US. MAP ASSIGNMENT

INSTRUCTIONS:

1. POLITICAL MAP -AN OUTLINE OF THE US STATES AND MAN-MADE FEATURES

2. PHYSICAL MAP – AN OUTLINE OF THE NATURAL FEATURES OF THE US

FILL IN THE ITEMS LISTED BELOW; COLOR FOLLOWING INSTRUCTIONS. YOU MAY CROSS OFF THE ITEMS AS YOU LABEL THEM ON THE TWO MAPS – PLEASE MAKE SURE YOU ARE USING THE CORRECT MAP AND PUT YOUR FIRST & LAST NAMES ON THE MAP AND YOUR HOUR. **INK PLEASE!**

A. POLITICAL MAP – follow the instructions below, use the outline map showing the 50 states

1. Label the 50 US states in all-capital letters with no abbreviations; for the New England states you will have to write smaller or write the names in the Ocean and draw a line to the state.

2. Label all 50 state capital cities and place a star in the location of the city within the state. Except for the first letter, use lower-case letters.

3. Locate and label the national capital city in the correction location & <u>underline</u> the name.

4. Place a dot and label the following major or historic cities:

Baltimore	Pittsburgh
Cincinnati	Chicago
Houston	Dallas
Los Angeles	San Francisco
Milwaukee	Omaha
New Orleans	St. Louis
New York City	Kansas City, MO
Philadelphia	Detroit
Portland	Seattle

B. PHYSICAL MAP – follow the instructions below, use the natural features map of the US

1. Label the following bodies of water and shade blue

Lake Huron	Lake Ontario	Lake Michigan
Lake Erie	Lake Superior	Lake Champlain
Great Salt Lake	Lake of the Ozarks	Gulf of Mexico
Atlantic Ocean	Pacific Ocean	Gulf of Alaska

OVER

2. Label the following rivers and trace them from their source to where they empty in green

Mississippi River	Missouri River	Ohio River	Rio Grande
Arkansas River	Colorado River	Columbia River	Snake River

3. Label the mountain ranges, deserts or other physical features and shade in brown

Rocky Mountains	Appalachian Mountains
Sierra Nevada	Smoky Mountains
Mohave Desert	Great Basin
Great Plains	Blue Ridge Mountains

HOTA NAME _____HR_____

MAP OF CANADA

A. POLITICAL MAP

1. Name and label all provinces and territories in CAPITAL LETTERS
2. Place a dot in the correct location and name each of the provincial capital cities
3. Place a star in the correct location and label the national capital
4. Place a dot in the correct location and name these major cities in Canada:

Labrador City Vancouver Montreal Saskatoon

B. PHYSICAL MAP

1. Label the following bodies of water and shade or outline blue:

Atlantic Ocean
Gulf of Alaska
Lake of the Woods
Great Slave Lake
Bay of Fundy
St. Lawrence River
Pacific Ocean
Gulf of St. Lawrence
James Bay
Great Bear Lake
Hudson Bay
Foxe Strait

2. Label the following landforms or islands and shade green:

Baffin Island
Prince of Wales Island
Vancouver Island
Victoria Island
Queen Charlotte Island
Queen Elizabeth Island

HOTA NAME _____HR_____

CENTRAL AMERICAN AND CARIBBEAN MAP ASSIGNMENT

POLITICAL MAP

1. Locate and label all nations in capital letters

2. Place a dot in the correct location for the national capital cities

3. Locate and label the following islands, and place a dot in the correct location for their Capital cities

Bahamas
Dominican Republic
Jamaica
Puerto Rico
Cuba
Haiti
Virgin Islands

4. Label the following groups of islands

Hispaniola Greater Antilles Lesser Antilles

PHYSICAL MAP

1. Label the following bodies of water and shade or outline in blue

Atlantic Ocean
Caribbean Sea
Gulf of Honduras
Jamaica Chanel
Lake Nicaragua
Panama Canal
Pacific Ocean
Gulf of Mexico
Gulf of Panama
Strait of Florida
Lake Chapata

2. Label the following landforms and shade in green

Sierra Madre del Sur
Sierra Madre Occidental
Yucatan Peninsula
Sierra Madre Oriental

OVER

SOUTH AMERICA MAP

A. POLITICAL MAP

1.

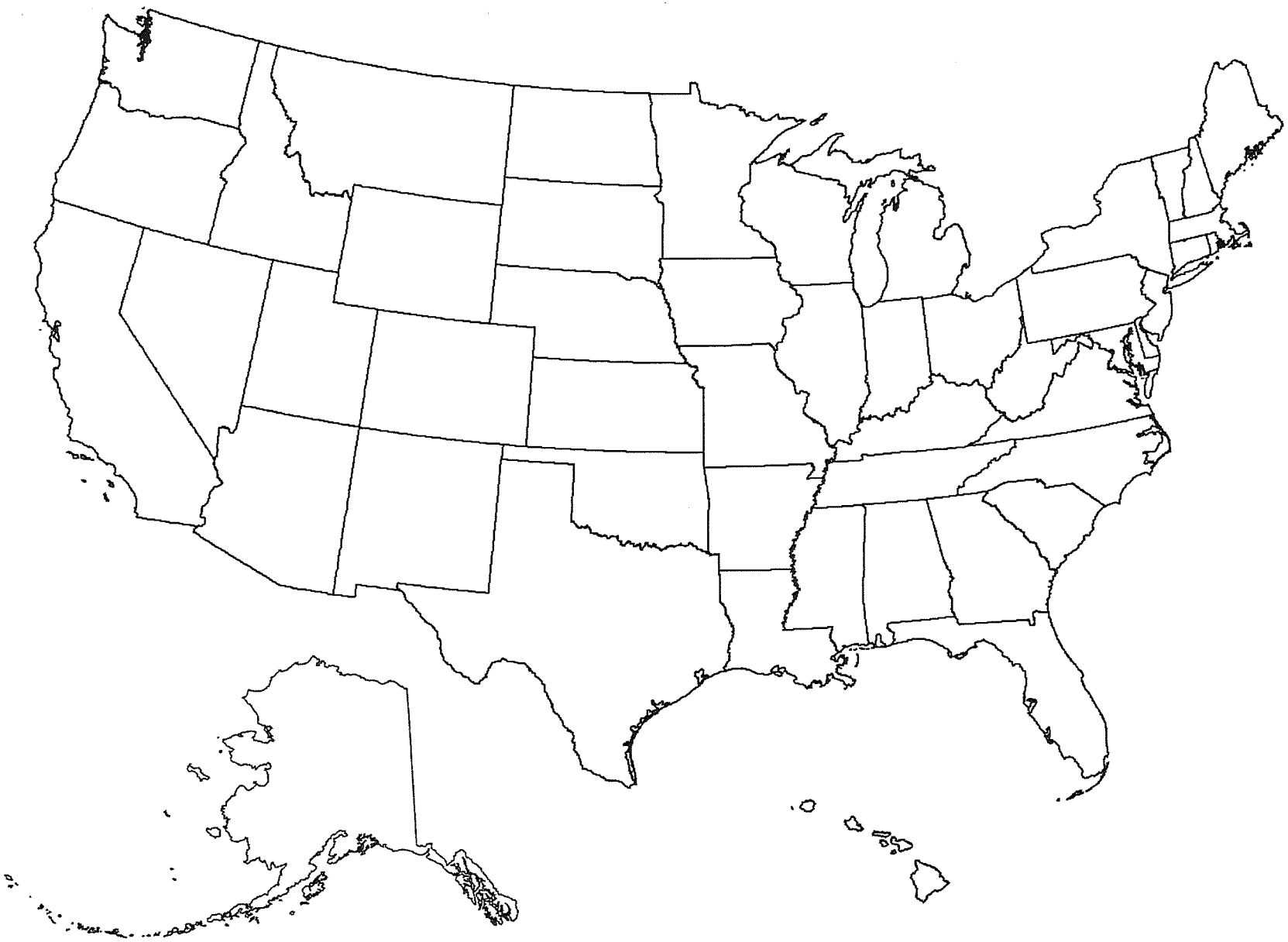

Locate and label the nations listed below in capital letters

Argentina	Bolivia
Brazil	Chile
Colombia	Ecuador
French Guiana	Guyana
Paraguay	Peru
Suriname	Uruguay
Venezuela	

2. Locate with a dot in the correct location and label the capital cities of the nations above.

3. Locate and label the islands listed below:

Falklands	Galapagos
	Tierra del Fuego

B. PHYSICAL MAP

1. Locate and label the following bodies of water, shade or outline in blue

Atlantic Ocean	Pacific Ocean
Caribbean Sea	Gulf of Guayaquil
Strait of Magellan	Angel Falls
Amazon River	Sao Francisco River
Rio de la Plata	Colorado River
Lake Titicaca	Lake Maracaibo

2. Locate and label the following landforms, shade in green:

Andes Mountains	Brazilian Highlands
Guiana Highlands	Mt. Aconcagua
Amazon Basin	Atacama Desert
Queen Adelaid Archipelago	Chronos Archipelago
Gran Chaco	Patagonia

Printable Maps By: WaterproofPaper.com

More Free Printables: Calendars Maps Graph Paper Targets

THE UNITED STATES - PHYSICAL FEATURES & BOUNDARIES

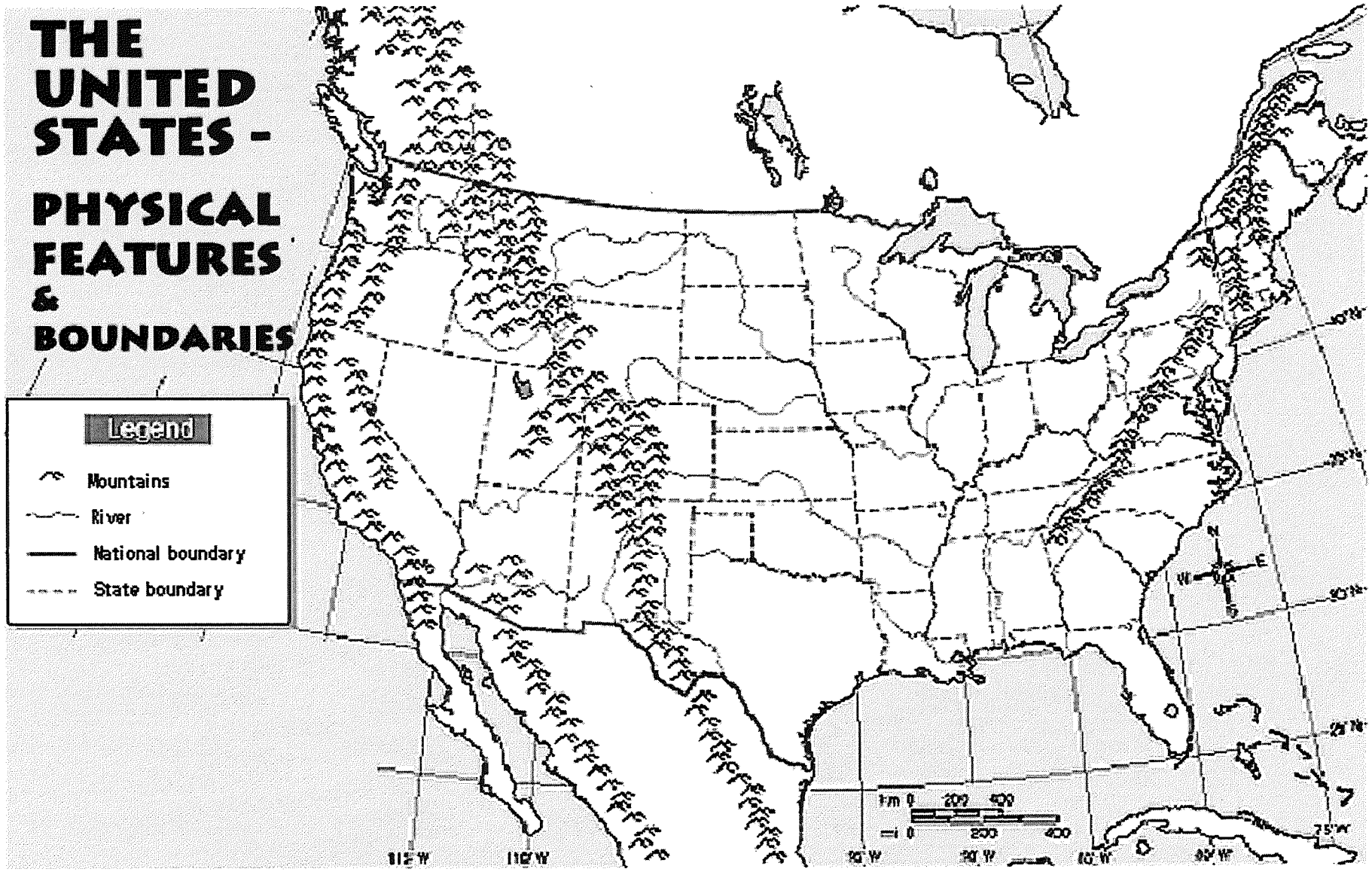

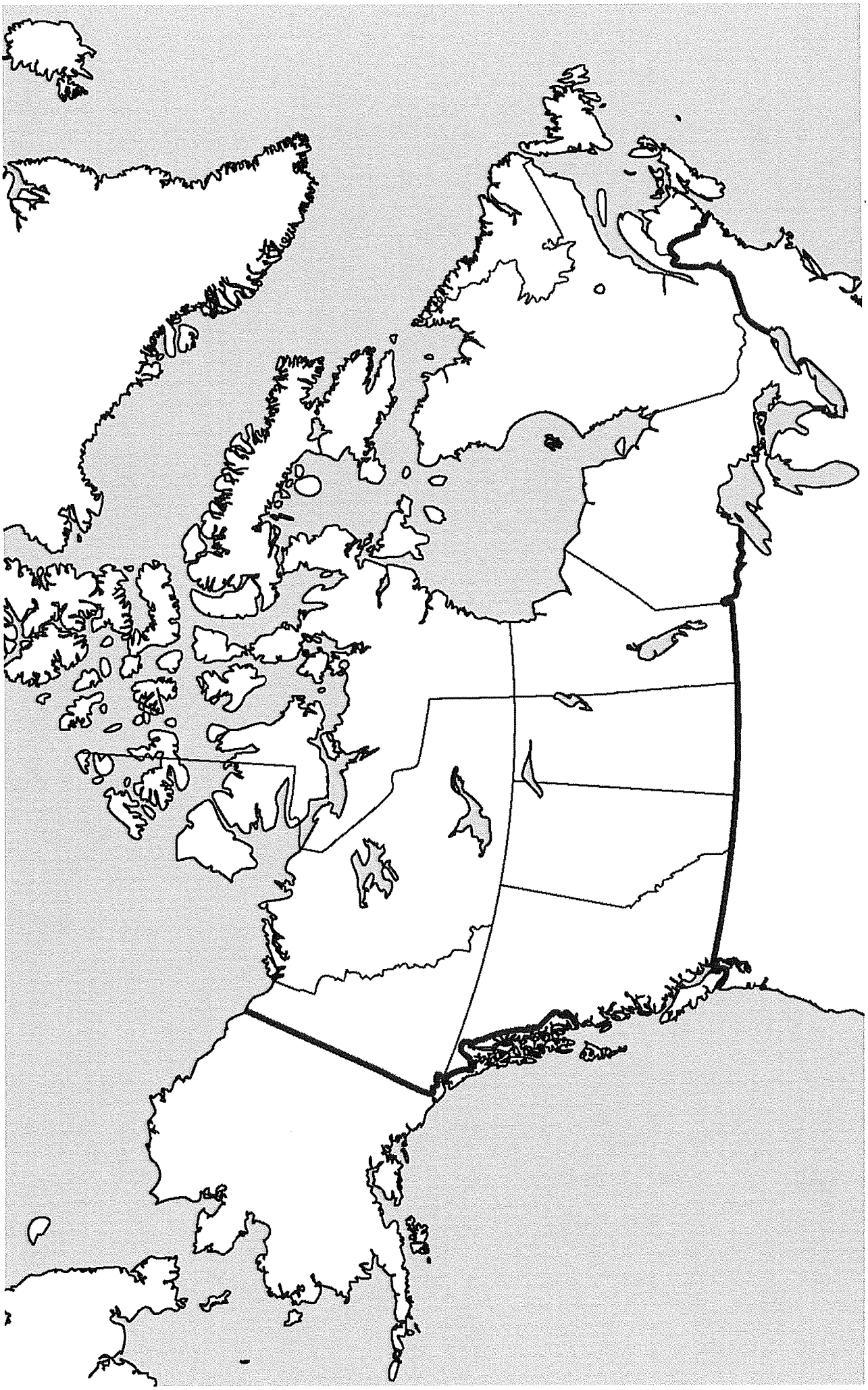

Central America

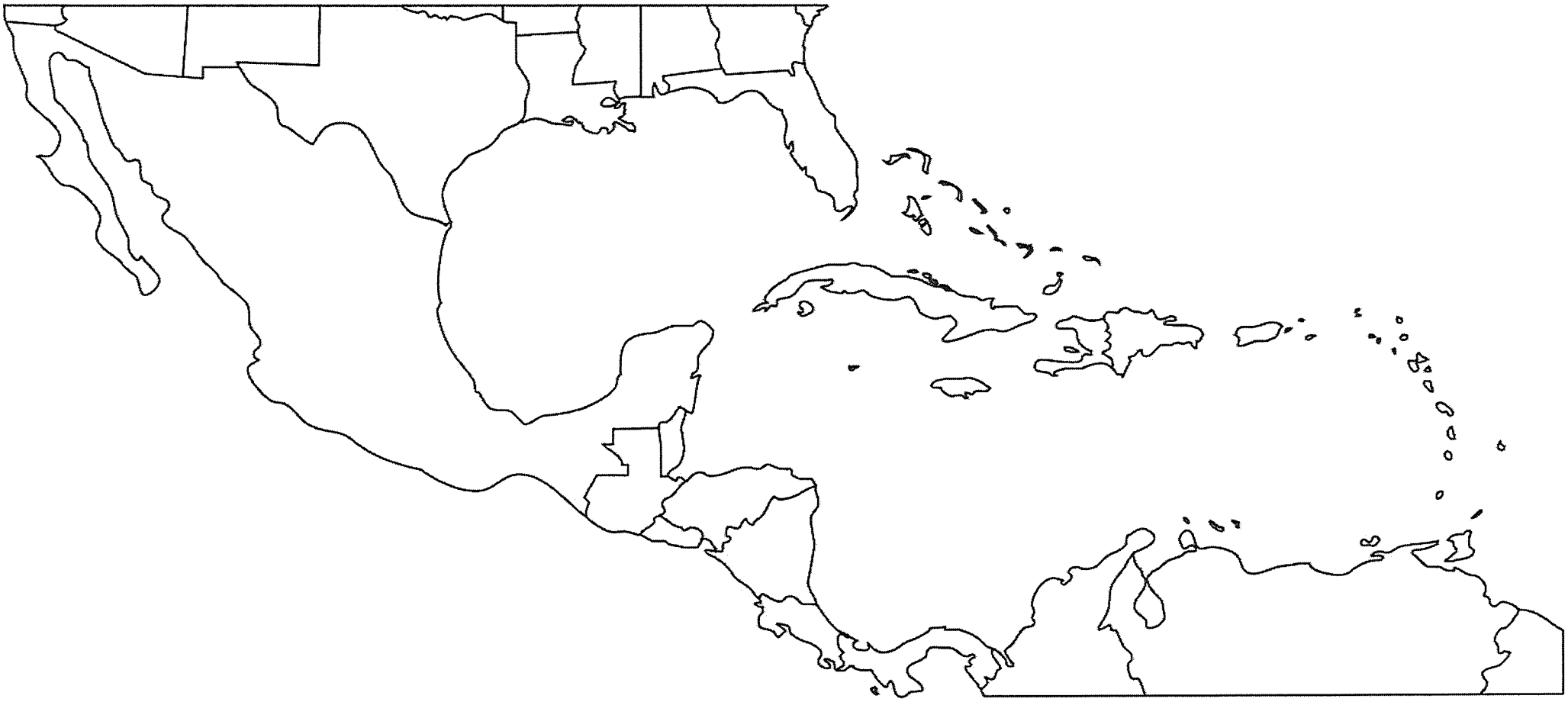

This is a royalty free image that can be used for your personal, corporate or education projects.
It can not be resold or freely distributed, if you need an editable PowerPoint or Adobe Illustrator version of this map please visit www.bjdesign.com or www.mapsfordesign.com.
This text can be cropped off. © Copyright Bruce Jones Design Inc. 2011

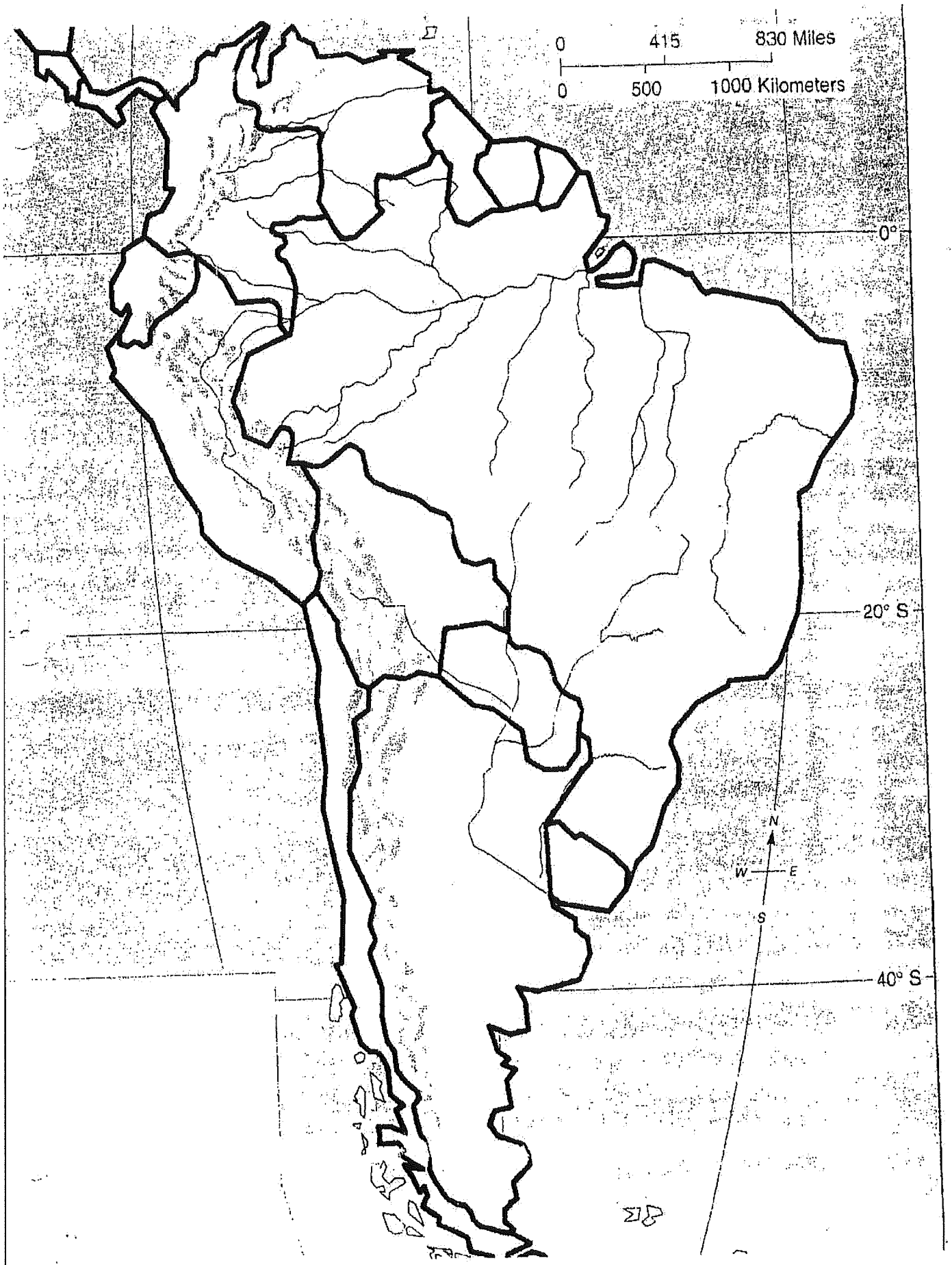
0
415
830 Miles
0
500
1000 Kilometers
0°
20° S
40° S
N
W
E
S