SECOND GRADE

DAILY MATH

SUMMER PRACTICE

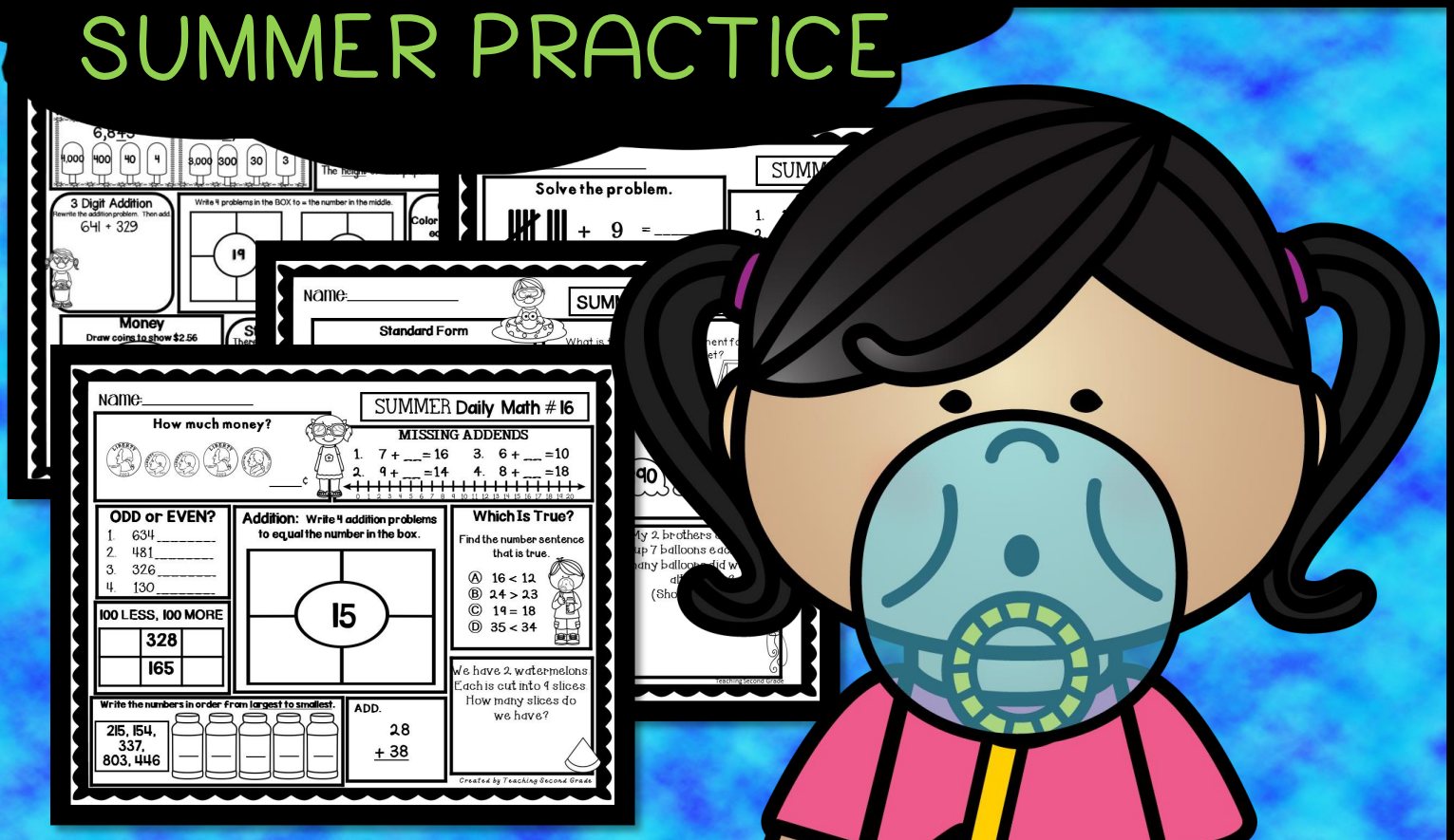

SUMMER

Daily Math

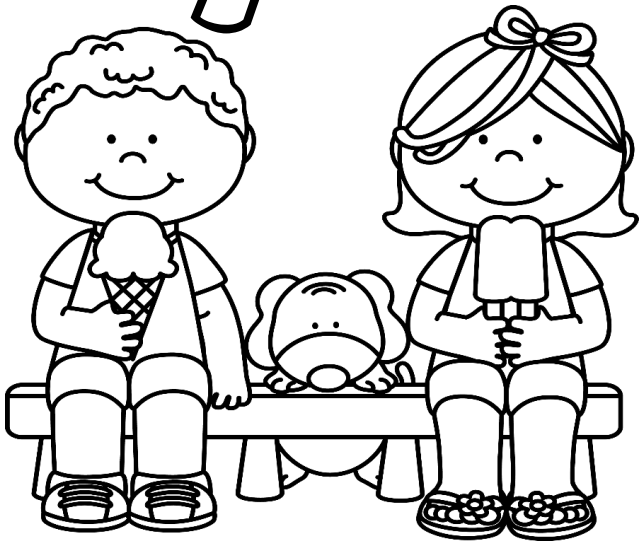

Name:_____

Name:_____

SUMMER Daily Math #1

Addition

Write the answer for each problem.

1. 3 + 2 = ____
2. 7 + 1 = ____
3. 5 + 4 = ____
4. 6 + 3 = ____
5. 3 + 4 = ____
6. 9 + 0 = ____

Fill in the missing numbers below.

2	4		8	
		16	18	
	24			30
32		36		
	44			50

Word Problem

Cami had 6 pencils. Don gave him 7 more. How many pencils does Cami have now?

(Show your work)

How Much Money?

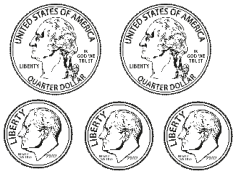

_____¢

ODD or EVEN?

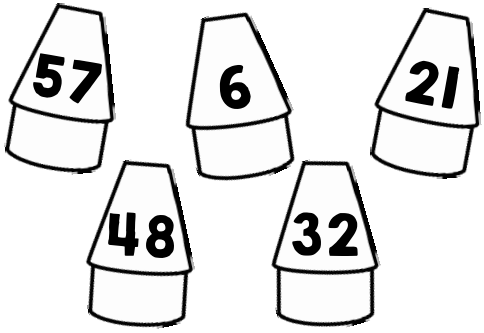

odd = purple even = green

Missing Addend

16 - ☐ = 9

work space

Add.

33
+ 24

54
+ 25

Name:_____

SUMMER Daily Math #2

ADD 10.

35		53	
42		27	
24		69	

Double, then add 10.

Number	Double	+ 10
4		
6		

Money

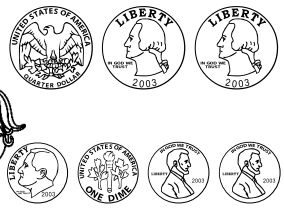

Circle: Odd or Even.

_____¢

Addition Facts

7 + 2 = ___

8 + 4 = ___

5 + 5 = ___

3 + 9 = ___

6 + 3 = ___

7 + 2 = ___

What time is it?

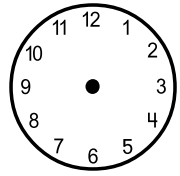

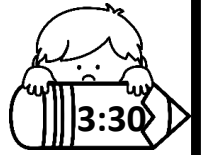

Draw the hands to show the time.

Use the symbol <, >, or = below.

6 + 6 ◯ 7 + 5

9 + 4 ◯ 5 + 6

8 + 8 ◯ 6 + 9

Place Value

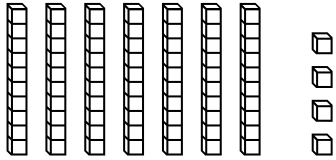

How many blocks?

_____

Color the problems that = 10.

4 + 6

9 + 1

2 + 8

2 + 4

4 + 4

Name:_____

SUMMER Daily Math #3

What's Missing?

Write the number that comes between.

124, ___, 126	400, ___, 402
210, ___, 212	360, ___, 362

Complete the fact family.

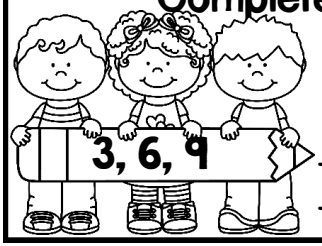

_____ + _____ = _____

_____ + _____ = _____

_____ - _____ = _____

_____ - _____ = _____

In and Out Boxes

RULE: + 3

14	
8	
	16
10	

Skip Counting ~ Finish the Pattern.

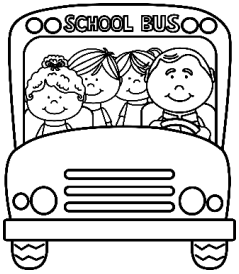

1. 30, _____, 50, _____, _____, _____
2. 20, _____, _____, 50, _____, _____
3. _____, 60, 70, _____, _____, _____

Add.

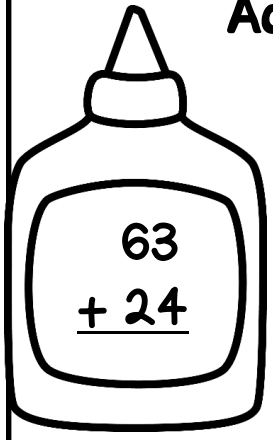

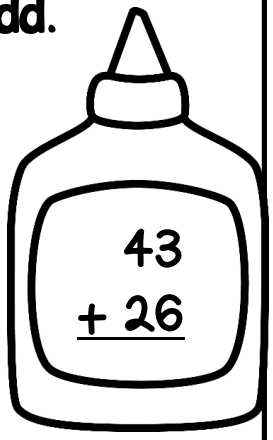

More or Less?

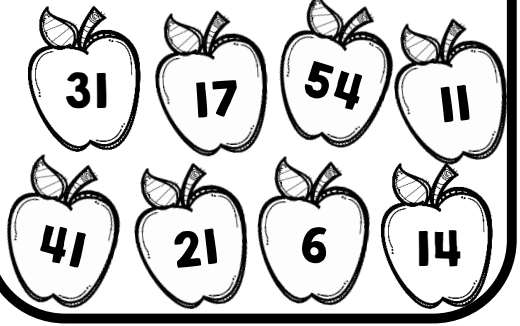

Use the color code

Yellow < 20 Green > 20

Write the word.

10 = _____

17 = _____

20 = _____

11 = _____

Name:_____

SUMMER Daily Math #4

Place Value ~ Make the smallest and largest number from the digits.

DIGITS	LEAST NUMBER	GREATEST NUMBER
4,7	47	74
8,1		
2,5		

Time ~ Color in the correct time.

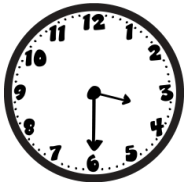

3:20

3:30

Subtraction

Write 2 subtraction problems that = 10.

____ - ____ = 10

____ - ____ = 10

Use the symbols <, >, or = in each box below.

65 ◯ 56

43 ◯ 91

88 ◯ 78

58 ◯ 85

Money

Show 2 ways to make 40¢.

Word Problem

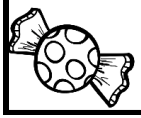

I brought 17 pieces of candy to school. I gave out 8 pieces to my friends. How many pieces do I have left?

(Show your work)

Shapes

Write the number of sides for each shape.

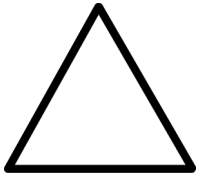

____ sides

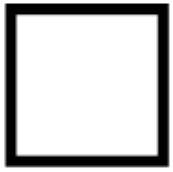

____ sides

Addition

Color the 2 numbers in each row that make ten.

4	7	6
3	4	7
1	2	9

Teaching Second Grade

Name:_____

SUMMER Daily Math #5

Addition

Write the answer for each problem.

1. 8 + 3 = ____
2. 2 + 1 = ____
3. 4 + 6 = ____
4. 7 + 8 = ____
5. 6 + 7 = ____
6. 8 + 2 = ____

Word Problem

Annie had 11 pencils in her desk. She brought 3 more to school. How many pencils does she have now?

(Show your work)

How Much Money?

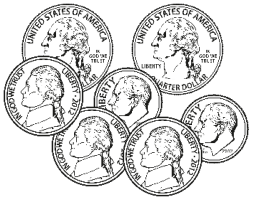

_____¢

Fill in the missing numbers below.

	10	15		25
30			45	
	60			75
80		90		

ODD or EVEN?

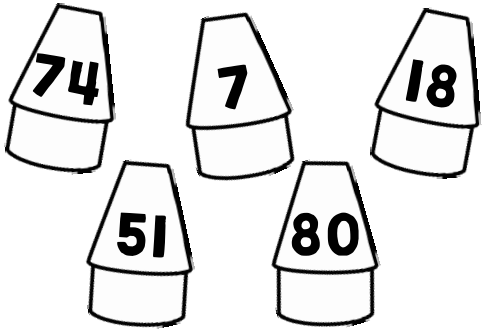

odd = purple even = green

Missing Addend

18 - ☐ = 8

work space

Add.

53
+ 16

44
+ 25

Name:_____

SUMMER Daily Math #6

How many dogs in all?

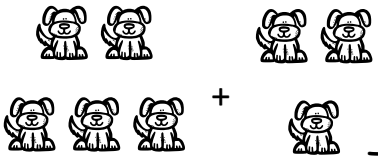

____ + ____ = ____

Count the money.

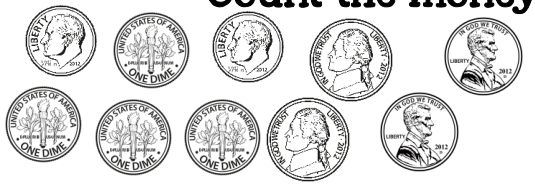

_____¢

How many cubes?

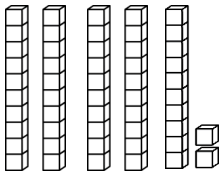

_____

Answer. Then write the turn-around fact.

9 + 6 ⇒ _____ ____+____=____

5 + 6 ⇒ _____ ____+____=____

5 + 7 ⇒ _____ ____+____=____

3 + 8 ⇒ _____ ____+____=____

Color the number in each row that is the LEAST.

24	35
66	73
20	41

Circle the digit in the ones place.

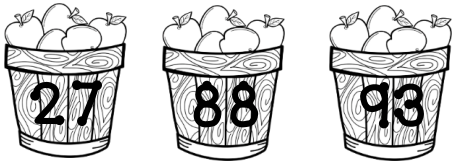

Write the number.

fifteen _____

sixty-one _____

twenty-four _____

twelve _____

forty-two _____

Write the time.

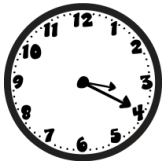

____:____

Finish the Pattern.

+5 15, ____, 25, ____, ____, ____, 45

+5 40, ____,____,____,____, 65, ____

Complete the Fact Family.

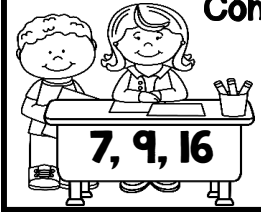

_____ + _____ = _____

_____ + _____ = _____

_____ - _____ = _____

_____ - _____ = _____

Created by Teaching Second Grade

Name:_____

SUMMER Daily Math #7

How many cats in all?

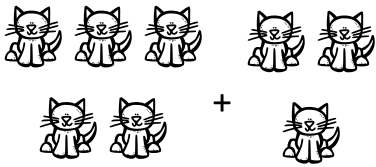

____ + ____ = ____

Count the money.

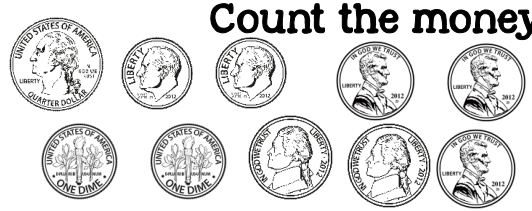

_____¢

Place Value~ How many cubes?

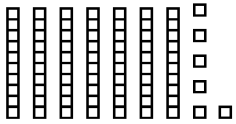

_____

Answer. Then write the turn-around fact.

8 + 6 ⇒ _____ ____+____=____

3 + 7 ⇒ _____ ____+____=____

3 + 9 ⇒ _____ ____+____=____

5 + 8 ⇒ _____ ____+____=____

Color the number in each row that is the LEAST.

57	23
48	75
84	66

Circle the digit in the tens place.

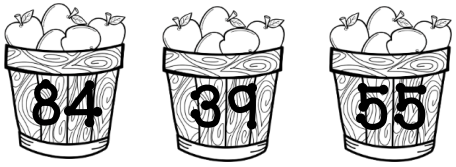

Write the number.

sixteen _____

fifty-two _____

thirty-four _____

fifteen _____

forty-one _____

Write the time.

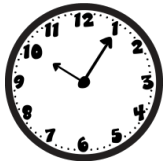

____:____

Finish the Pattern.

+5 20, _____, 30, _____, _____, _____, 50

+5 65, _____,_____,_____,_____, 90, _____

Complete the Fact Family.

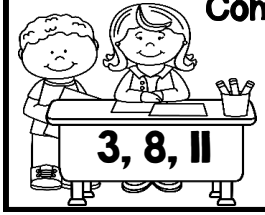

_____ + _____ = _____

_____ + _____ = _____

_____ - _____ = _____

_____ - _____ = _____

Created by Teaching Second Grade

Name:_____

SUMMER Daily Math #8

Circle the name of each shape.

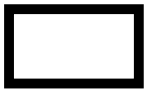

circle rectangle square

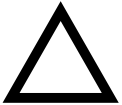

oval triangle circle

Fill in the Missing Number.

3 + ☐ = 10 8 + ☐ = 10

7 + ☐ = 10 6 + ☐ = 10

Place Value~ How many cubes?

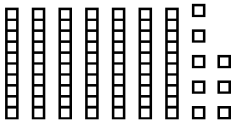

_____

Solve the problem. Highlight the key words.

9 students like the color yellow. 12 students like the color purple. Which color do more students like?

_____

Color the number in each row that is the LEAST.

38	12
25	54
76	83

Write the number that comes before.

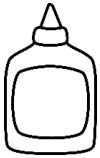

, 37, 38

Write the number that comes after.

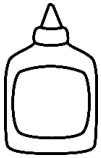

45, 46,

Write the time.

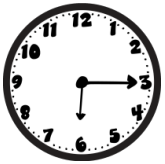

____:____

Finish the Pattern.

+2 34, _____, 38, _____, _____, _____, 46

+2 48, _____,_____,_____,_____, 58, _____

Complete the Fact Family.

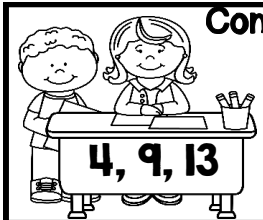

_____ + _____ = _____

_____ + _____ = _____

_____ - _____ = _____

_____ - _____ = _____

Created by Teaching Second Grade

Name:_____

SUMMER Daily Math #9

Circle the name of each shape.

circle rectangle square

oval triangle circle

Fill in the Missing Number.

4 + ☐ = 10

7 + ☐ = 10

9 + ☐ = 10

3 + ☐ = 10

Write the name and value of each coin.

Solve the problem. Highlight the key words.

7 girls were in the classroom. 3 more girls joined them. How many girls were in the classroom?

_____

Color the number in each row that is the MOST.

67	49
88	89
110	101

Write the number that comes before.

_____, 88, 89

Write the number that comes after.

53, 54, _____

Write the time.

____:____

Finish the Pattern.

+3 33, _____, 39, _____, _____, _____, 51

+3 54, _____,_____,_____,_____, 69, _____

Number Order ~ Write the numbers in order from LEAST TO GREATEST.

23, 8, 33, 46, 7

Created by Teaching Second Grade

Name:_____

SUMMER Daily Math # 10

How Much Money?

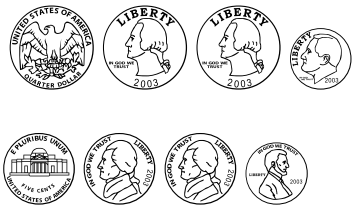

_____¢

Fill in the Missing Number.

4 + ☐ = 12

6 + ☐ = 12

7 + ☐ = 12

5 + ☐ = 12

Color the problem and answer the same.

8 + 8 =

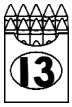

9 + 4 =

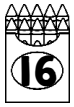

Solve the problem. Highlight the key words.

8 boys were playing tennis. 8 more boys joined them. How many boys were playing tennis?

_____

Color the number in each row that is the MOST.

178	187
349	335
213	231

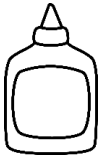

Write the number that comes before.

, 240, 241

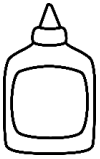

Write the number that comes after.

213, 214,

Write the time.

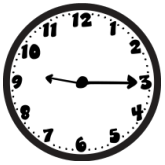

____:____

Finish the Pattern.

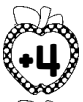

48, _____, 56, _____, _____, _____, 72

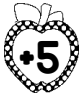

30, 35,_____,_____,_____, 55, _____

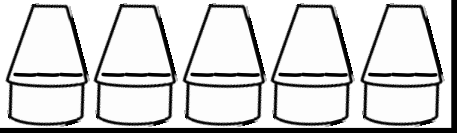

Number Order ~ Write the numbers in order from LEAST TO GREATEST.

67, 20, 83, 87, 17

Created by Teaching Second Grade

Name:_____

SUMMER Daily Math #11

Solve the problem.

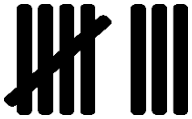

+ 9 = _____

Solve each problem.

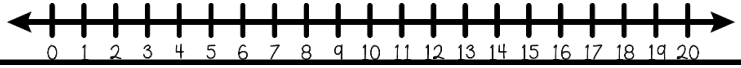

1. 18 - 9 =
2. 14 - 7 =
3. 15 - 5 =
4. 13 - 8 =

Place Value

What's the value of the underlined digit?

4<u>3</u> = 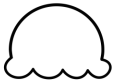

5<u>9</u> = 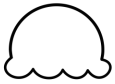

Fill in the missing numbers.

	58	

Write the 4 problems for this fact family.

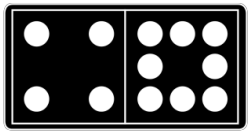

____ + ____ = ____ ____ - ____ = ____

____ + ____ = ____ ____ - ____ = ____

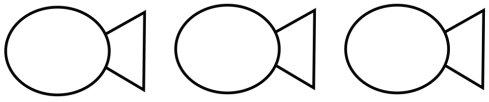

Write the 3 numbers in this fact family.

Color the number in each row that is the EVEN.

525	340
638	291
742	223

Adding 10

1. 43 + 10 =
2. 76 + 10 =
3. 39 + 10 =
4. 15 + 10 =

What number is 10 more than 76?

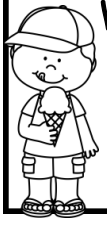

Ⓐ 81
Ⓑ 86
Ⓒ 68
Ⓓ 66

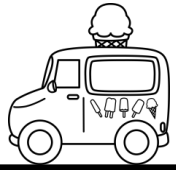

PLACE VALUE

313 = _____hundreds _____ tens _____ ones

858 = _____hundreds _____ tens _____ ones

Created by Teaching Second Grade

Name:_____

SUMMER Daily Math # 12

How much money?

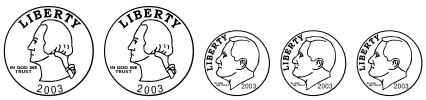

_____¢

Solve each problem.

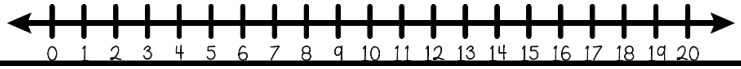

1. 9 + 9 =
2. 5 + 7 =
3. 4 + 8 =
4. 7 + 6 =

ODD or EVEN?

5 + 7 = ___ ODD EVEN

3 + 8 = ___ ODD EVEN

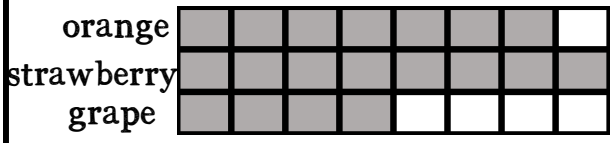

How many more students like strawberry popsicles than grape?

_____

MAKE 16. Show 3 equations that equal 16.

_____

_____

_____

Circle the digit in the tens place.

220 854 631

ADD 100.

1. 164 + 100 =
2. 512 + 100 =
3. 744 + 100 =
4. 358 + 100 =

Color the problems that = 10.

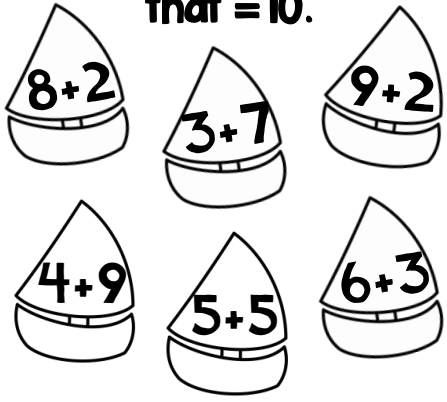

Write the numbers in order from largest to smallest.

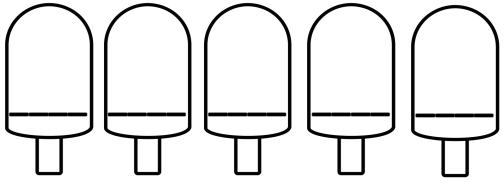

53, 16, 94, 24, 25

Write the time.

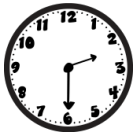

___:___

Created by Teaching Second Grade

Name:_____

SUMMER Daily Math # 13

Solve the problem.

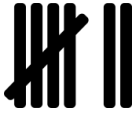

+ 10 = _____

Solve each problem.

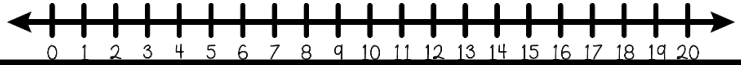

1. 3 + 10 =
2. 8 + 11 =
3. 9+ 7 =
4. 9 + 8 =

Greater than, Less than, = to

9+2 ◯ 8+3

4+6 ◯ 3+5

ADD.

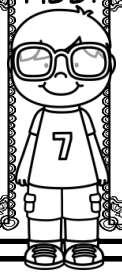

73
+ 24

36
+ 32

Draw the hands.

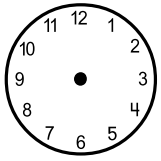

9:25

Fill in the missing numbers.

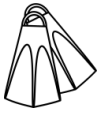

	64	

Find the missing sign.

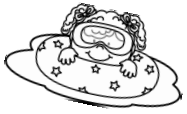

75 ◯ 88

Ⓐ >
Ⓑ <
Ⓒ =

Adding 10

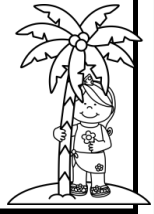

1. 75 + 10 =
2. 48 - 10 =
3. 72 + 10 =
4. 99 - 10 =

Finish the Pattern.

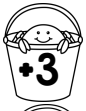

18, _____, 24, _____, _____, _____, 37

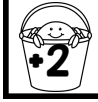

60, _____,_____,_____,_____, 70, _____

PLACE VALUE

428 = _____hundreds _____ tens _____ ones

837 = _____hundreds _____ tens _____ ones

Created by Teaching Second Grade

Name:_____

SUMMER Daily Math # 14

How much money?

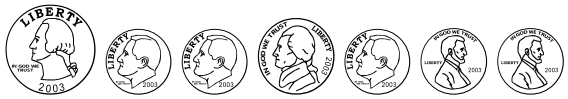

_____¢

Solve each problem.

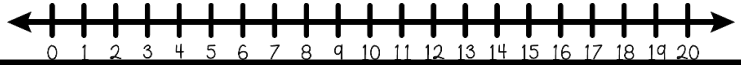

1. 12 - 4 =
2. 13 - 8 =
3. 11 - 6 =
4. 17 - 9 =

ODD or EVEN?

7 + 10 = ___

14 + 2 = ___

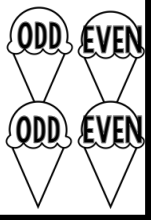

Color the problems that = 9.

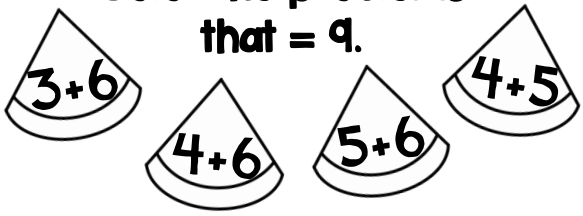

MAKE 18. Show 3 equations that equal 18.

Adding 3 digits.

4 + 6 + 5 = ___

8 + 3 + 7 = ___

2 + 6 + 8 = ___

ADD 100.

1. 423 + 100 =
2. 624 + 100 =
3. 743 + 100 =
4. 167 + 100 =

Sort it out. Write the problem under each amount

5 + 5 6 + 3 7 + 3

9 + 1 4 + 5 8 + 1

= 9	= 10

Write the numbers in order from largest to smallest.

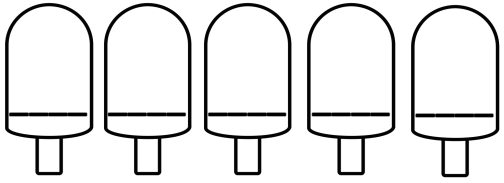

49, 85, 81, 29, 37

Write the time.

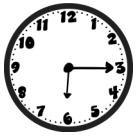

___:___

Created by Teaching Second Grade

Name:_____

SUMMER Daily Math # 15

What Number Am I?

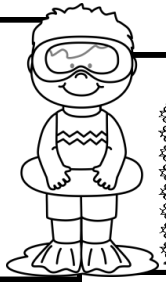

I have an 8 in the ones place and a 4 in the tens place.

_____

Show 2 ways to = 55¢

Place Value

What's the value of the underlined digit?

7<u>8</u>0 =

28<u>3</u> =

Write the 4 problems for this fact family.

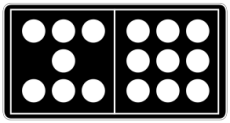

____ + ____ = ____ ____ - ____ = ____

____ + ____ = ____ ____ - ____ = ____

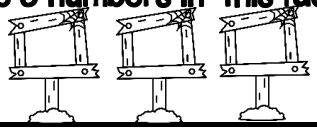

Write the 3 numbers in this fact family.

Color the number in each row that is the ODD.

318	455
509	657
874	700

Fill in the missing numbers.

	64	

Adding 100

1. 523 + 100 =
2. 856 + 100 =
3. 192 + 100 =
4. 604 + 100=

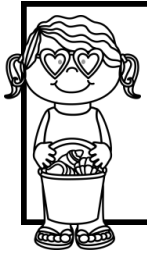

What number is 100 more than 456?

Ⓐ 556
Ⓑ 256
Ⓒ 456

PLACE VALUE

584 = _____hundreds _____ tens _____ ones

678 = _____hundreds _____ tens _____ ones

Created by Teaching Second Grade

Name:_____

SUMMER Daily Math # 16

How much money?

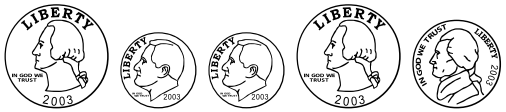

_____¢

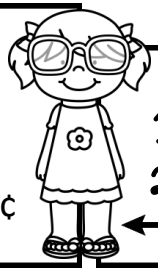

MISSING ADDENDS

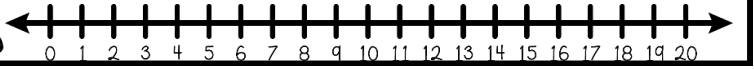

1. 7 + ___ = 16
2. 9 + ___ = 14
3. 6 + ___ = 10
4. 8 + ___ = 18

ODD or EVEN?

1. 634 _____
2. 481 _____
3. 326 _____
4. 130 _____

100 LESS, 100 MORE

	328	
	165	

Addition: Write 4 addition problems to equal the number in the box.

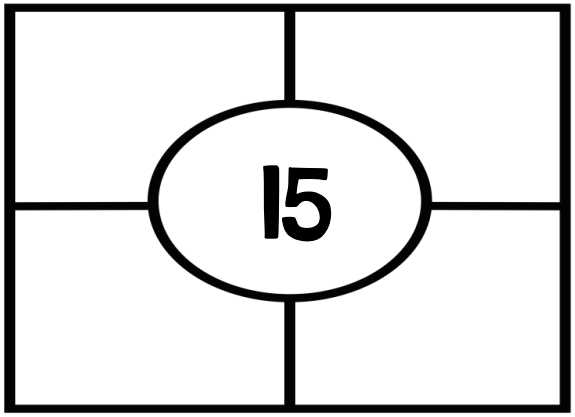

Which Is True?

Find the number sentence that is true.

Ⓐ 16 < 12
Ⓑ 24 > 23
Ⓒ 19 = 18
Ⓓ 35 < 34

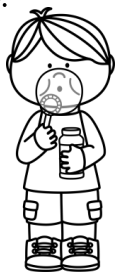

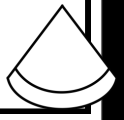

We have 2 watermelons. Each is cut into 9 slices. How many slices do we have?

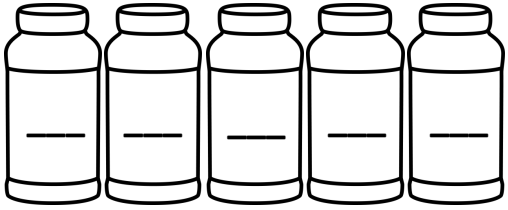

Write the numbers in order from largest to smallest.

215, 154, 337, 803, 446

ADD.

$$\begin{array}{r} 28 \\ +\ 38 \\ \hline \end{array}$$

Created by Teaching Second Grade

Name:_____

SUMMER Daily Math # 17

How much money?

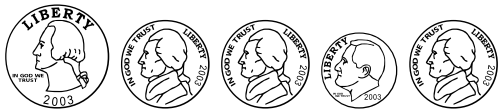

_____¢

SOLVE.

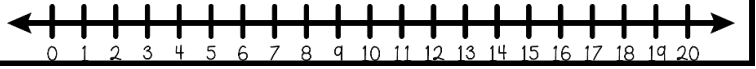

1. 13 - 6 =
2. 11 - 3 =
3. 14 - 9 =
4. 16 - 8 =

<, >, or =

9 + 6 ◯ 7 + 5

6 + 7 ◯ 4 + 7

10 LESS, 10 MORE

	435	
	588	

FACT FAMILIES: Write 4 problems for the fact family below.

_____ + _____ = _____

6, 7, 13

_____ + _____ = _____

What's Missing?

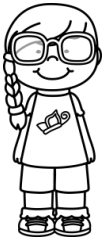

John had 26 cents. He spent 9 cents. How much money does he have left?

Ⓐ 16¢
Ⓑ 17¢
Ⓒ 18¢
Ⓓ 19¢

Draw base ten blocks to show:

224

Write the numbers in order from largest to smallest.

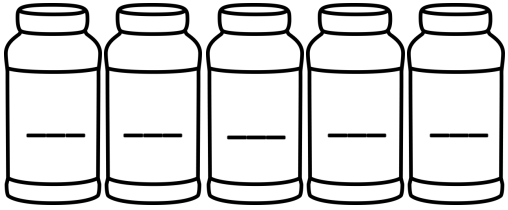

487, 521, 228, 804, 485

ADD.

63
+ 27

Created by Teaching Second Grade

Name:_____

SUMMER Daily Math # 18

How much money?

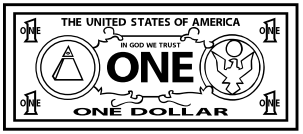

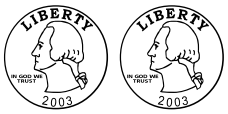

$_____

MISSING ADDENDS

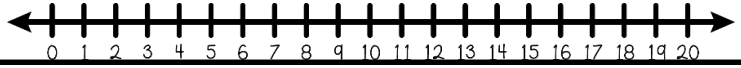

1. 6+ ___ = 16
2. 7+ ___ = 13
3. 5+ ___ = 12
4. 9 + ___ = 17

Expanded Form

423

___ +___ + ___ = ___

What's the Value?

1. 361
2. 802
3. 213

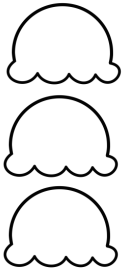

Divide the circle in half.

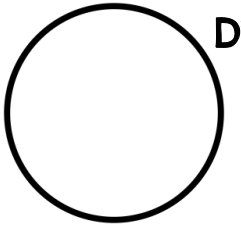

MEASUREMENT:

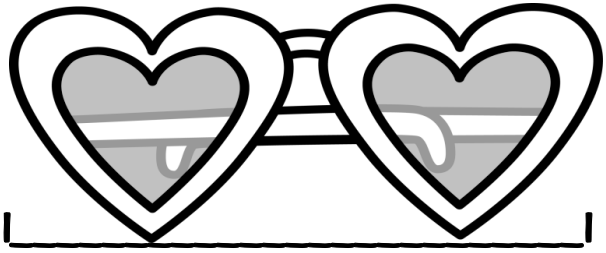

How wide is the pie?

nearest inch_____ nearest cm_____

ADD.

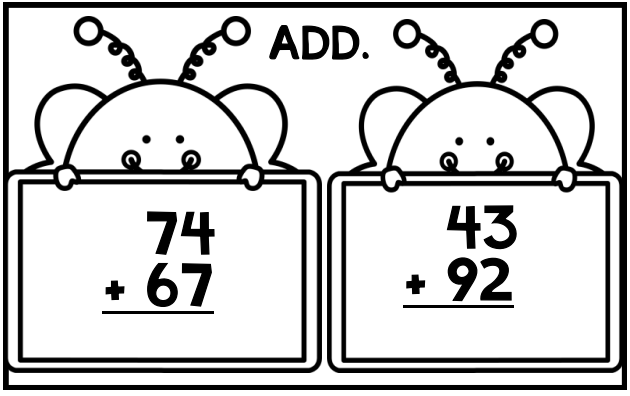

Word Problem

19 people came to my house for a picnic. 13 more people arrived later. How many people came to my house?

SUBTRACT.

1. 374 - 100 =
2. 462 - 100 =
3. 793 - 100 =
4. 949 - 100 =

Created by Teaching Second Grade

Name:_____

SUMMER Daily Math # 19

Solve.

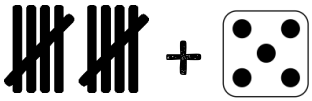

+ 2 = _____

SOLVE EACH PROBLEM.

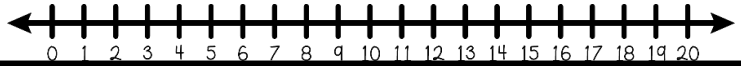

1. 12 - ___ = 8
2. 13 - ___ = 9
3. 11 - ___ = 4
4. 14 - ___ = 6

Expanded Form

684

___ +___ + ___ = ___

What's the Value?

1. 174
2. 519
3. 459

Fill in the missing numbers.

	88	

NUMBER BONDS:

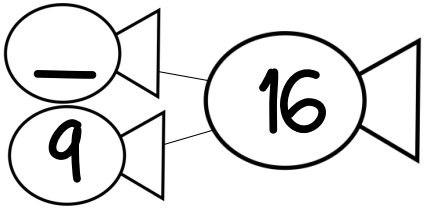

Write 4 problems for the fact family.

____ + ____ = ____ ____ - ____ = ____

____ + ____ = ____ ____ - ____ = ____

COMPARE. <, >, or =

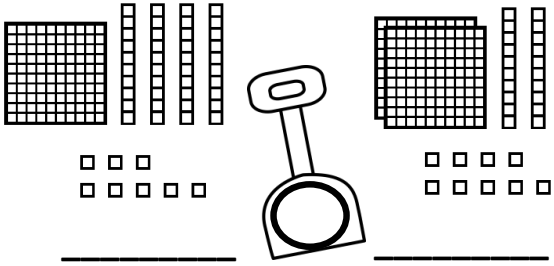

_____ _____

Which equation does not equal 13?

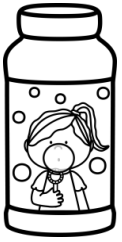

Ⓐ 7 + 6
Ⓑ 9 + 4
Ⓒ 8 + 4
Ⓓ 8 + 5

Add.

35 24 + 40	62 23 + 35

Created by Teaching Second Grade

Name:_____

SUMMER Daily Math #20

How Much Money?

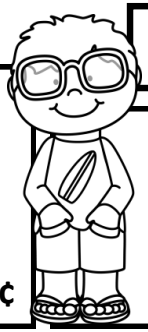

I have 3 quarters, 1 dime, 2 nickels, and 4 pennies. How much money do I have?

_____¢

ODD or EVEN?

Circle or highlight the even numbers.

75 69 48 32 59

STANDARD Form

700 + 40 + 7 =

_____

ESTIMATION

Color in the closest 10.

57 50 60

82 80 90

PLACE VALUE

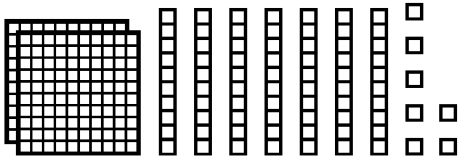

Number: _____

Expanded Form:

____ + ____ + ____ = ____

FILL IN THE CHART.

+ 10

419	
327	
	646
229	

Draw the lines of Symmetry.

Color the problems that = 16

5+5+6

3+4+6

4+5+7

7+8+3

7+7+2

Add.

46
23
+ 42

62
45
+ 27

Created by Teaching Second Grade

Name:_____

SUMMER Daily Math #21

Solve.

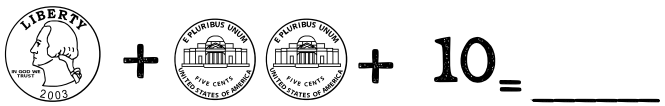

+ + 10 = _____

WORD PROBLEM

The boys caught 7 fish in the morning, 8 fish in the afternoon, and 5 fish in the evening. How many fish did they catch in all?

STANDARD Form

700 + 40 + 6 =

_____

Color the 2 scoops in each row that equal 15.

9 8 6

_____

7 9 8

FLOWER SALE

Each ✿ = 5

MONDAY	✿✿✿✿✿✿
WEDNESDAY	✿✿✿
FRIDAY	✿✿✿✿✿
SATURDAY	✿✿✿✿✿✿✿

1. How many flowers were sold on Mon. and Wed.?_____
2. How many more flowers were sold on Fri. than Sat.?

_____

SUBTRACT.

83 - 36	43 - 35

Draw the Hands.

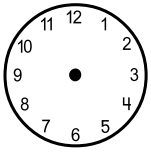

11:20

Fill in the missing numbers.

		76		

Which 2 shapes have 4 sides and 4 corners?

Ⓐ oval, square
Ⓑ rectangle, oval
Ⓒ square, rhombus
Ⓓ triangle, square

Created by Teaching Second Grade

Name:_____

SUMMER Daily Math #22

How much money?

I have 3 quarters, 2 dimes, and 3 nickels.

$_____

Skip Counting

1. 335, 345, 355, ____, ____, ____
2. 418, 428, 438, ____, ____, ____
3. 725, 715, 705, ____, ____, ____

Time

The ice cream truck comes by every day around 7:00.

A.M. or P.M.?

7:00 A.M.

7:00 P.M.

Fill in the Frames.

Rule

+ 100

425

625

Add.

48
+ 47

56
+ 29

Which Is True?

Find the number sentence that is true.

Ⓐ 9 + 7 < 15

Ⓑ 20 > 11 + 12

Ⓒ 8 + 8 = 16

Ⓓ 17 < 6 + 10

My mom made 37 red Jello pops and 45 blue Jello pops. How many Jello pops did she make in all? (Show your work.)

Teaching Second Grade

Name:_____

SUMMER Daily Math #23

Expanded Form

Write the expanded form for the number:

618

_____ + _____ + _____ = _____

Number Sense

I am less than 24 and more than 14. I have an 9 in the ones place. What number am I?

Greater than, Less than, Equal to

6 + 10 ◯ 17 - 3

14 - 8 ◯ 15 - 7

19 + 3 ◯ 25 - 2

Odd or Even?

Color Code: ODD = pink EVEN = purple

145 237 520

126 853 644

Fractions

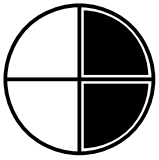

Write the fraction.

How much money?

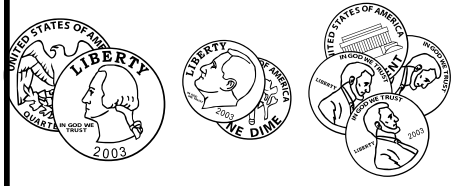

_____ _____ _____

_____¢

Story Problem

Bob had 52 fudge bars. He bought 29 more. How many fudge bars did he buy?

Ⓐ 81
Ⓑ 71
Ⓒ 83
Ⓓ 72

Temperature

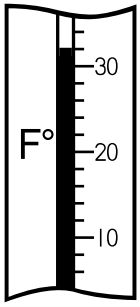

What is the temperature?

_____°F

Teaching Second Grade

Name:_____

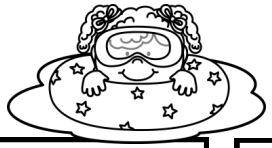

SUMMER Daily Math #24

How much money?

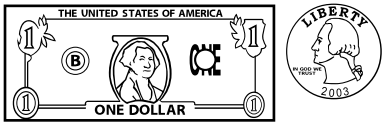

$_____

Color the 3 hats that equal 20.

8 4 8 6

In and Out Boxes

Fill in the boxes.

RULE: + 6

25	
48	
	20
72	

3 Digit Numbers

Write the smallest and the largest number you can make.

3, 6, 9

smallest _____ largest_____

5, 2, 8

smallest _____ largest_____

What time is it?

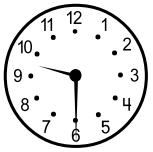

:

Add.

38
23
+ 47

54
18
+ 39

Divide the circle into 4 equal parts.

Magic Square

The sum in each row, column, and diagonal must be 15.

	7	
9		1
4		8

Teaching Second Grade

Name:_____

SUMMER Daily Math #25

Solve.

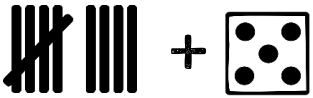

+ 6 = _____

Which bucket would cost the most? Color it.

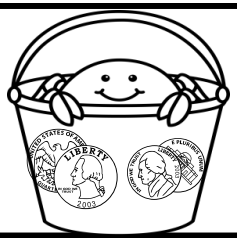

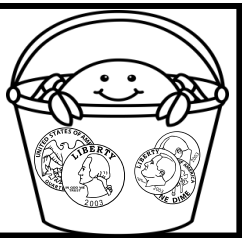

Place Value

I have a...

7 in the ones place

2 in the hundreds place

1 in the tens place.

What number am I?

_____

How Much Does It Cost?

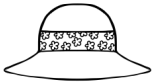

72¢

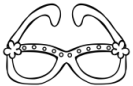

49¢

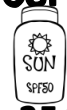

35¢

Hat and Glasses	Hat and Lotion

Color the clock to show the correct time.

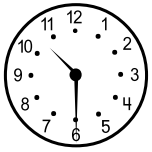

10:30

10:45

Fill in the missing numbers.

	257	

Which equation is not true?

Ⓐ 2 + 6 = 6 + 2

Ⓑ 9 + 2 = 8 + 4

Ⓒ 7 + 5 = 6 + 6

Ⓓ 5 + 5 = 6 + 4

Subtract.

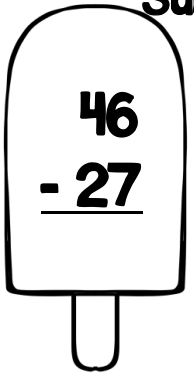

46
- 27

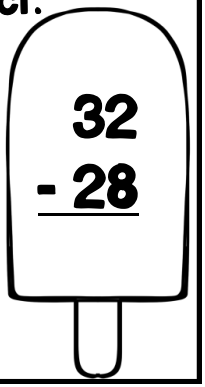

32
- 28

Teaching Second Grade

Name:_____

SUMMER Daily Math #26

How much money?

I have 1 dollar, 3 quarters, and 1 dime.
How much money do I have?

$_____

Comparing Numbers

Fill in the missing number.

13 - ☀ = 4 + 4

15 - ☀ = 8 + 2

Estimation

Color the closest ten.

157 150 160

643 640 650

Balance the Equation.

Write the numbers to make 2 equations that are equal.

8 9 6 7

___+___=___ ___+___=___

What time is it?

:

:

How much time has passed?

_____.

Word Problem

I found 27 seashells this morning and 36 seashells this evening. How many seashells did I find in all?

Symmetry

Draw the lines of symmetry.

Color the problems that = 8.

12 - 4

12 - 6

17 - 8

10 - 2

11 - 2

16 - 8

Teaching Second Grade

Name:_____

SUMMER Daily Math #27

Place Value ~

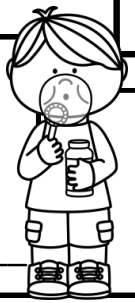

What's the value of the underlined digit?

457 _____ 842 _____ 196 _____

Draw the hands.

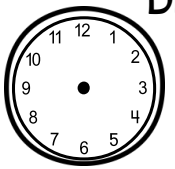

11:40

Write 4 ways to equal 50.

You can use numbers, coins, tally marks, etc.

COOKIE SALE

Monday	
Wednesday	
Friday	
Saturday	

Each = 4

1. How many cookies were sold on Mon. and Wed.?_____
2. How many more cookies were sold on Fri. than Sat.?
_____

Write the fewest number of coins to make 63¢.

63¢ = _____quarters

_____dimes

_____nickels

_____pennies

Fill in the missing numbers.

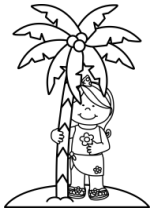

826

Which 2 shapes have a total of 7 sides and 7 corners?

Ⓐ circle, square
Ⓑ rectangle, oval
Ⓒ square, rectangle
Ⓓ triangle, square

Add.

436
+ 257

523
+ 292

Teaching Second Grade

Name:_____

SUMMER Daily Math #28

Standard Form

Write the standard form for each number word below.

1. five hundred twenty-three _____
2. seven hundred eleven _____

Measurement

What is the best measurement for the height of a swing set?

10 ft. 10 cm. 3 in.

Time

We went on vacation for 3 weeks. How many days were we gone?

14 7 21

Fill in the missing numbers.

Rule
- 10

3 10 ___ 2 90 ___ ___

Add.

$$\begin{array}{r} 238 \\ +\ 467 \\ \hline \end{array} \qquad \begin{array}{r} 313 \\ +\ 257 \\ \hline \end{array}$$

Which Is Not True?

Find the number sentence that is <u>not true</u>.

Ⓐ 7 + 9 = 16
Ⓑ 33 > 13 + 12
Ⓒ 8 + 7 = 14
Ⓓ 18 < 10 + 10

My 2 brothers and I blew up 7 balloons each. How many balloons did we have altogether?
(Show your work.)

Teaching Second Grade

Name:_____

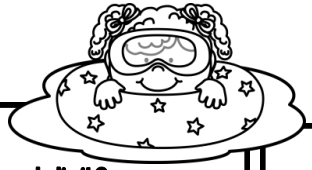

SUMMER Daily Math #29

Place Value

What's the Value of the underlined digit?

962

600 | 60 | 6

461

400 | 40 | 4

Number Sense

I am an odd number. When you add both of my numbers together it equals 9. I am greater than 20 and less than 30.

Greater than, Less than, Equal to

7 + 10 ☐ 20 - 3

18 - 8 ☐ 16 + 1

15 + 3 ☐ 17 - 2

Arrays

Draw snowball arrays for each set.

4 rows of 3

3 rows of 6

Fractions

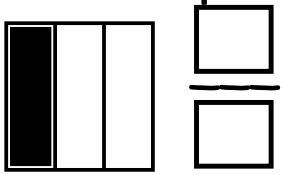

Write the fraction for the shaded part.

Money

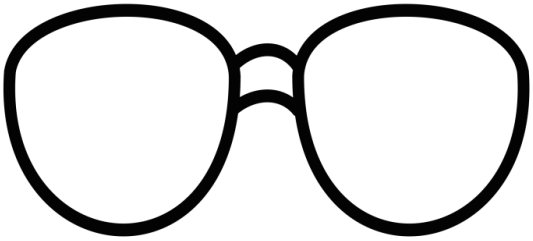

Show 2 different ways to make 83¢

Story Problem

The worker at the roller rink had to put away 11 pairs of skates. How many skates were there in all?

Ⓐ 14

Ⓑ 24

Ⓒ 22

Ⓓ 20

Temperature

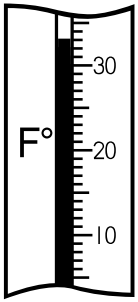

What is the temperature?

_____°F

Teaching Second Grade

Name:_____

SUMMER Daily Math #30

Color it in.

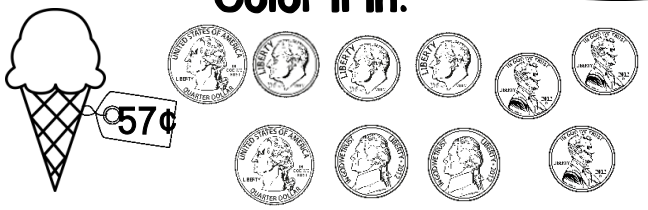

Color the 2 hats with a difference of 9.

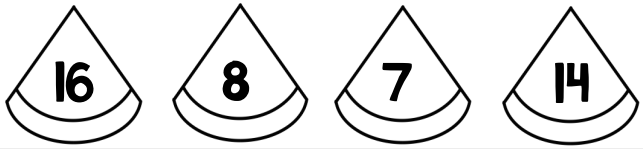

In and Out Boxes

Fill in the boxes.

RULE - 10	
18	
49	
	69
56	

Graphing

Each Picture = 5.

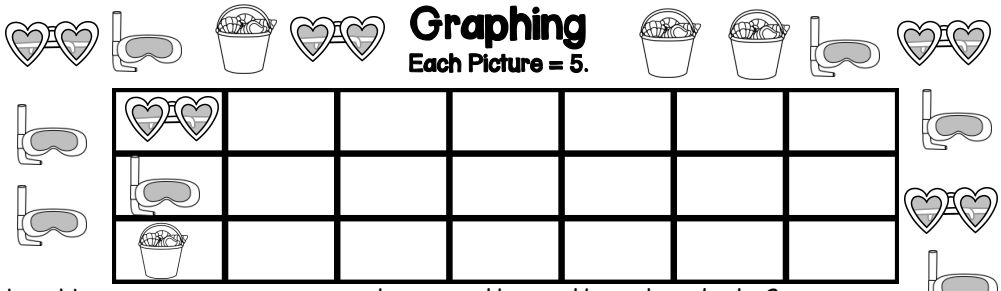

1. How many more goggles are there than buckets?_____
2. How many sunglasses and goggles are there altogether?_____

Add.

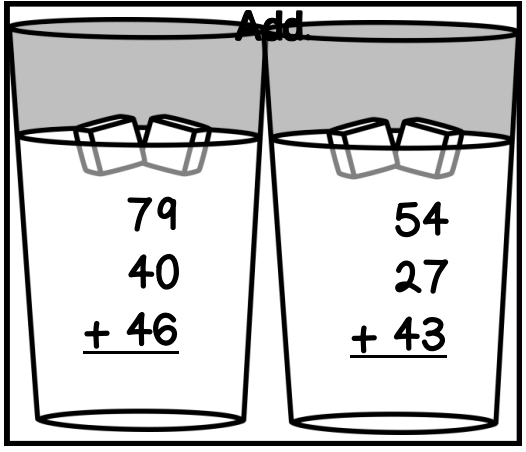

Divide the circle into 4 equal parts. Color in 3 parts. Write the fraction of the colored part.

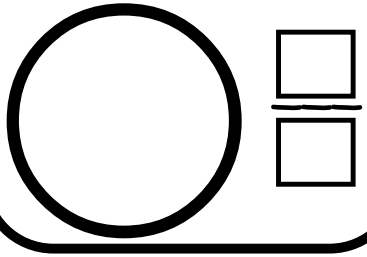

10 more, 10 less, 1 more, 1 less

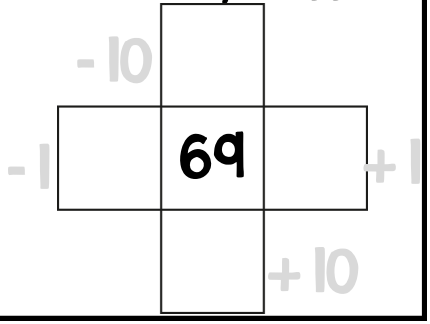

Name:_____

SUMMER Daily Math #31

Related Facts

Write the related fact for each problem.

16 – 9 = 7

___ - ___ = ___

14 – 6 = 8

___ - ___ = ___

Color the clock to show the correct time.

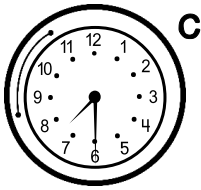

7:30

8:30

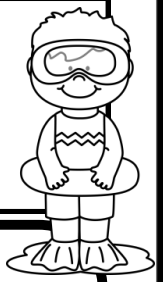

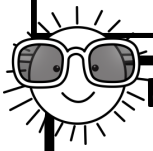

Place Value

I have a...

4 in the ones place

9 in the hundreds place

6 in the tens place.

What number am I?

_____

What's the value of the 9?

_____

Doubles plus 1

Rewrite each problem below using the doubles + 1 strategy.

7 + 8 = 15	5 + 6 = 11
7 + 7 + 1 = 15	___+___+___=___
7 + 6 = 13	4 + 3 = 7
___+___+___=___	___+___+___=___

Symmetry

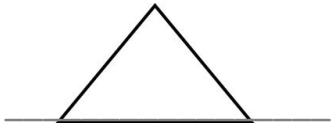

Draw the other half of the shape.

Fill in the missing numbers.

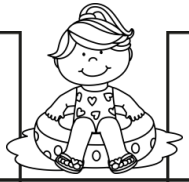

	462	

Which equation is not true?

Ⓐ 5 + 5 = 8 + 2

Ⓑ 4 + 7 = 6 + 5

Ⓒ 10 + 6 = 9 + 7

Ⓓ 7 + 5 = 8 + 6

Subtract

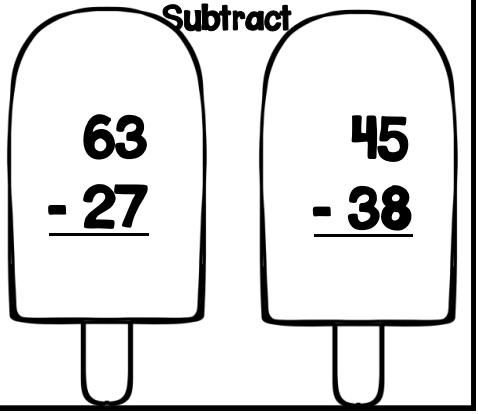

Teaching Second Grade

Name:_____

SUMMER Daily Math #32

Arrays ~ How many stars in all?

* * * * * *
* * * * * *
* * * * * *

_____ stars

Number Model

____ x ____ = ____

Expanded Form

Write the expanded form for each number below.

645 _____ + _____ + _____ = _____

736 _____ + _____ + _____ = _____

Number Bond

Fill in the missing number, then write the 2 problems.

12

24

____

___ + ___ = ___

___ - ___ = ___

Fractions

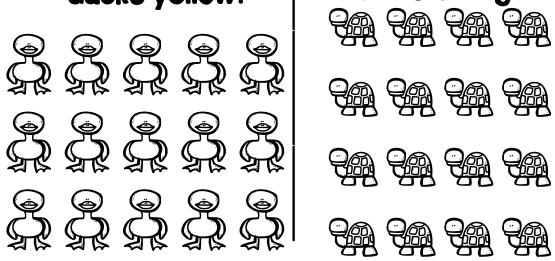

Color $\frac{1}{3}$ of the ducks yellow.

Color $\frac{1}{2}$ of the turtles orange.

Write the fewest number of coins to make 92¢.

92¢ = _____quarters

_____dimes

_____nickels

_____pennies

Fill in the missing numbers.

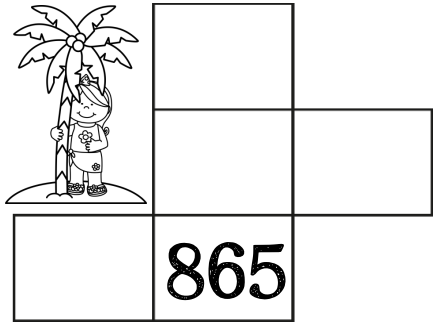

Place Value

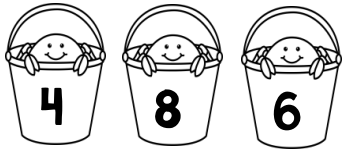

Use all 3 numbers.

Smallest number you can make:_____

Largest number you can make:_____

Add.

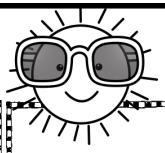

327 + 243	673 + 409

Name:_____

SUMMER Daily Math #33

Expanded Form

Write the expanded form for each number below.

783 1. _____ + _____ + _____ = _____

614 2. _____ + _____ + _____ = _____

Find the Median.

Place numbers in order from smallest to largest.

Circle the middle number.

318, 464,6, 874, 812

___, ___, ___, ___, ___

229, 261, 330, 150, 174

___, ___, ___, ___, ___

Perimeter

3 cm

3 cm

3 cm

3 cm

What is the perimeter?

_____

Which Is True?

Color the side of the square in which the equation is true.

6+6 =12	8+6 =13	7+6 =15	4+5 =9	3+7 =10	9+3 =14	7+7 =13	8+8 =16

Add.

178
+ 417

615
+ 258

Expanded Form

Which is the standard form for 400 + 70 + 2?

Ⓐ 472
Ⓑ 562
Ⓒ 625
Ⓓ 526

My class ate a total of 53 cookies. 26 of them were chocolate chip. How many were sugar cookies?
(Show your work.)

Teaching Second Grade

Name:_____

SUMMER Daily Math #34

Place Value

What's the Value of the underlined digit?

953

500 | 50 | 5

312

300 | 30 | 3

Number Sense

I am an even number. Just count by "2s" (12 times). Then add 10.

2 Digit Addition

Rewrite the addition problem. Then add.

53 + 79

Arrays

Draw an array for each set.

2 rows of 5

___ x ___ = ___

___ x ___ = ___

3 rows of 4

___ x ___ = ___

___ x ___ = ___

Fractions

Color in to show the fraction.

$\frac{2}{5}$

Money

Show 2 different ways to make $1.35.

Story Problem

Lily and her sister made a total of 12 cookies. They ate $\frac{1}{3}$ of the cookies. How many cookies did they eat?

Ⓐ 4

Ⓑ 5

Ⓒ 3

Ⓓ 2

Capacity

Color in more or less than a gallon?

more

less

Name:_____

SUMMER Daily Math #35

Color it in.

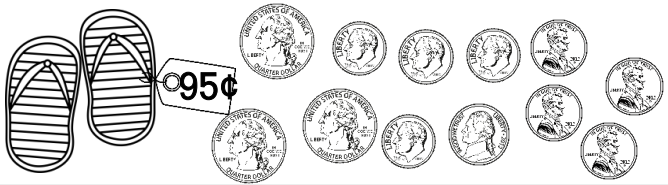

Color the 3 hats that make a fact family.

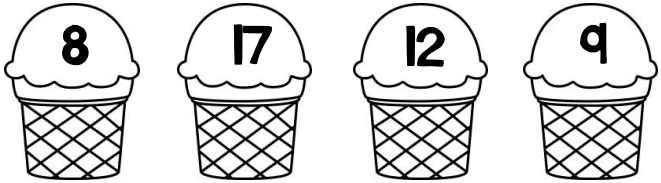

Part, Part, Total

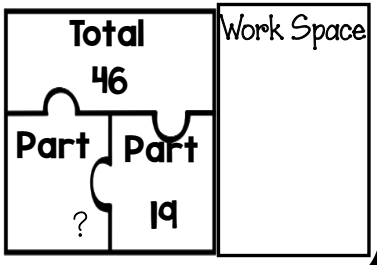

Fill in the box.

FORMS OF NUMBERS

Complete the table by filling in the missing forms.

Word Form	Standard Form	Expanded Form
	501	
seven hundred fifty-two		
		900 + 70 + 2

Add

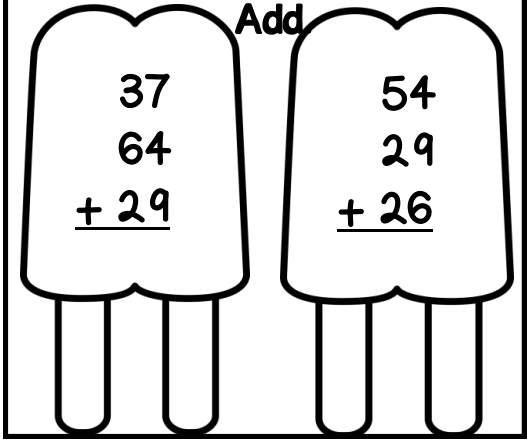

Geometry

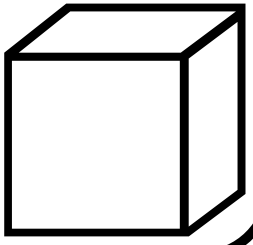

How many faces does this shape have?

Ⓐ 5
Ⓑ 4
Ⓒ 3
Ⓓ 6

10 more, 10 less, 1 more, 1 less

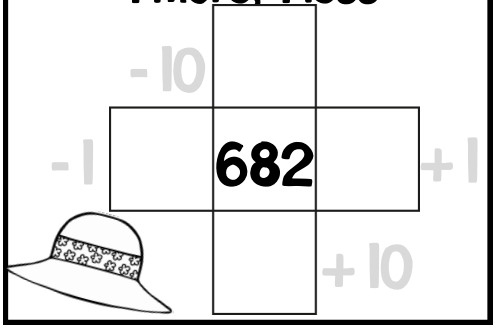

Name:_____

SUMMER Daily Math #36

Shapes

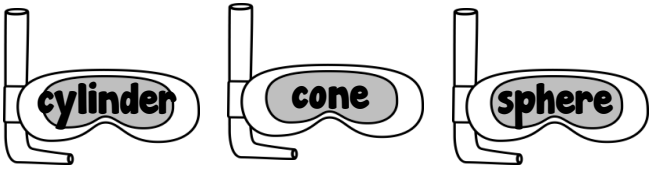

What shape can roll and has no flat sides?

Missing Addends

25 + _____ = 75

_____ + 35 = 100

Measurement

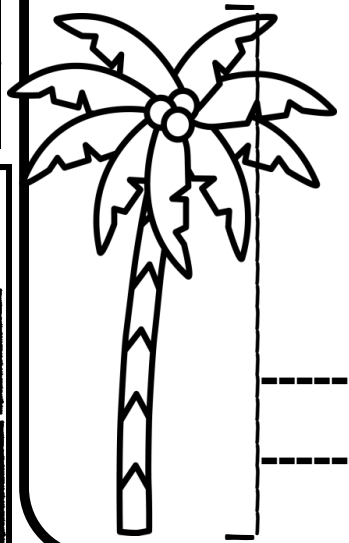

Measure in to the nearest in and cm.

_____in.

_____cm

Place Value

I have a...

5 in the ones place

3 in the hundreds place

0 in the tens place.

What number am I?

_____

What's the value of the 1?

_____

Doubles plus 2

Rewrite each problem below using the doubles +2 strategy.

8 + 10 = 18	7 + 9 = 16
8 + 8 + 2 = 18	__+__+__=__
8 + 6 = 14	4 + 6 = 10
__+__+__=__	__+__+__=__

Subtract

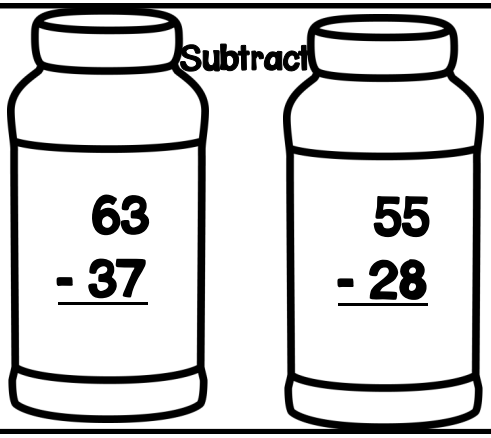

63
- 37

55
- 28

True or False?

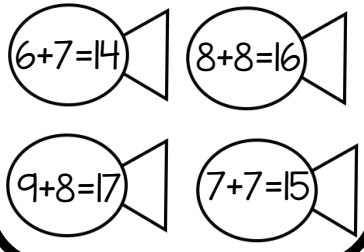

Use color code below.

TRUE: RED FALSE: BLUE

100 LESS		100 MORE
	352	
	791	
	638	
	509	

Name:_____

SUMMER Daily Math #37

Arrays ~ How many dots in all?

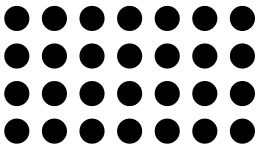

_____ dots

Number Model

____ x ____ = ____

Comparing Numbers

Use <, >, =

425 ◯ 523	963 ◯ 649
708 ◯ 806	475 ◯ 594

What Time Is It?

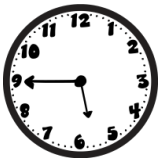

____ : ____

Estimation

Write the estimation for each number below. Then add.

46 + 37 = 83

50 + ____ =

76 + 52 = 128

____ + ____ = ____

Fractions

Color $\frac{1}{3}$ of the butterflies pink.

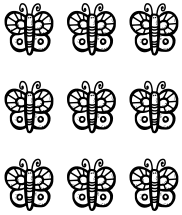

Color $\frac{1}{2}$ of the worms purple.

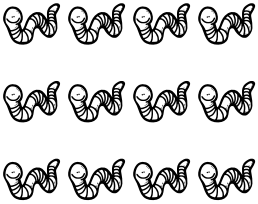

How Much Money?

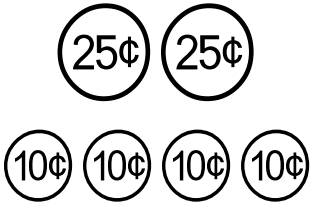

_____ ¢

10 LESS / 10 MORE

	167	
	485	
	289	
	318	

Missing Addend

27 + ☐ = 62

work space

Add.

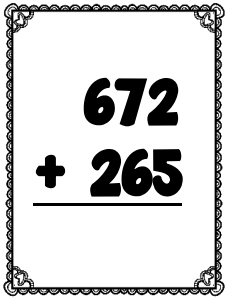

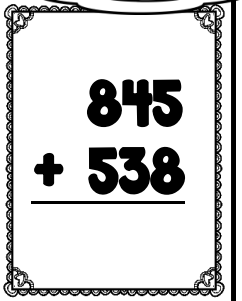

Teaching Second Grade

Name:_____

SUMMER Daily Math #38

Ordering Numbers

Write the following from greatest to least.

600 + 40 + 7 | 55 tens | 421

_____, _____, _____

Greatest Least

Find the Median

Place numbers in order from smallest to largest.

Circle the middle number.

854, 755, 921, 424, 832

___, ___, ___, ___, ___

631, 605, 486, 215, 354

___, ___, ___, ___, ___

Perimeter

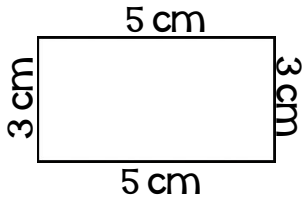

What is the perimeter?

_____

Expanded Form

Write the expanded form for each number below.

2,643 1. _____ + _____ + _____ + _____ = _____

3,623 2. _____ + _____ + _____ + _____ = _____

Add

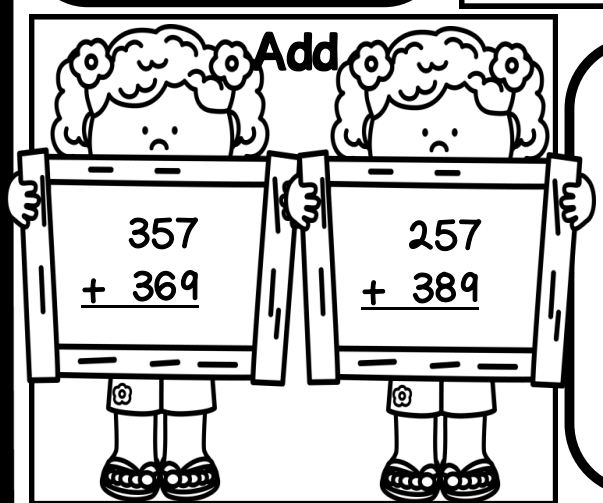

Area

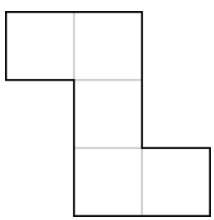

The **area** of this shape is...

Ⓐ 4
Ⓑ 5
Ⓒ 3
Ⓓ 6

2 Step Word Problem

Jamie collected 63 baseball cards. Jane collected 28 baseball cards. How many cards did they collect in all?

_____

Their goal is to collect 100. How many more do they still need?

Name:_____

SUMMER Daily Math #39

Place Value ~ What's the Value of the underlined digit?

6,8<u>4</u>3

4,000 | 400 | 40 | 4

<u>3</u>,472

3,000 | 300 | 30 | 3

Measurement

The <u>width</u> of this paper is _____ in. long.

The <u>height</u> of this paper is _____ in. long.

3 Digit Addition

Rewrite the addition problem. Then add.

641 + 329

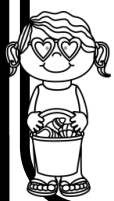

Write 4 problems in the BOX to = the number in the middle.

19

21

Capacity

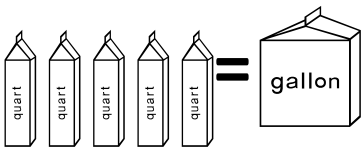

Color in how many quarts equal a gallon?

Money

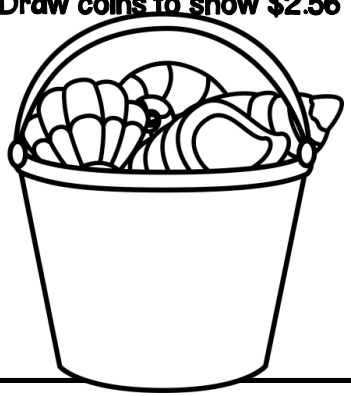

Draw coins to show $2.56

Story Problem

There were 15 dandelions in my yard. I picked $\frac{1}{5}$ of them. How many did I pick?

Ⓐ 4
Ⓑ 5
Ⓒ 3
Ⓓ 2

Fractions

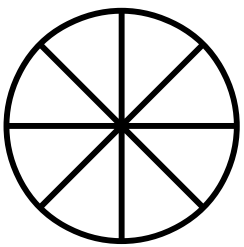

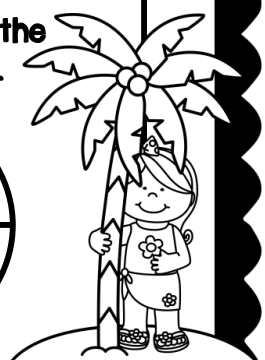

Color in $\frac{1}{4}$ of the shape below.

Name:_____

SUMMER Daily Math #40

What is the sum of the 2 items?

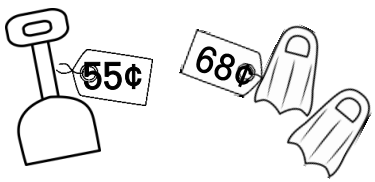

Color the side of the sunglasses with the largest amount.

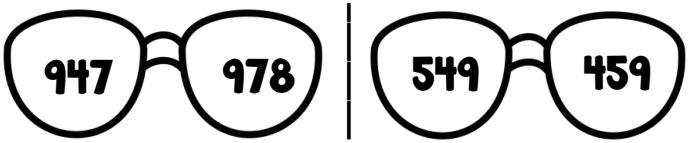

Quantity, Quantity, Difference

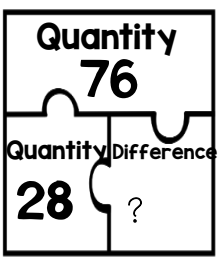

Work Space

Complete the table.

Number	10 less	10 more	100 less	100 more
146				
539				
421				

Add.

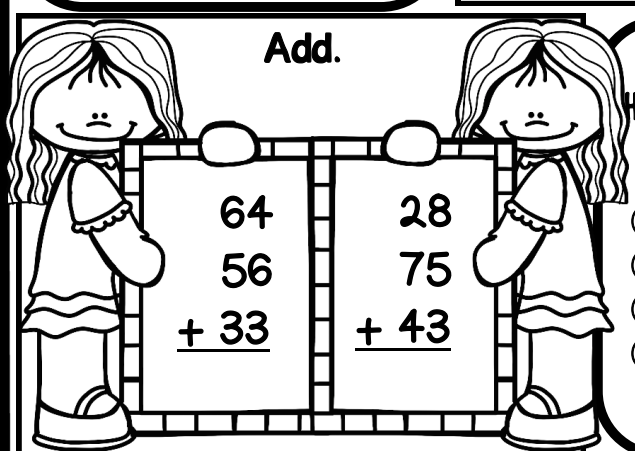

Geometry

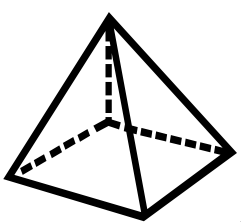

How many vertices does this shape have?

Ⓐ 5
Ⓑ 4
Ⓒ 3
Ⓓ 2

Fill in the missing numbers.

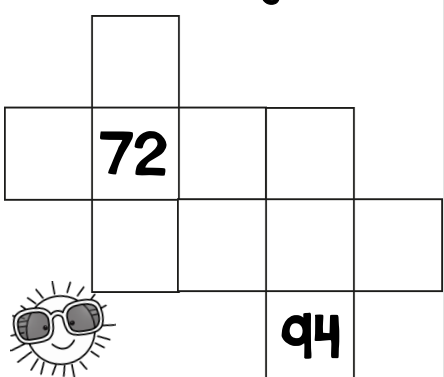

Name:_____

SUMMER Daily Math #41

3-

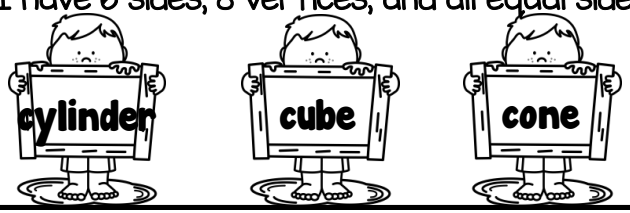

D Shapes ~ What Am I?

I have 6 sides, 8 vertices, and all equal sides.

Missing Addends

45 + _____ = 65

_____ + 100 = 160

Hundreds Chart

1	2	3	4	5	6	7	8	9	10
11	12	13	14	15	16	17	18	19	20
21	22	23	24	25	26	27	28	29	30
31	32	33	34	35	36	37	38	39	40
41	42	43	44	45	46	47	48	49	50
51	52	53	54	55	56	57	58	59	60
61	62	63	64	65	66	67	68	69	70
71	72	73	74	75	76	77	78	79	80
81	82	83	84	85	86	87	88	89	90
91	92	93	94	95	96	97	98	99	100

How Many Jumps?

1. Jump from 55 to 45. _____
2. Jump from 47 to 88. _____
3. Jump from 13 to 64._____

Check Your Answer

52
+ 78

Arrays

Draw an array to represent the word problem.

I see 4 rows of 5 baseballs.
How many baseballs do I see?
Draw an array.

Subtract.

289
- 227

475
- 168

True or False?

Use color code below.

TRUE: orange **FALSE: green**

9+10=21

21-8=13

17-8=9

25-10=16

Find the <u>difference</u> between the temperatures.

45° 26°

Name:_____

SUMMER Daily Math #42

Measurement

Measure the 2 lines to the nearest inch. What is the sum?

_____ ☐

_____ ☐

What is the sum?_____

Comparing Numbers

Use <, >, =

335 ◯ 533	963 ◯ 739
618 ◯ 816	495 ◯ 594

Half past 6

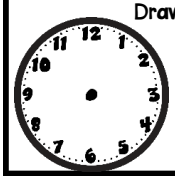

Draw the hands.

☐ : ☐

Estimation

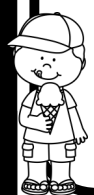

Complete the problem, then write the estimation.

88	
+ 52	+ _____

3-D Shapes ~ Fill in the Chart.

Shape	Sides	Vertices	Edges
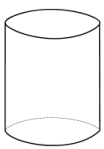			

How Much Money?

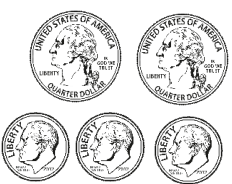

_____ ¢

100 LESS, 100 MORE

	259	
	845	
	514	
	925	

Missing Addend

46 + ☐ = 78

work space

Add.

424
+ 876

378
+ 543

Name:_____

SUMMER Daily Math #43

Place Value ~ Make the smallest and largest number from the digits.

DIGITS	LEAST NUMBER	GREATEST NUMBER
5,3,8		
2,7,1		
8,3,6		

Time

How many seconds are in a minute?

How many seconds are in 4 minutes?

3 Digit Subtraction

Rewrite the subtraction problem.
Then subtract.

752 - 430

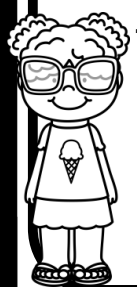

Answer the questions below about the array.

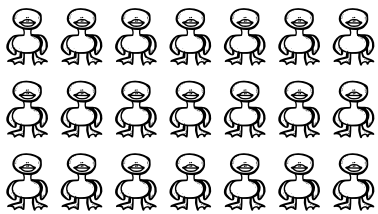

How many rows? _____

How many columns? _____

Write a repeated addition sentence.

_____

Capacity

How many = a Half-Gallon?

_____ cups
_____ pints
_____ quarts

Money

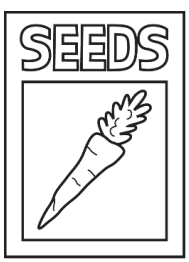

Use the fewest number of coins possible.

86¢

Word Problem

There were 7 flowers. Each flower had 4 petals. How many petals were there in all? Draw a picture to represent the problem.

Ⓐ 25
Ⓑ 26
Ⓒ 27
Ⓓ 28

Fractions

Write the fraction that is not shaded.

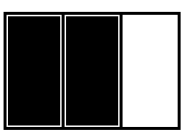

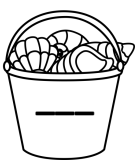

___

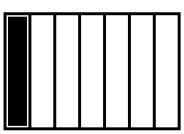

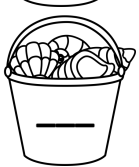

___