Graphs

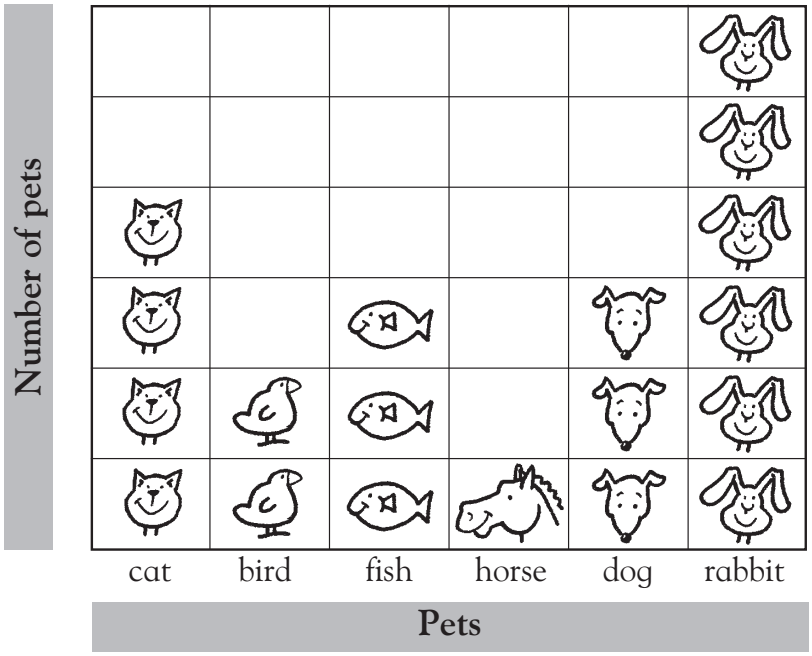

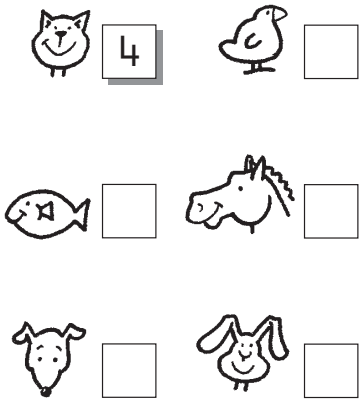

How many pets?

Draw the pet that matches the number.

6 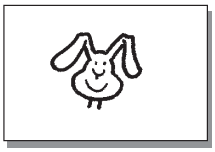 2 ☐ 1 ☐

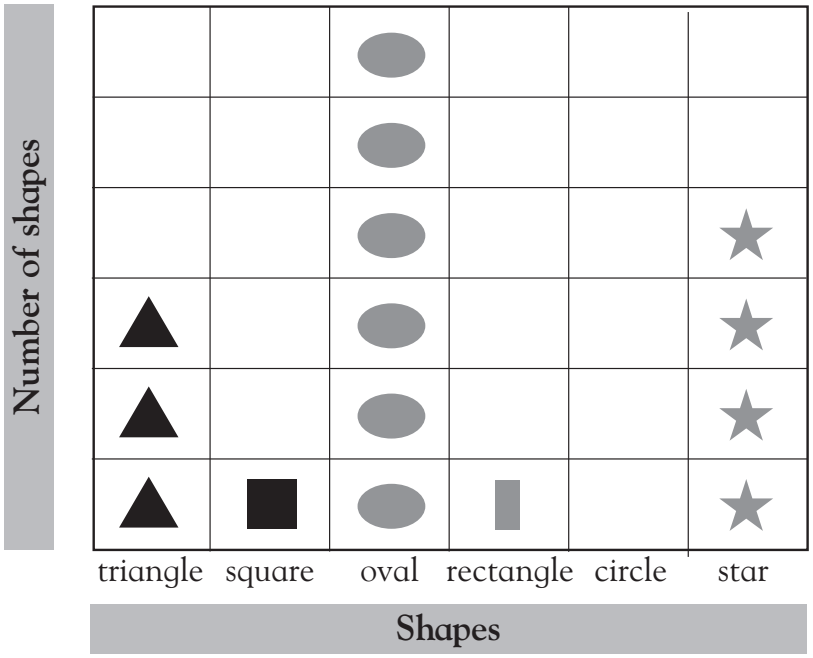

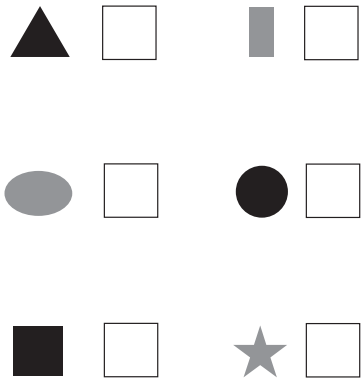

How many shapes?

Which shape matches each number?

4 ☐ 0 ☐ 3 ☐

© Dorling Kindersley Limited [2010]

Graphs

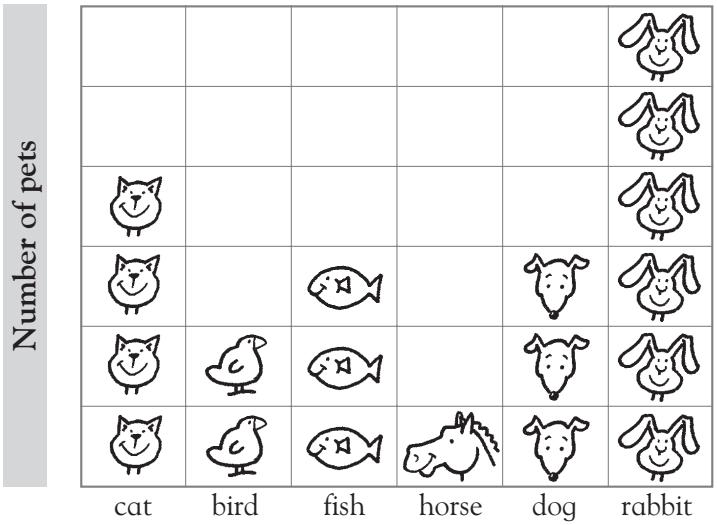

How many pets?

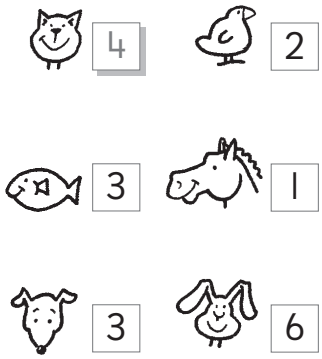

Draw the pet that matches the number.

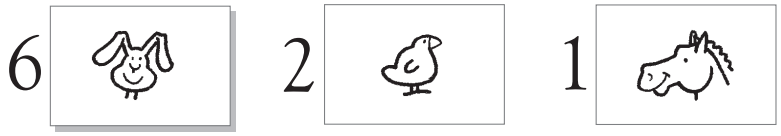

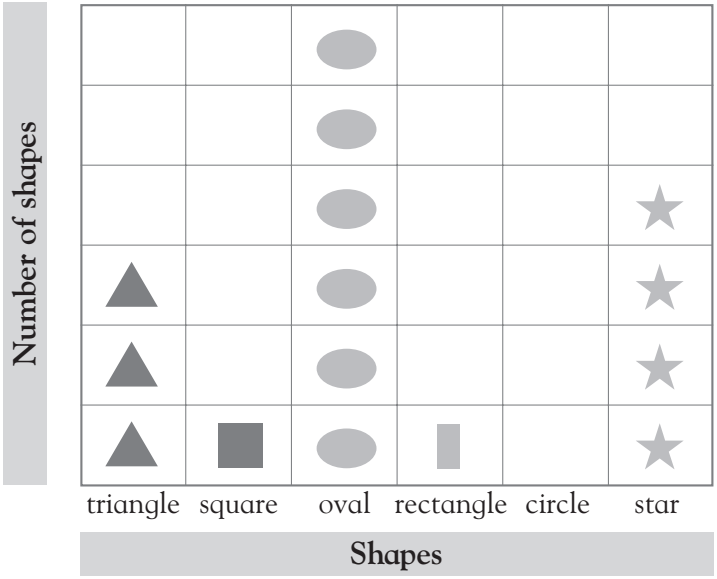

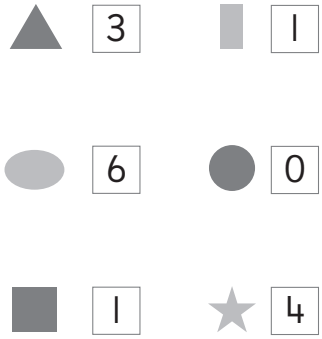

How many shapes?

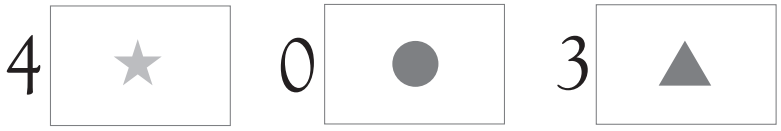

Which shape matches each number?

Talk with children about the graphs and what they show. Discuss the numbers and labels on the graphs and what they mean. Explain that graphs show information that can be used to solve problems.

© Dorling Kindersley Limited [2010]