Activity 1

1 Circle the set that equals this one. ● ●

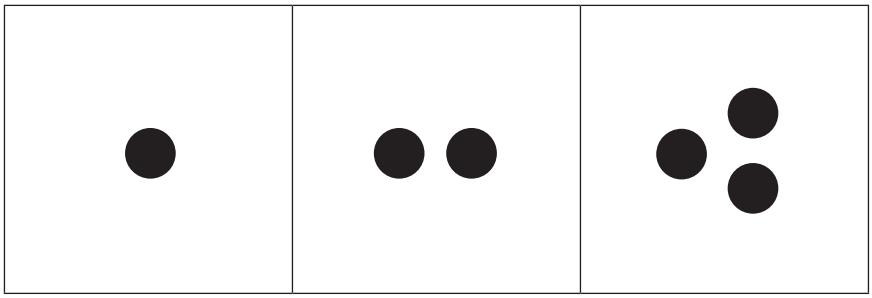

2 Count the dollars. How many are there?

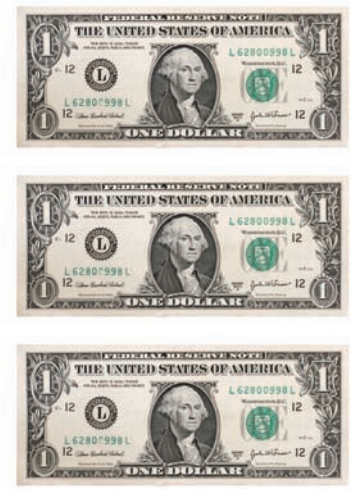

2	4	3

3

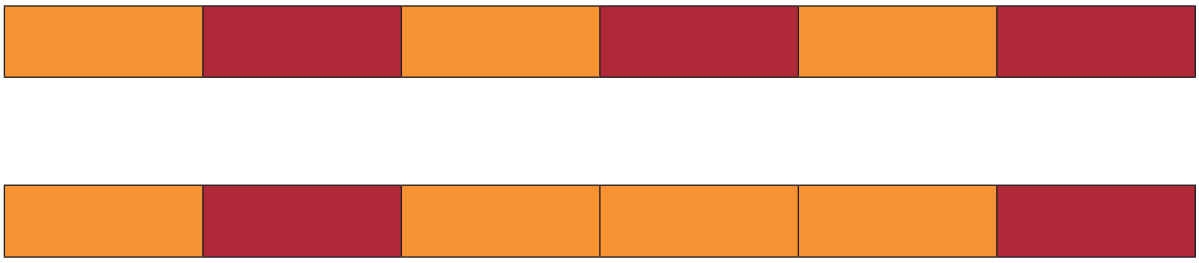

Circle the ABAB pattern.

4

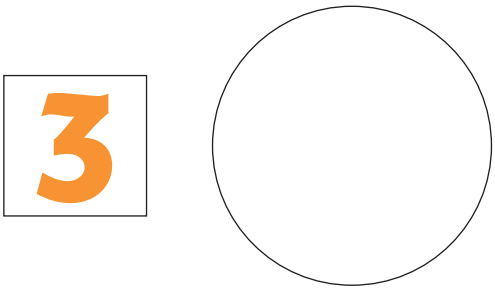

Put dots in the circle for the number given.

5

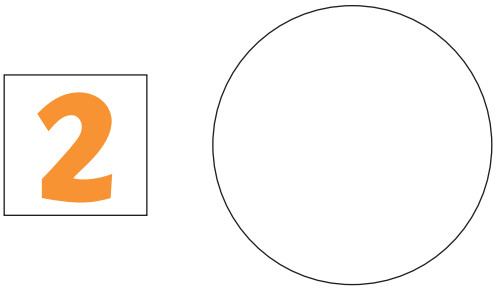

Put dots in the circle for the number given.

Activity 2

1 Count the cars. How many are there?

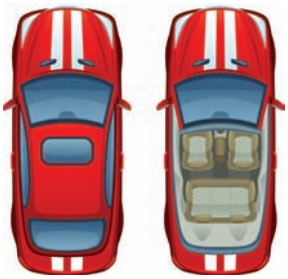

2	4	3

2 Circle the ABAB pattern.

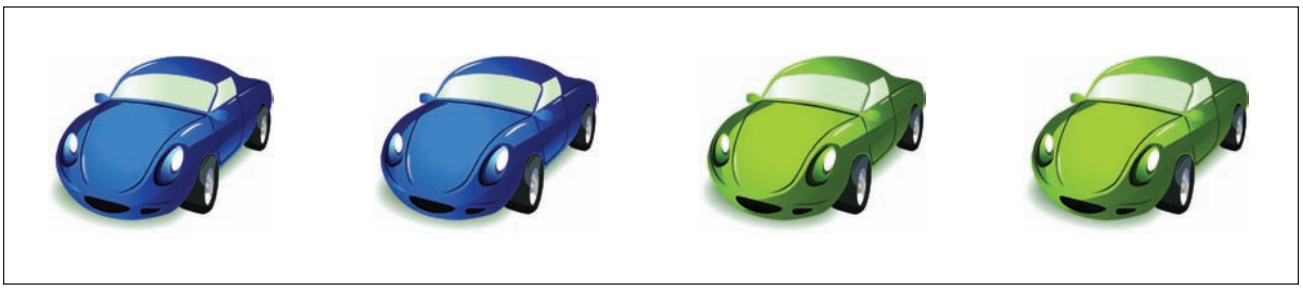

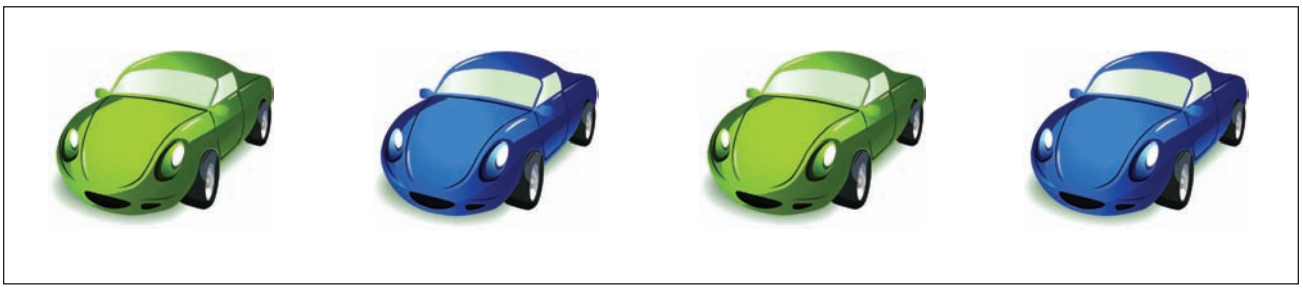

Activity 2

3 Which set equals this one?

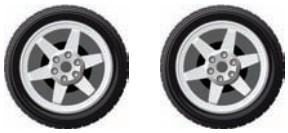

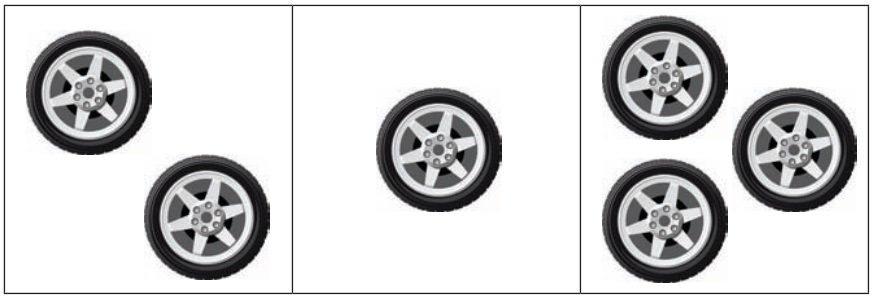

4 Circle September 4.

September

Sunday	Monday	Tuesday	Wednesday	Thursday	Friday	Saturday
					1	2
3	4	5	6	7	8	9
10	11	12	13	14	15	16
17	18	19	20	21	22	23
24	25	26	27	28	29	30

5 Mark (X) 2 days later.

Activity 3

1

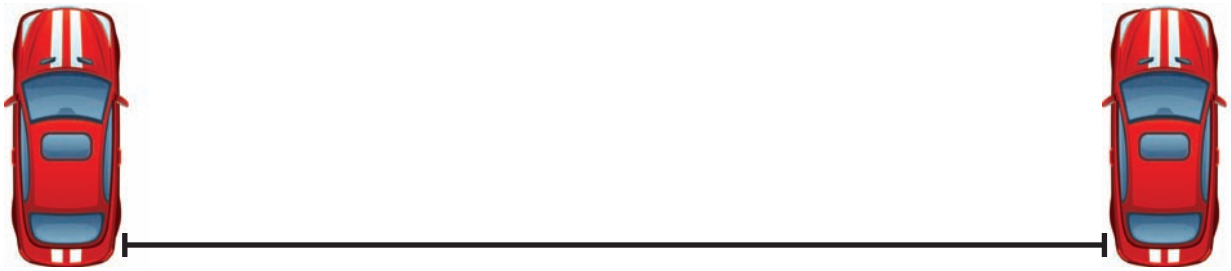

How many paperclips apart are these 2 race cars? _____ paperclips

2

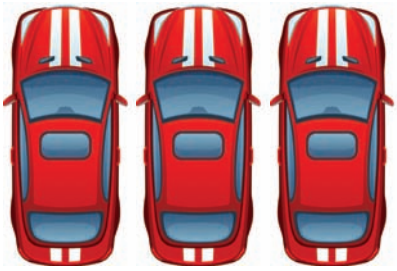

How many cars do you count?

3	5	4

3 Which symbol means equals?

+ = >

Activity 3

4 Make a set of 1 in this circle.

5

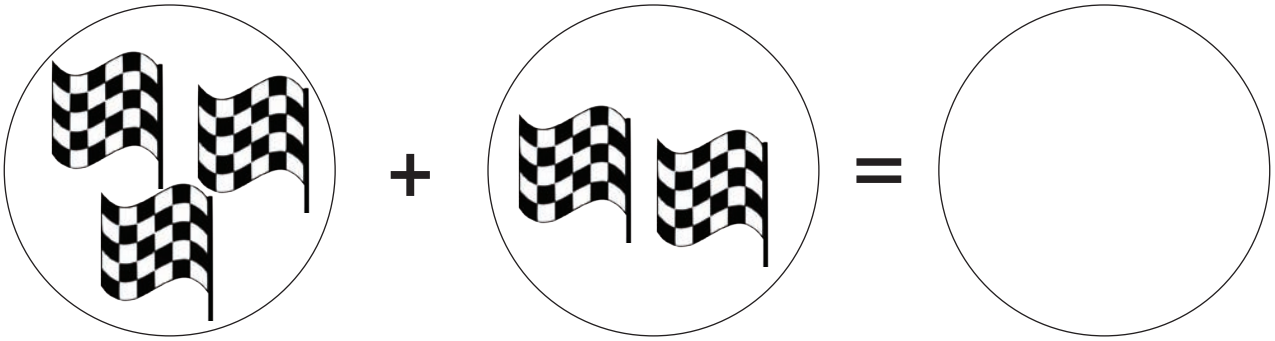

How many flags are there altogether?