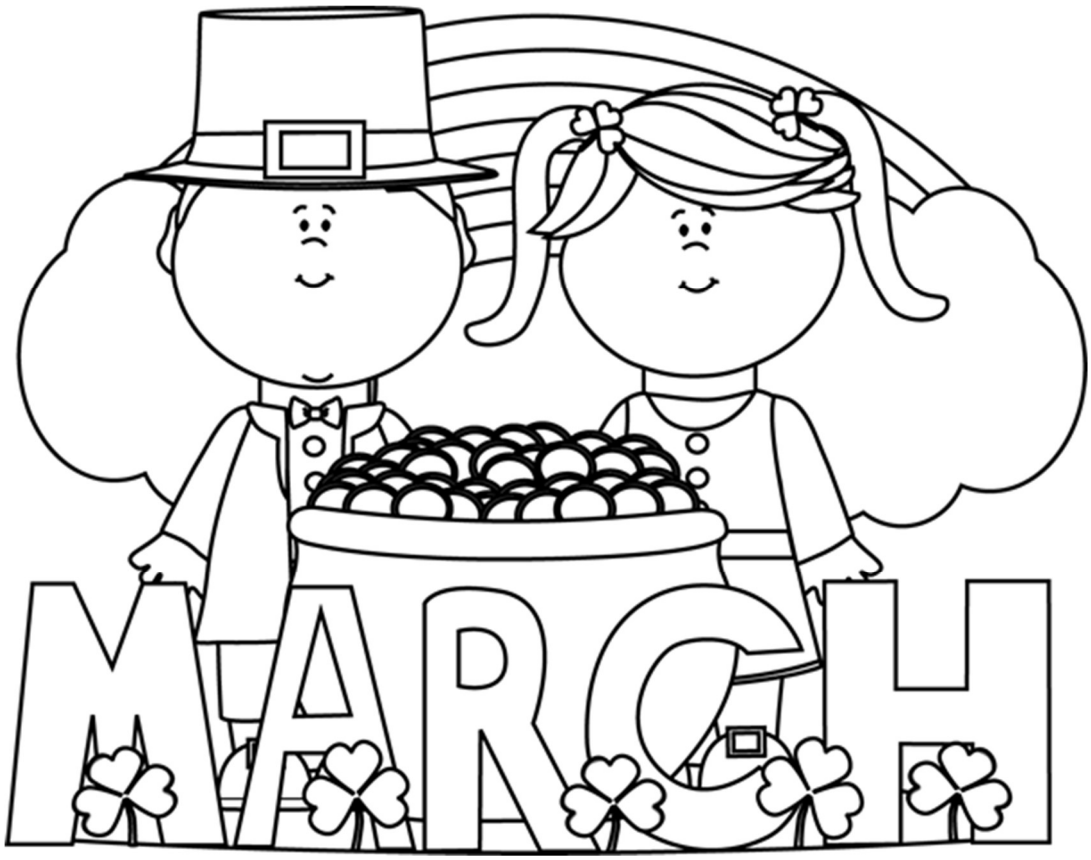

March

Math Journal

By:_____

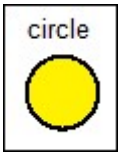

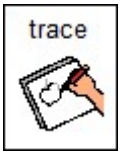

Circle the numeral **8.**

8	5	7	8
8	8	6	7

Trace the numeral **8**.

8 8 8

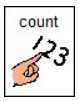

Count **8** shamrocks.

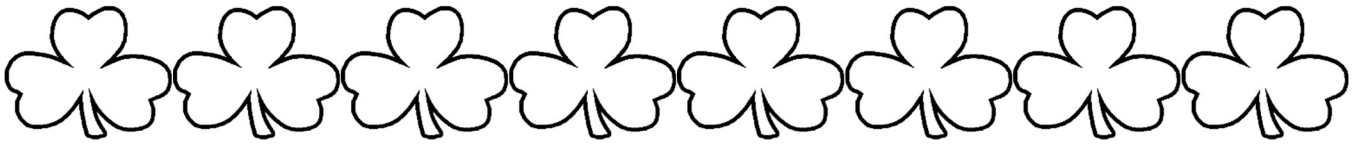

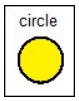

How many shamrocks?

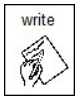

Circle the number.

7	8	6	9

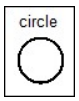

Write the number:

Circle the **small** shamrock.

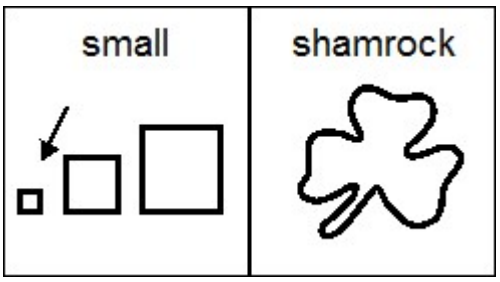

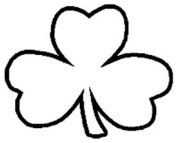

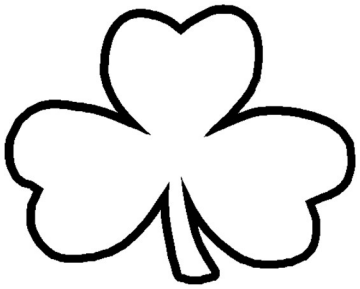

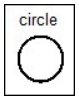

Circle the **big** shamrock.

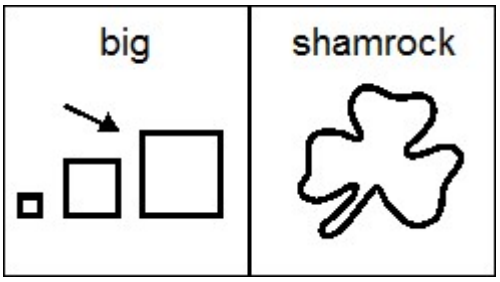

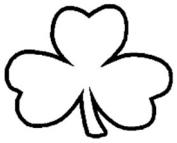

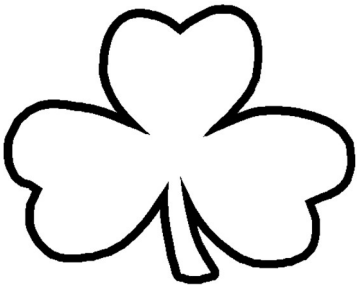

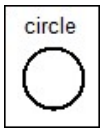

Circle the pot that has **more** gold.

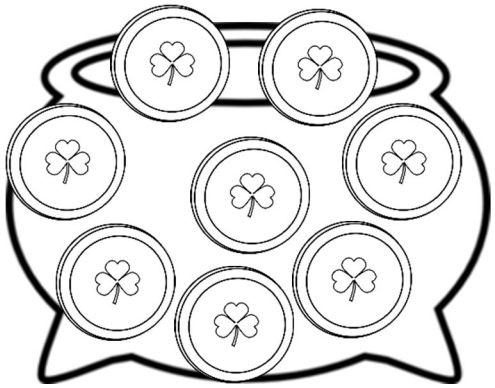

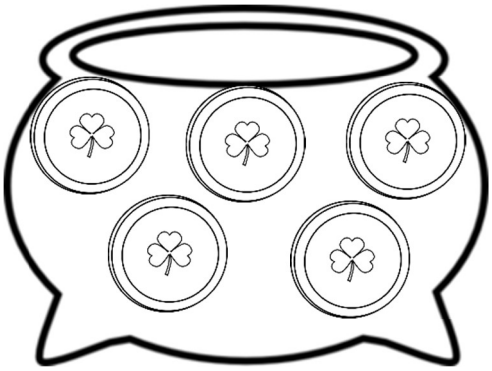

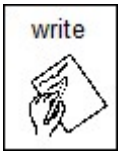

Write the number sentence.

8	more than	5
8	>	5

circle

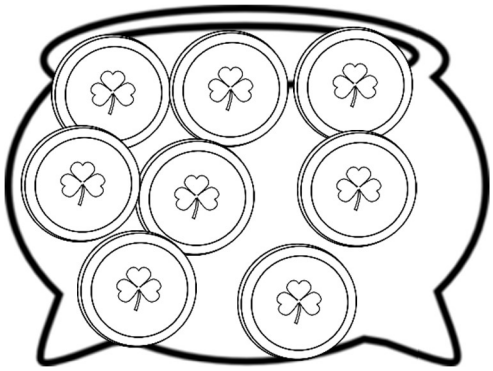

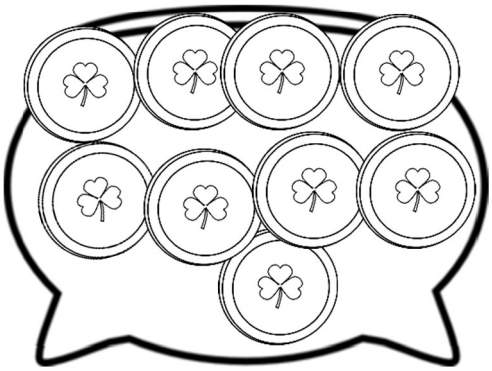

Circle the pot that has **less** gold.

write

Write the number sentence.

8	less than	9
8	<	9

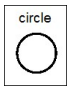

Circle the picture that would come next in the pattern.

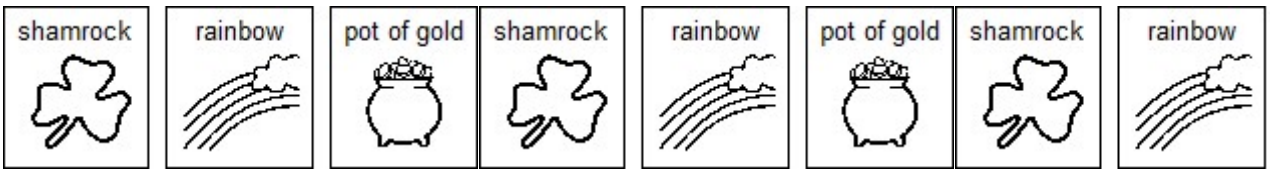

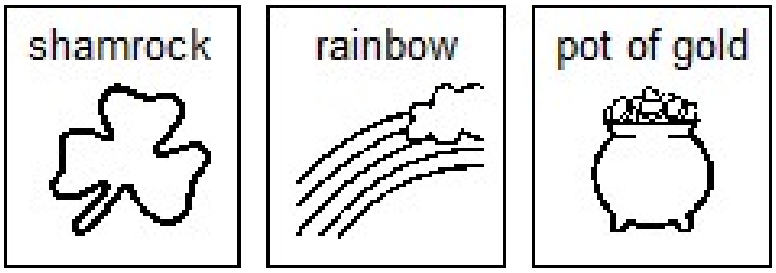

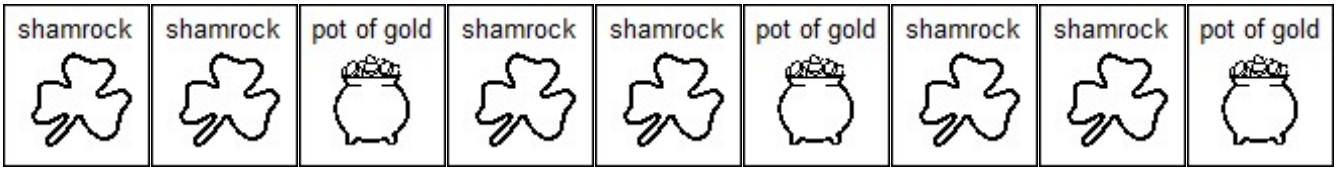

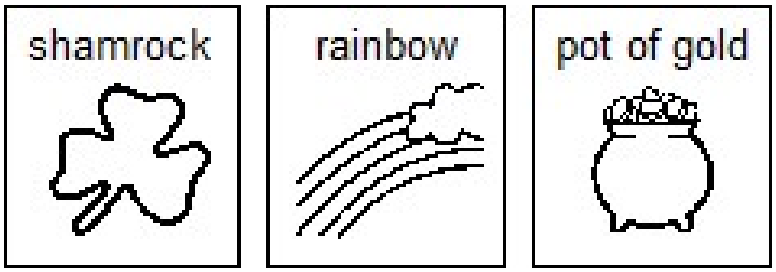

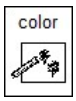

Trace the diamonds. Color the **diamonds green**.

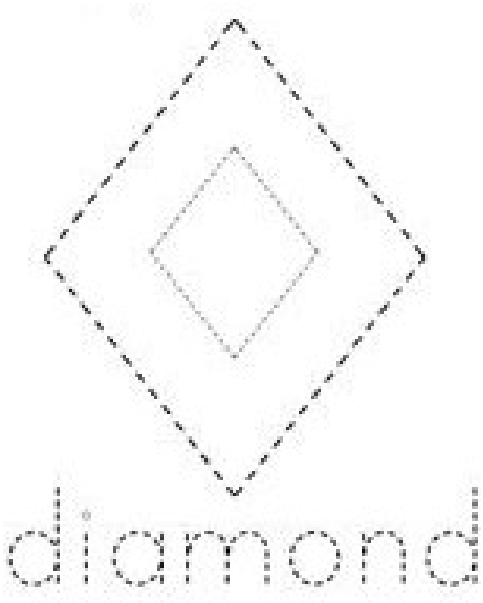

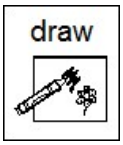

Draw a diamond.

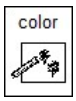

Trace the circles. Color the **circles blue.**

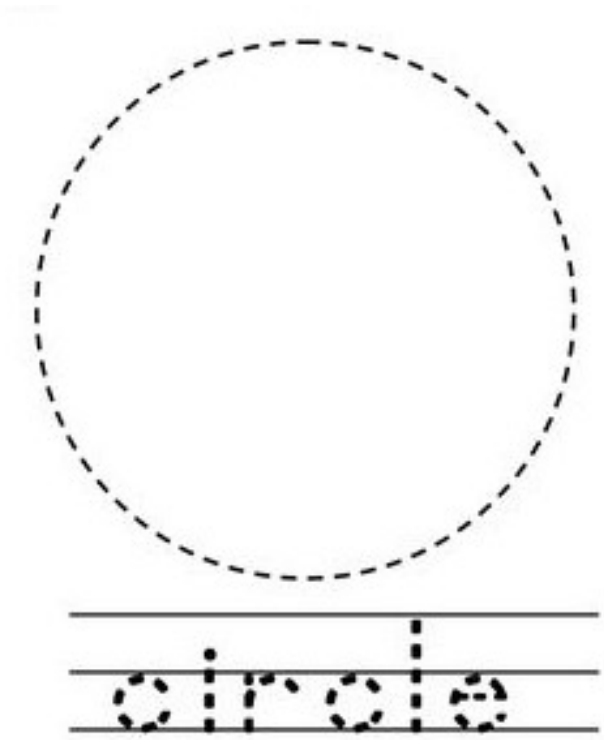

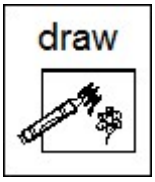

Draw a circle.

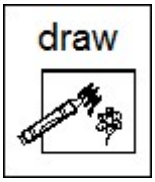

Draw **8** shapes.

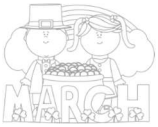

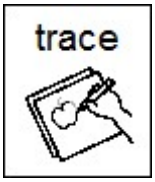

How many shapes?

Trace the numbers.

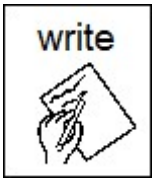

1 2 3

4 5 6

7 8

Write numbers 1-8

Story Problem- Addition.

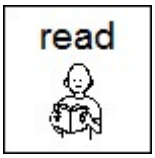

Read the story.

On St. Patrick's Day, Ginger and Jelly collected shamrocks for their part.

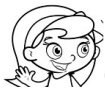
Ginger had **3** shamrocks and

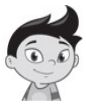
Jelly had **5** shamrocks.

How many shamrocks did they have all together?

Ginger- 3 shamrocks

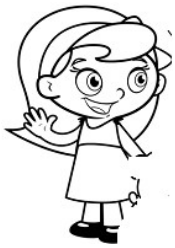

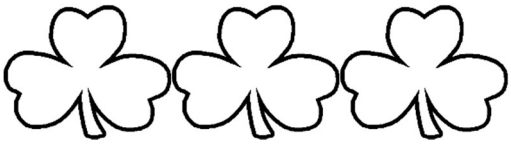

Jelly- 5 shamrocks

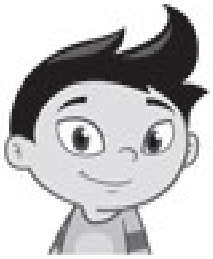

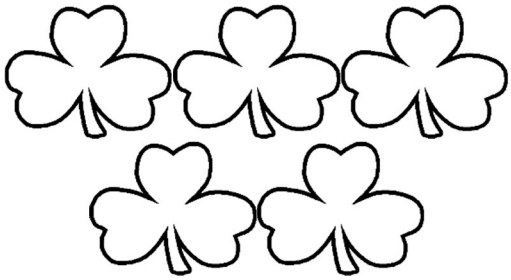

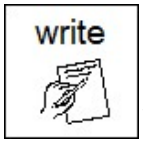

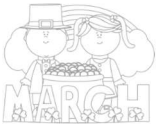

Write the addition sentence.

	+		=	

Story Problem- Graphing.

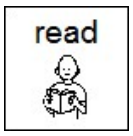

Read the story.

On St. Patrick's Day the students brought in collections of shamrocks.

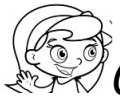

Ginger had **8** shamrocks.

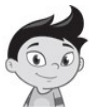

Jelly had **5** shamrocks

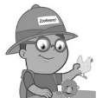

Pico had **7** shamrocks.

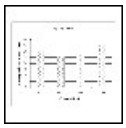

Graph the shamrocks. Color a square for each shamrock.

8	8	8
7	7	7
6	6	6
5	5	5
4	4	4
3	3	3
2	2	2
1	1	1
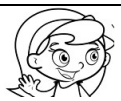	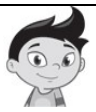	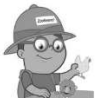

Who had the most shamrocks?

Who had the least shamrocks?