Name _____

Dinosaur Number Line Addition Within 10

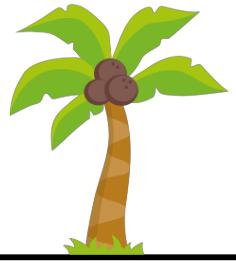

Use the number lines to add. Write the answers in the boxes.

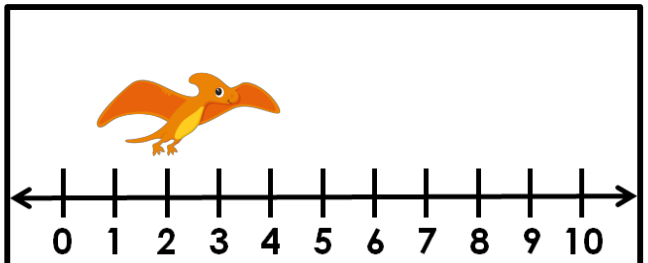

2 + 3 = ☐

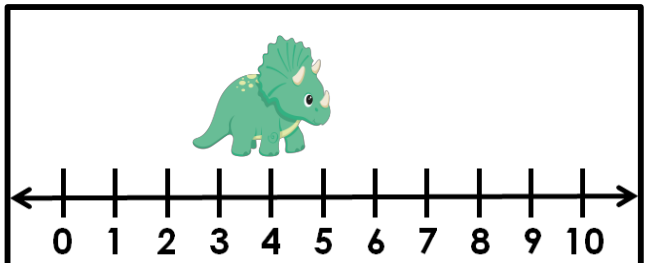

4 + 4 = ☐

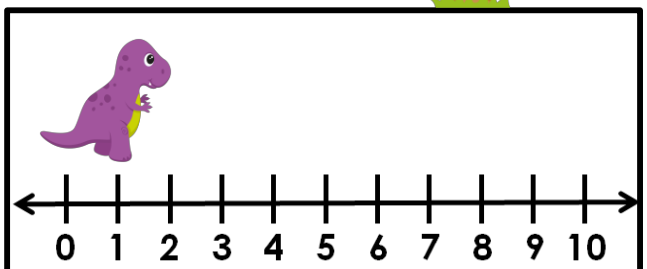

1 + 5 = ☐

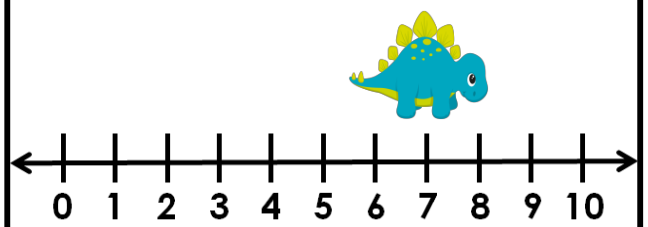

7 + 2 = ☐

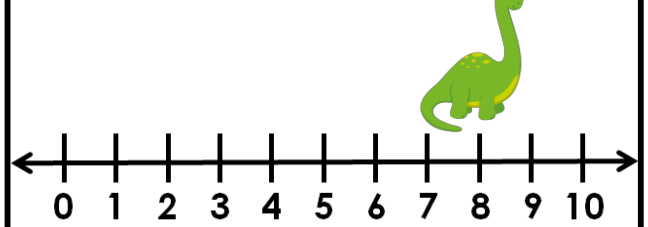

8 + 0 = ☐

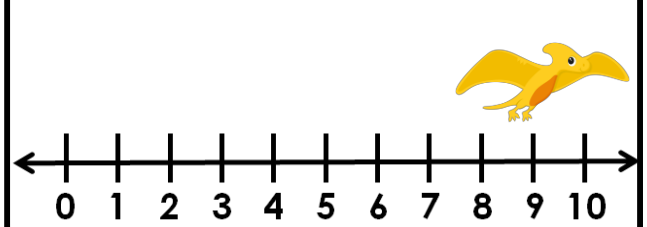

9 + 1 = ☐

©2012 The Teaching Treehouse

Name _____

Dinosaur Number Line Addition Within 10

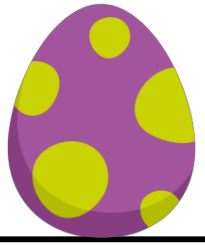

Use the number lines to add. Write the answers in the boxes.

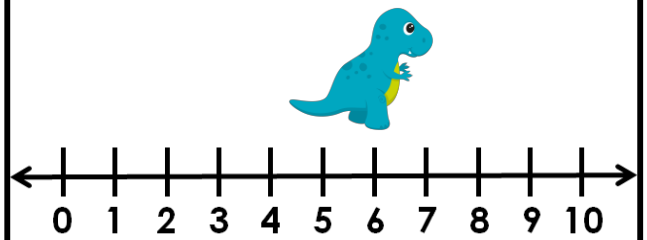

6 + 2 = ☐

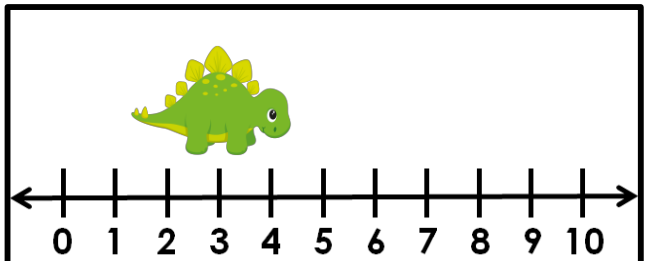

3 + 4 = ☐

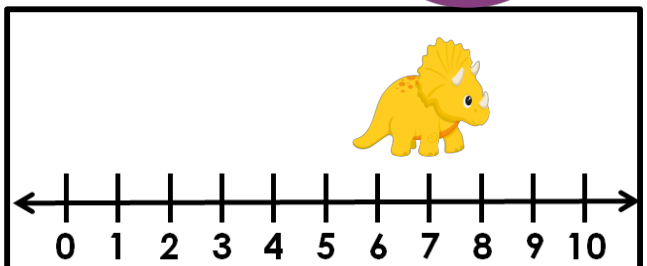

7 + 3 = ☐

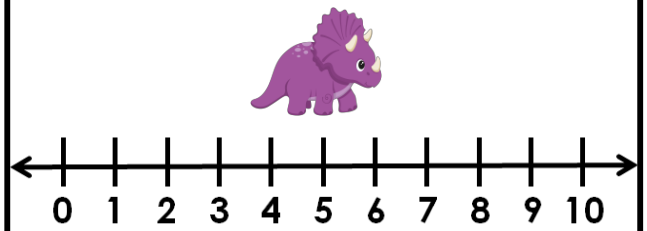

5 + 5 = ☐

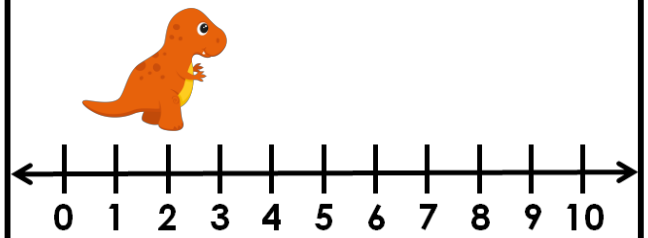

2 + 2 = ☐

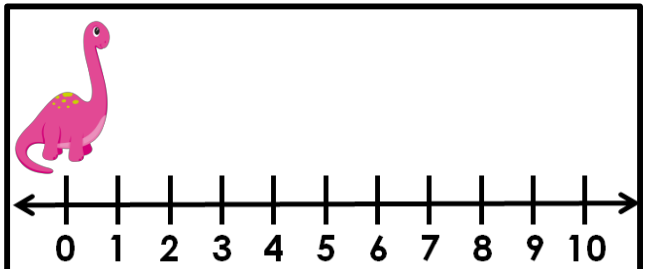

0 + 3 = ☐

©2012 The Teaching Treehouse